مذكرة القياس والوقت
للصف الاول
لعام 2018- 2019

الاسم : .....

الصف :.....

اعداد وتجميع : منى الدهماني

رتب الأشياء التالية من القصير إلى الأقصر إلى الأقصر على الإطلاق

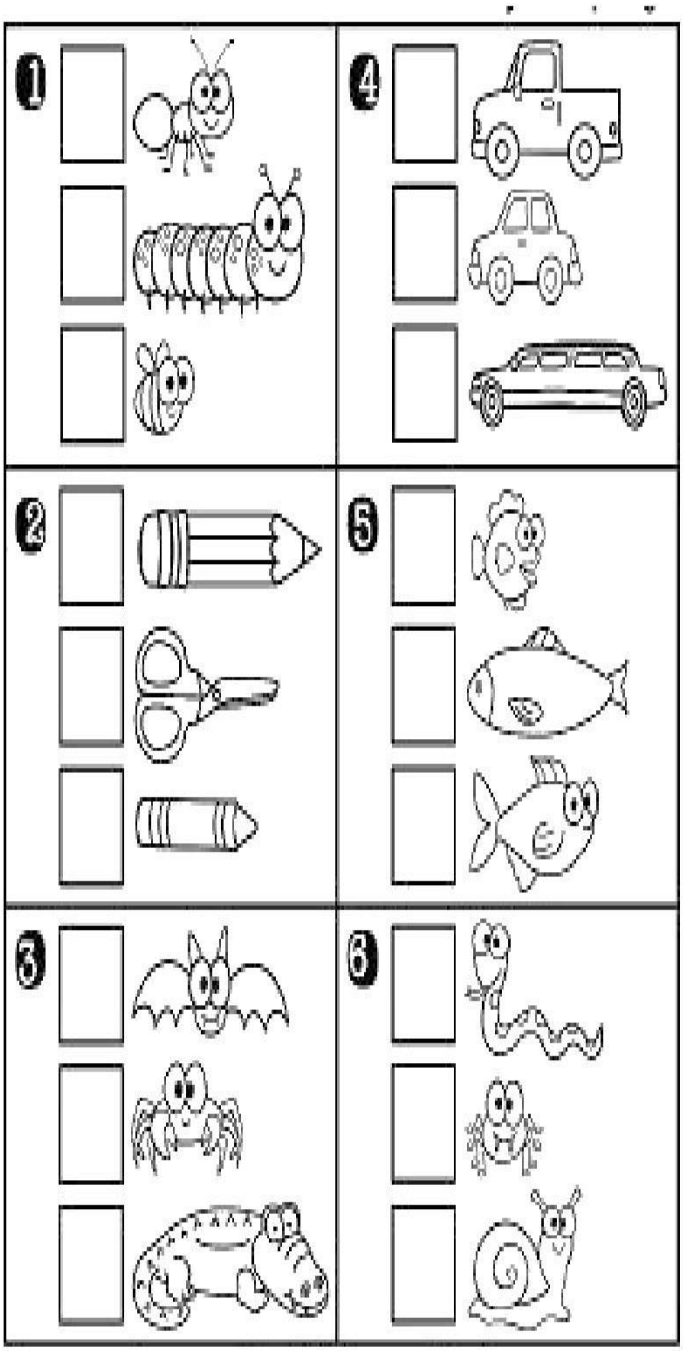

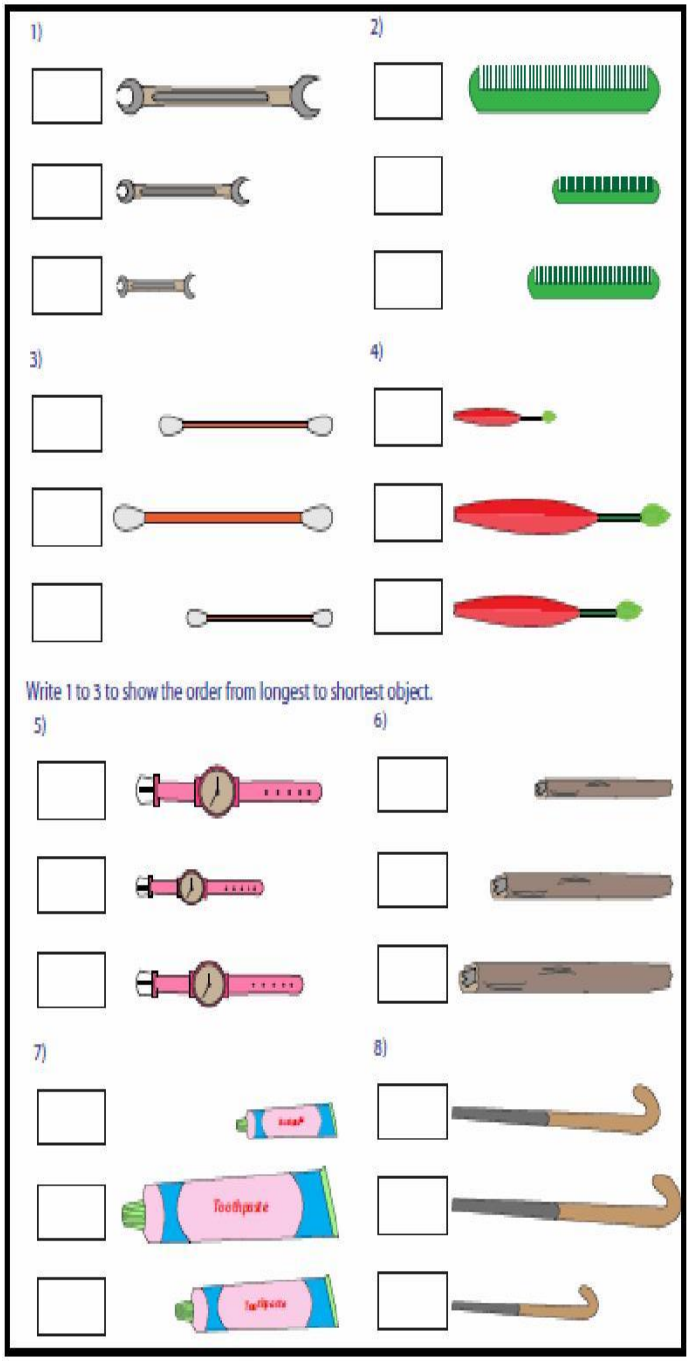

رتب الأشياء التالية من الطويل إلى الأطول إلى الأطول على الإطلاق

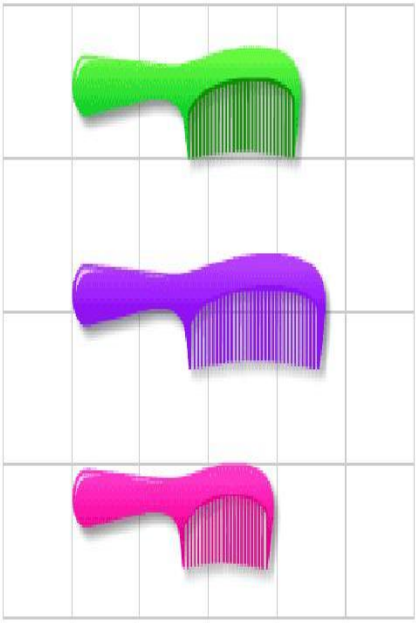

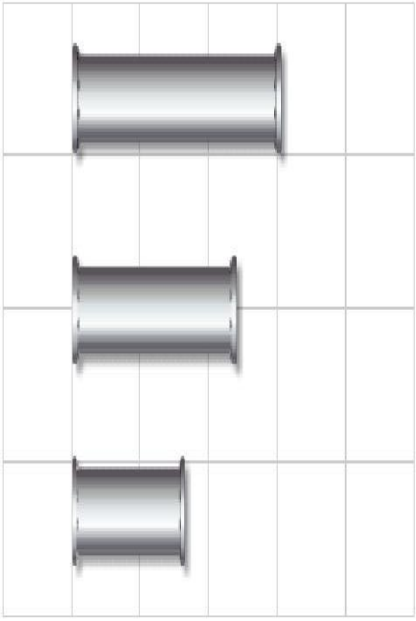

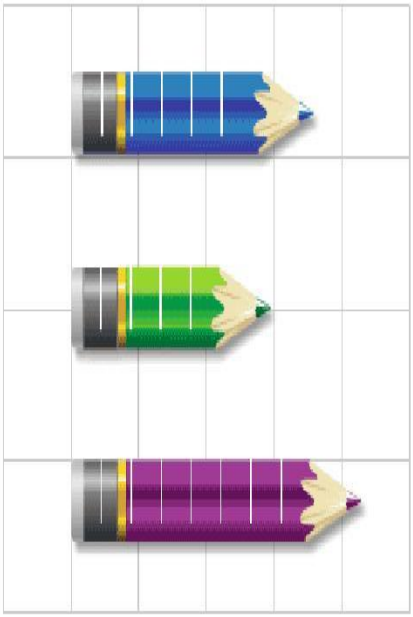

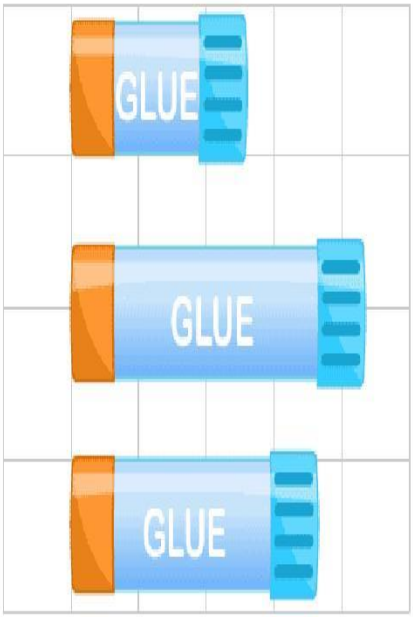

حوّط على الأقصر

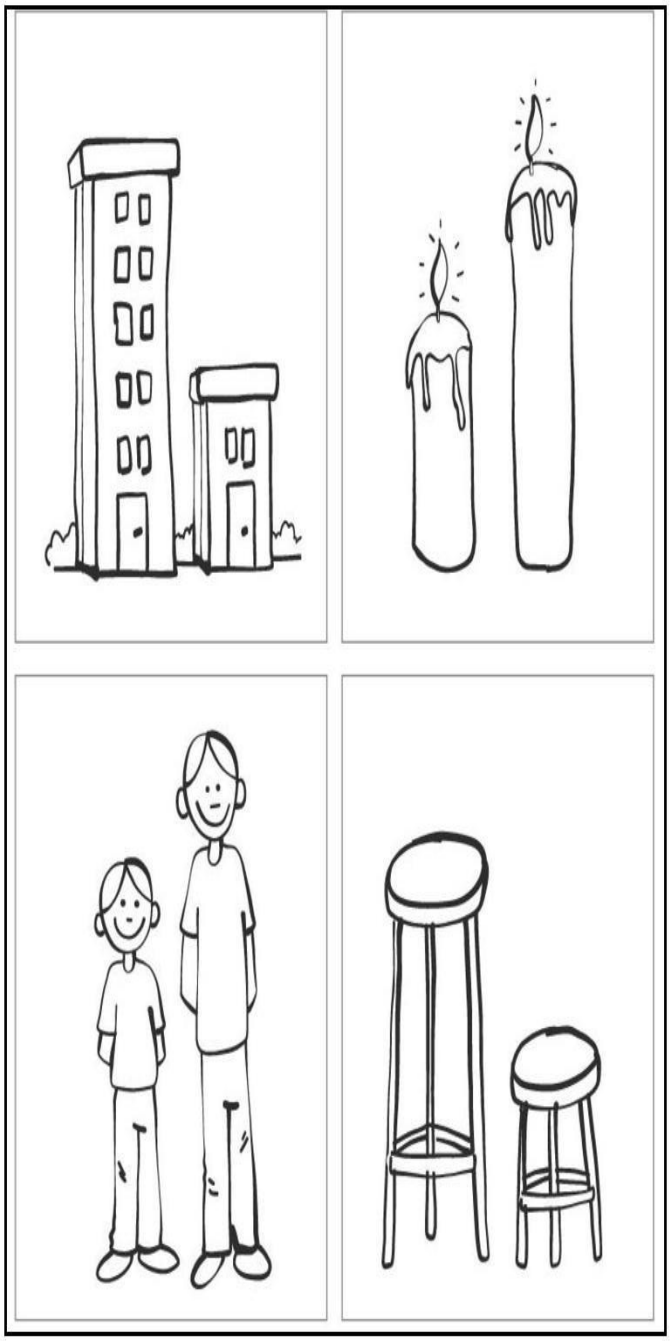

حوّط على الأطول

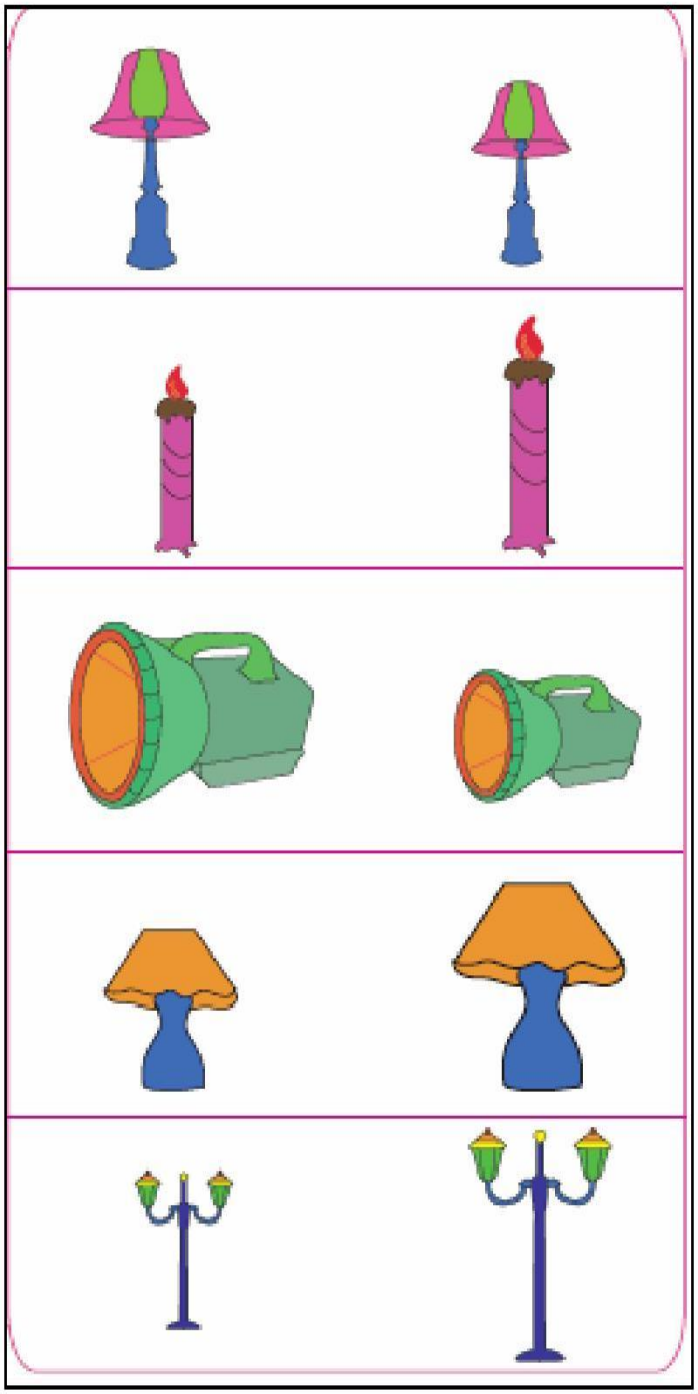

رتب من الأطول إلى الأقصر

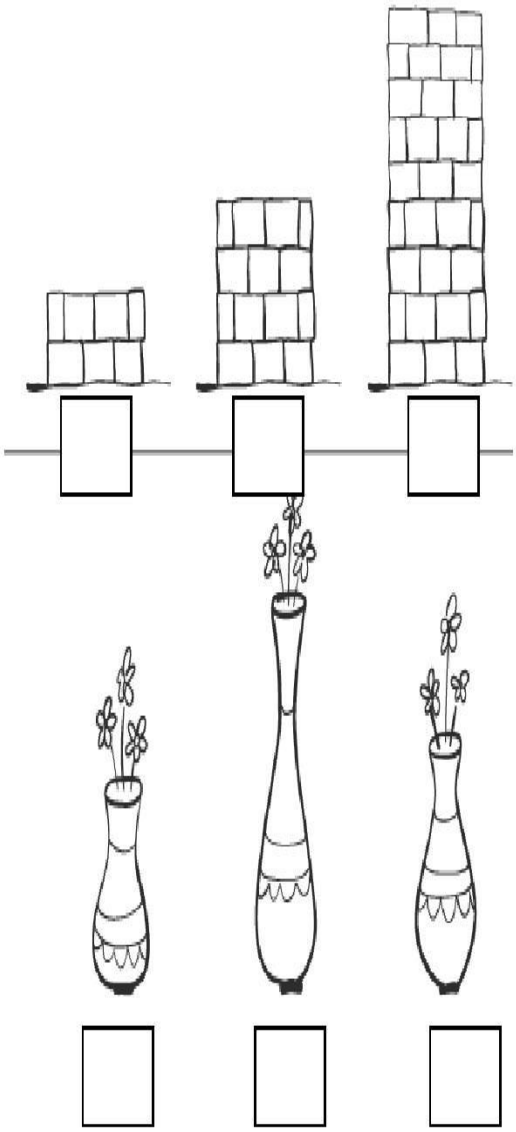

رتب من الأقصر إلى الأطول

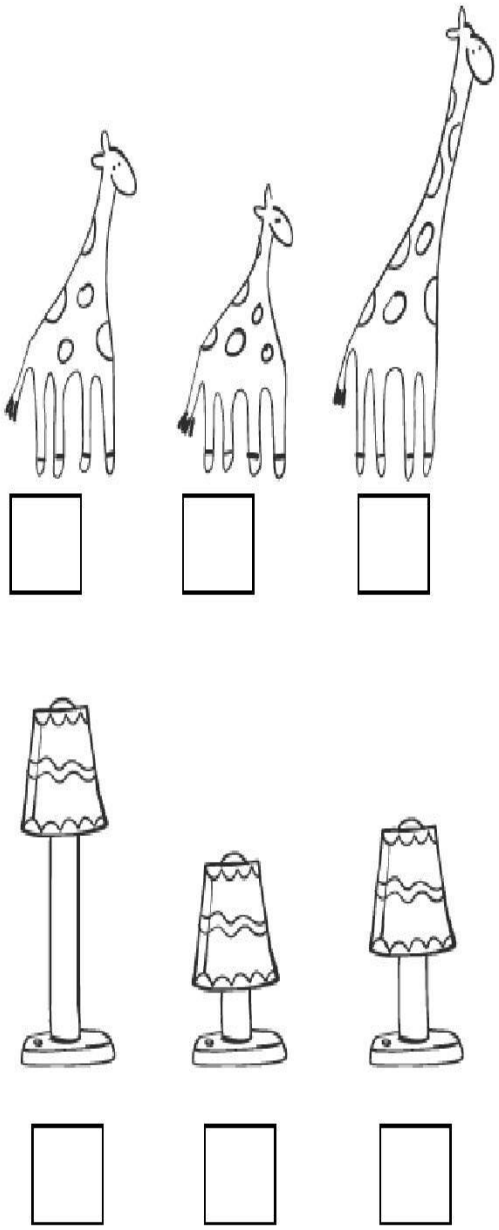

قياس الأشياء

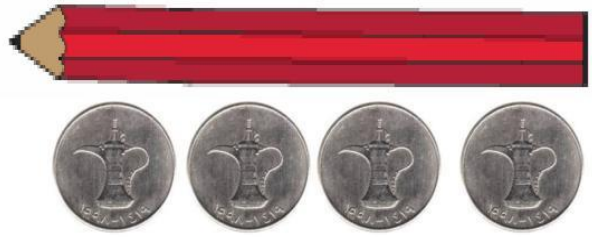

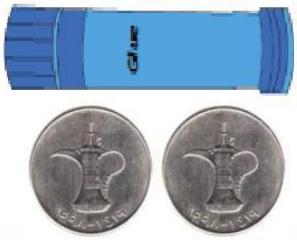

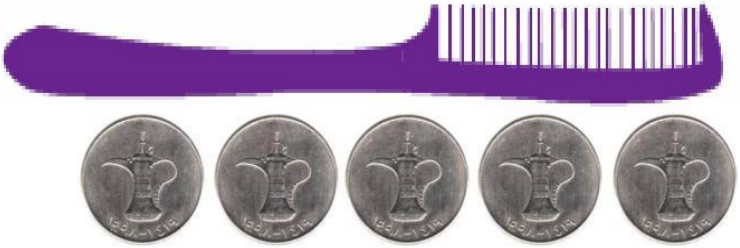

اكتب كم درهماً يبلغ طول الأشياء التالية :

اكتب كم مكعباً يبلغ طول الأشياء التالية :

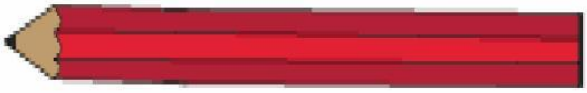

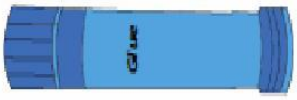

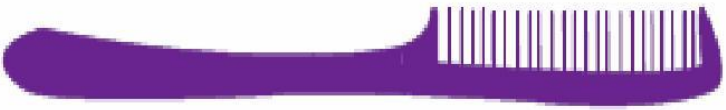

السؤال الأول: ضعي دائرة حول الإجابة الصحيحة فيما يلى:

1.

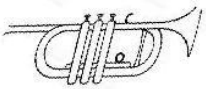

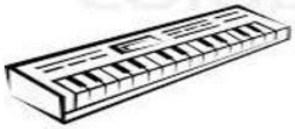

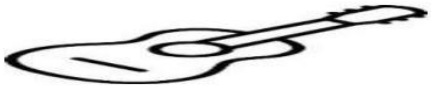

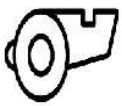

أي الآلات أقصر من هذه الآلة ؟

2.

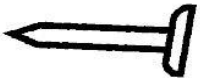

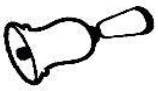

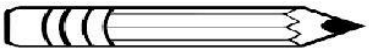

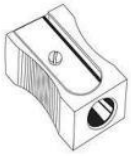

ما شيء الأطول من الدبوس؟

3.

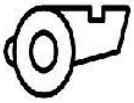

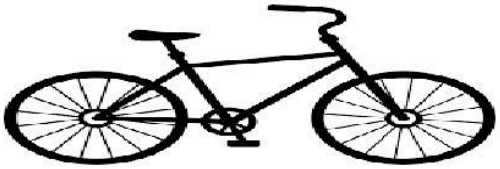

حوطي على الجسم الأقصر؟

4.

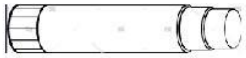

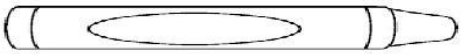

حوطي على الجسم الأطول؟

5. هل قلم الرصاص أطول من الممحاه أم أقصر؟

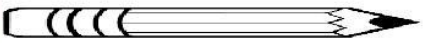

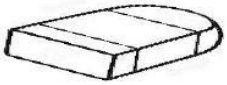

أطول من　　أقصر من

السؤال الثاني: أجيبي عن كل ما يلى:

1.

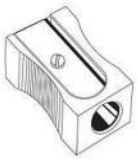

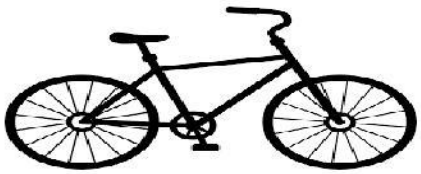

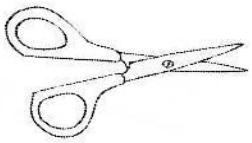

رتبي الأشياء تبعًا للطول.أكتبي 1 للجسم القصير و2 للأقصر و3 للأقصر على الأطلاق.

_____ _____ _____

2.

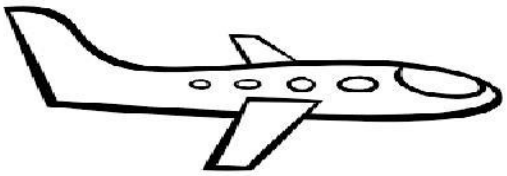

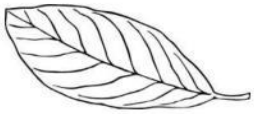

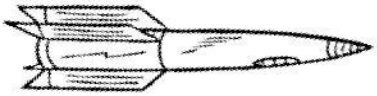

رتبي الأشياء تبعًا للطول.أكتبي 1 للجسم الطويل و2 الأطول و3 للأطول على الأطلاق ؟

_____ _____ _____

3.

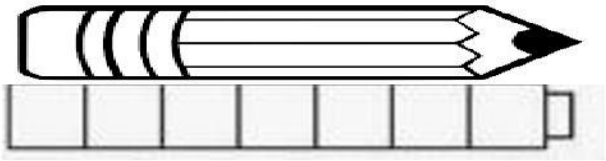

أوجدي طول القلم باستخدام المكعبات

_____

4.

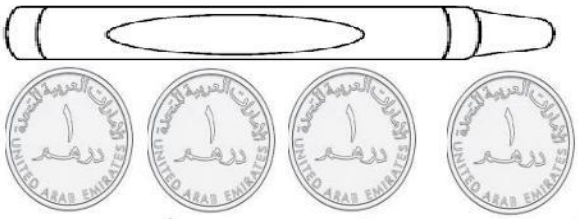

أوجدي طول القلم التلوين باستخدام العملات المعدنية

_____

اكتب الدقائق

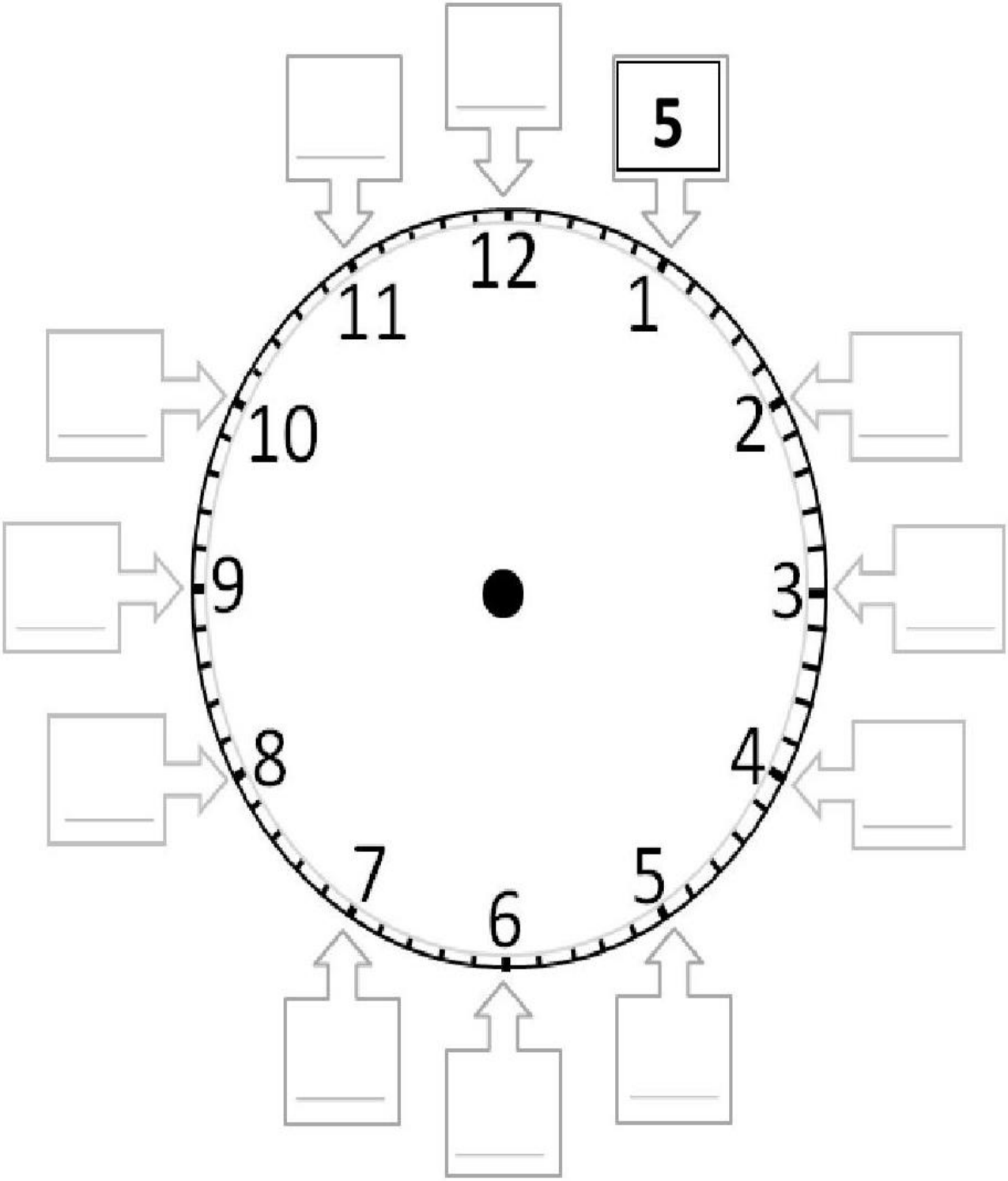

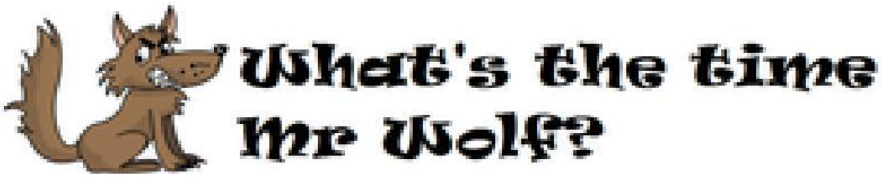

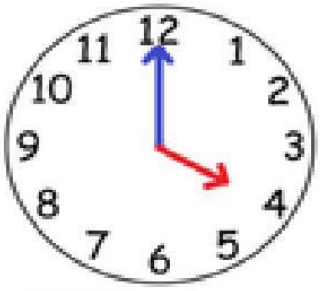

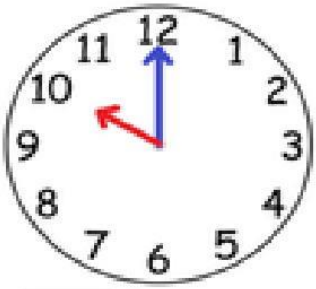

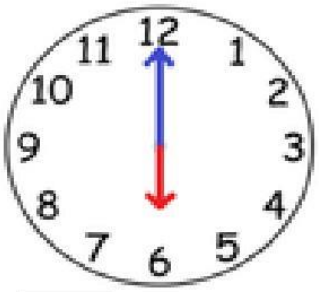

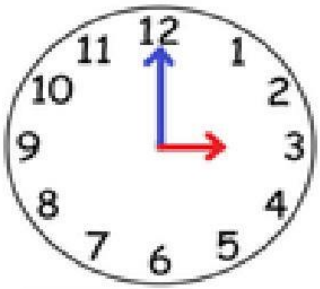

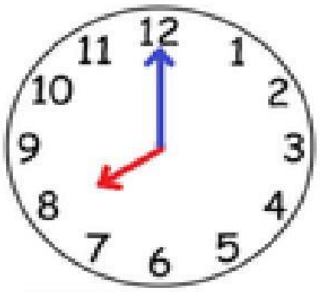

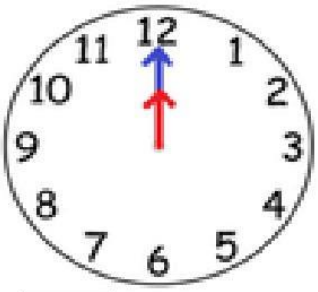

قراءة الوقت في الساعة
التناظرية

الساعة

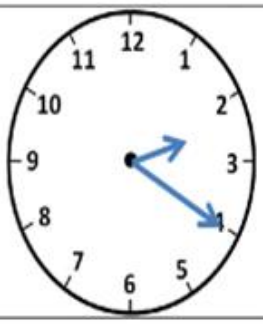

2:20

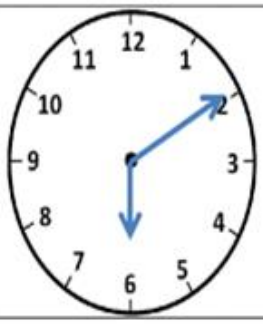

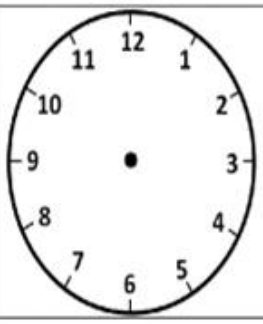

4:30

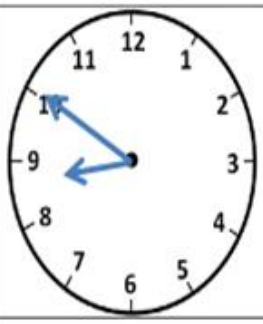

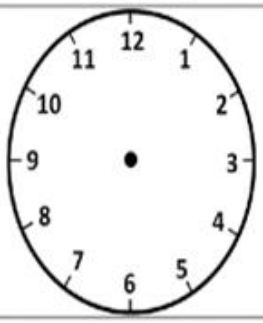

12:30

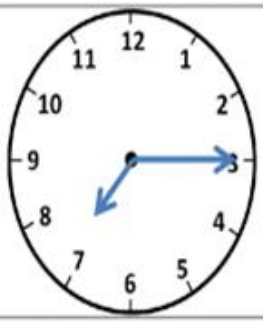

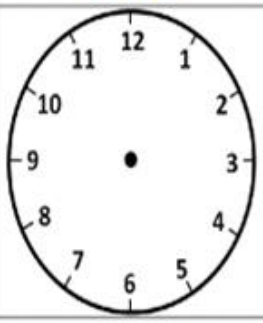

9:30

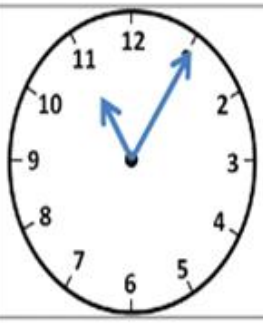

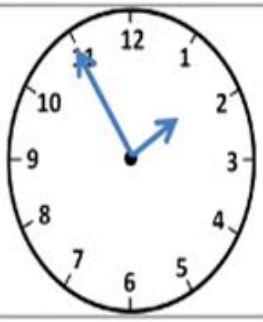

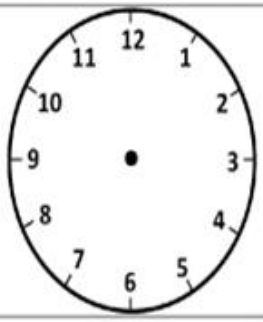

3:30

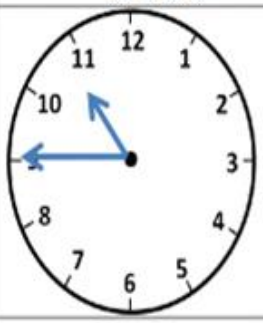

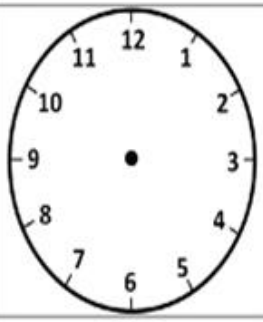

5:00

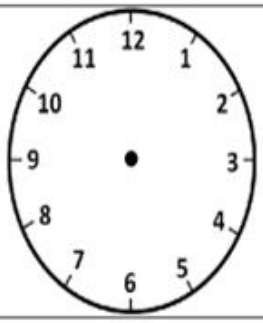

7:30

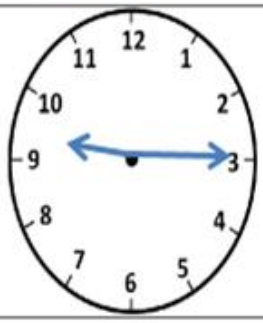

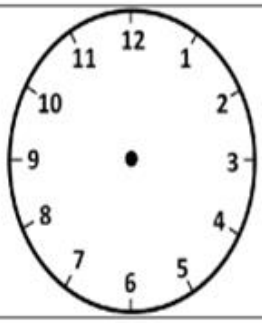

12:00

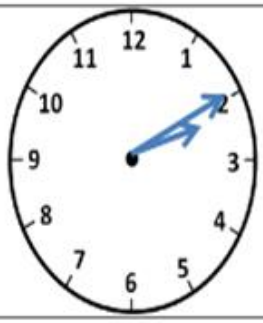

Reading Analog Clocks (J)

Read each time and write it in the space under the clock.

1.

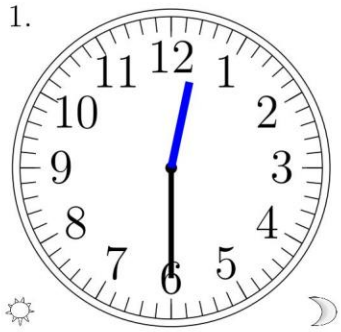

2.

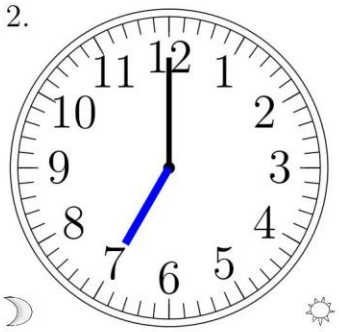

3.

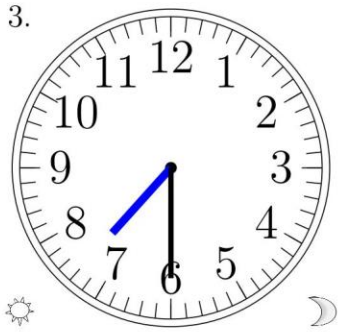

4.

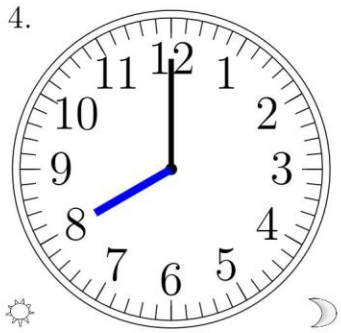

5.

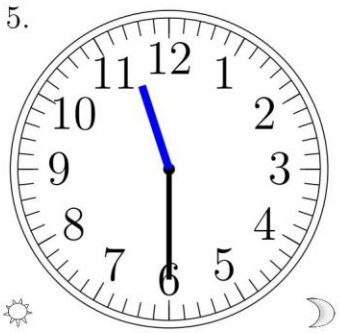

6.

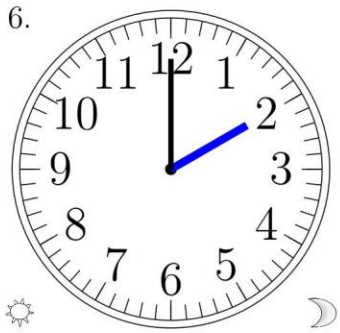

7.

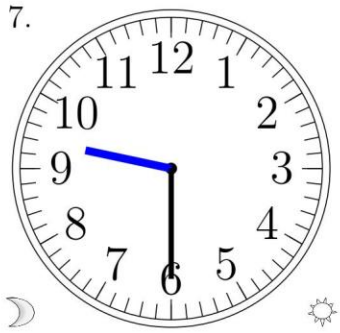

8.

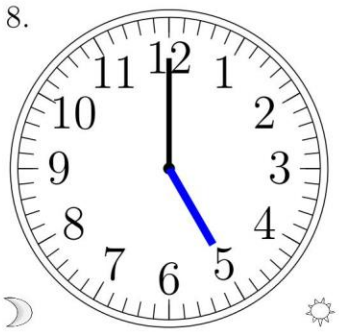

9.

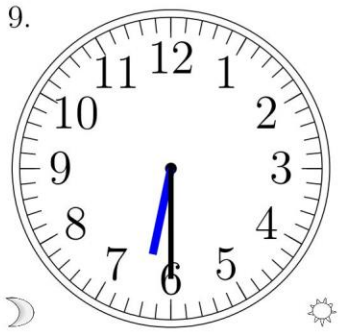

10.

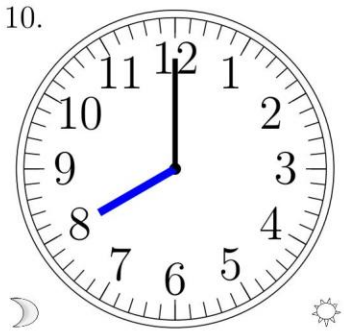

11.

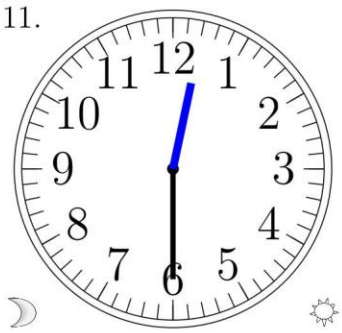

12.

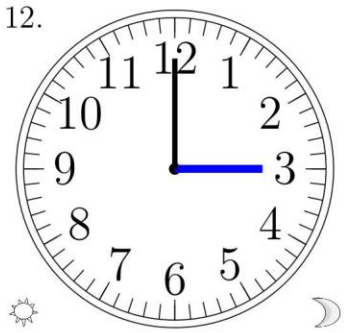

Name _____ Date _____

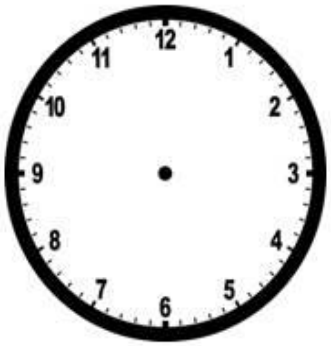

Read the time below each clock. Draw the hands on the clock to match the time given.

2:30

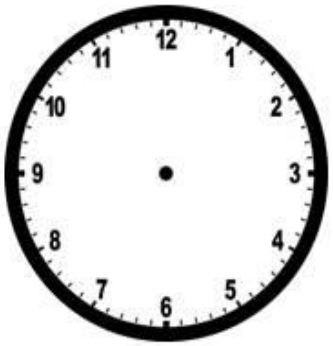

9:00

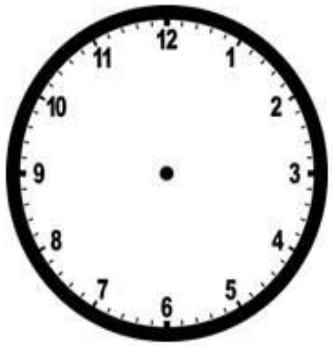

4:00

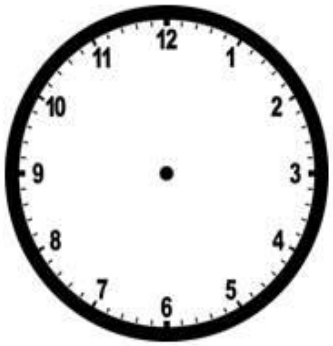

11:30

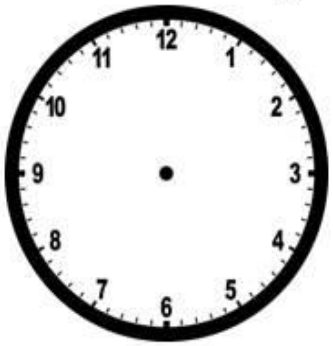

8:30

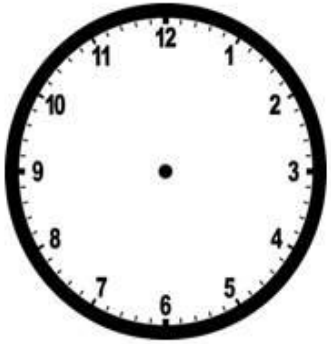

6:00

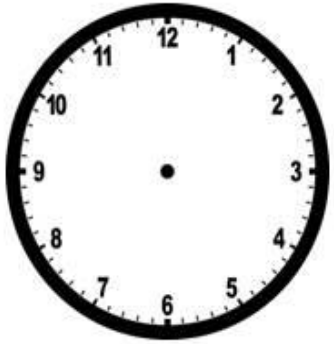

7:30

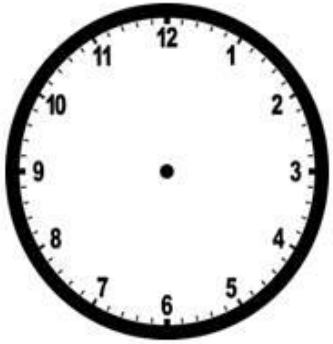

10:30

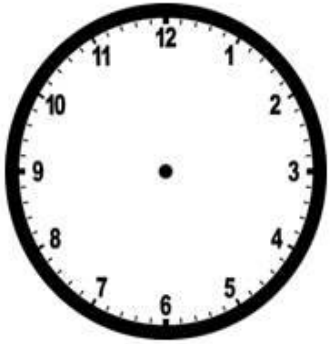

1:00

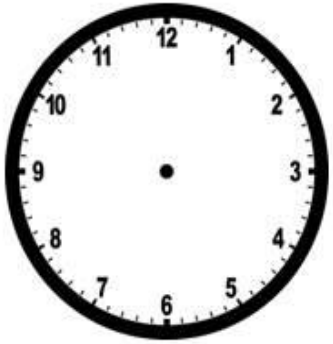

3:00

Name _____ Date _____

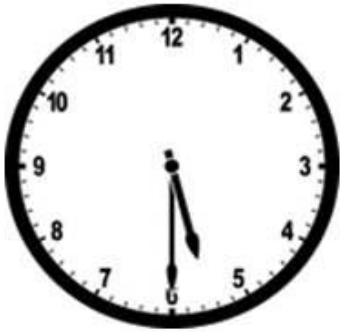

Circle the time below each clock that correctly tells the time.

a. 6:05
b. 5:30
c. 5:06

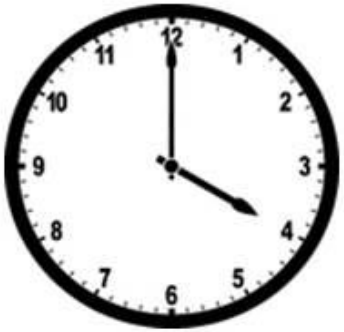

a. 4:60
b. 12:04
c. 4:00

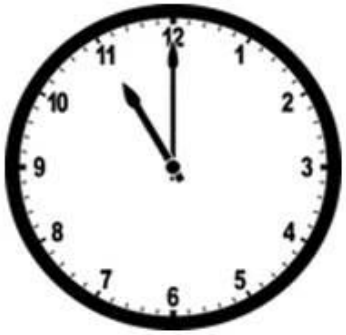

a.

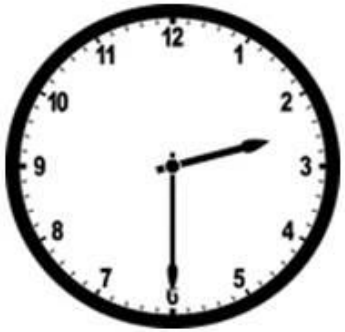

11:00
b. 11:60
c. 12:11

a. 2:06
b. 2:30
c. 6:02

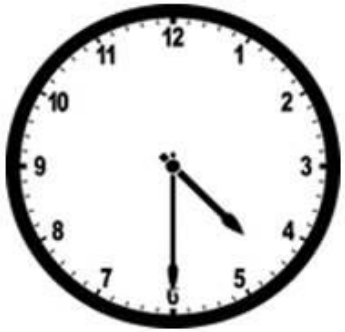

a. 4:30
b. 4:06
c. 6:04

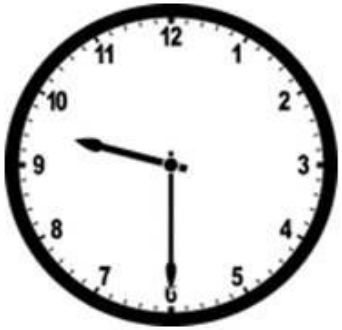

a. 6:09
b. 9:06
c. 6:30

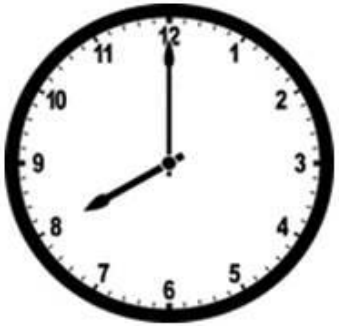

a. 8:00

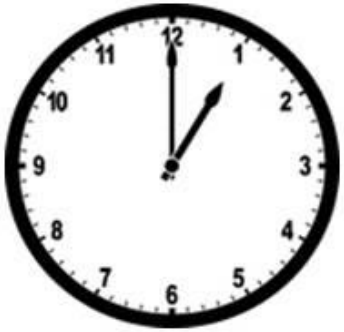

b. 8:60
c. 12:08

a. 1:00

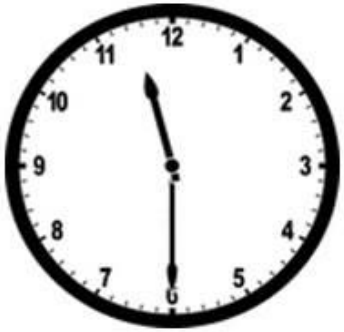

b. 1:60
c. 12:01

a. 11:30
b. 11:06
c. 6:11

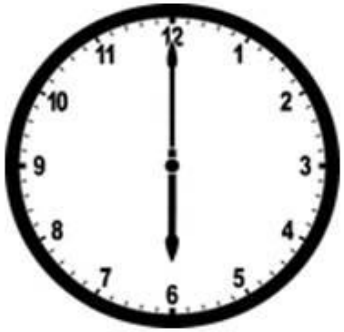

a. 12:30
b. 6:00
c. 6:60

MD 1.3 Tell and write time in hours and half-hours using analog and digital clocks.

الساعة

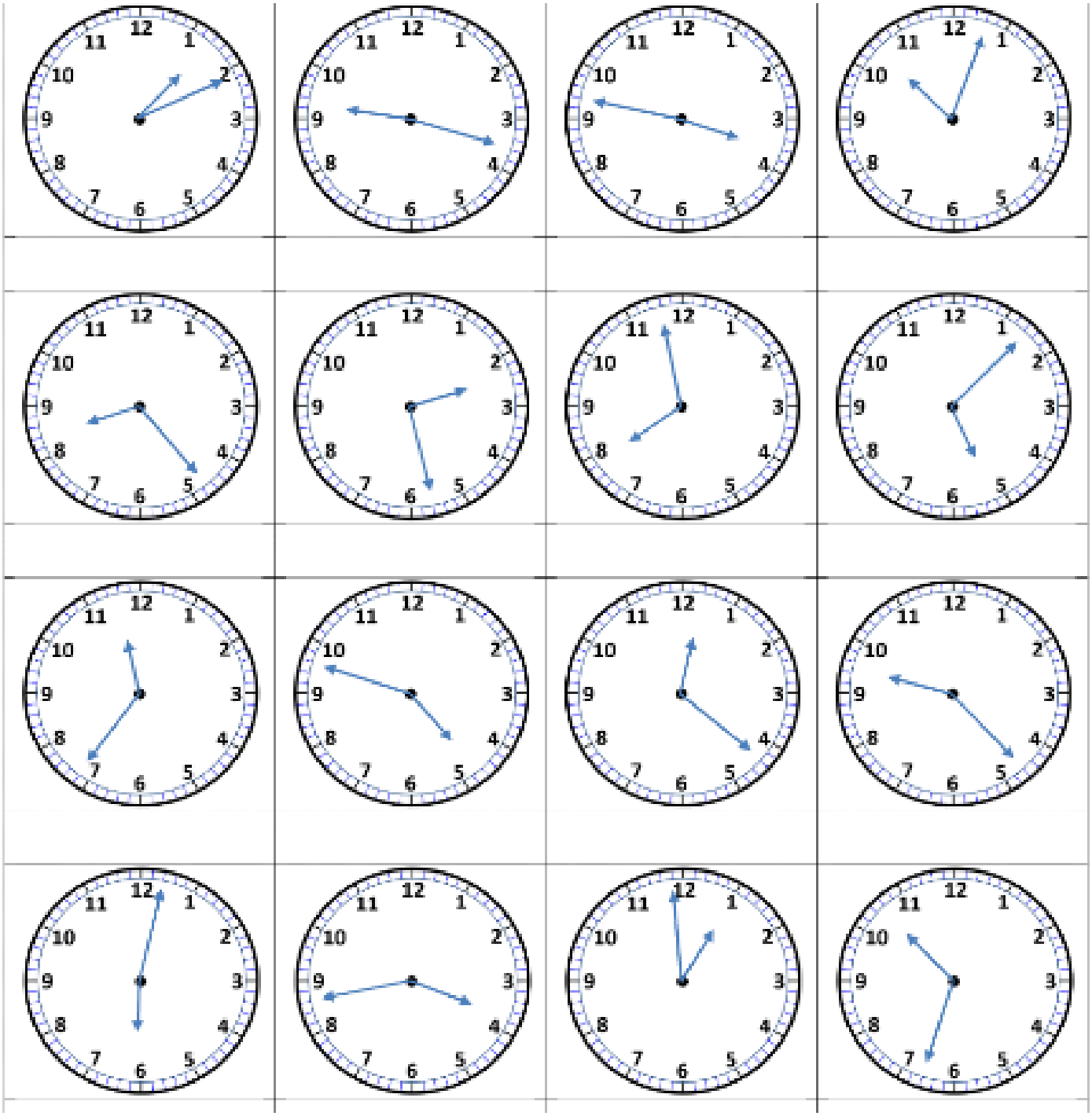

الساعة

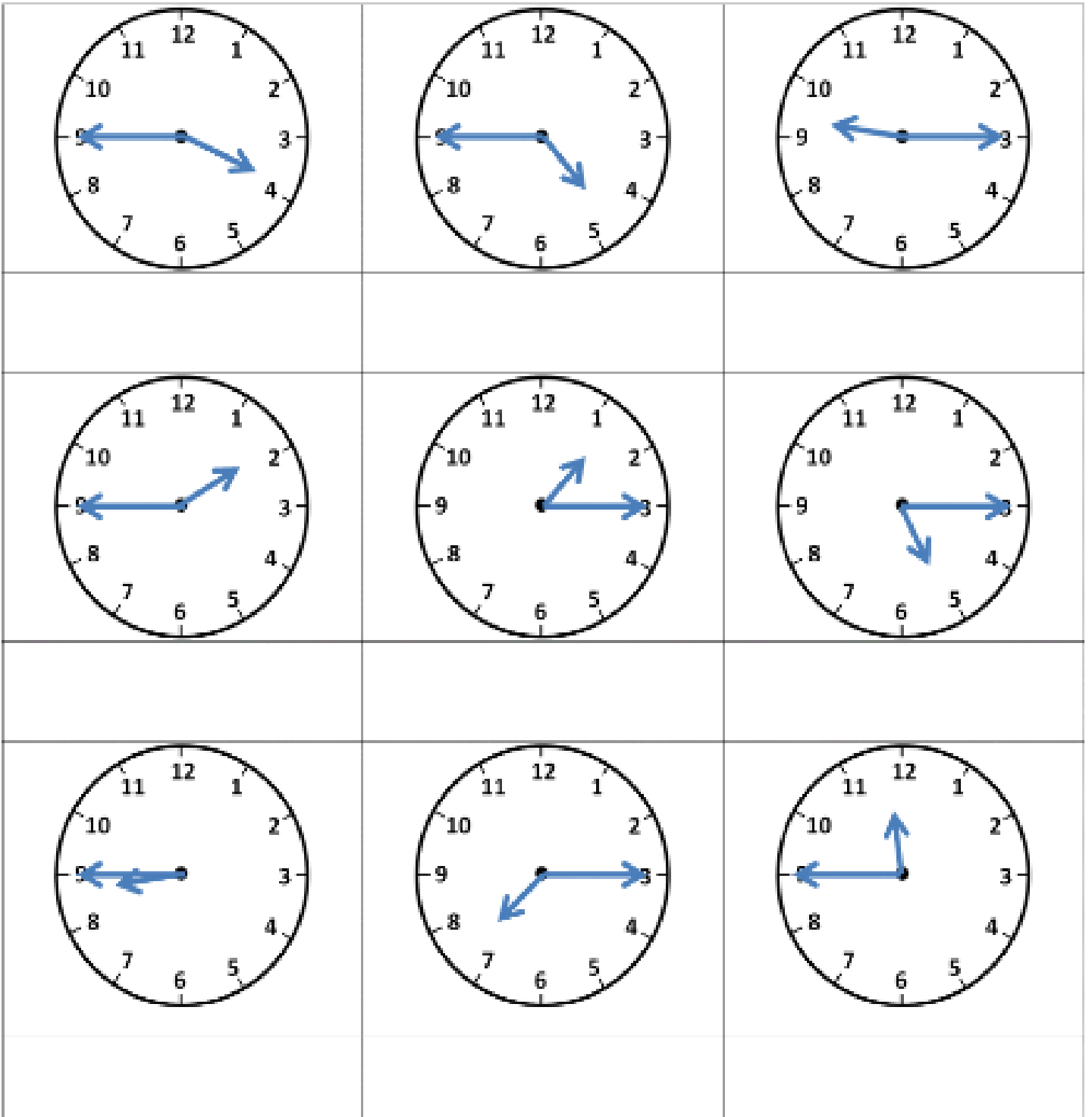

الساعة

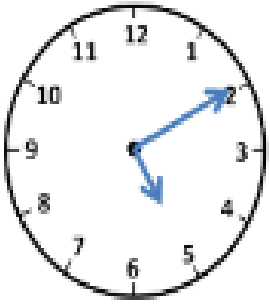

7:40

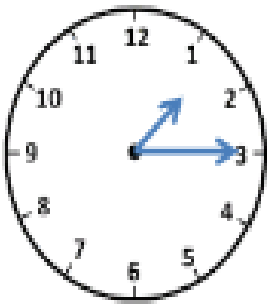

1:15

6:05

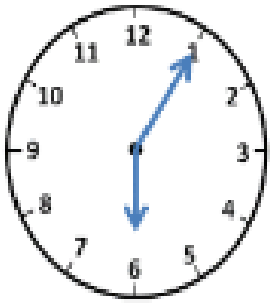

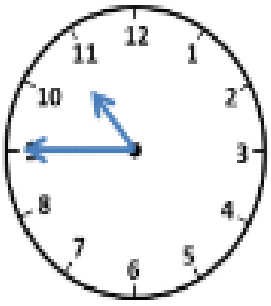

5:10

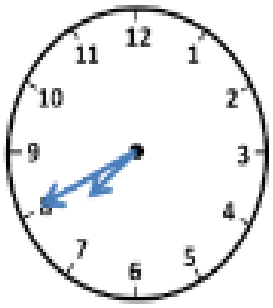

8:20

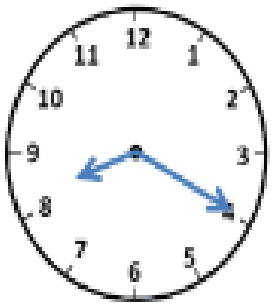

10:45

Match the time

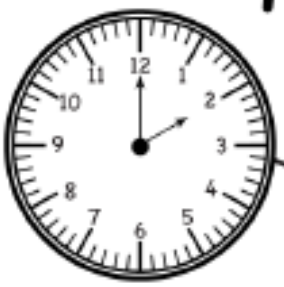

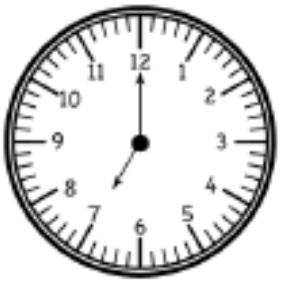

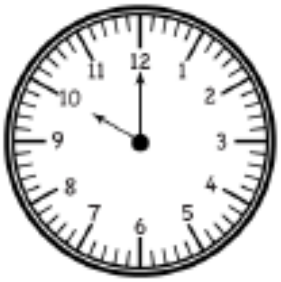

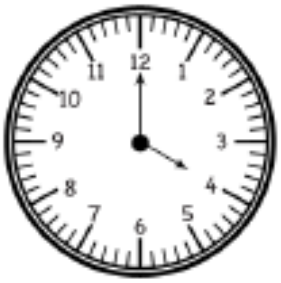

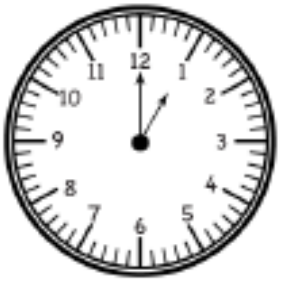

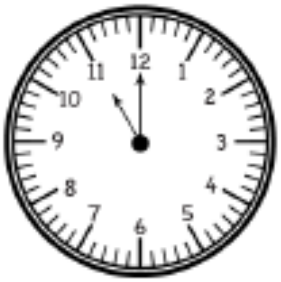

11:00

2:00

4:00

1:00

10:00

7:00

الساعة

1.

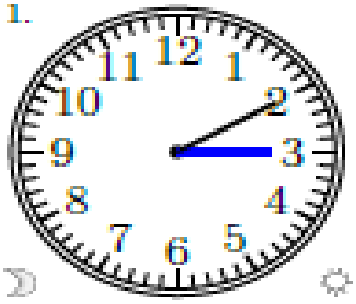

2.

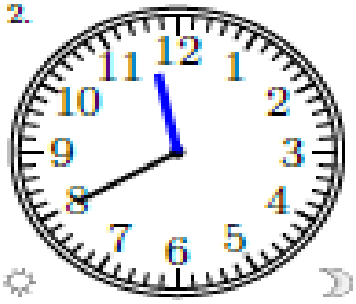

3.

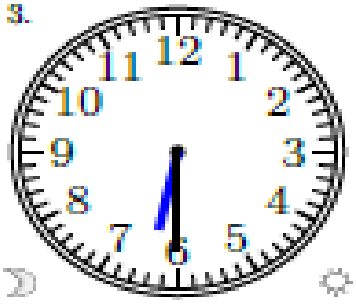

4.

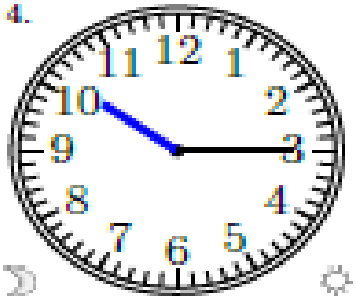

5.

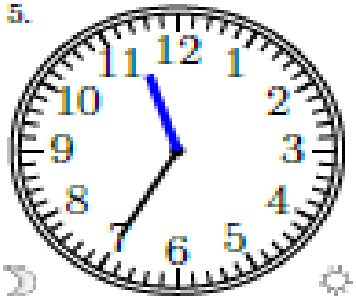

6.

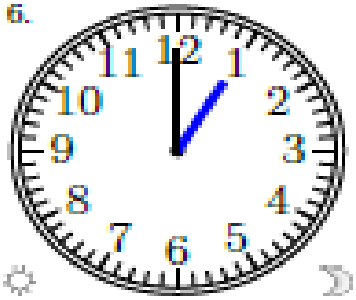

7.

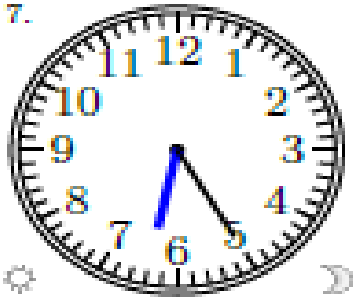

8.

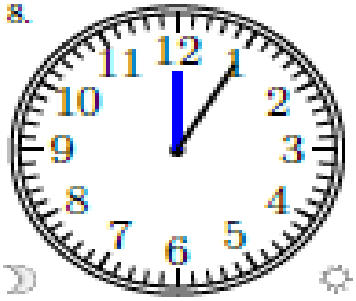

9.

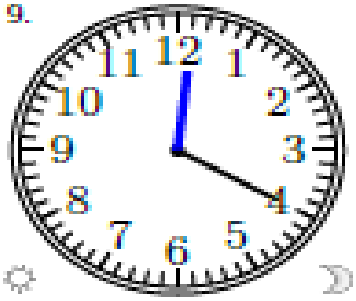

10.

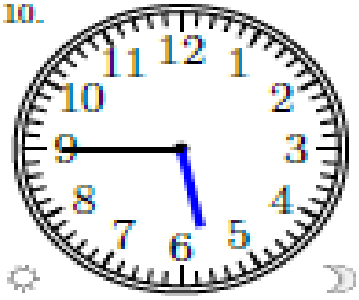

11.

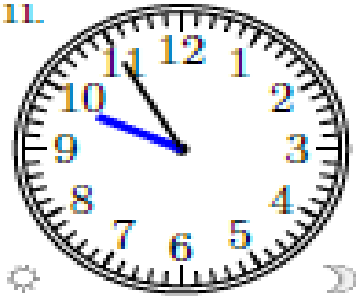

12.

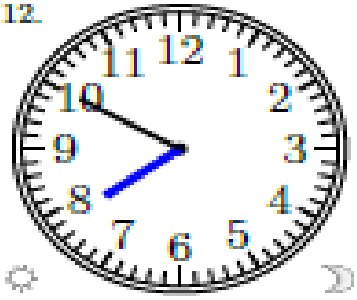

Write the time below each clock.

1.

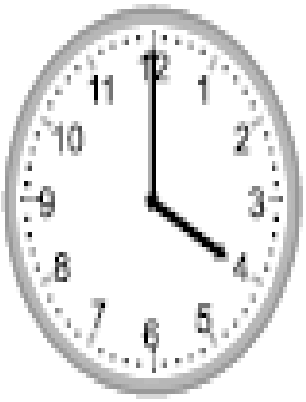

2.

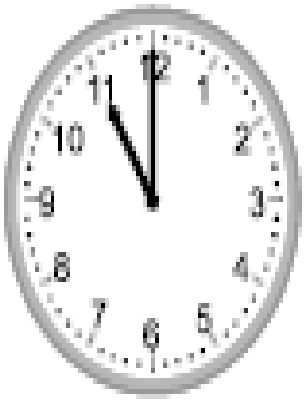

3.

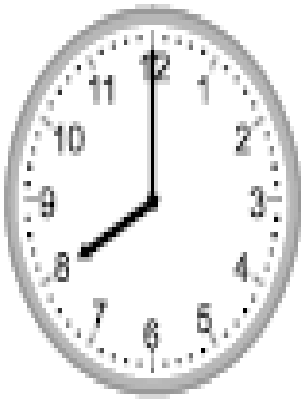

4.

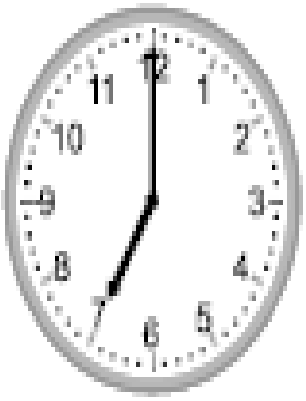

5.

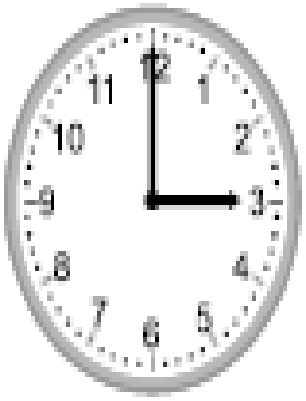

6.

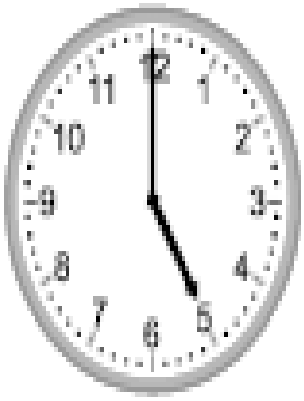

7.

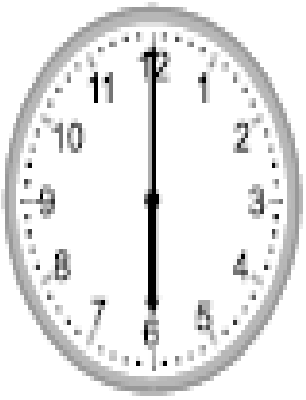

8.

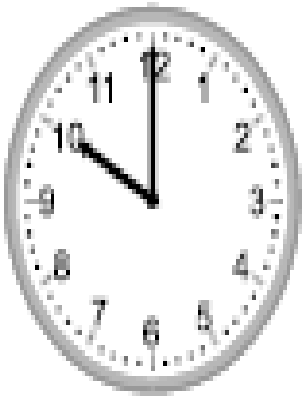

9.

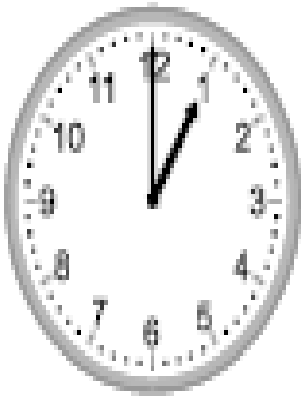

Draw the time shown on each clock.

1.

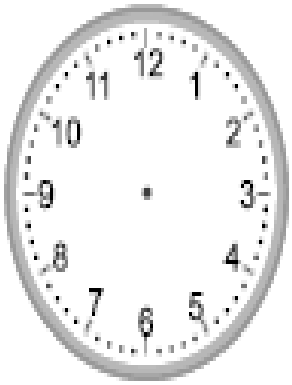

4:00

2.

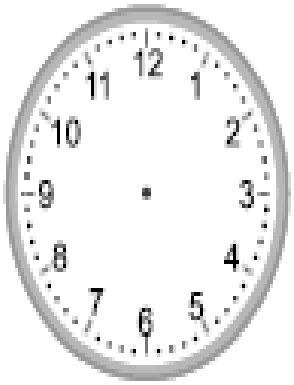

2:00

3.

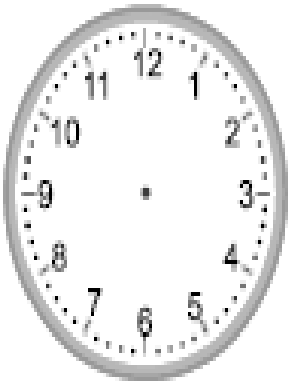

11:00

4.

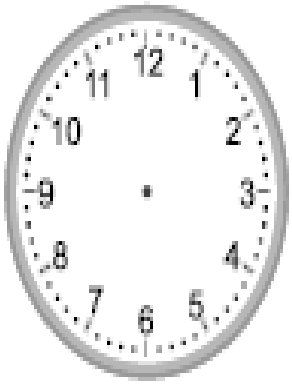

12:00

5.

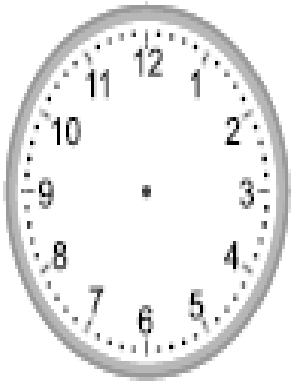

1:00

6.

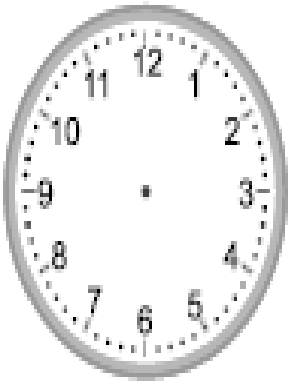

8:00

7.

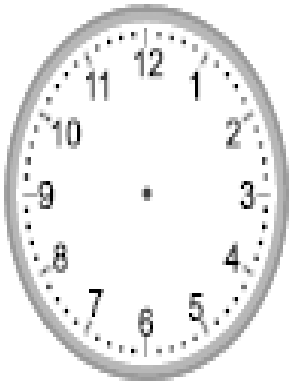

10:00

8.

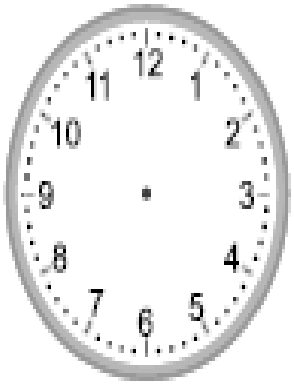

3:00

9.

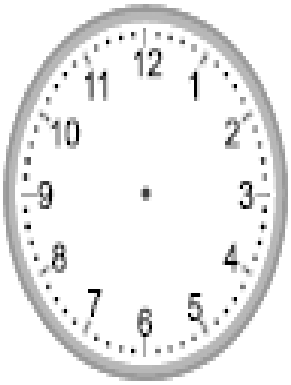

9:00

Write the time below each clock.

1.

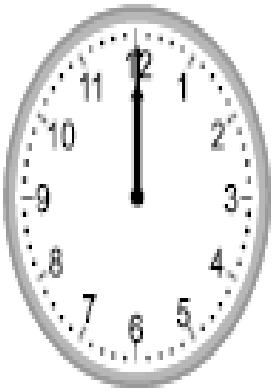

2.

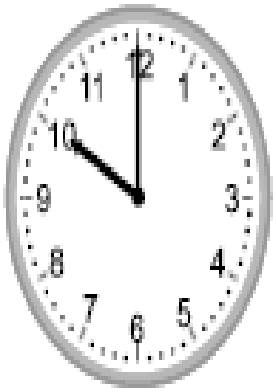

3.

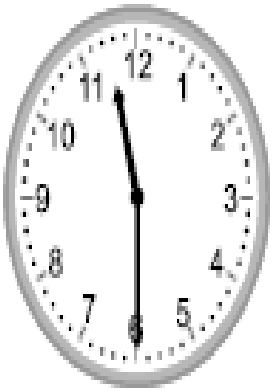

4.

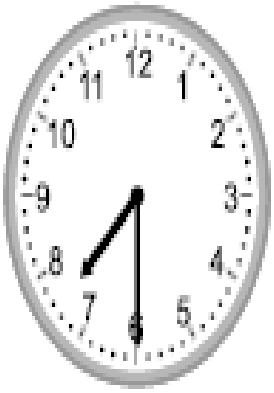

5.

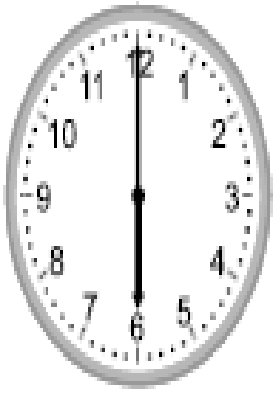

6.

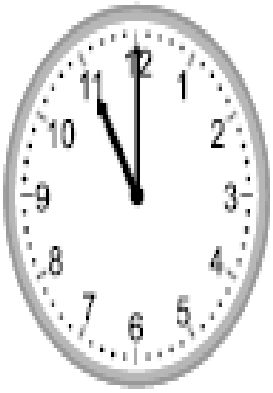

7.

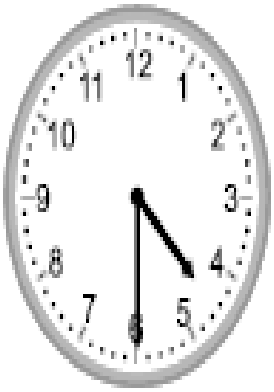

8.

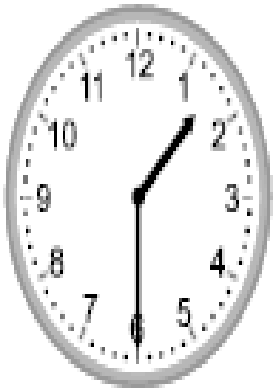

9.

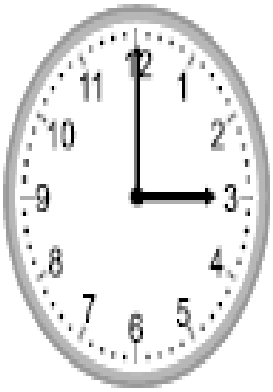

Write the time below each clock.

1.

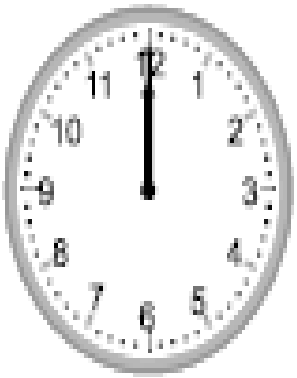

2.

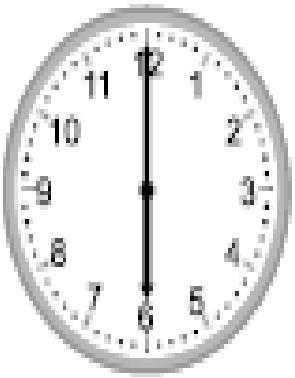

3.

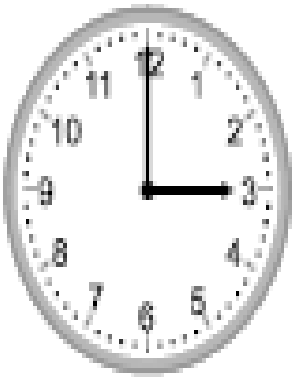

4.

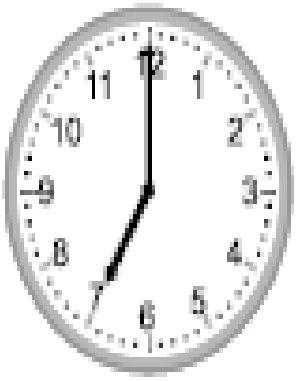

5.

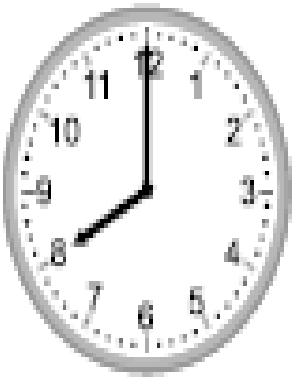

6.

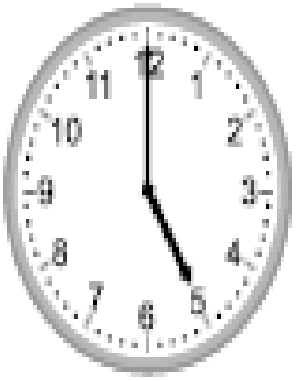

7.

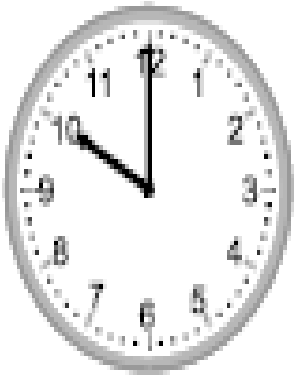

8.

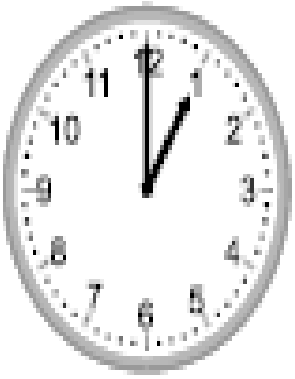

9.

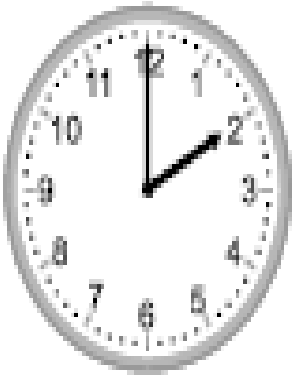

Write the time below each clock.

1.

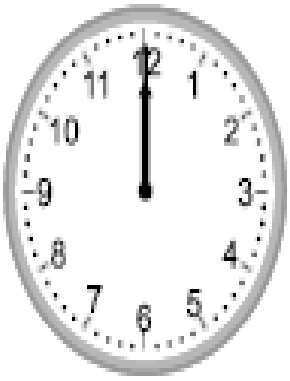

2.

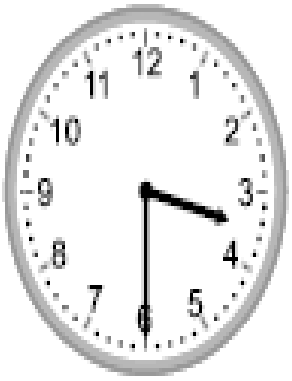

3.

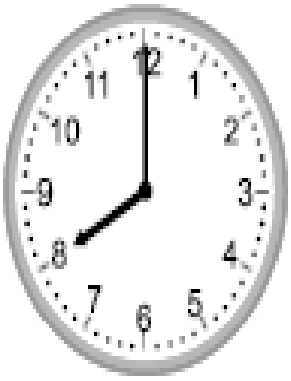

4.

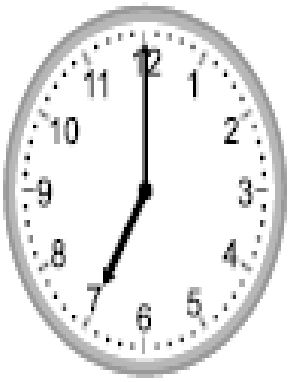

5.

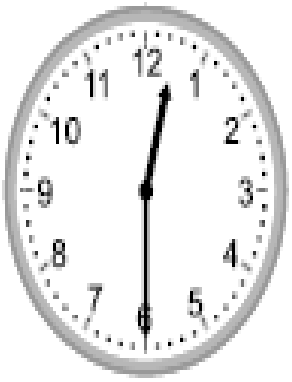

6.

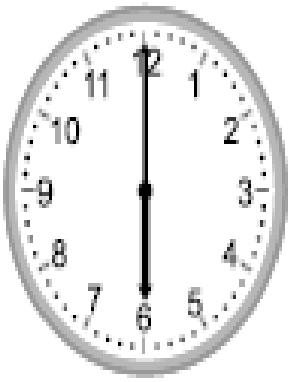

7.

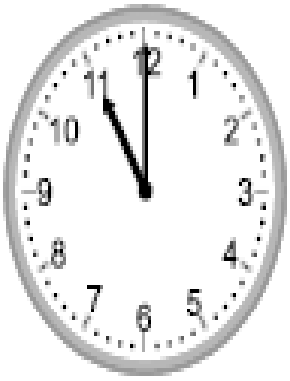

8.

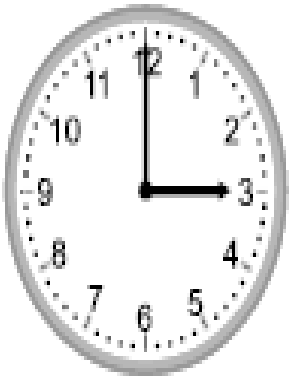

9.

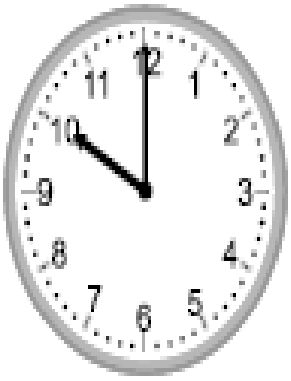

Draw the time shown on each clock.

1.

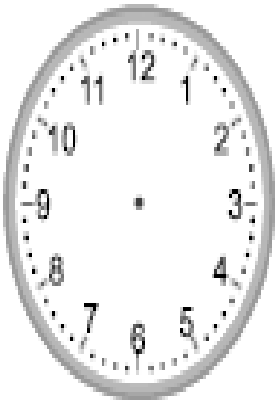

4:00

2.

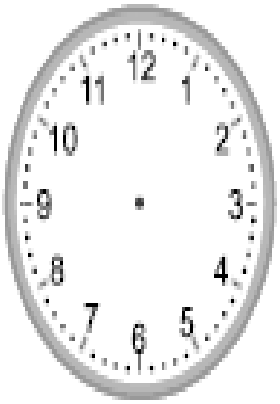

3:00

3.

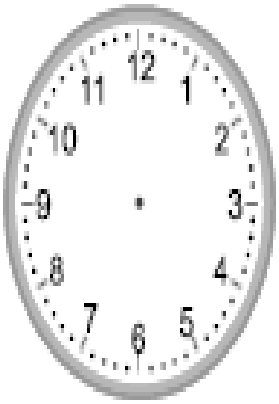

9:00

4.

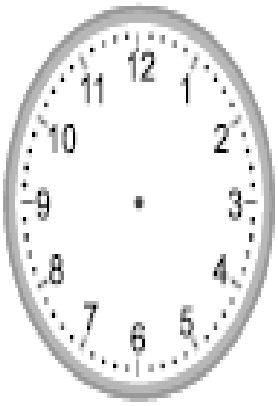

2:00

5.

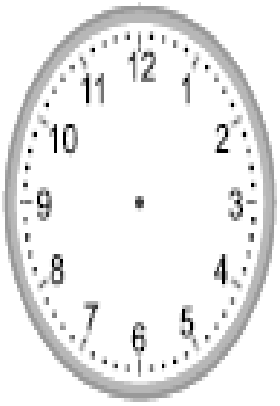

12:00

6.

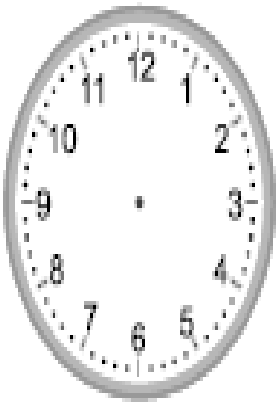

7:00

7.

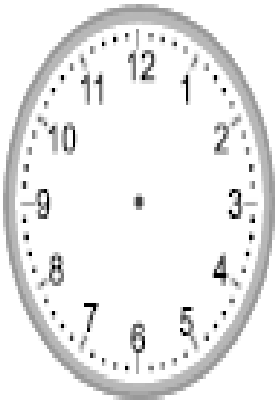

6:00

8.

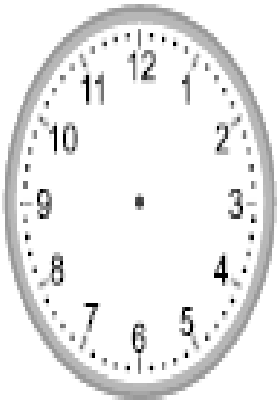

11:00

9.

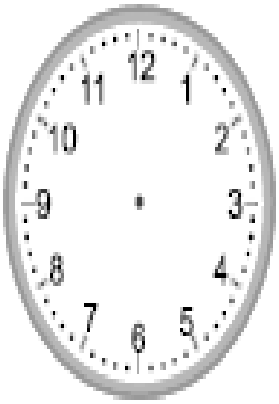

8:00

Write the time below each clock.

1.

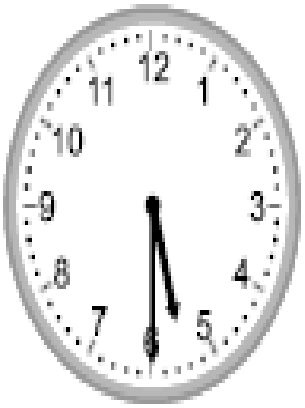

2.

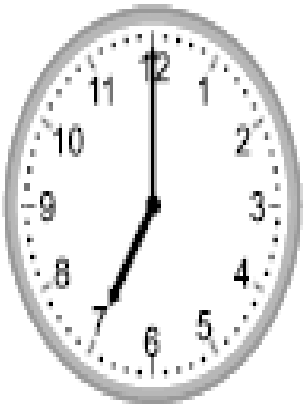

3.

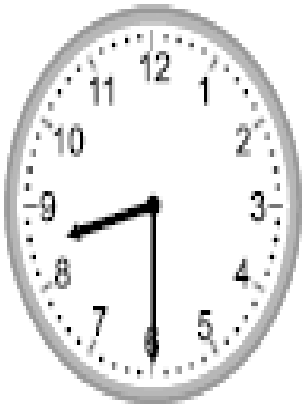

4.

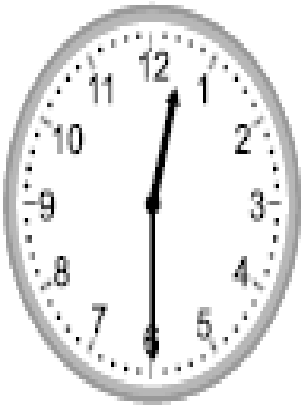

5.

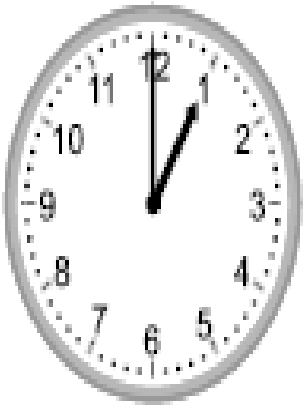

6.

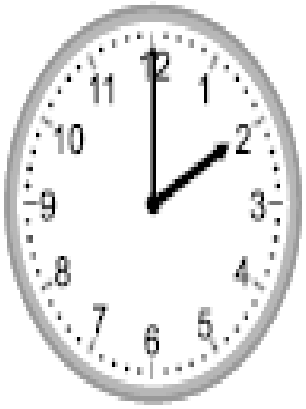

7.

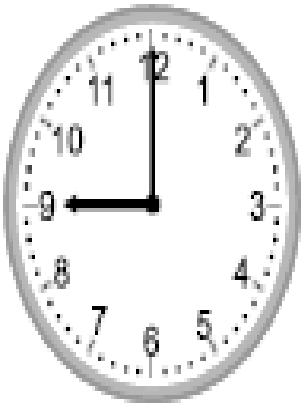

8.

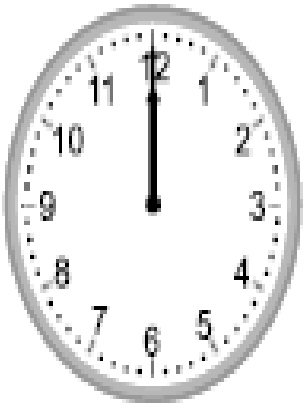

9.

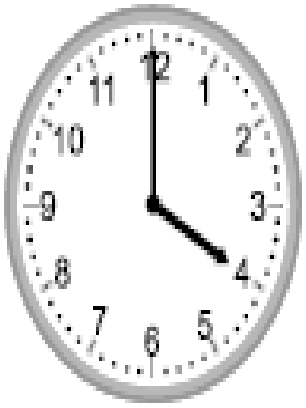

Write the time below each clock.

1.

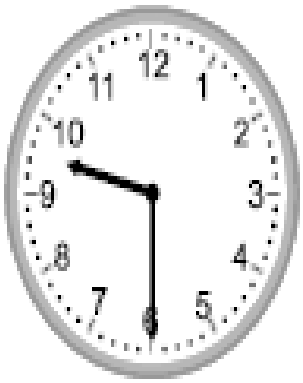

2.

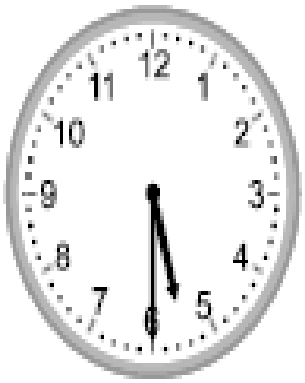

3.

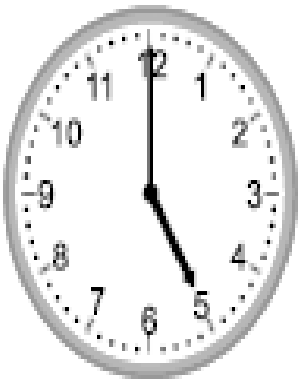

4.

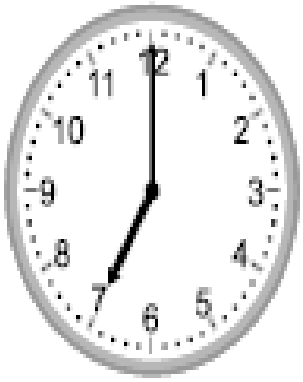

5.

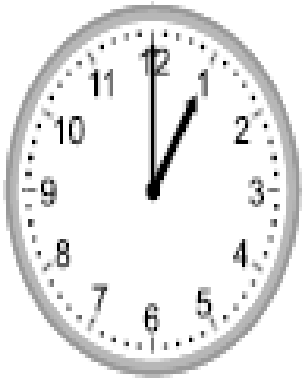

6.

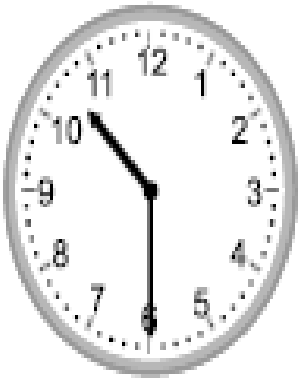

7.

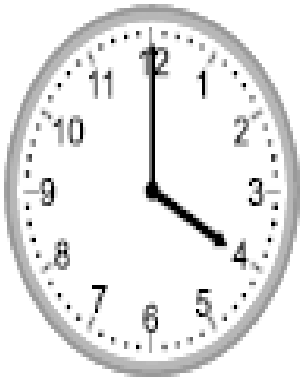

8.

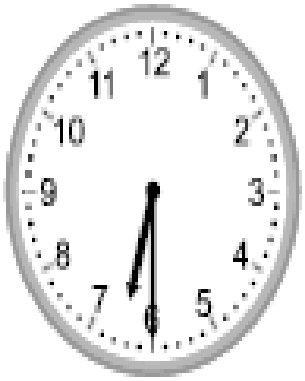

9.

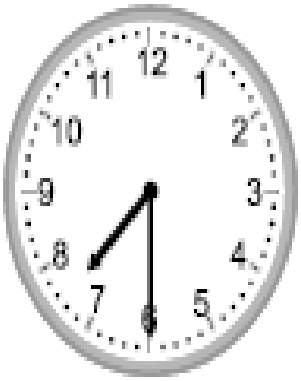

Draw the time shown on each clock.

1.

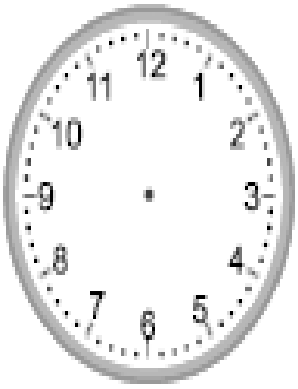

11:00

2.

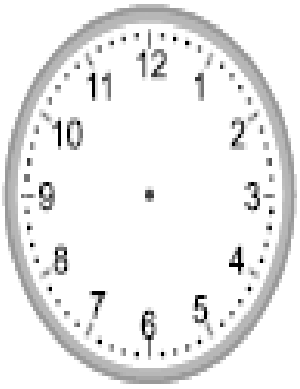

1:00

3.

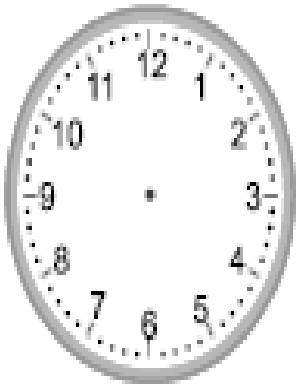

5:00

4.

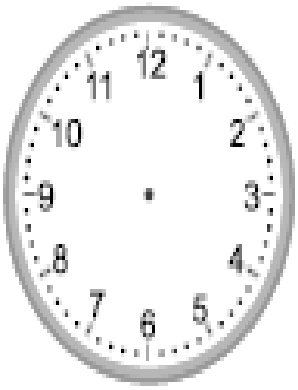

6:00

5.

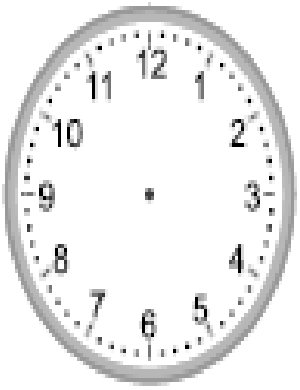

12:00

6.

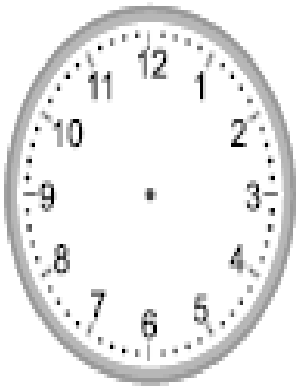

2:00

7.

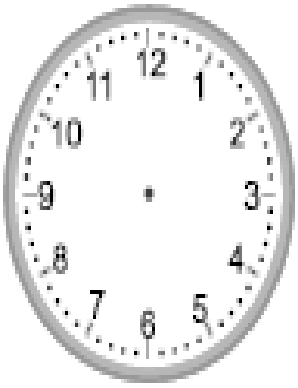

3:00

8.

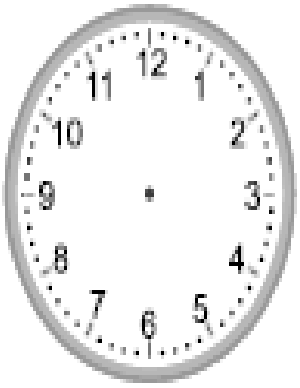

8:00

9.

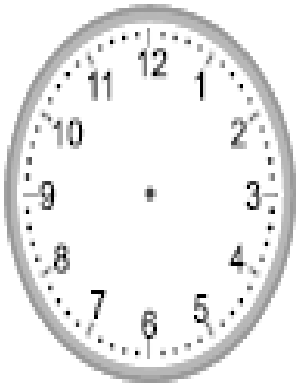

9:00

Write the time below each clock.

1.

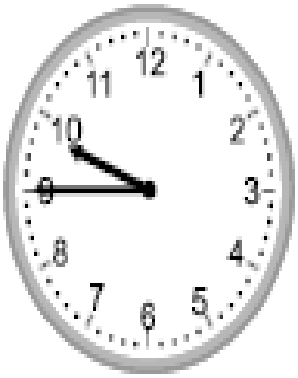

2.

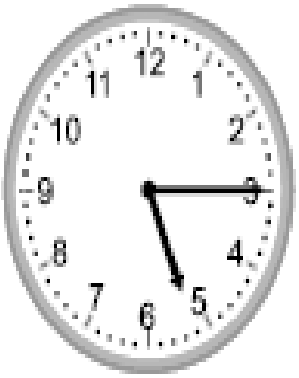

3.

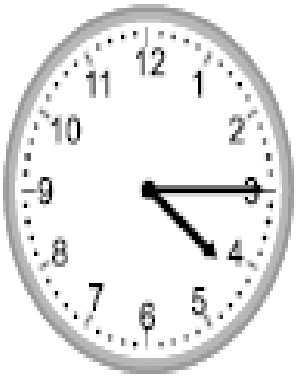

4.

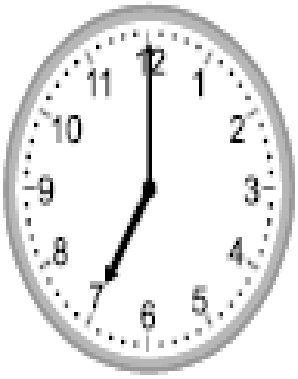

5.

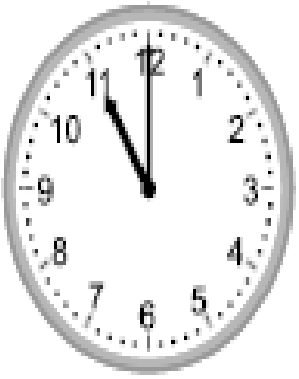

6.

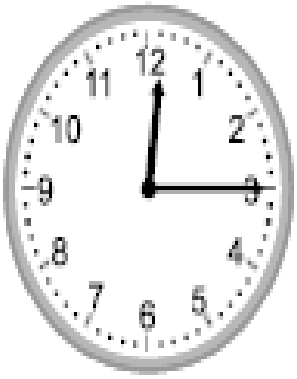

7.

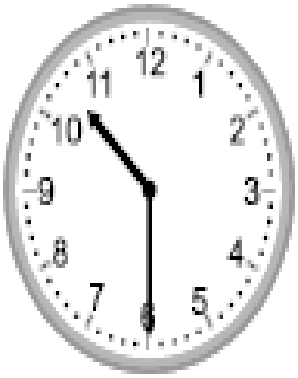

8.

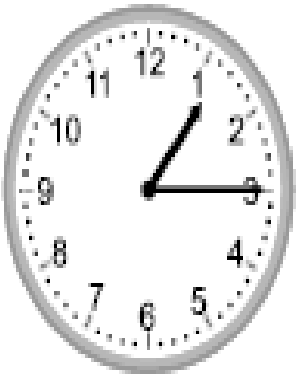

9.

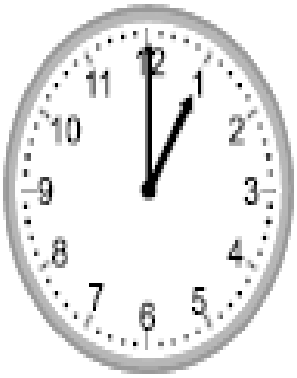

Write the time below each clock.

1.

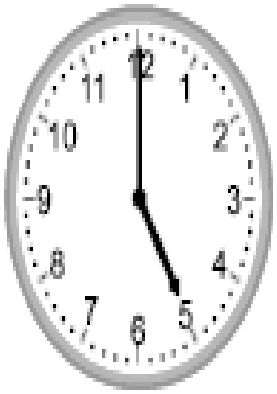

2.

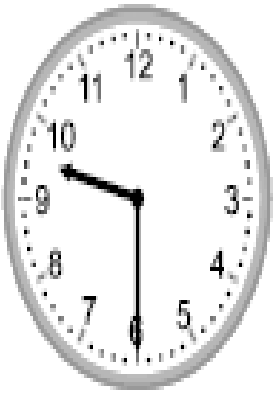

3.

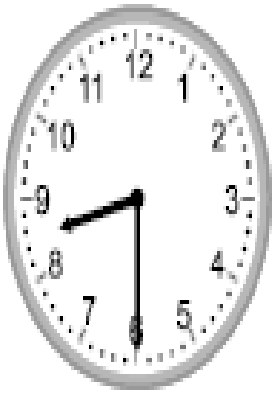

4.

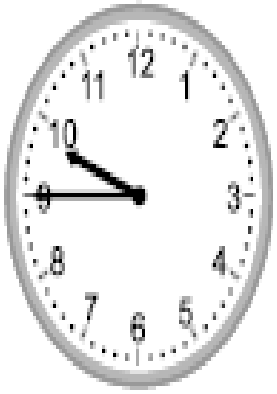

5.

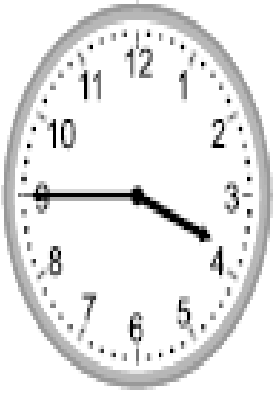

6.

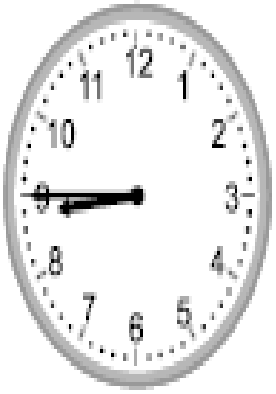

7.

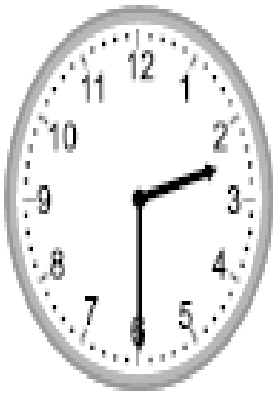

8.

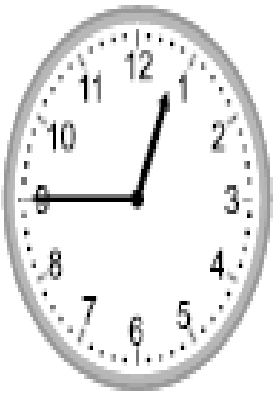

9.

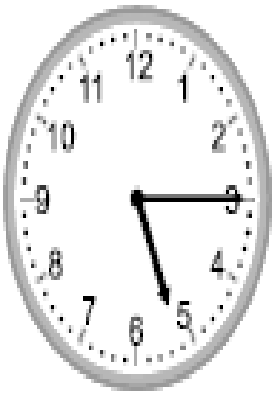

Write the time below each clock.

1.

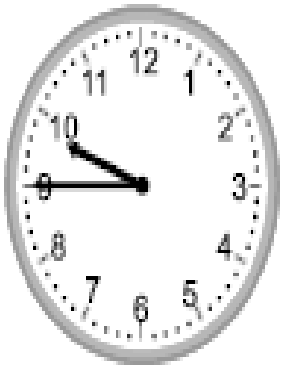

2.

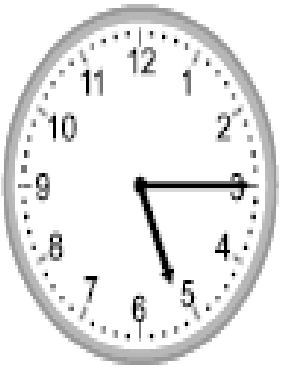

3.

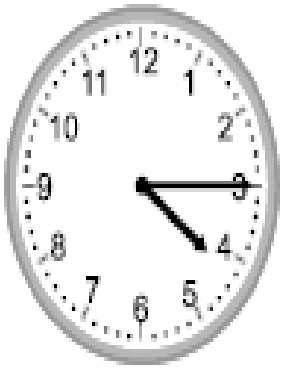

4.

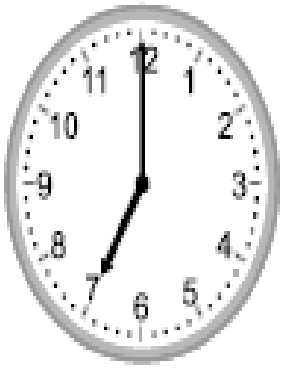

5.

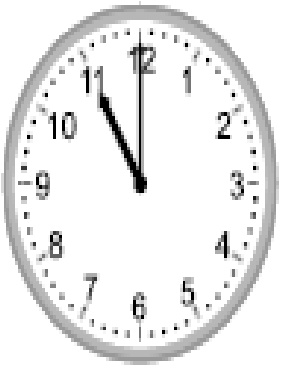

6.

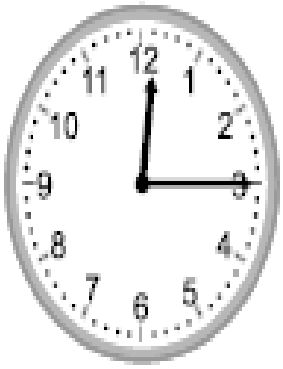

7.

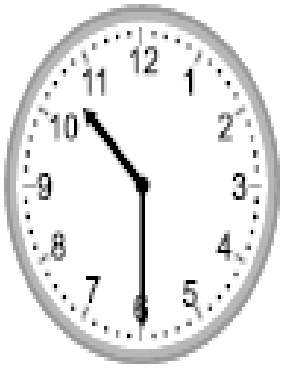

8.

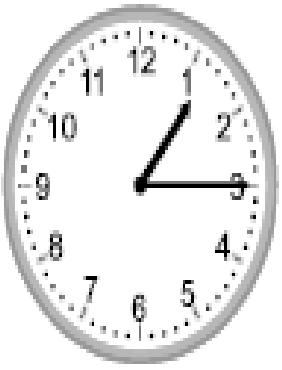

9.

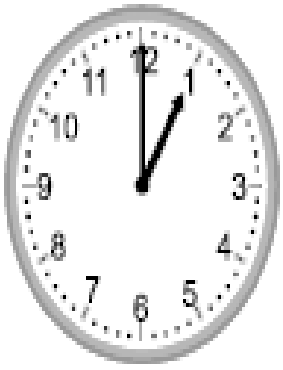

Draw the time shown on each clock.

1.

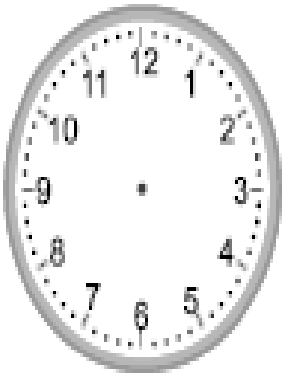

5:00

2.

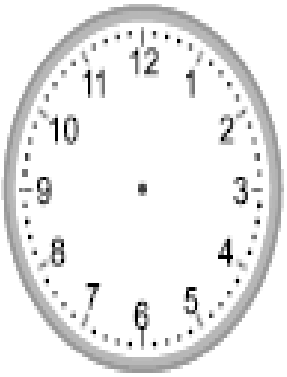

3:00

3.

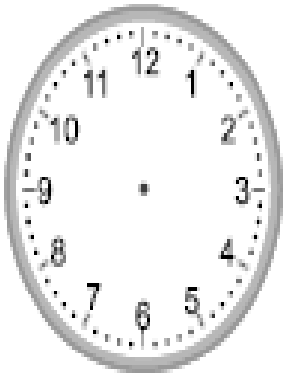

7:00

4.

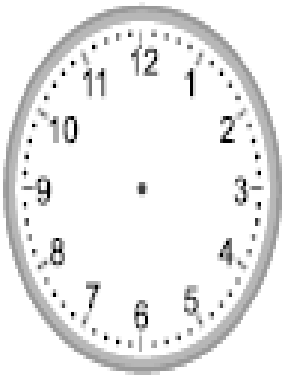

10:00

5.

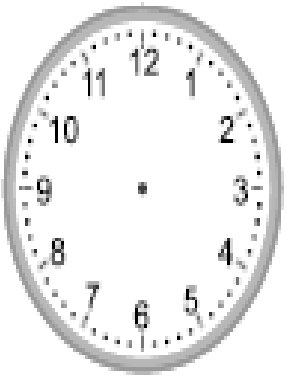

2:00

6.

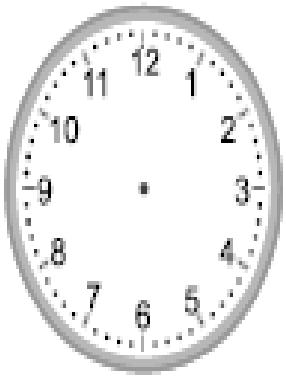

9:00

7.

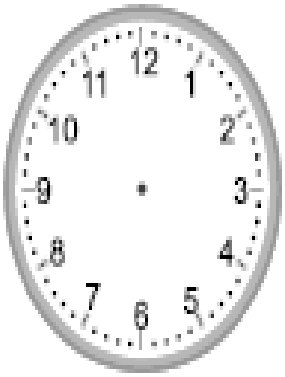

11:00

8.

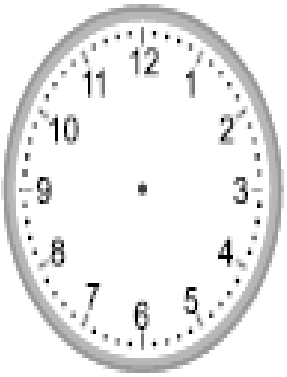

6:00

9.

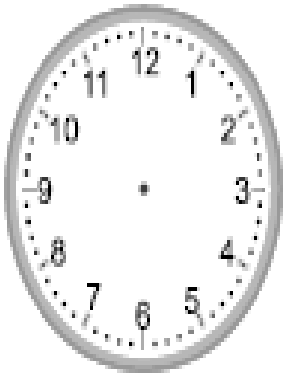

1:00

Write the time below each clock.

1.

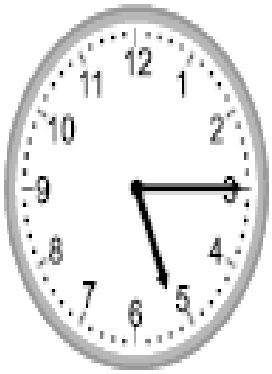

2.

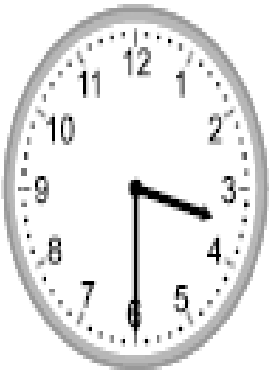

3.

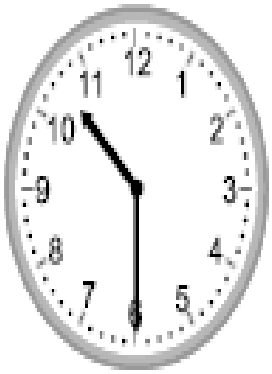

4.

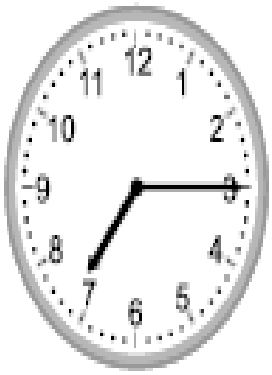

5.

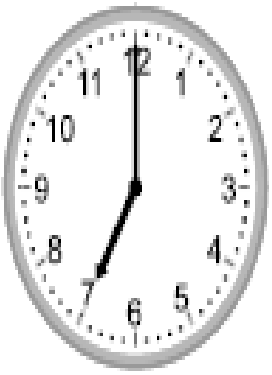

6.

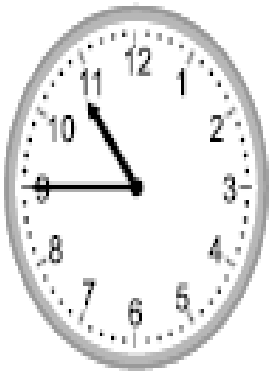

7.

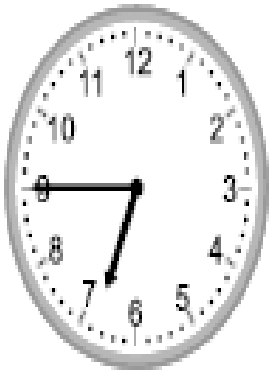

8.

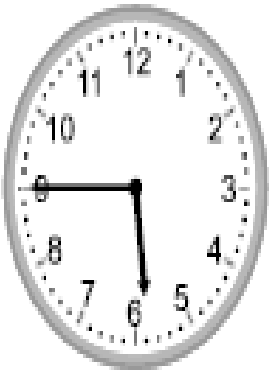

9.

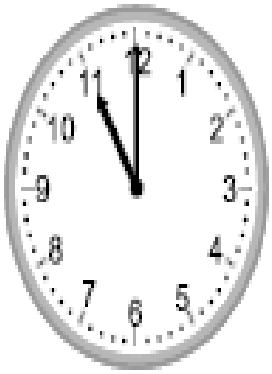

Write the time below each clock.

1.

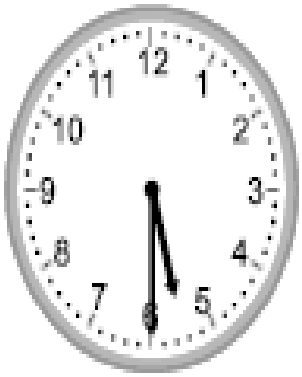

2.

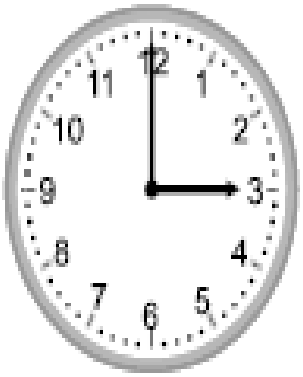

3.

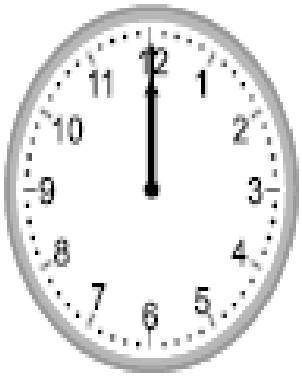

4.

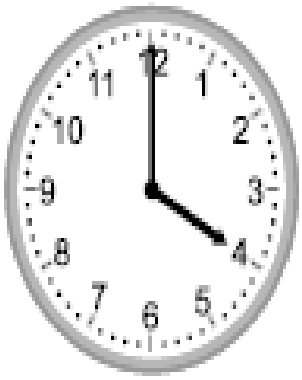

5.

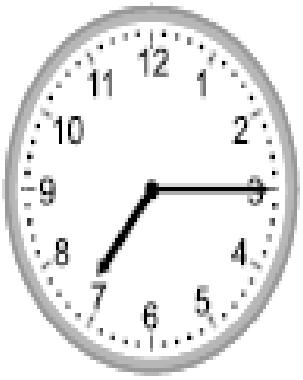

6.

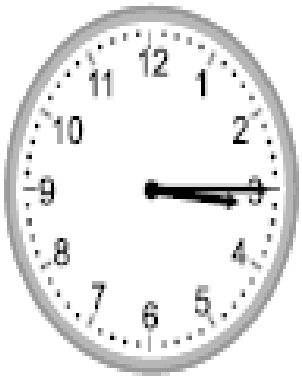

7.

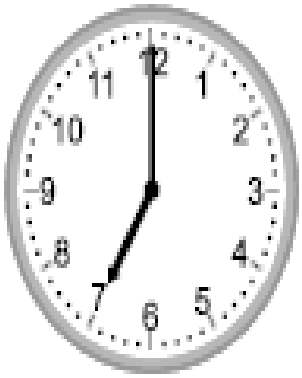

8.

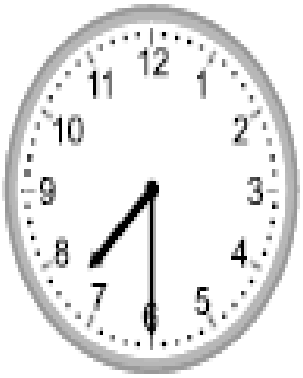

9.

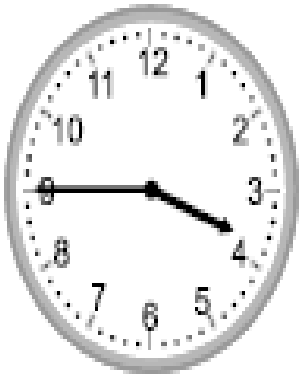

Write the time below each clock.

1.

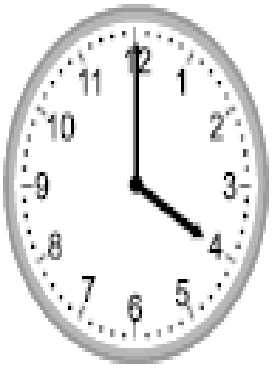

2.

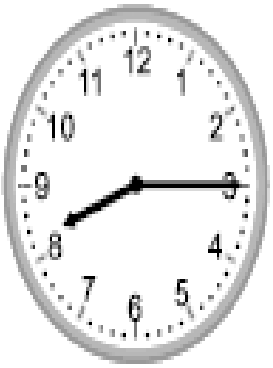

3.

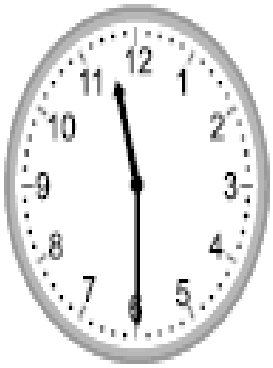

4.

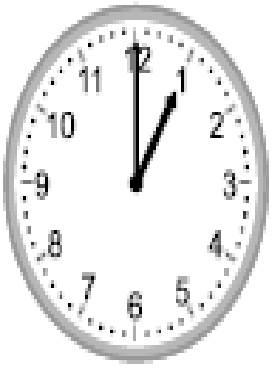

5.

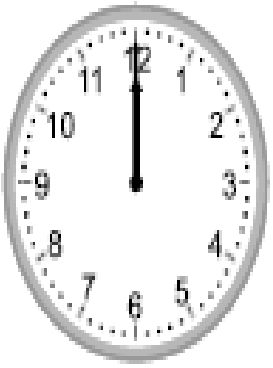

6.

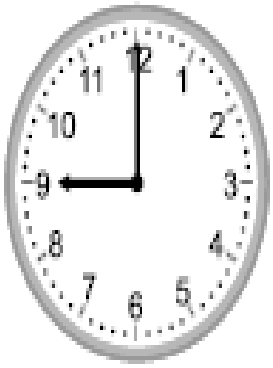

7.

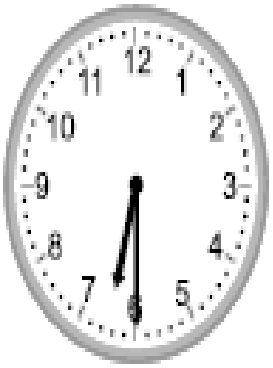

8.

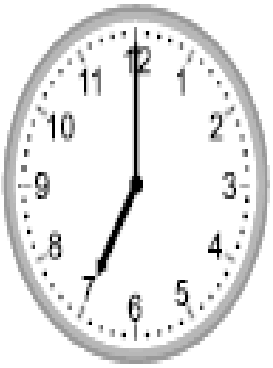

9.

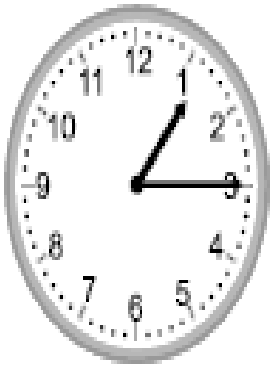

Write the time below each clock.

1.

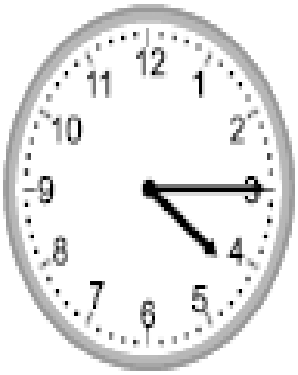

2.

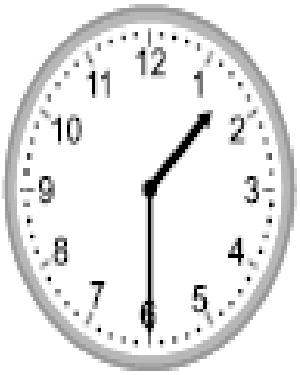

3.

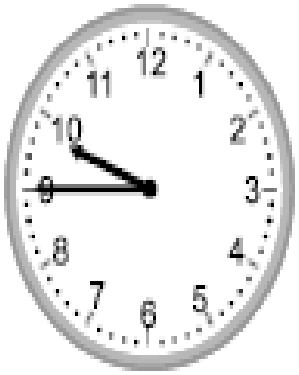

4.

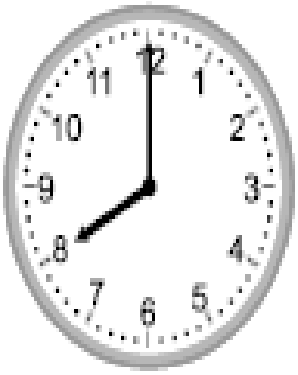

5.

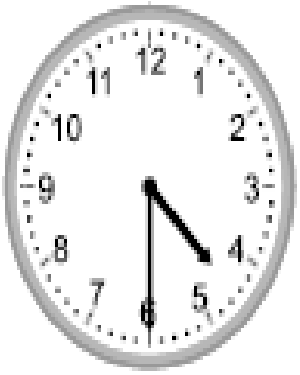

6.

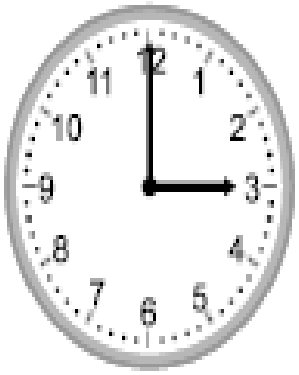

7.

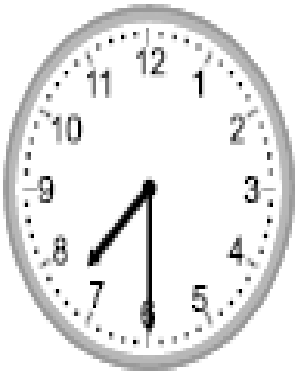

8.

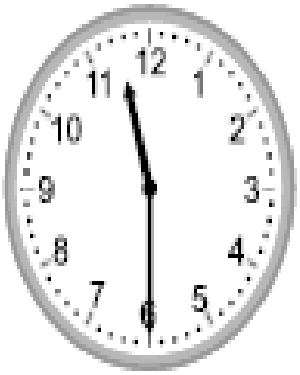

9.

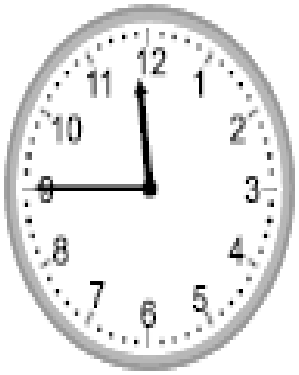

Write the time below each clock.

1.

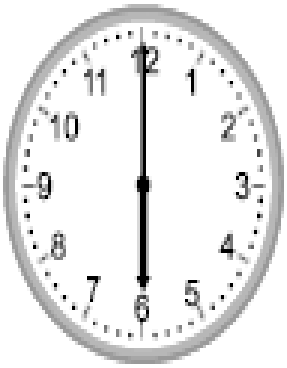

2.

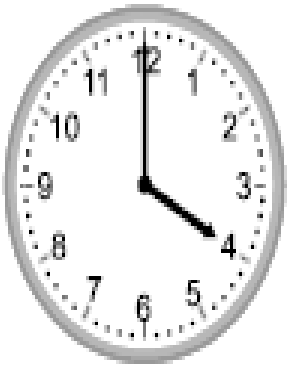

3.

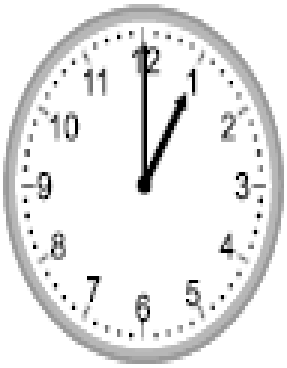

4.

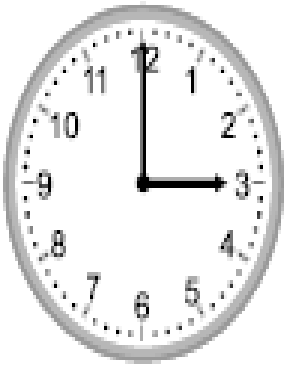

5.

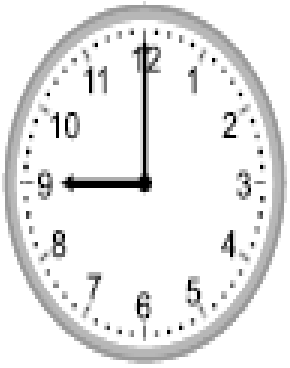

6.

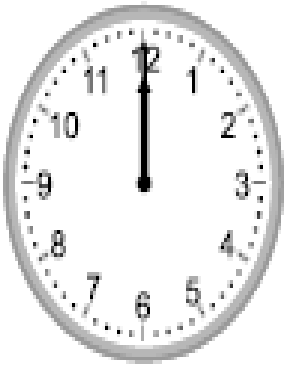

7.

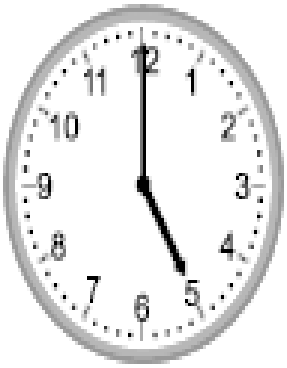

8.

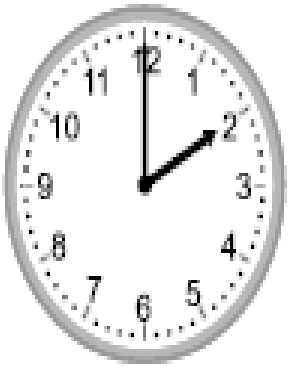

9.

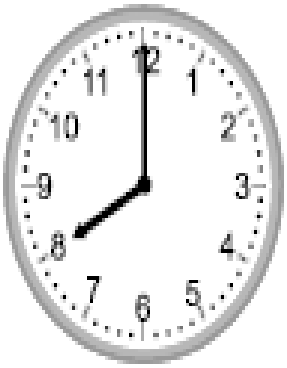

Draw the time shown on each clock.

1.

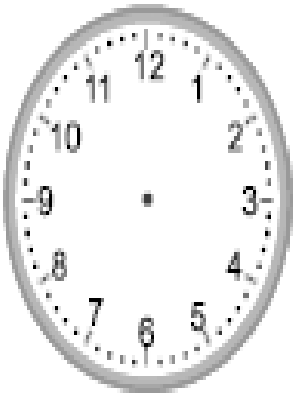

6:00

2.

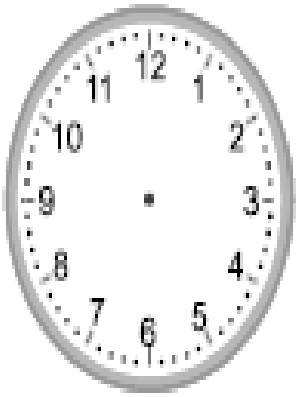

1:00

3.

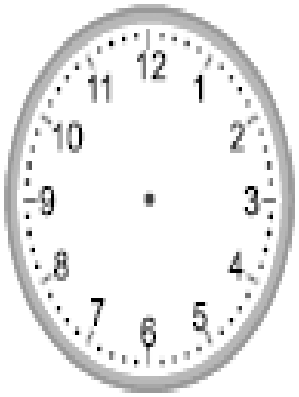

10:00

4.

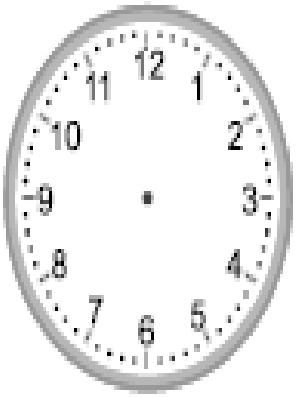

5:00

5.

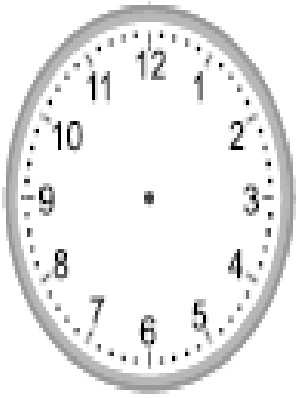

4:00

6.

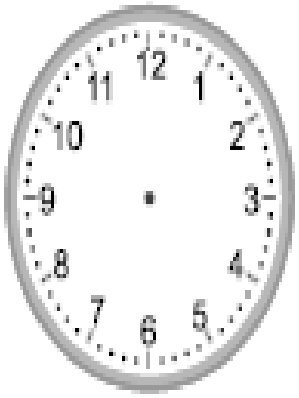

7:00

7.

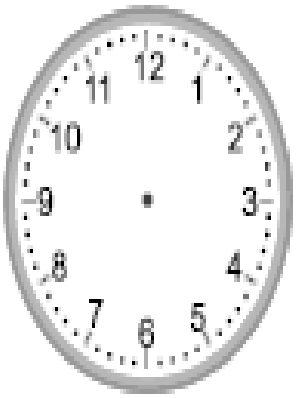

12:00

8.

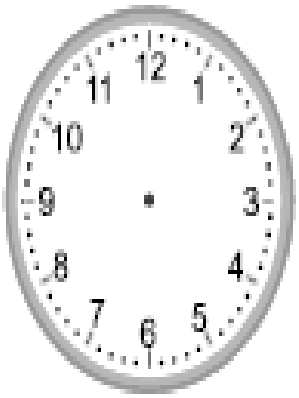

2:00

9.

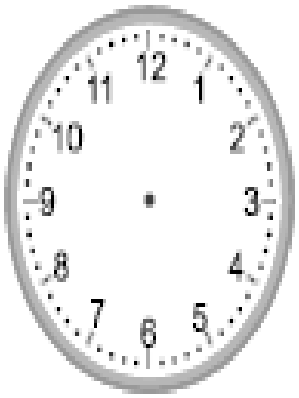

11:00

Write the time below each clock.

1.

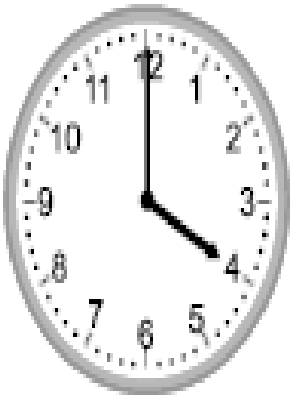

2.

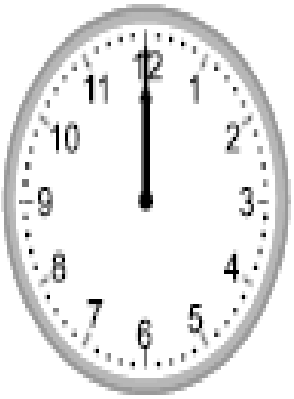

3.

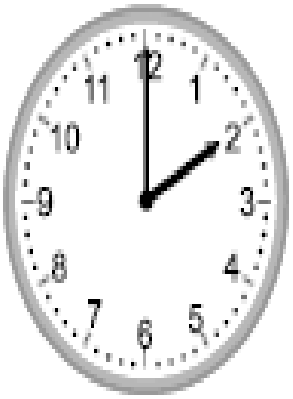

4.

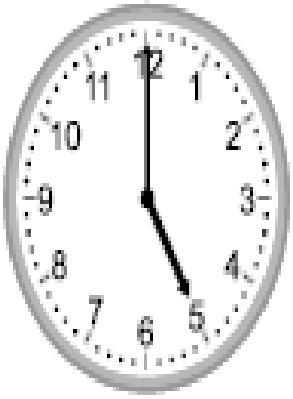

5.

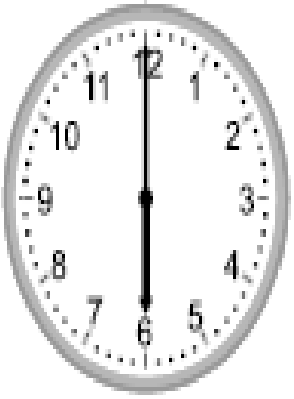

6.

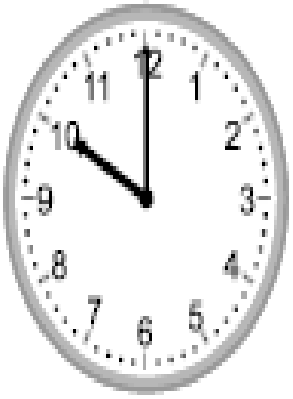

7.

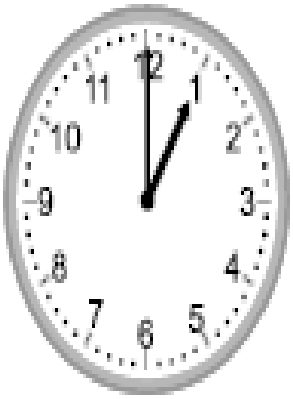

8.

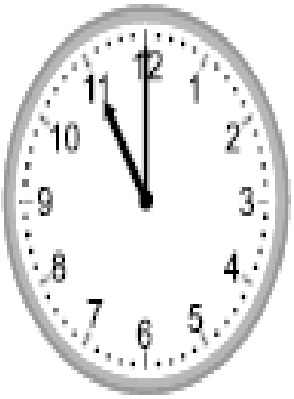

9.

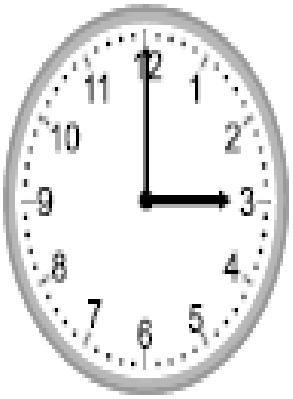

Write the time below each clock.

1.

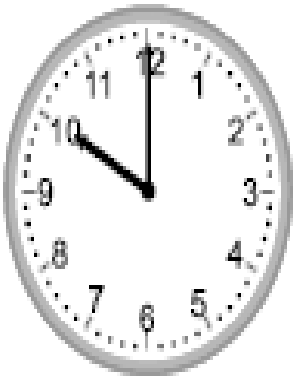

2.

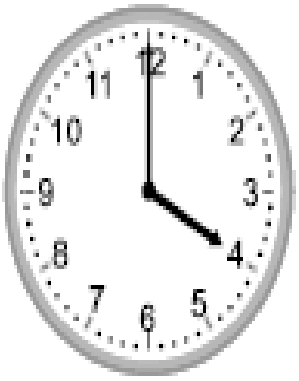

3.

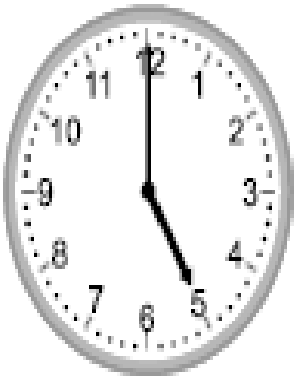

4.

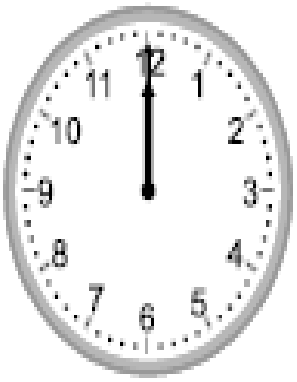

5.

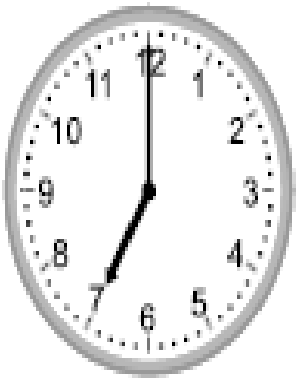

6.

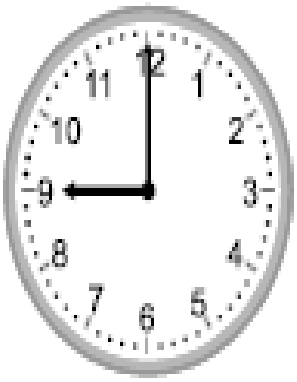

7.

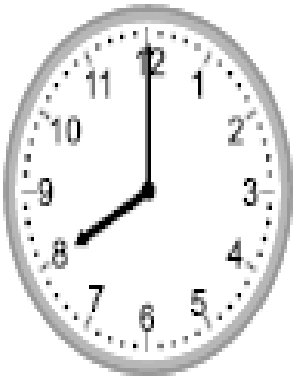

8.

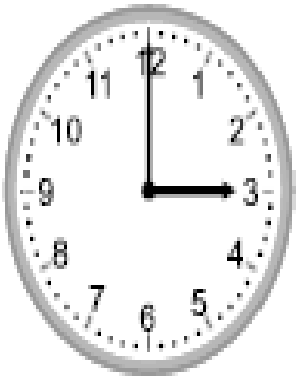

9.

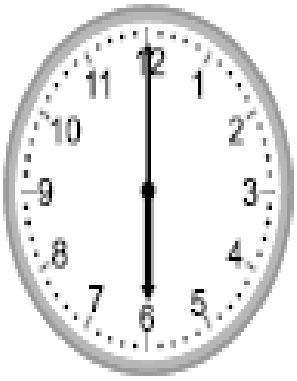

Write the time below each clock.

1.

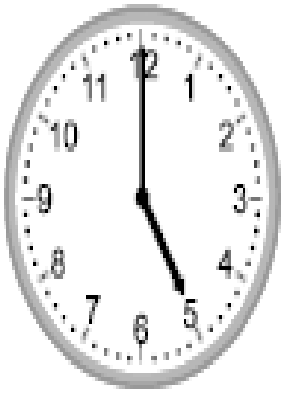

2.

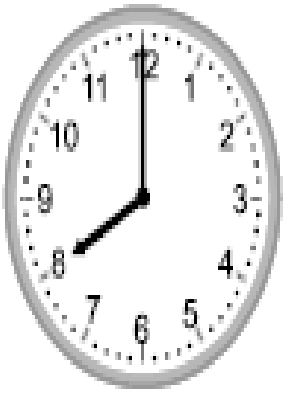

3.

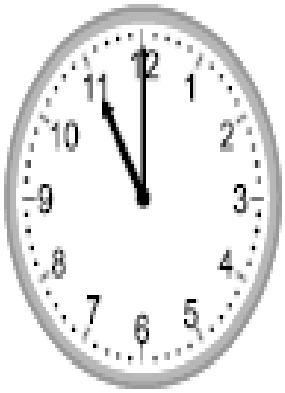

4.

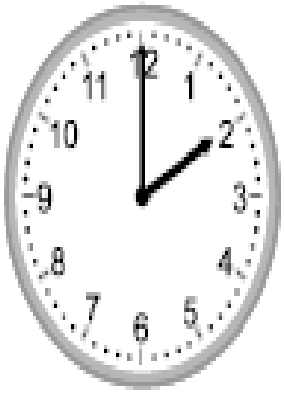

5.

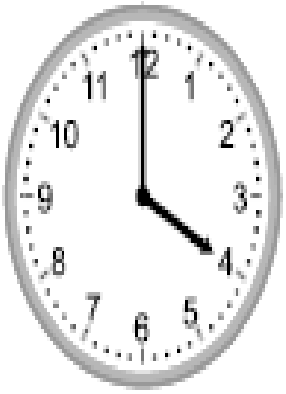

6.

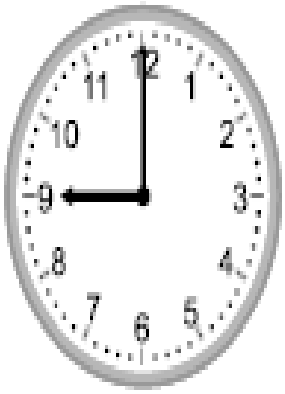

7.

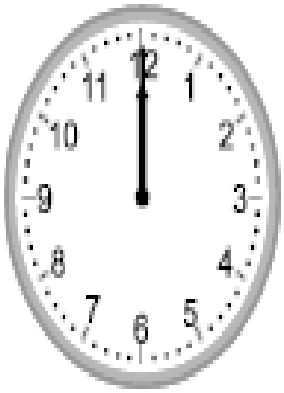

8.

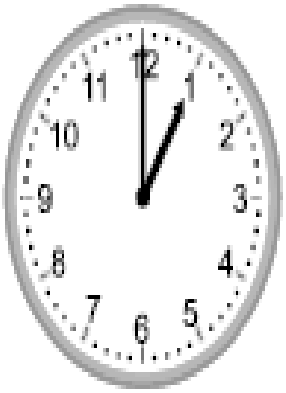

9.

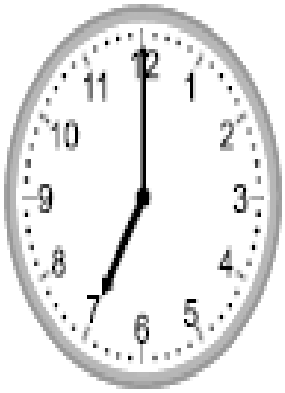

Write the time below each clock.

1.

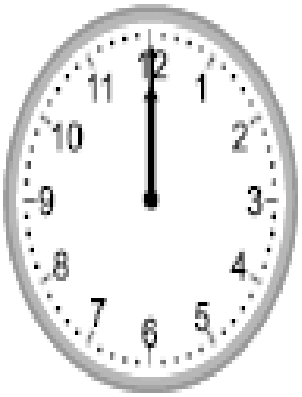

2.

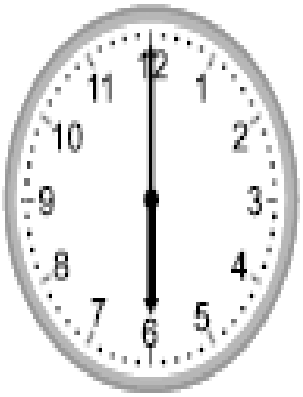

3.

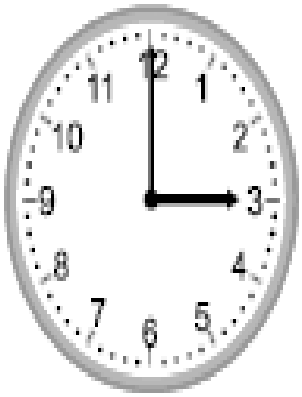

4.

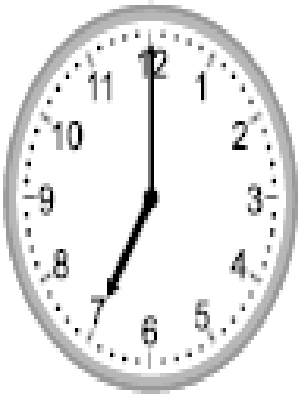

5.

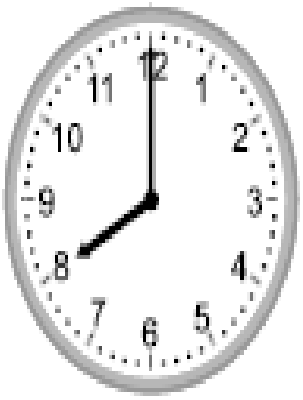

6.

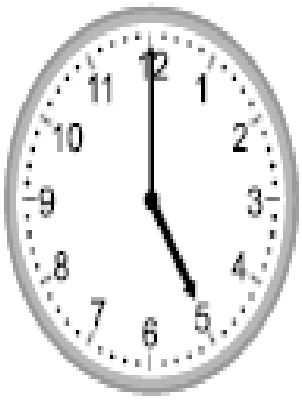

7.

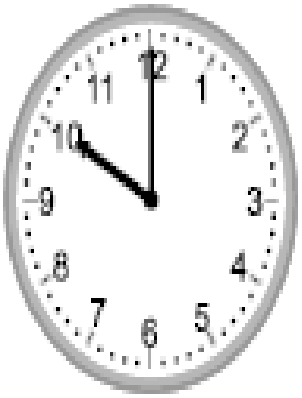

8.

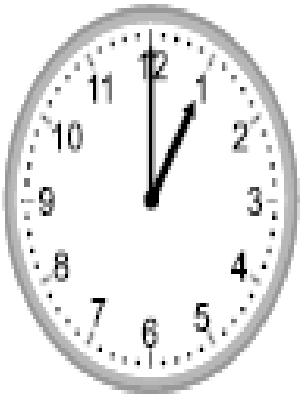

9.

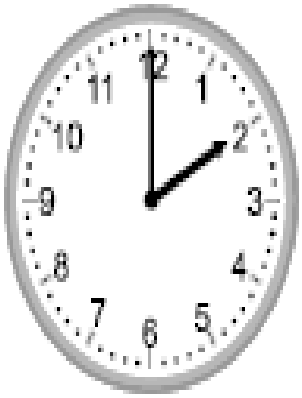

Write the time below each clock.

1.

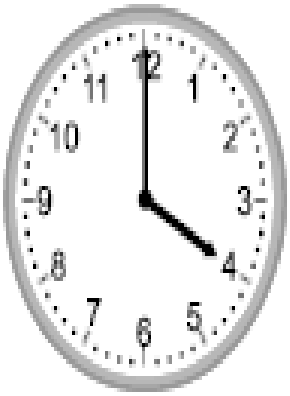

2.

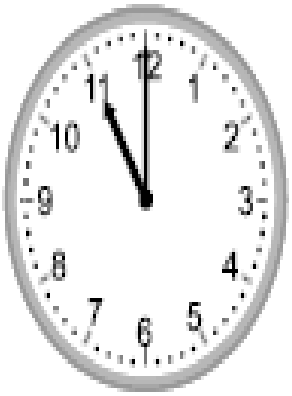

3.

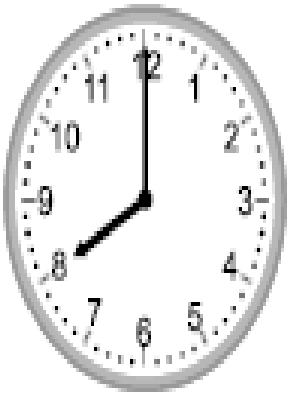

4.

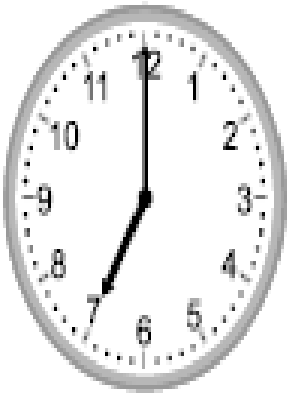

5.

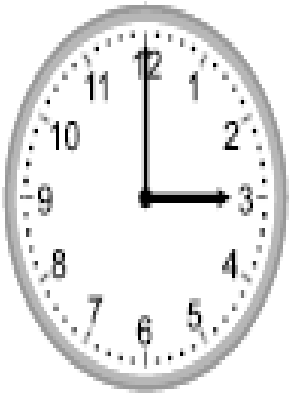

6.

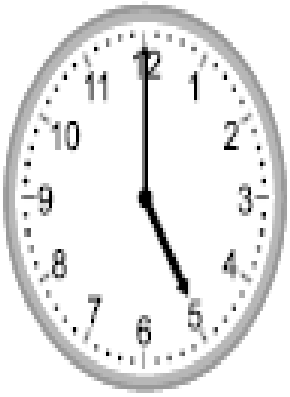

7.

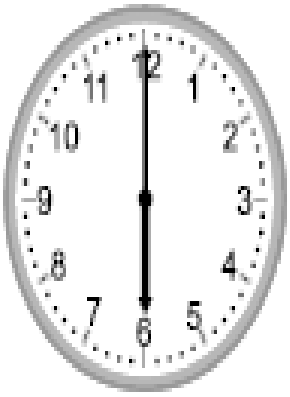

8.

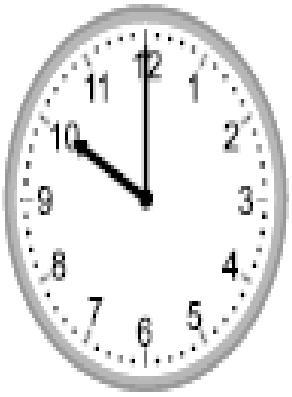

9.

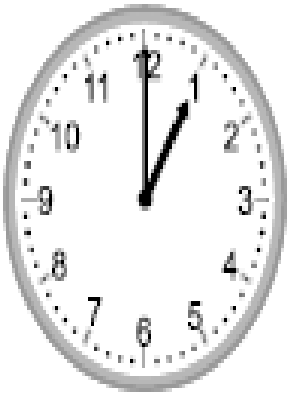

Draw the time shown on each clock.

1.

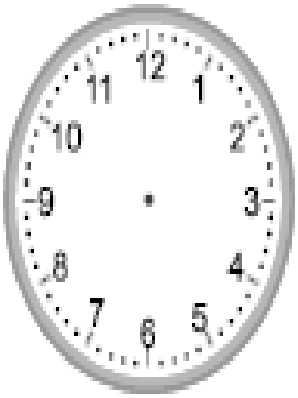

8:00

2.

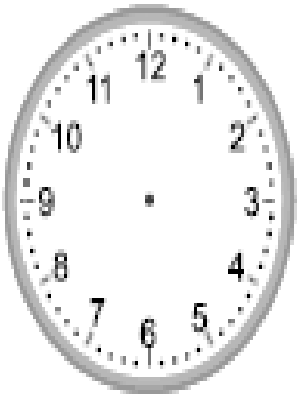

2:00

3.

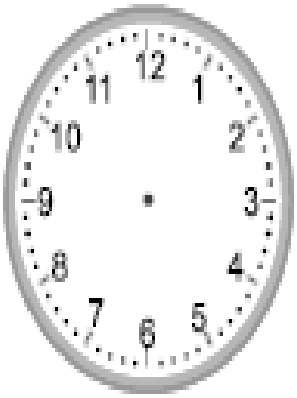

3:00

4.

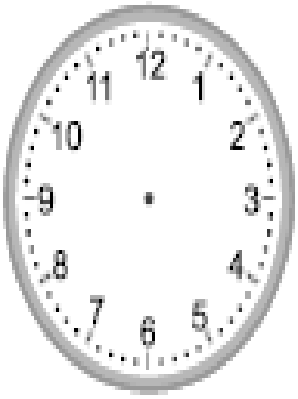

12:00

5.

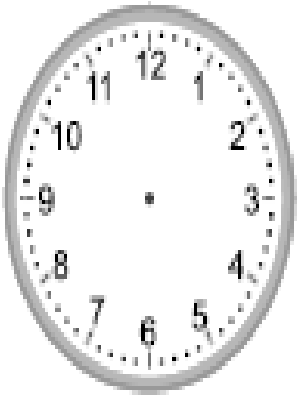

10:00

6.

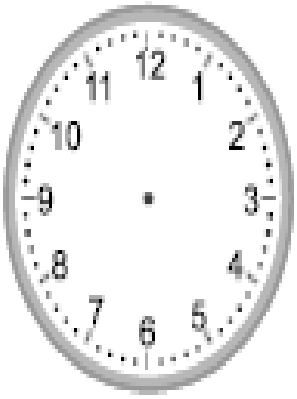

11:00

7.

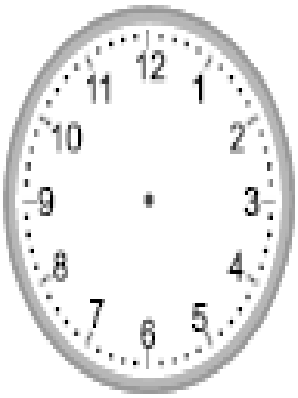

7:00

8.

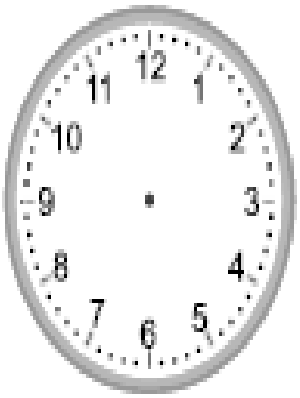

4:00

9.

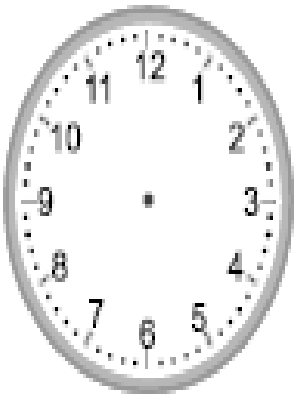

9:00

6.اختاري الساعة الرقمية

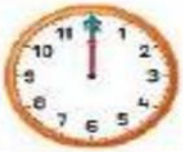

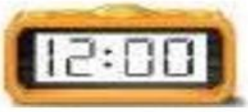

7. أختاري الساعة التناظرية

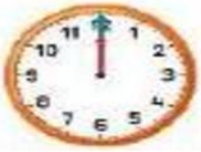

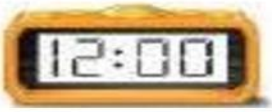

8.أي الساعة تظهر الساعة 9 ونصف

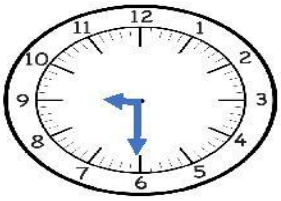

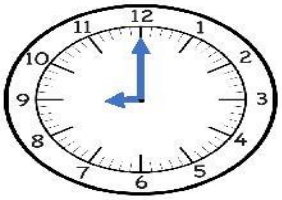

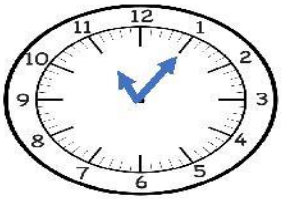

9. أي ساعة تظهر الساعة الخامسة

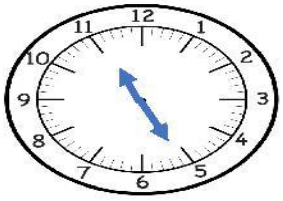

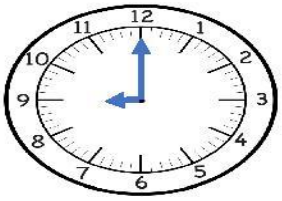

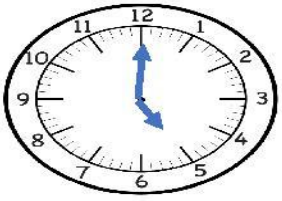

10. يقف عقرب الساعات بين 6 و 5. وعقرب الدقائق يقف على 8 .فأي ساعة تمثلها؟

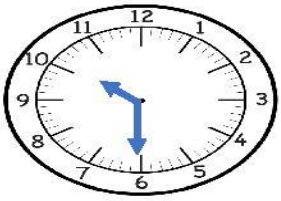

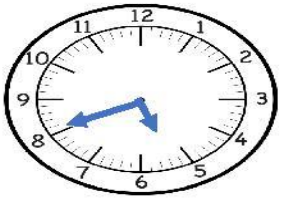

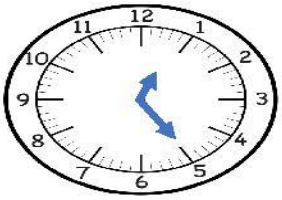

(ب).أرسمي عقرب الدقائق لعرض الوقت.وأكتبي الوقت على الساعة الرقمية.

(1)

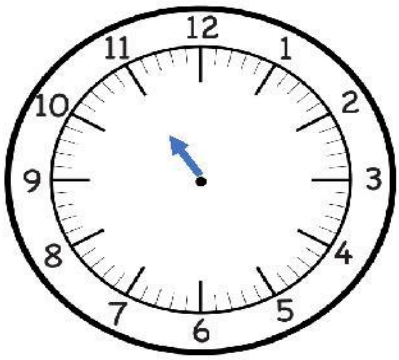

11:30

:

(2)

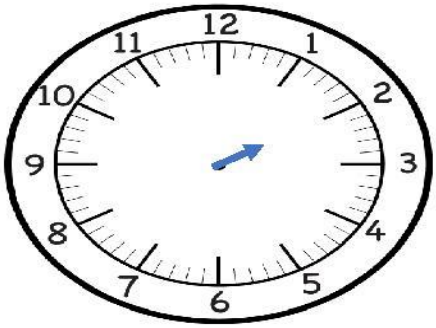

الثانية ونصف

:

(3) 4:00

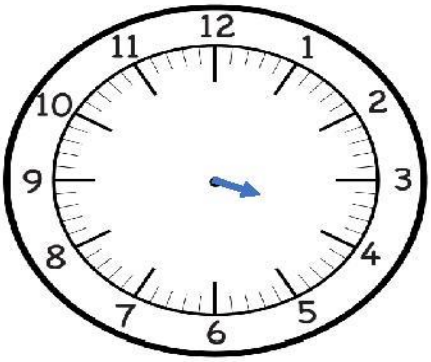

:

(4)

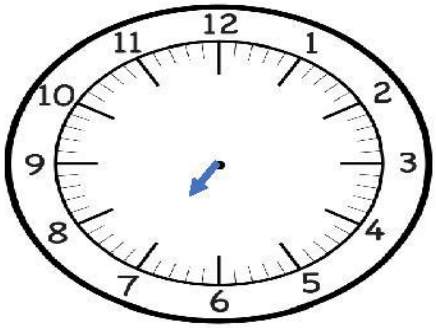

السابعة

:

(أ). أذكري الوقت الموضح.وأكتبي الوقت على الساعة الرقمية.

(1)

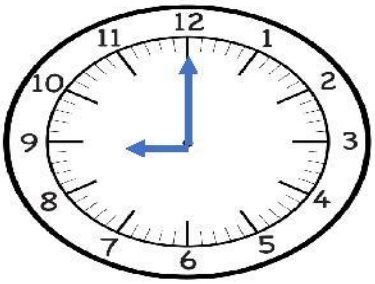

الساعة _____

(2)

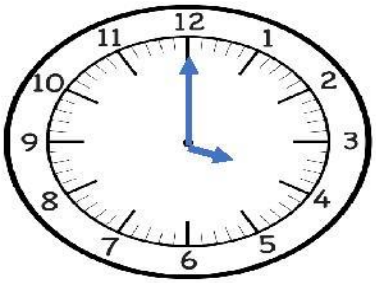

:

(3)

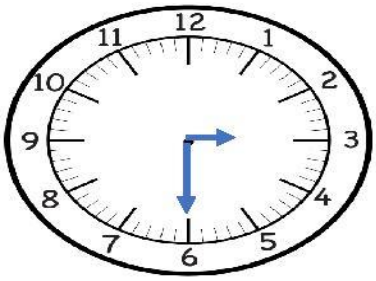

_____و النصف

(4)

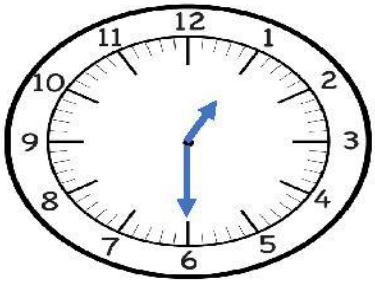

:

(5)

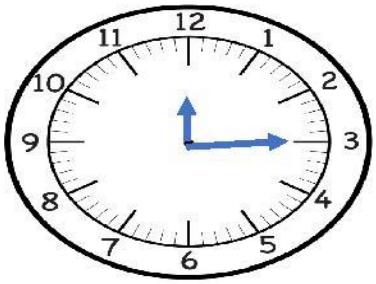

:

(6)

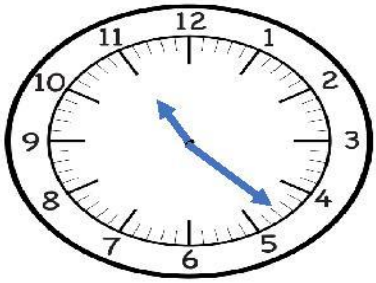

: