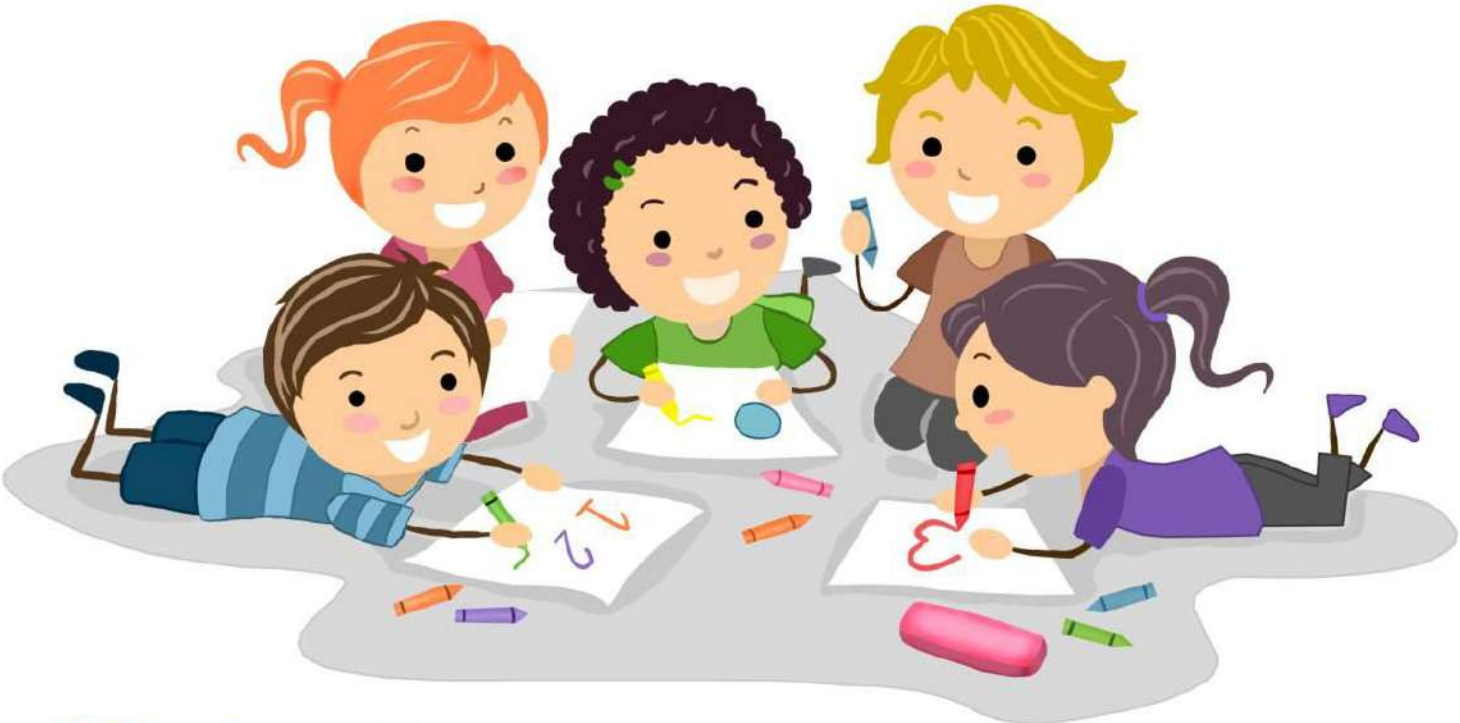

علمني بعلمك

أ. أحمد شعبان

KG 2

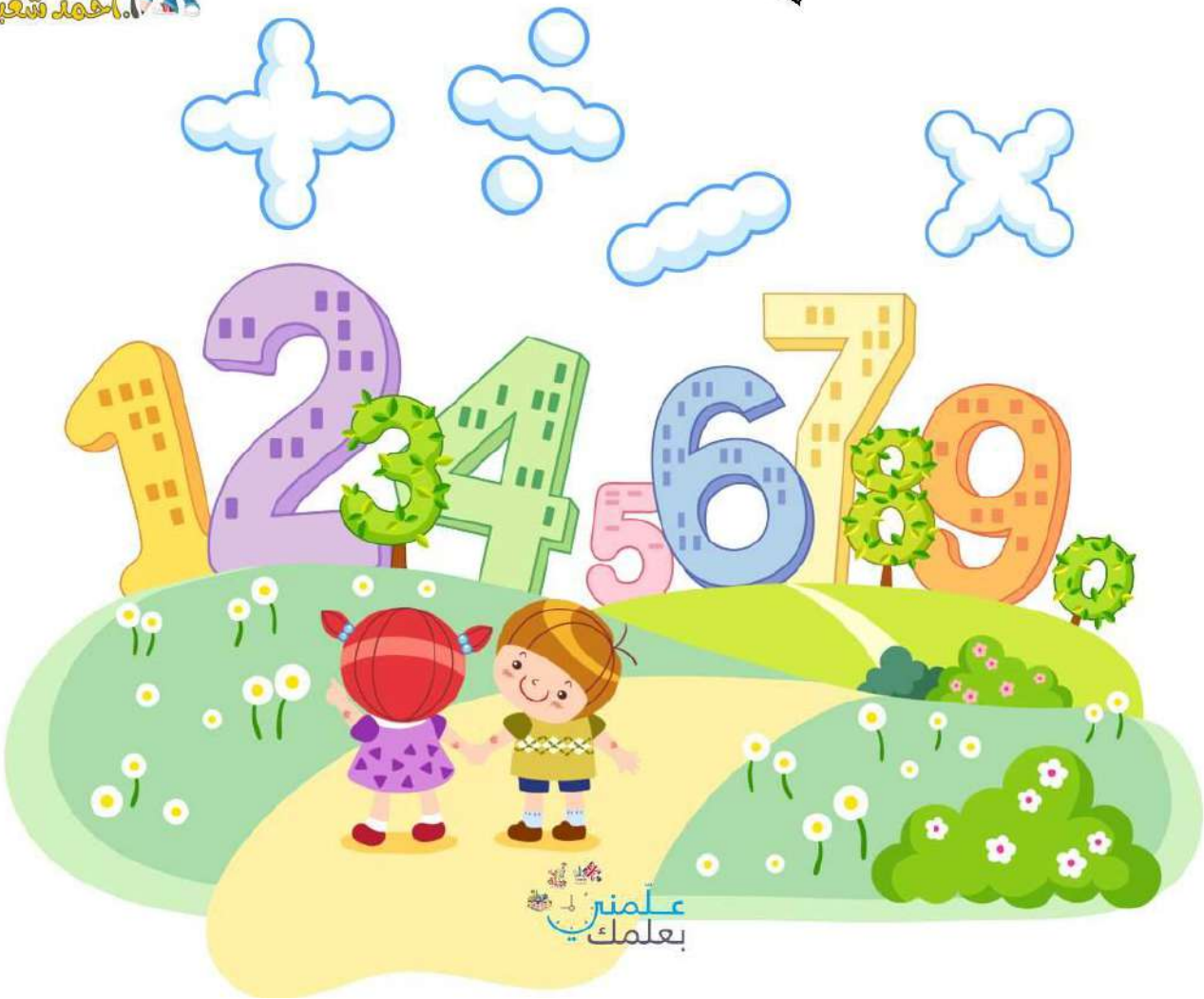

Let's sing a song

One, Two,
I love my red shoe.

Three, Four,
Don't keep at the door.

Five, Six,
Let's play some tricks.

Seven, Eight,
I hold them tight.

Nine, Ten
Bring the shoe again.

علّمني بعلمك

Spot the two similar pictures and Colour them.

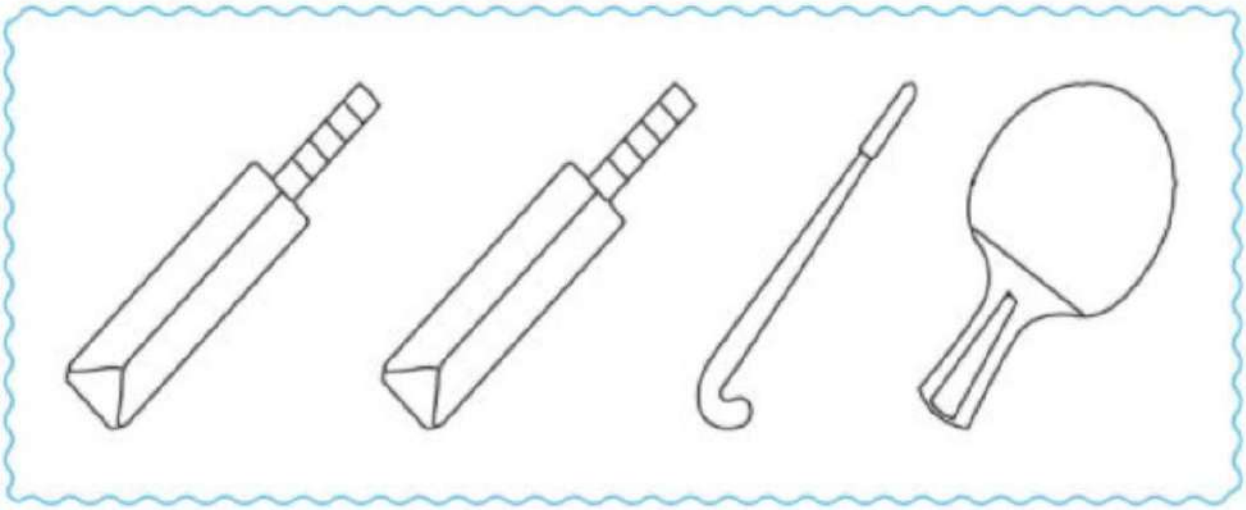

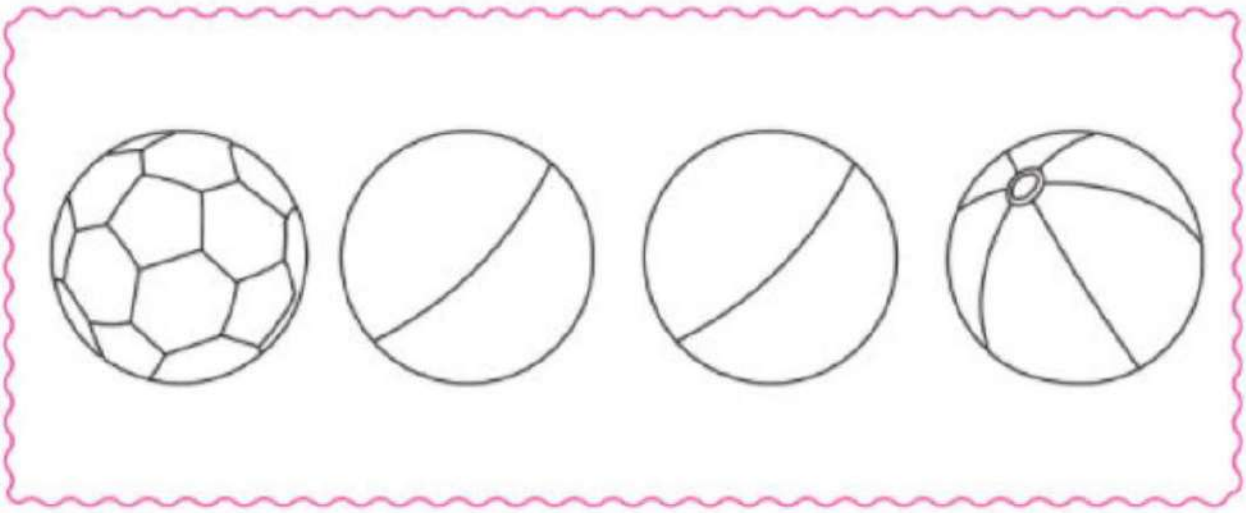

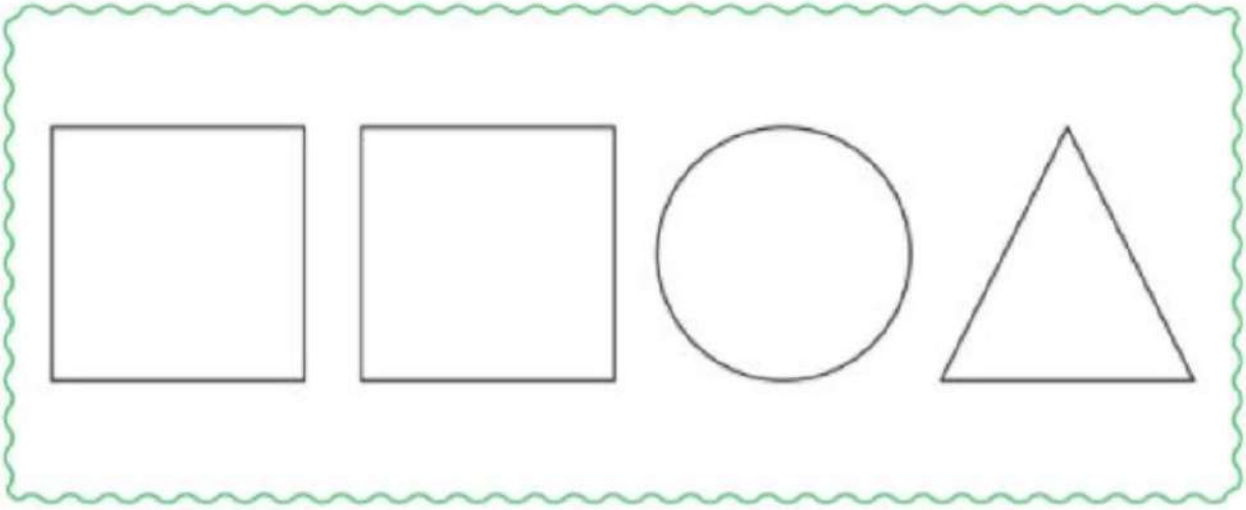

Date | Homework | Classwork

Fun Puzzle

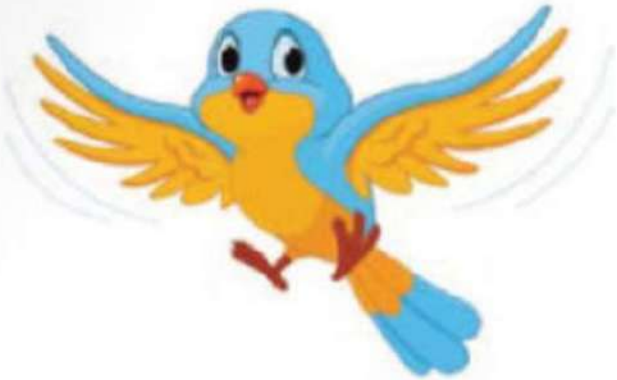

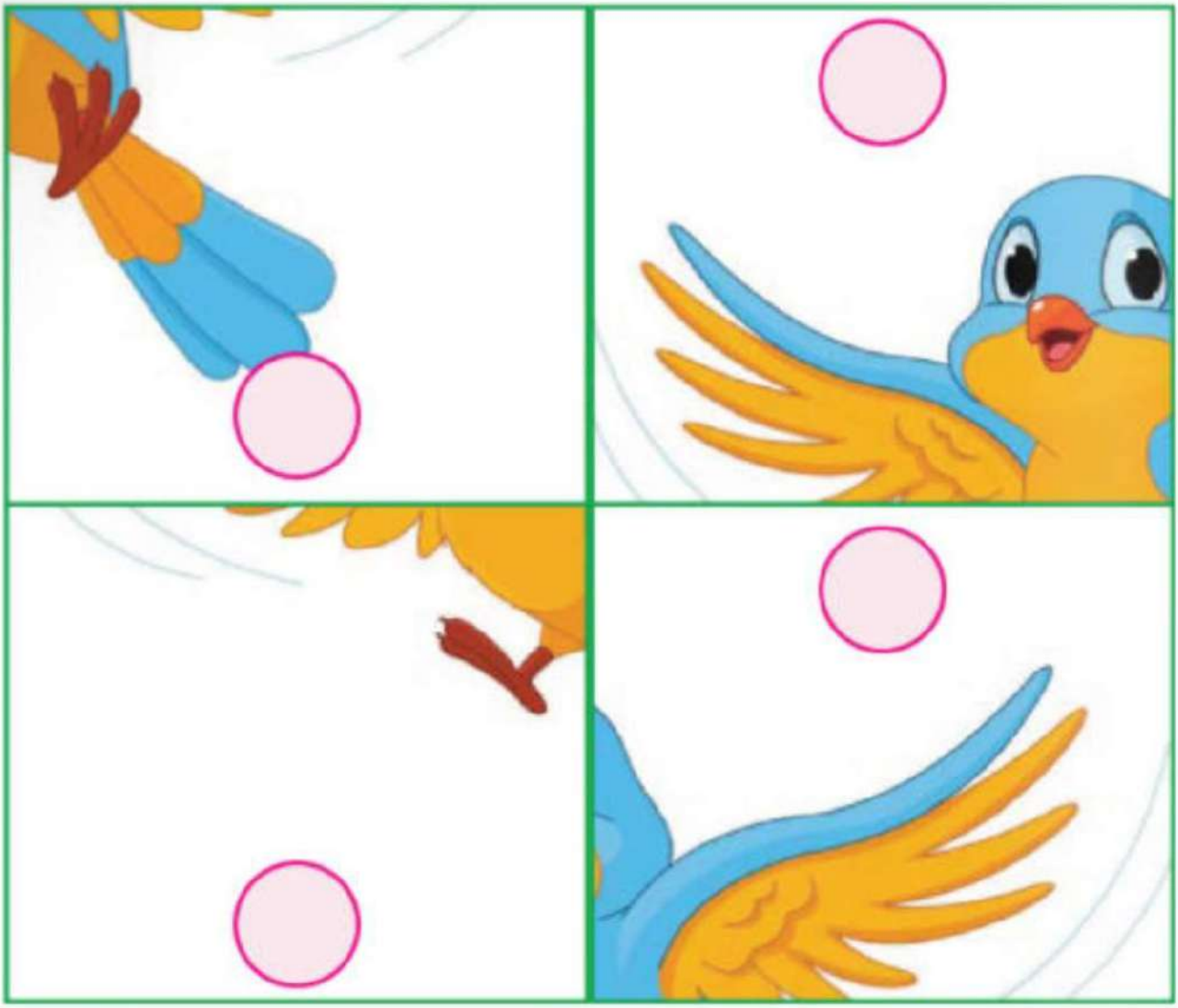

Number the pieces in the correct order to complete the picture of a bird.

Date		Homework		Classwork	

علّمني بعلمك

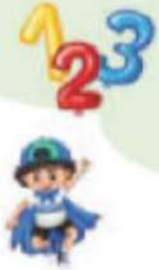

My Family

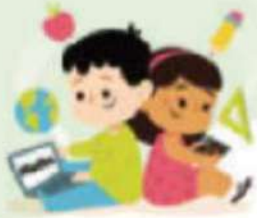

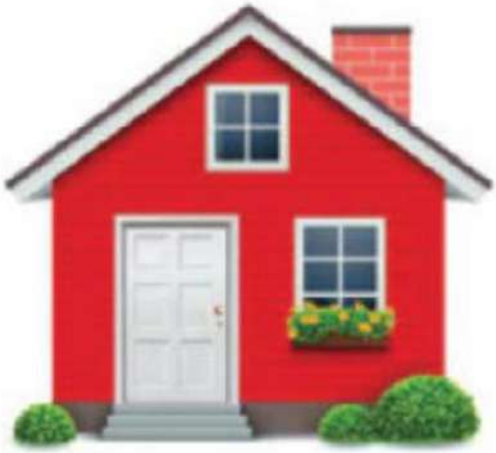

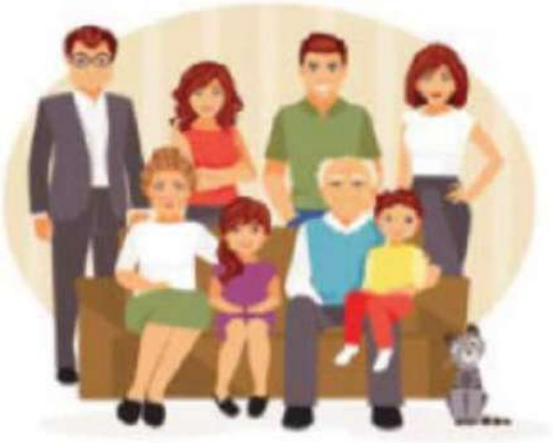

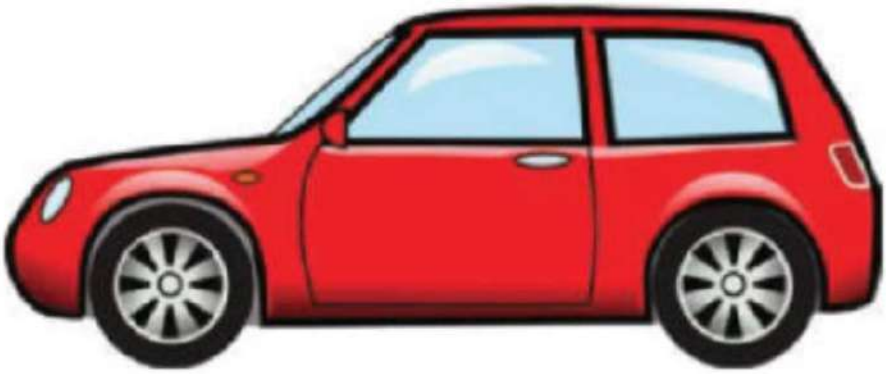

How many people are there in your family?

Does the car has 4 legs?

Can you listen with your eyes?

Date		Homework		Classwork	

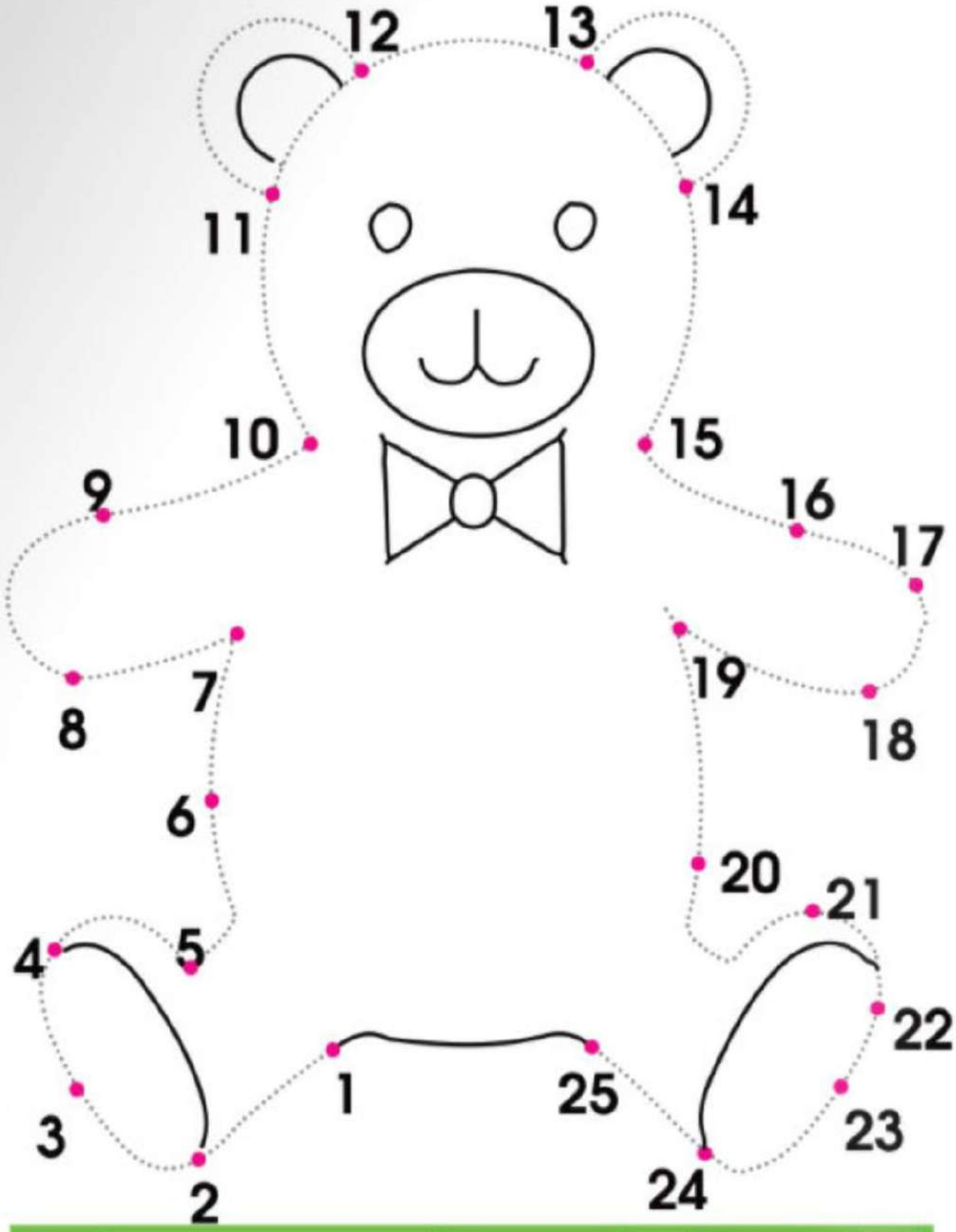

Join the dots from 1 - 25. Colour the picture brightly.

Date Homework Classwork

علمني بعلمك

Look at the pictures. Count and circle the correct number of butterflies. One has been done for you.

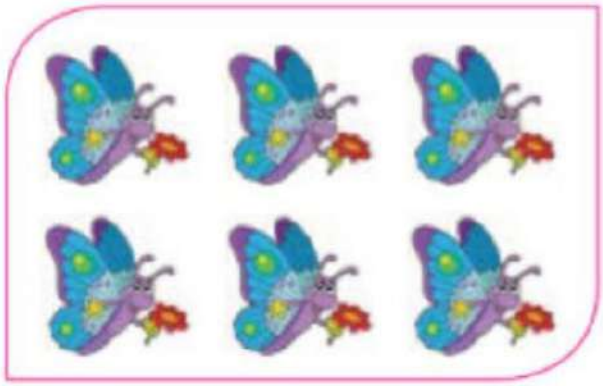

5 6 7

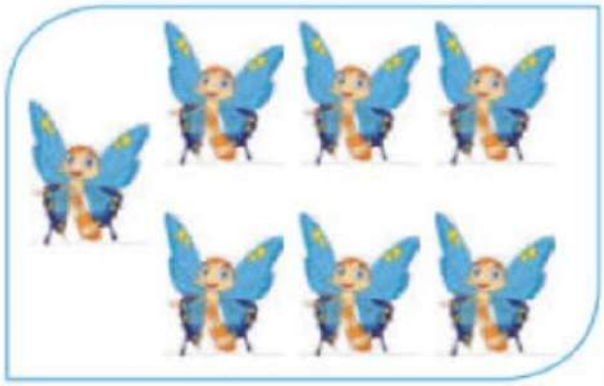

6 7 8

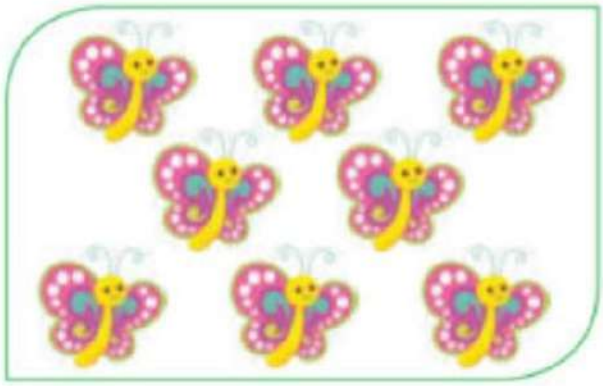

8 9 10

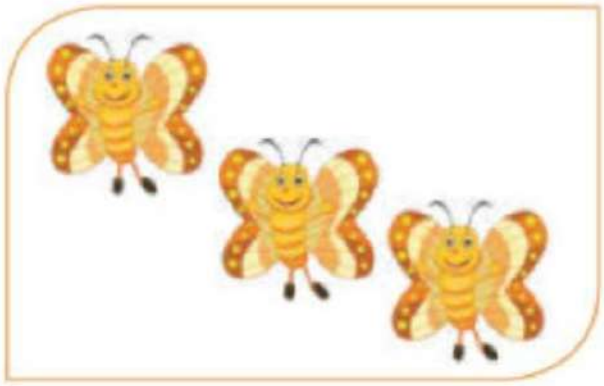

5 4 3

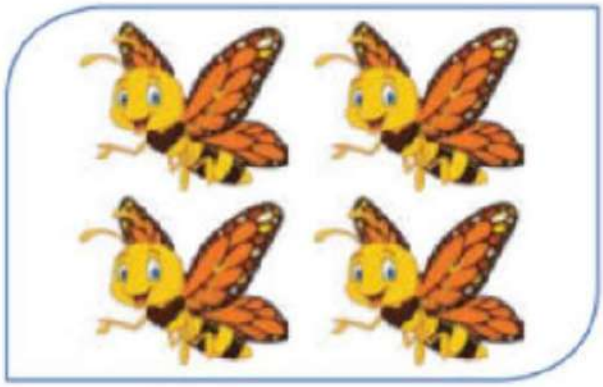

2 4 3

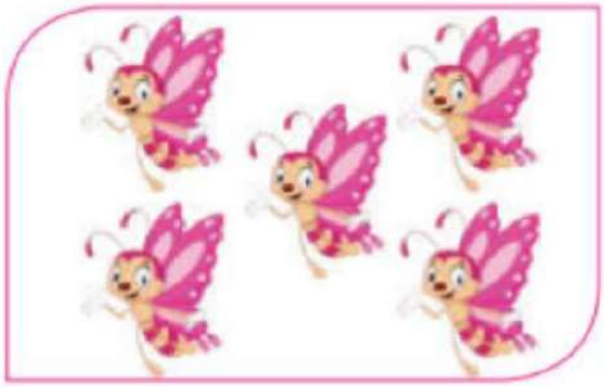

4 5 6

Date		Homework		Classwork	

Count and write the numbers of squares and colour them.

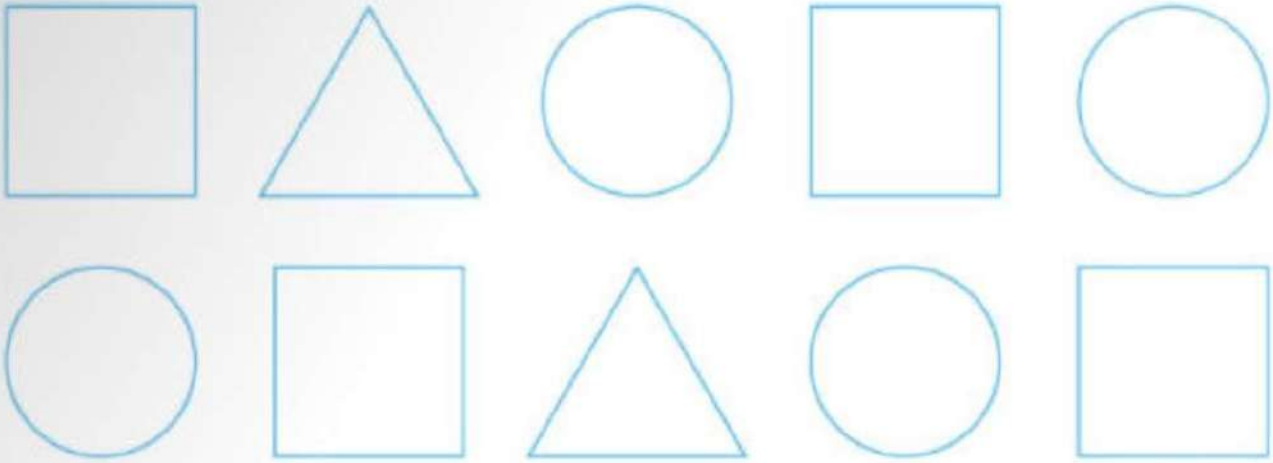

Count the items and write in the box.

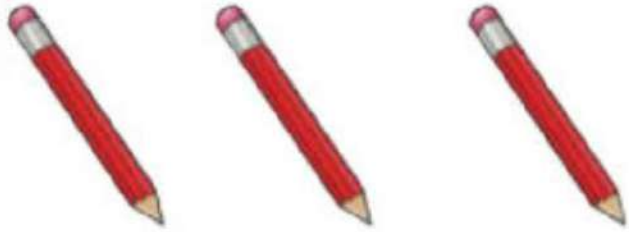

=

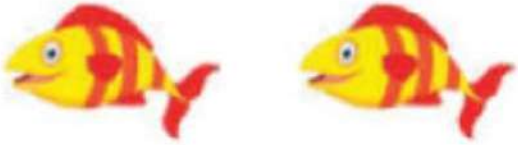

=

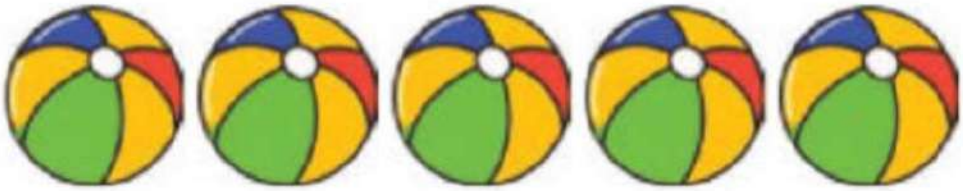

=

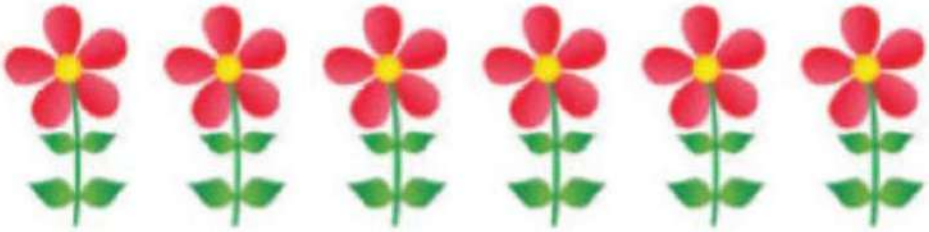

=

Date | Homework | Classwork

علّمني بعلمك

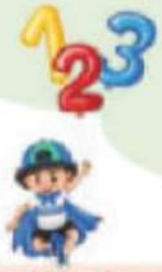

Numbers

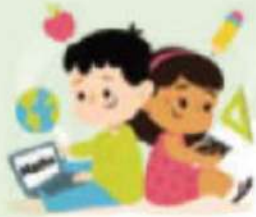

Let's sing a song.

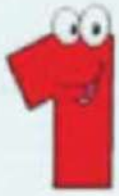
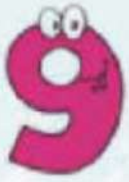
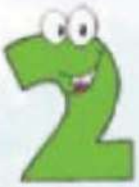
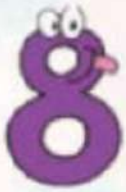

1 and 9 running in a line

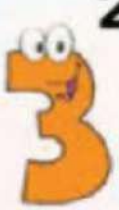

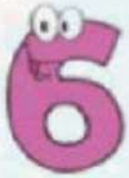

2 and 8 open the gate

3 and 6 let us fix

4 and 7 don't do again

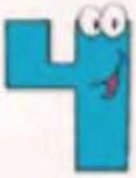
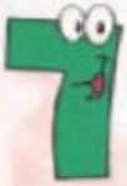

5 and 6 go for a drive

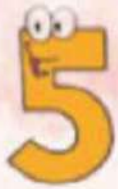
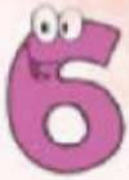

علمني بعلمك

Write the missing numbers inside the apples.

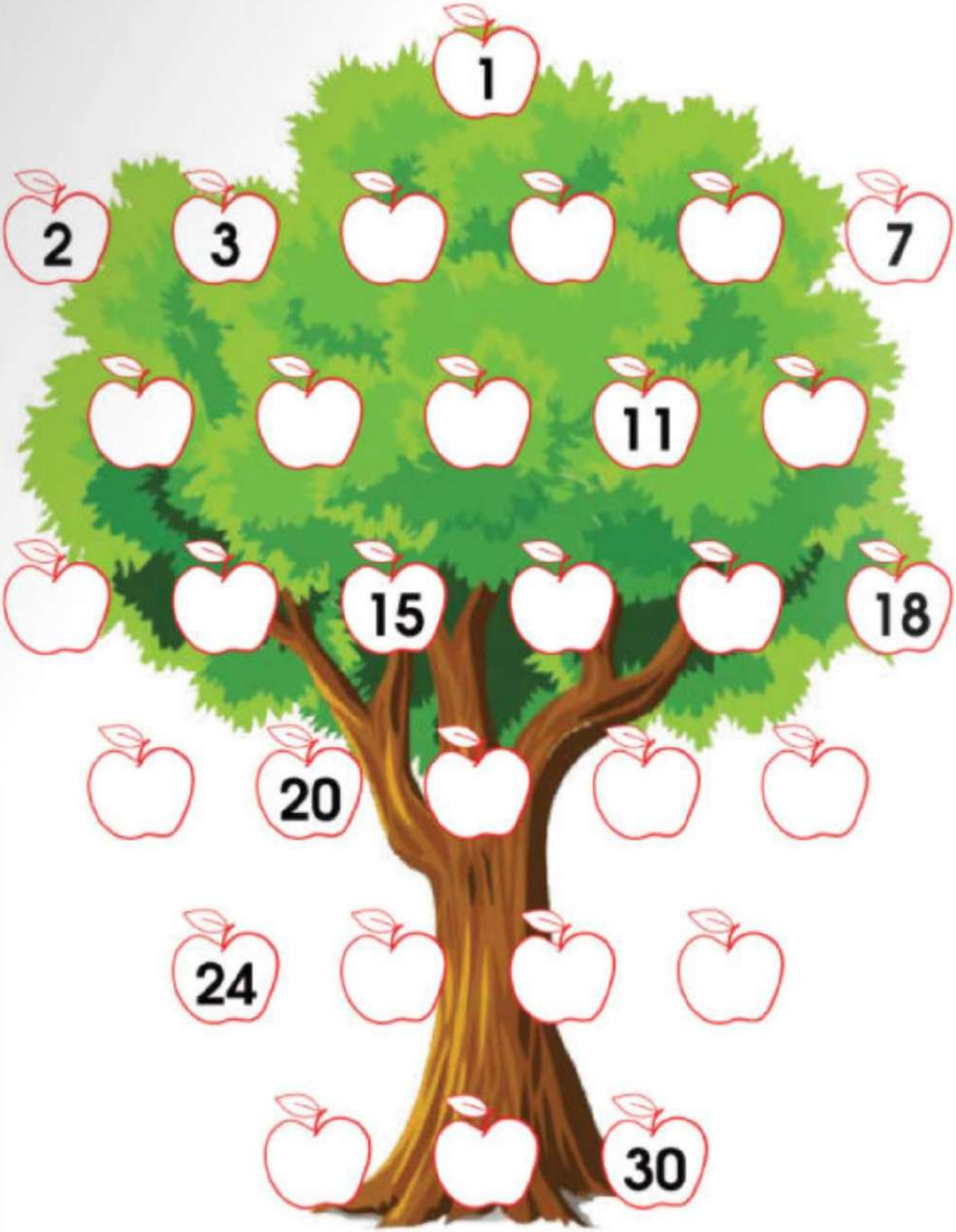

Date | Homework | Classwork

علمني بعلمك

Measurement

How tall am I?

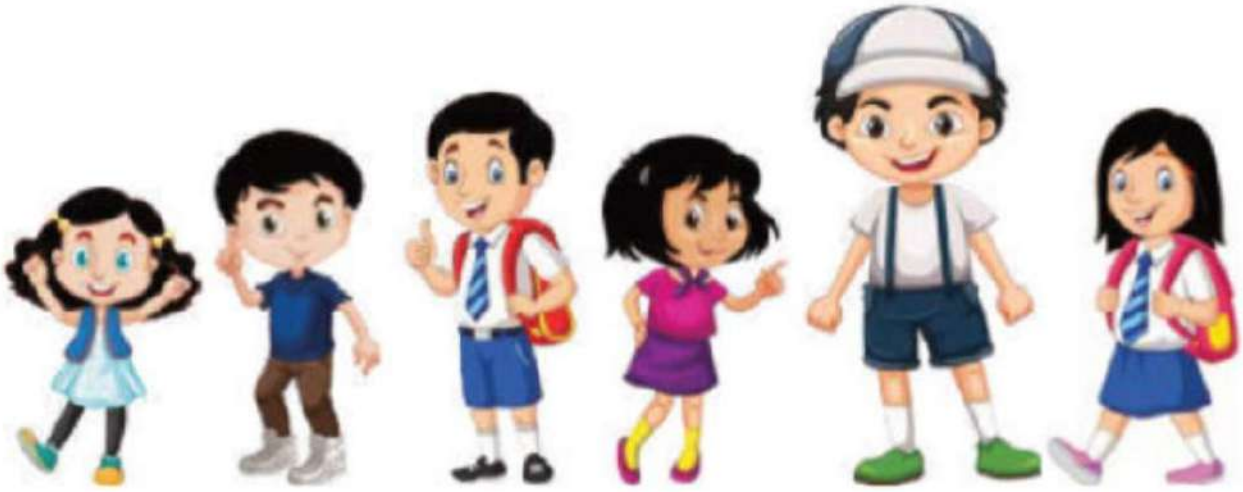

How long are my objects?

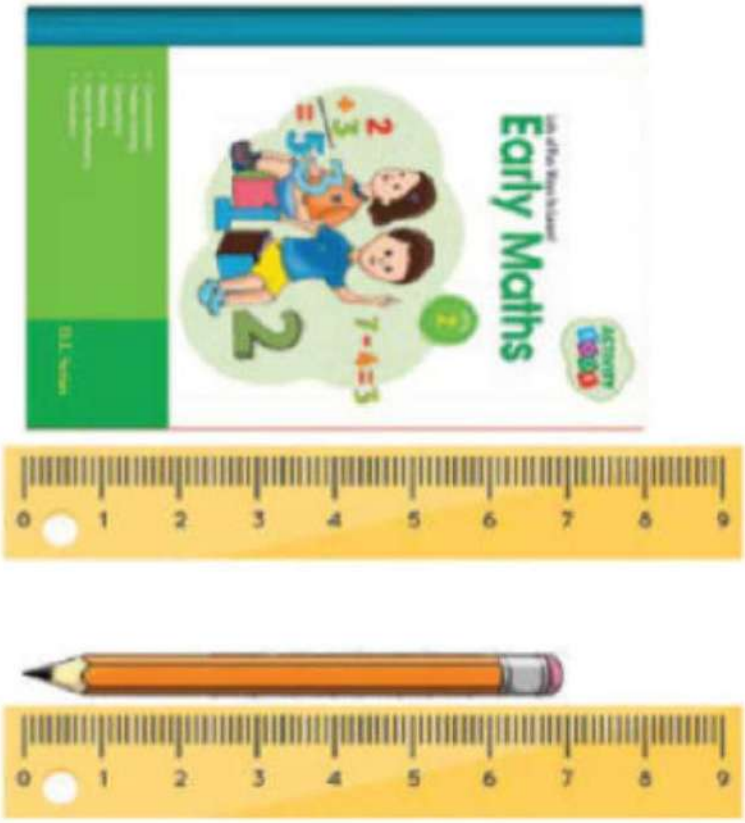

Date		Homework		Classwork	

Tick (✓) the smaller in each set.

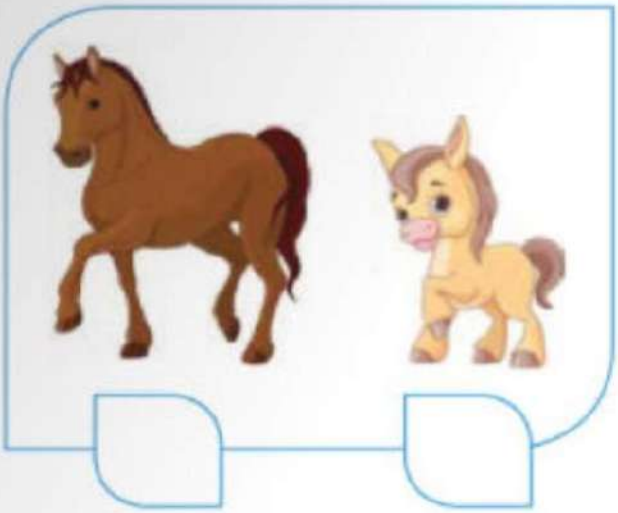

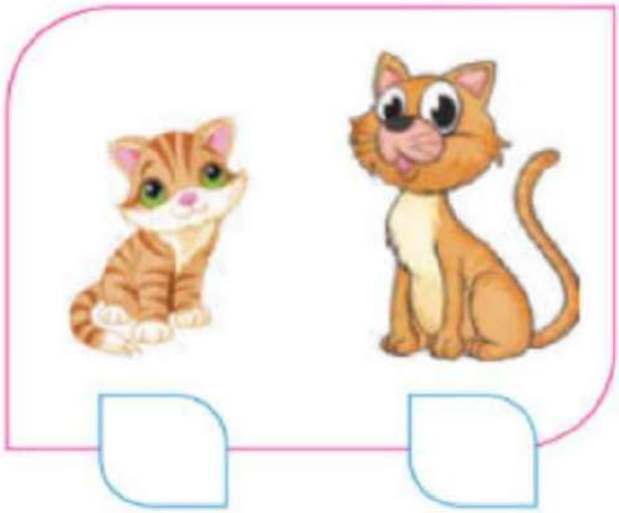

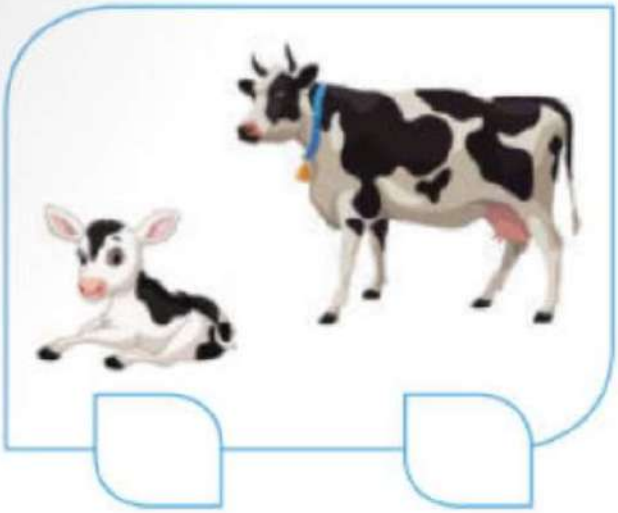

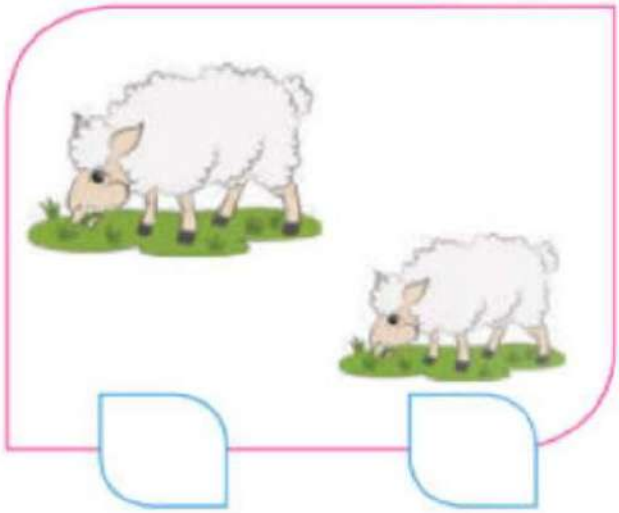

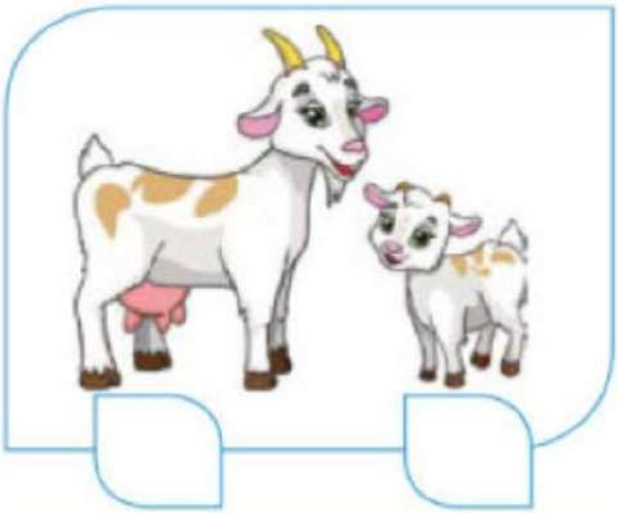

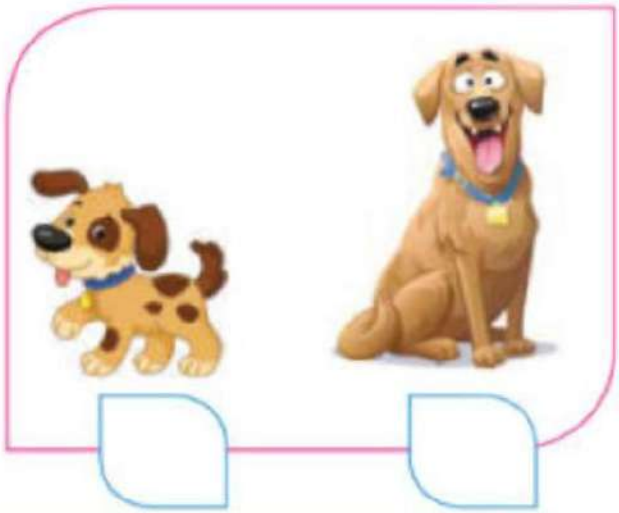

Date | Homework | Classwork

علمني بعلمك

Numbers from 10 to 50

How many are there?

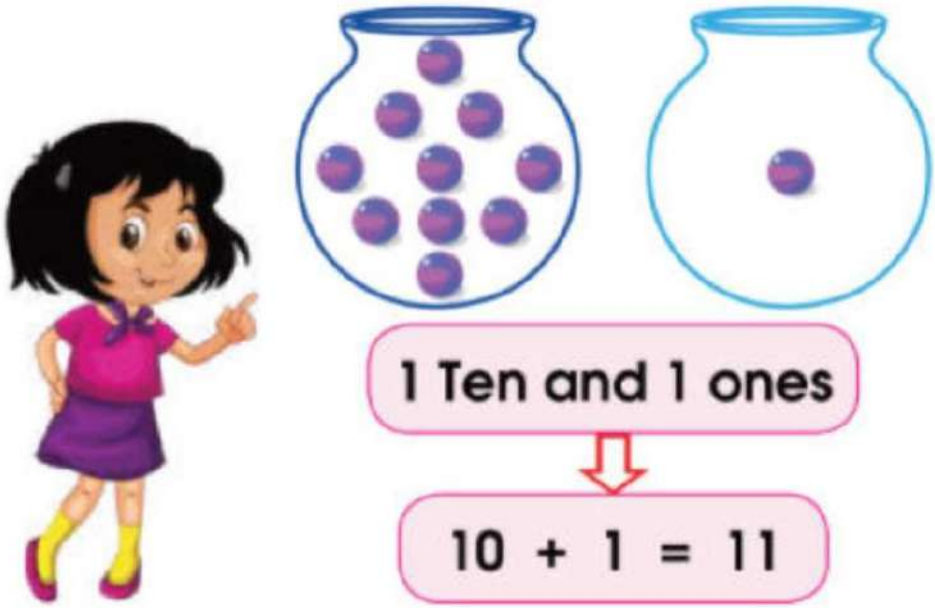

1 Ten and 1 ones

10 + 1 = 11

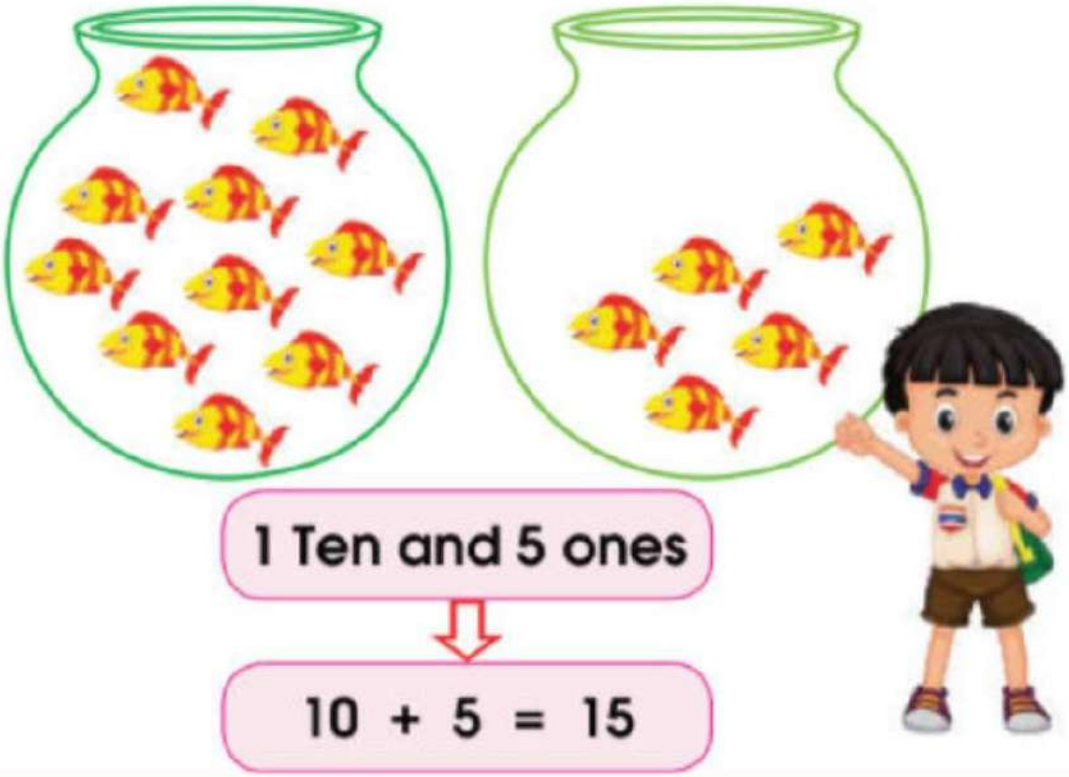

1 Ten and 5 ones

10 + 5 = 15

Date | Homework | Classwork

علمني بعلمك

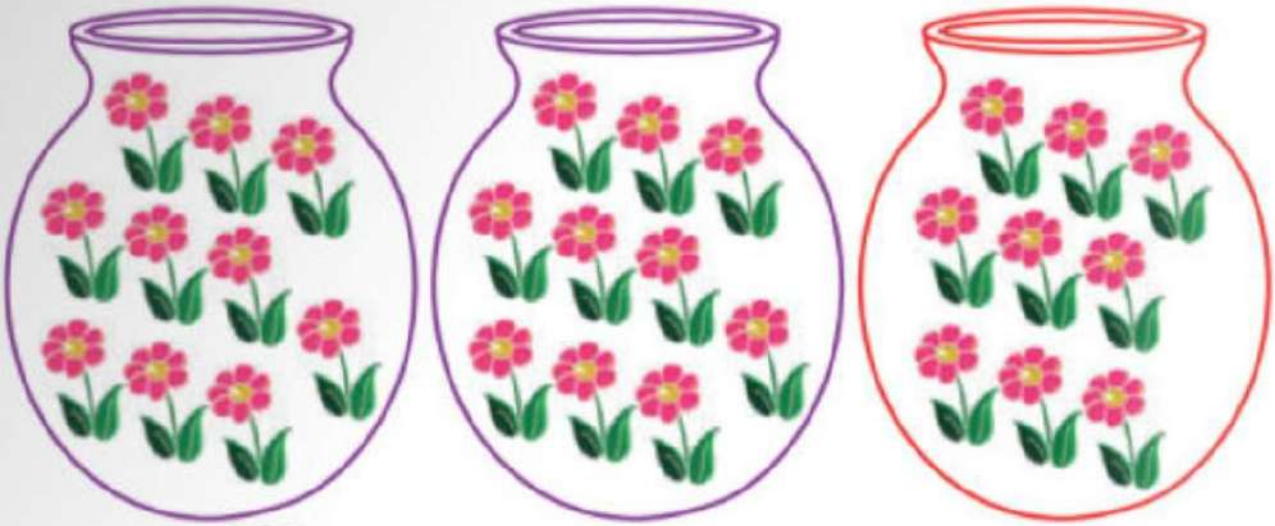

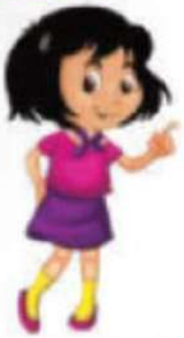

2 Tens and 9 ones

20 + 9 = 29

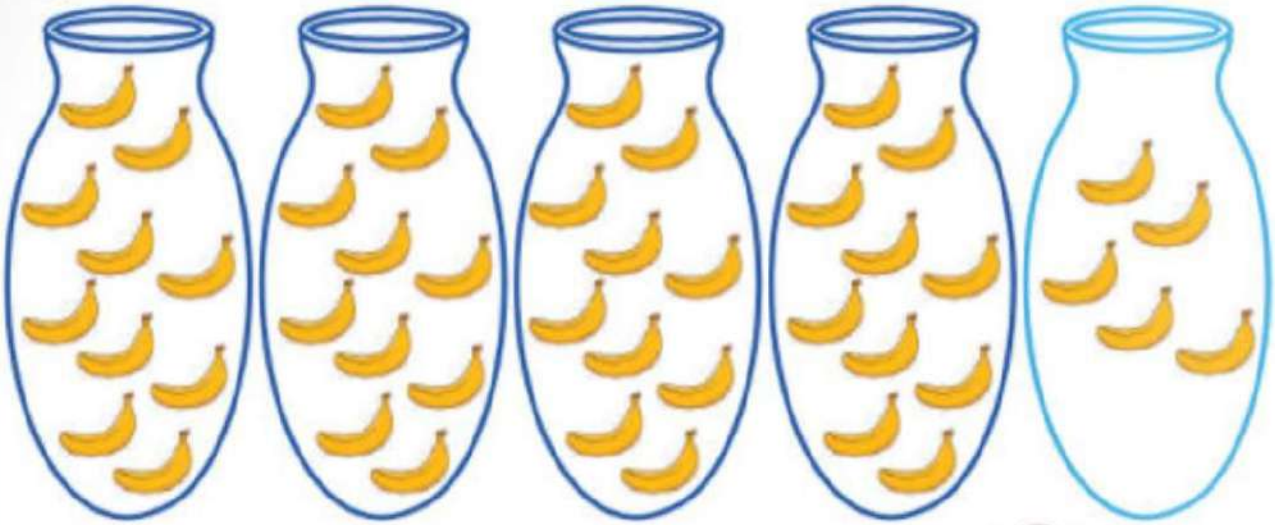

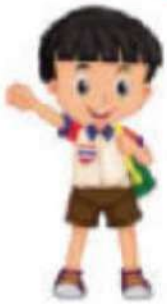

4 Tens and 5 ones

40 + 5 = 45

Date		Homework		Classwork	

علّمني بعلمك

Write the numbers according to rods.

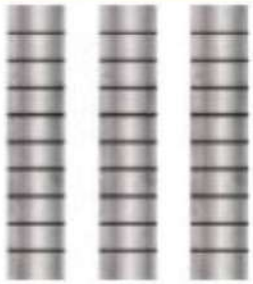
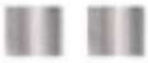

⇨ 3 Tens 2 ones

32

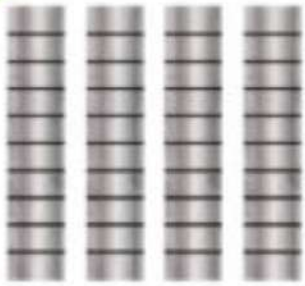
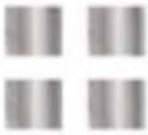

⇨ ____ Tens ____ ones

____

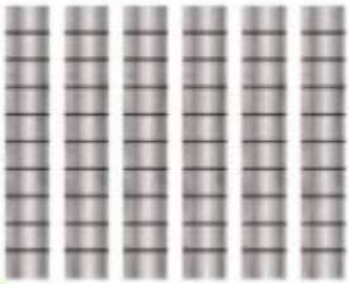
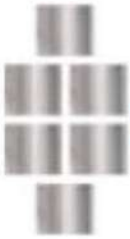

⇨ ____ Tens ____ ones

____

Write the numbers in the boxes.

5 tens and 3 ones ⇨ 50 + 3 = 53

4 tens and 9 ones ⇨ ____ + ____ = ____

3 tens and 1 ones ⇨ ____ + ____ = ____

2 tens and 4 ones ⇨ ____ + ____ = ____

Date _____ Homework ☐ Classwork ☐

Write the numbers in correct places.

ten **23** ones

2 3

ten **45** ones

ten **10** ones

ten **39** ones

ten **25** ones

ten **13** ones

ten **35** ones

ten **22** ones

Note for teacher : Please teach the students by using blocks or materials like this from number 31 - 50.

Date Homework Classwork

علمني بعلمك

Join the dots 31 to 50.

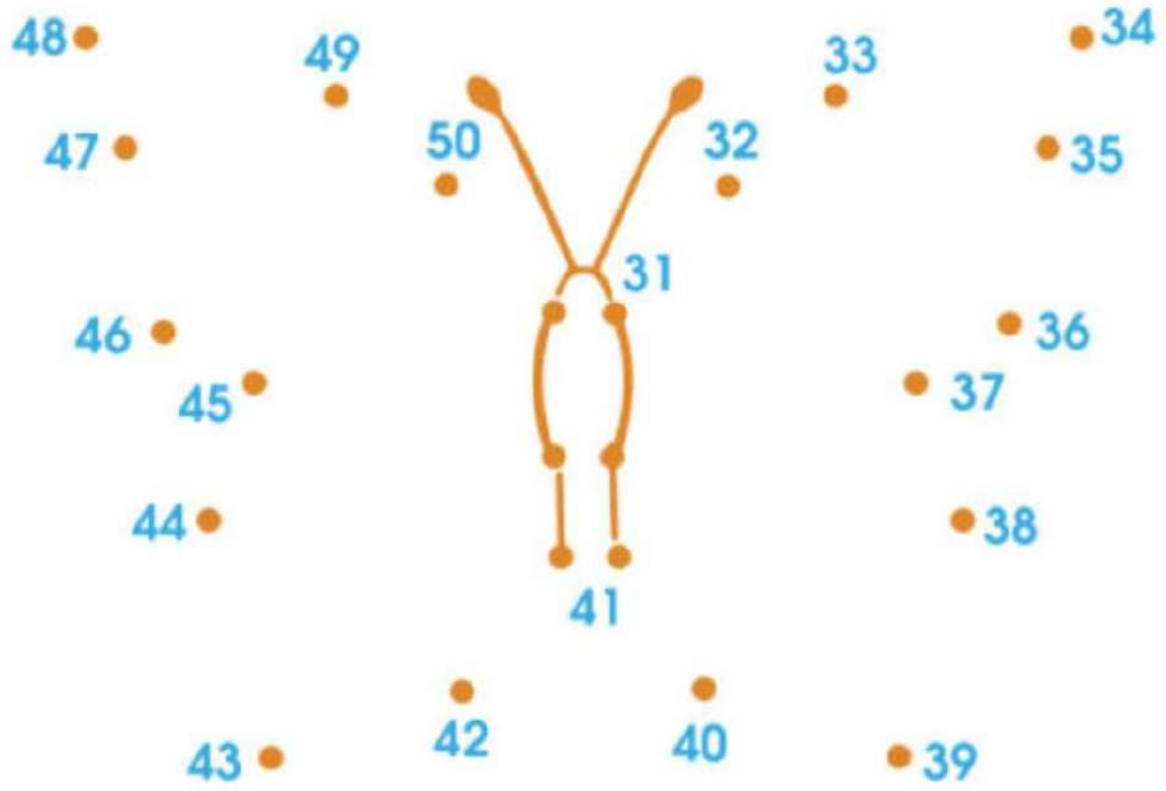

Circle the smaller number in each jar.

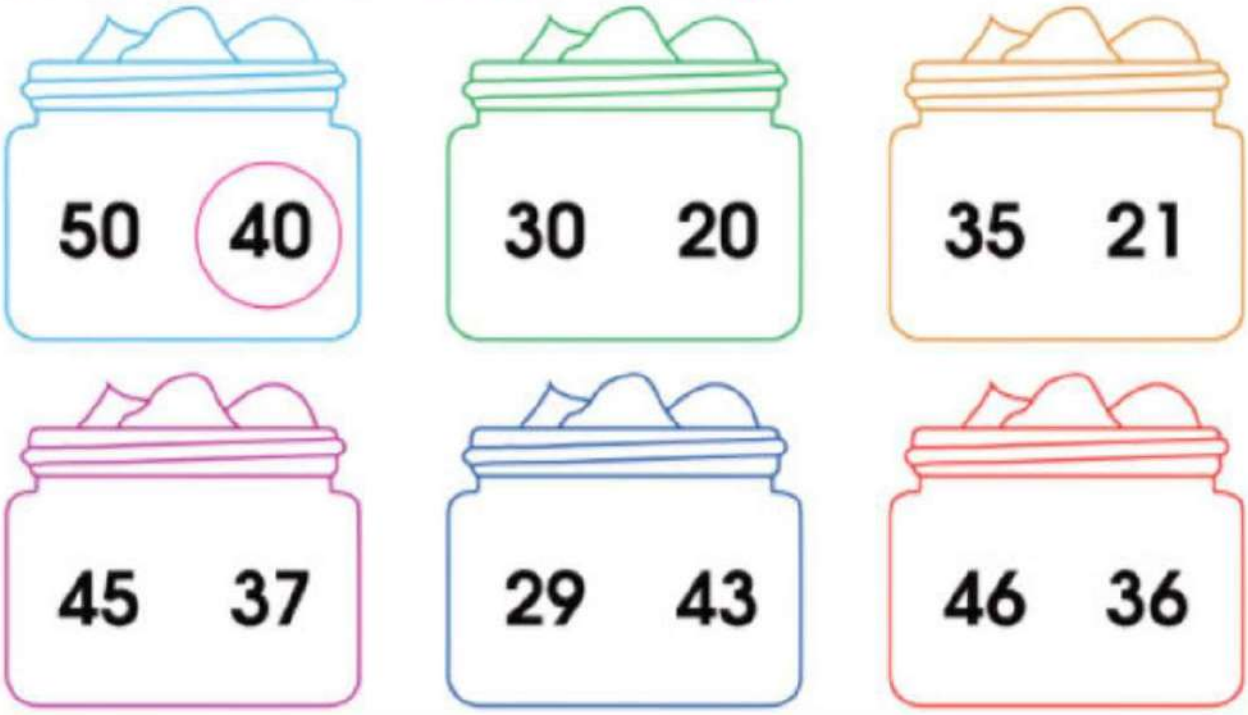

Date		Homework		Classwork	

Sort the groups of numbers below from smallest to largest.

40, 30, 50, 20	
46, 37, 49, 25	
32, 42, 22, 12	
45, 35, 25, 47	

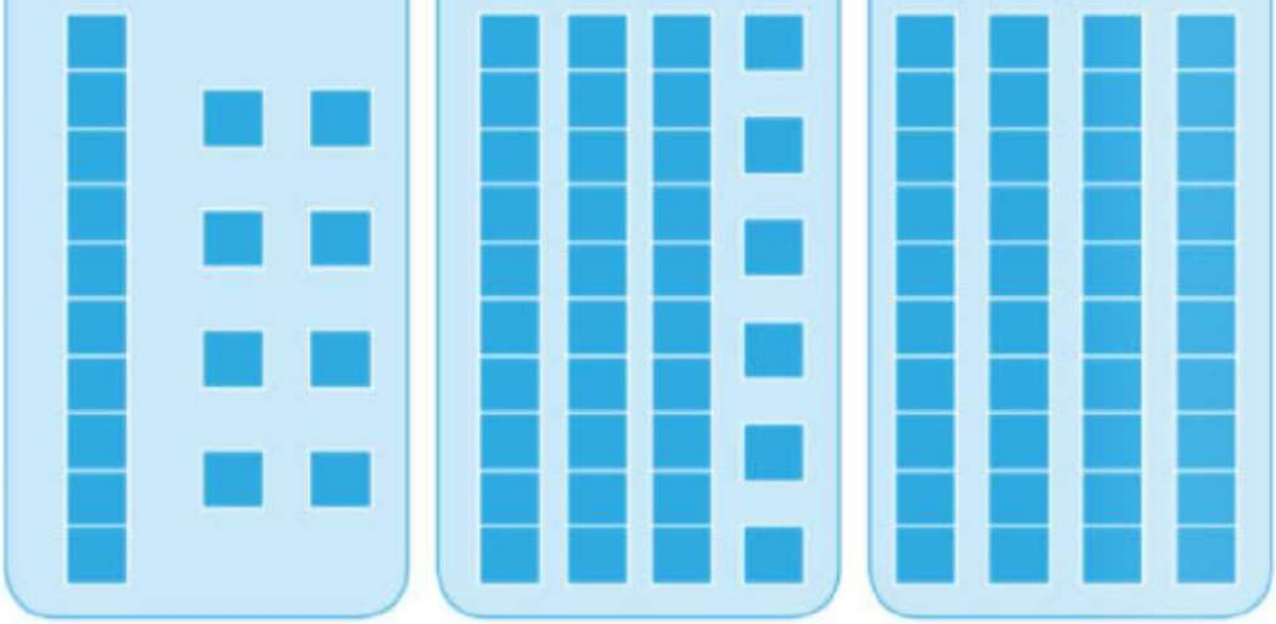

Look at the value, circle the two digit number.

18	14	24	34	40	50
24	10	28	36	30	20

Date Homework Classwork

علّمني بعلمك

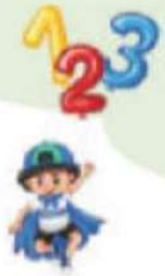

Number names

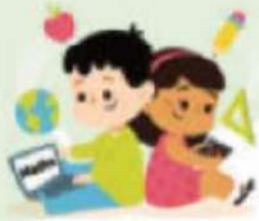

1	One	11	Eleven
2	Two	12	Twelve
3	Three	13	Thirteen
4	Four	14	Fourteen
5	Five	15	Fifteen
6	Six	16	Sixteen
7	Seven	17	Seventeen
8	Eight	18	Eighteen
9	Nine	19	Ninteen
10	Ten	20	Twenty

Date _____ Homework ☐ Classwork ☐

علمني بعلمك

Match the following numbers with number words.

20	Fifteen
15	Twenty
17	Twelve
12	Seventeen
19	Nineteen

Read the numbers in sequence.

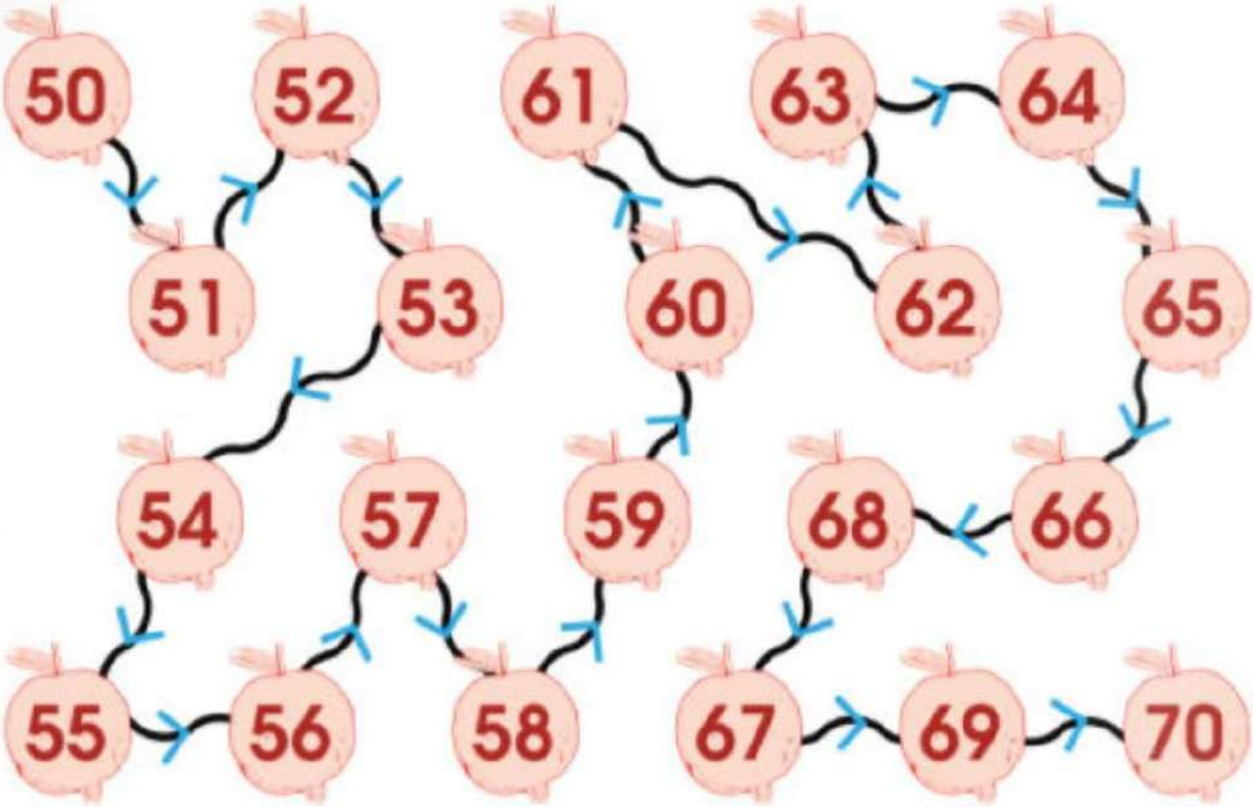

Date | Homework | Classwork

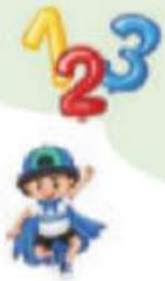

Number recognition

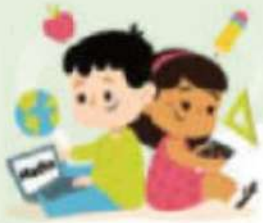

Find numbers from 30 to 70 from the blocks and color them.

B	30	B	42	A	37
49	O	32	64	D	47
50	38	D	31	E	41
F	39	32	G	53	33
66	H	40	35	J	43
K	58	56	44	61	L
68	67	M	60	46	62

Date ____ Homework ☐ Classwork ☐

علّمني بعلمك

Count and write the numbers.

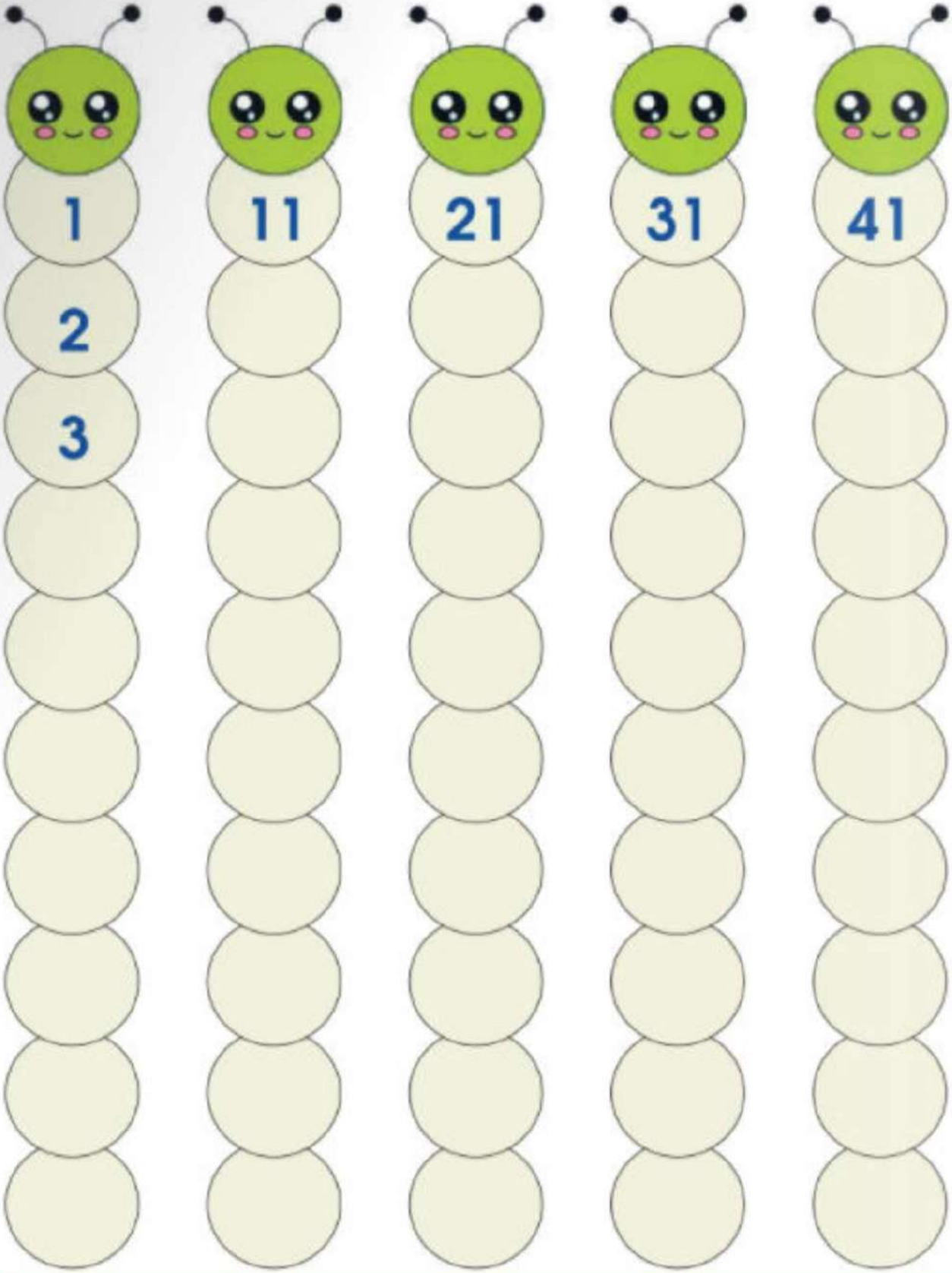

Date Homework Classwork

علّمني بعلمك

What comes between. One has been done for you.

35 36 37

29 31

51 53

65 68

55 57

47 49

Which number is the biggest? Circle the biggest one. One has been done for you.

30 31 32

36 47 57

66 68 45

29 25 31

44 48 31

32 37 39

Date Homework Classwork

What comes after? One has been done for you.

50	51	55	
62		54	
28		36	

What comes before? One has been done for you.

23	24		28
	39		37
	25		40

Date ____ Homework ☐ Classwork ☐

علمني بعلمك

What comes after?

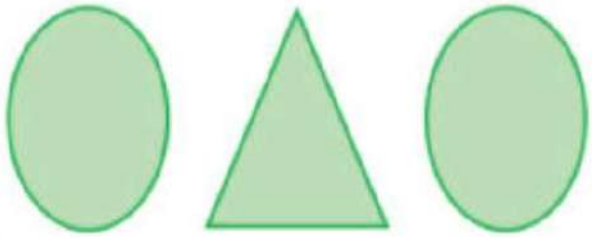

_____ _____

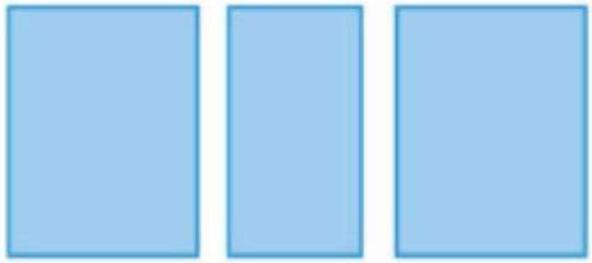

_____ _____

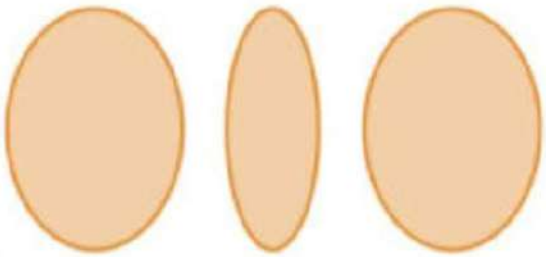

_____ _____

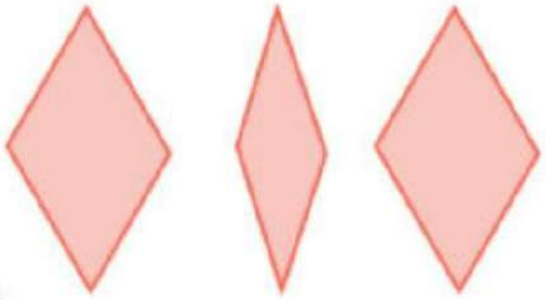

_____ _____

Date _____ Homework ☐ Classwork ☐

Even and Odd Numbers

Even numbers	Odd numbers
0	1
2	3
4	5
6	7
8	9

Even numbers	Odd numbers
18 4 16 6 2 10 14 12 12 20	1 3 7 15 5 9 11 17 13 19

Find the even numbers and write (e).

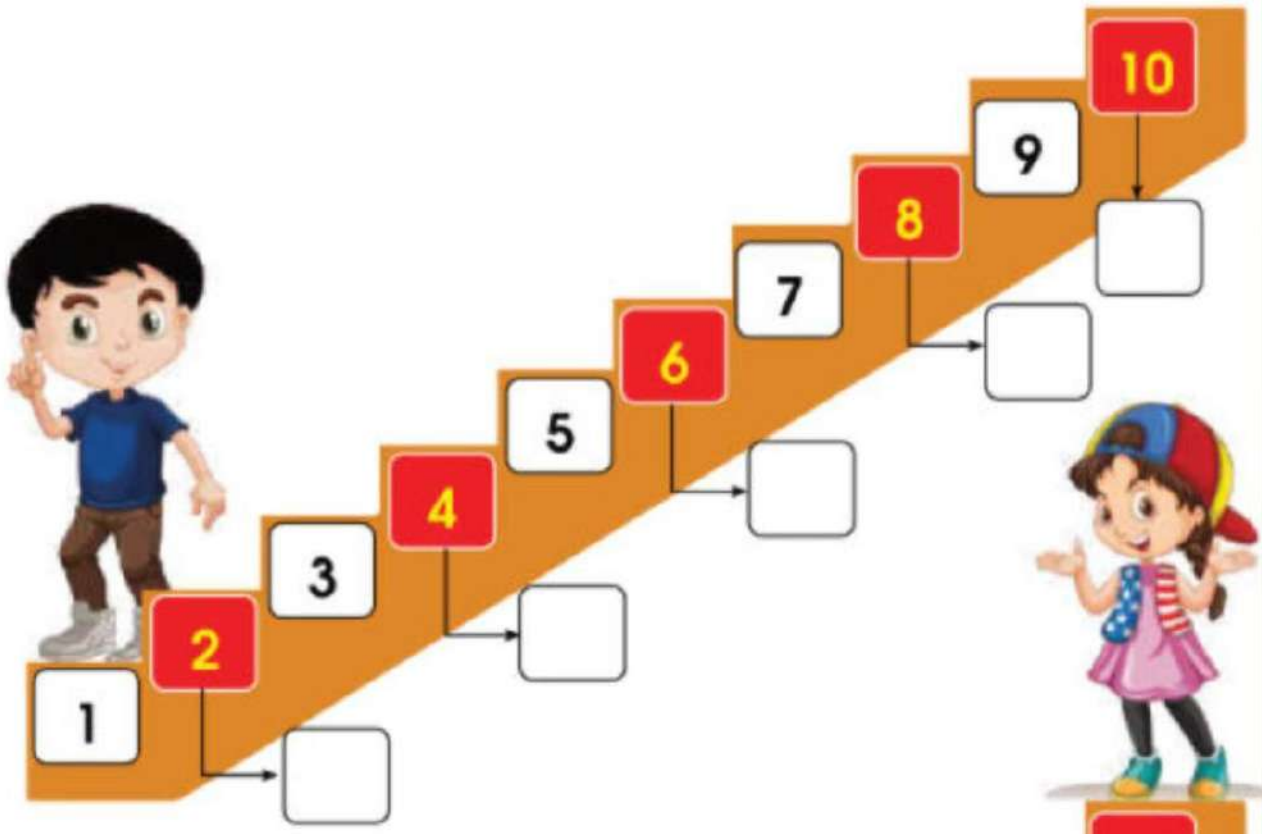

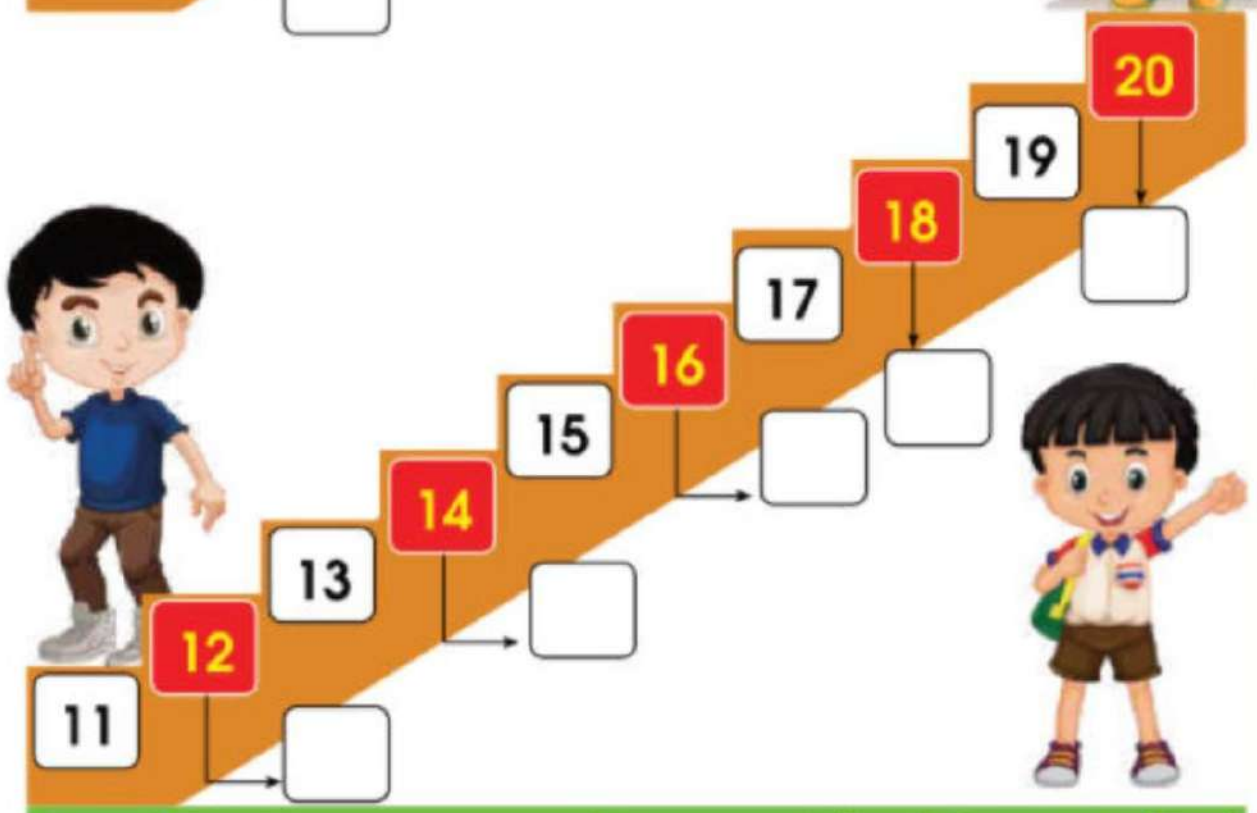

Date Homework Classwork

Colour the oranges with even numbers.

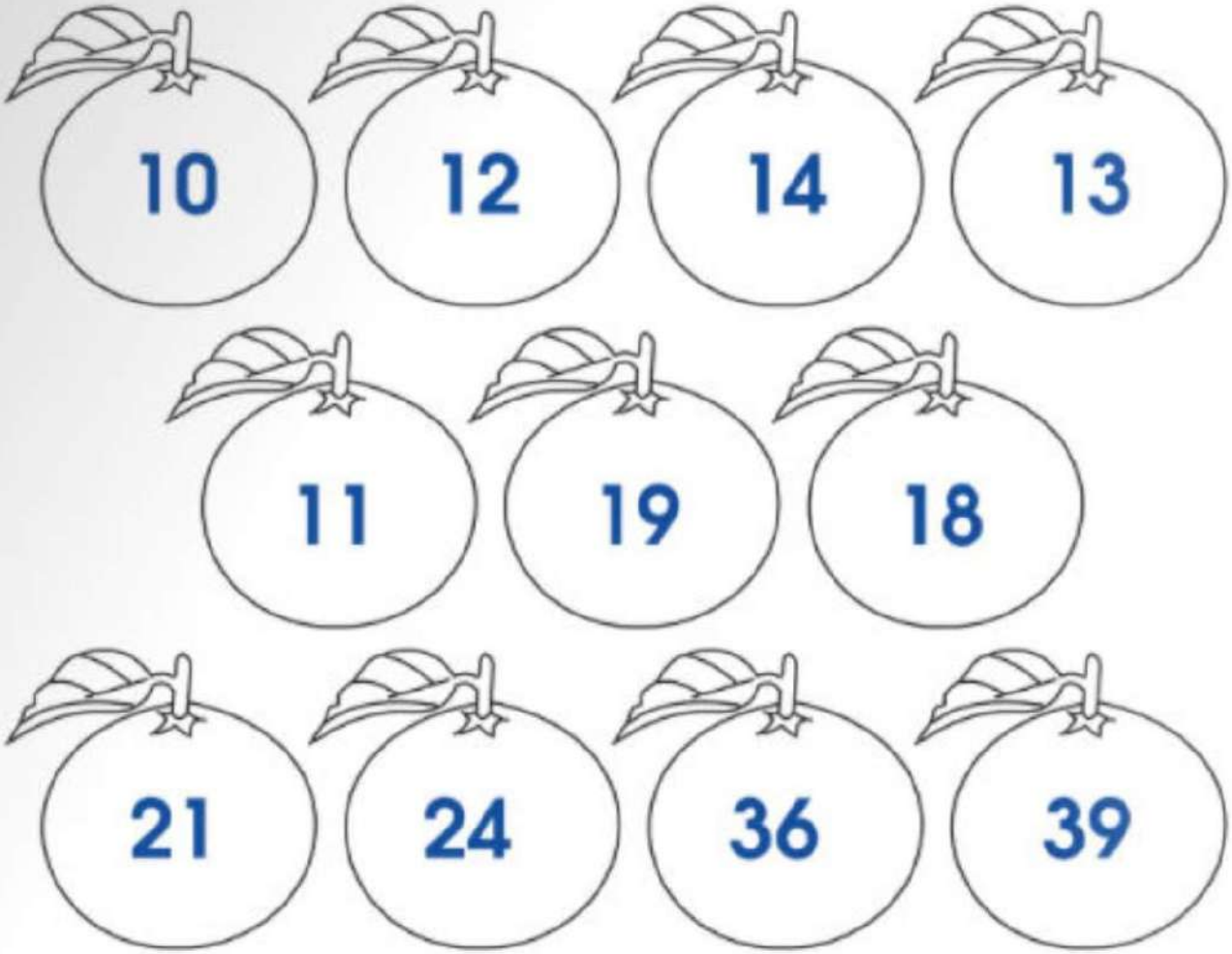

Skip counting.

	22		24		26
	28		30		32
	34		36		38
	40		42		46

Date _____ Homework ☐ Classwork ☐

علمني بعلمك

Odd Recognition

Colour the odd pictures.

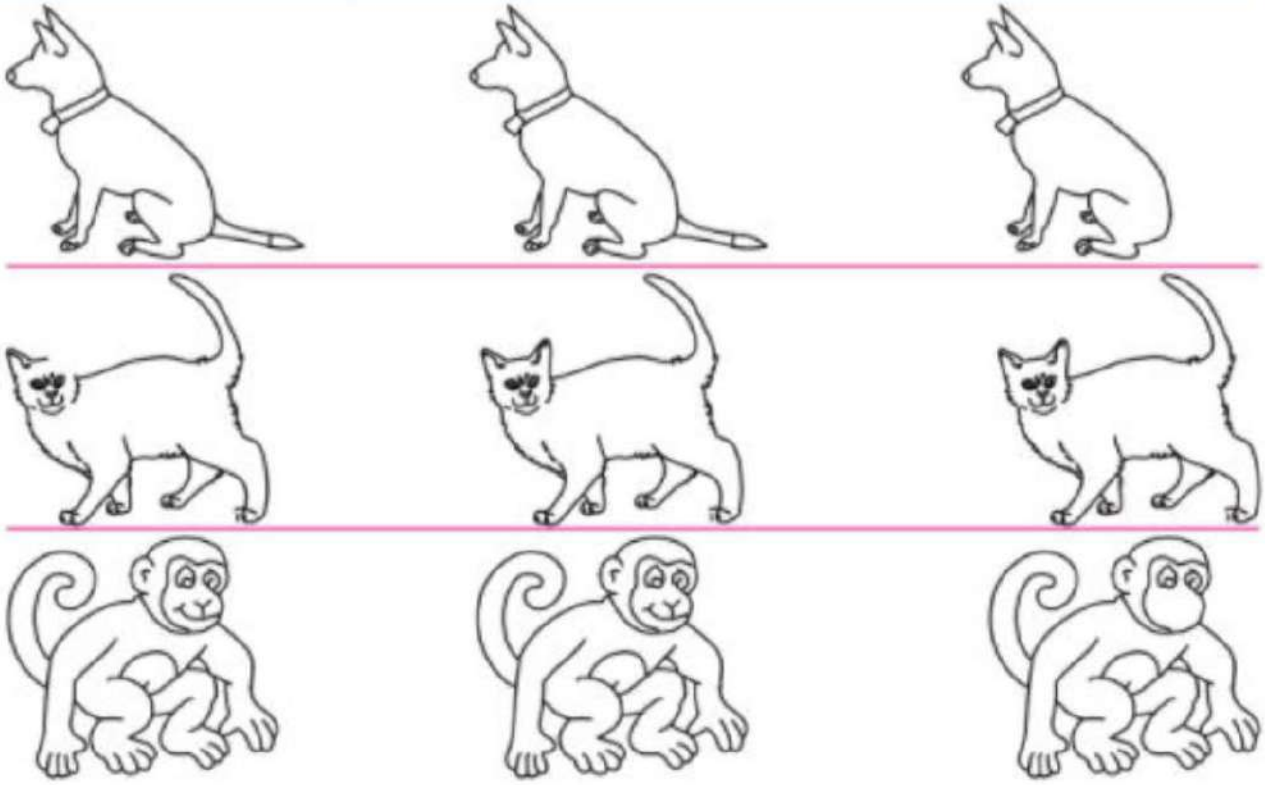

Learn odd numbers from the leaves.

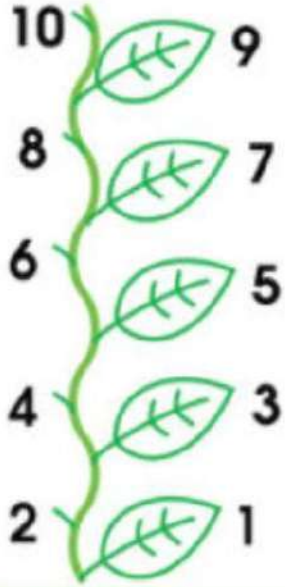

9
7
5
3
1

Odd numbers

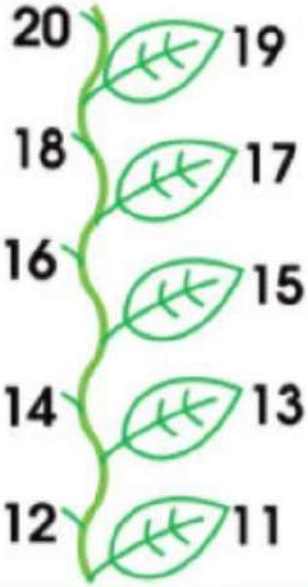

19
17
15
13
11

Odd numbers

Date | Homework | Classwork

Skip counting.

21 23 25

27 29 31

33 35 37

39 41 43

45 47 49

Circle the odd number and colour.

5 7 10 13 15

1 5 3 6 8

7 9 29 27 38

Date Homework Classwork

علمني بعلمك

Write odd numbers from 11 - 29 skipping one. One has been done for you.

11

Write even numbers from 10 - 30 skipping one. One has been done for you.

10

Date Homework Classwork

Shapes

Colour the given shapes.

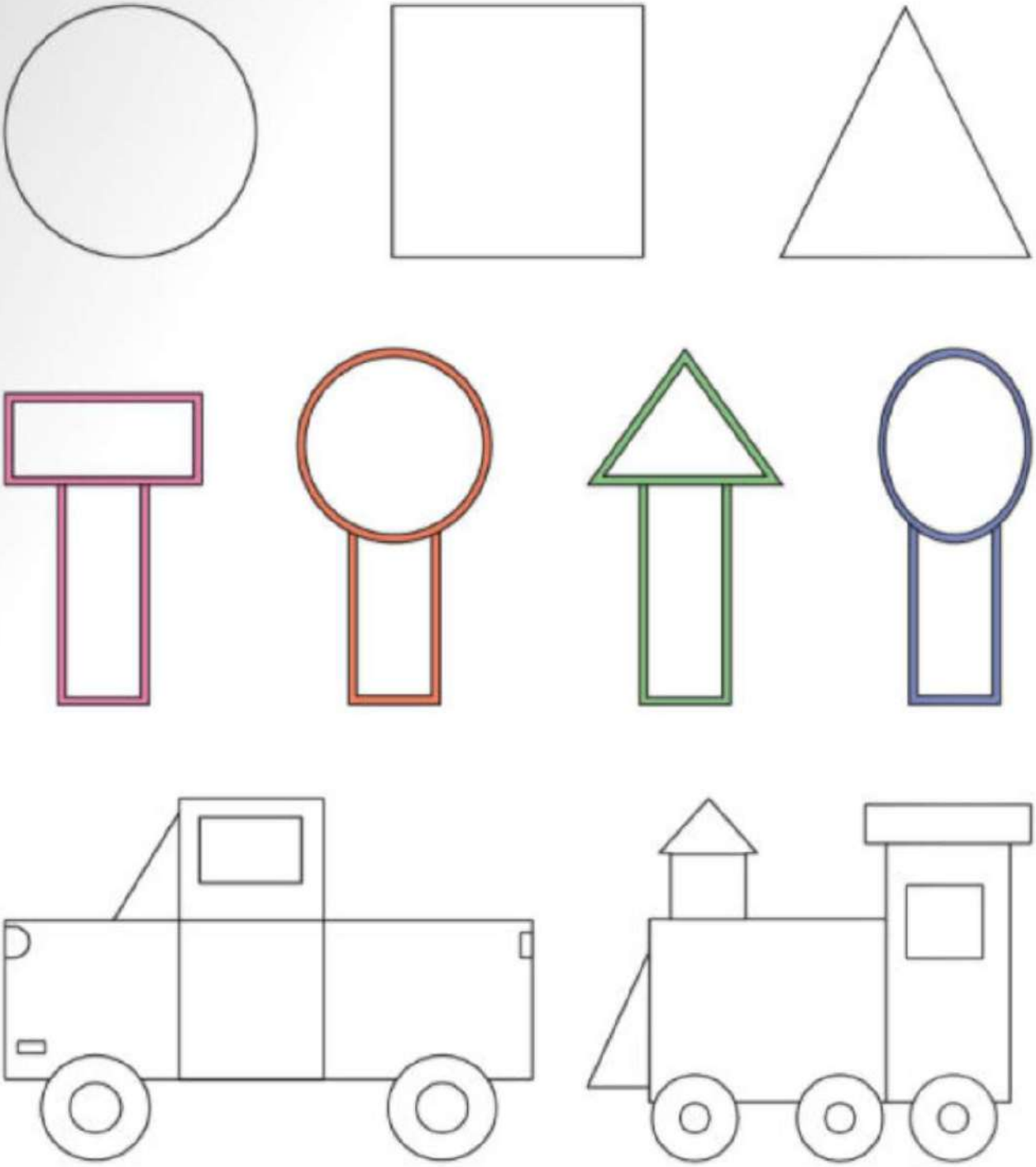

Date		Homework		Classwork	

علمني بعلمك

Look at the pictures with different shapes.

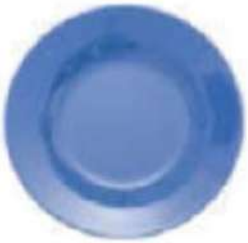

Plate

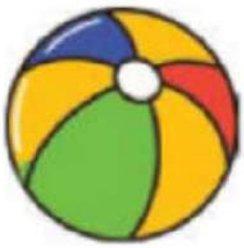

Ball

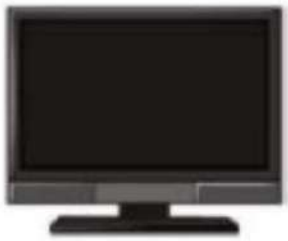

TV

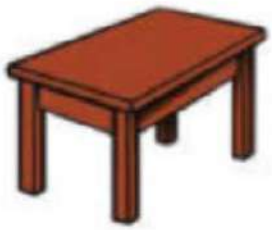

Table

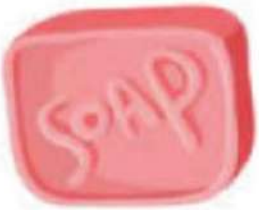

Soap

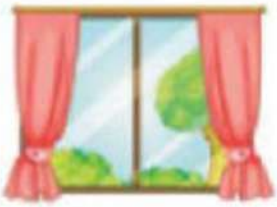

Window

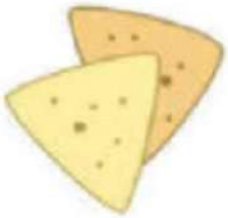

Roti

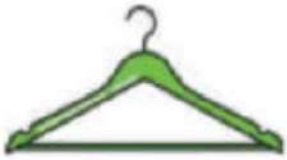

Hanger

Circle

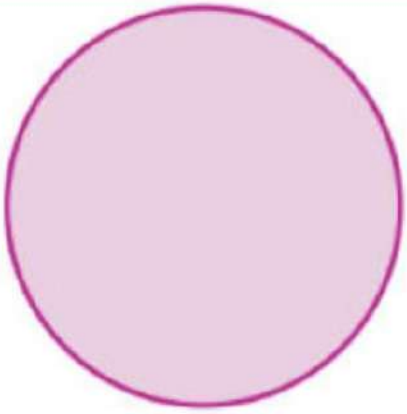

Circles are round.

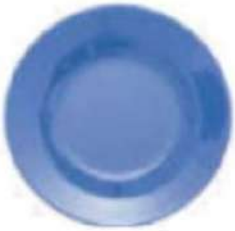

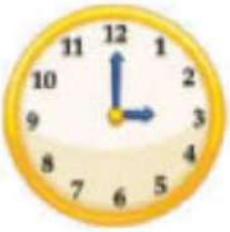

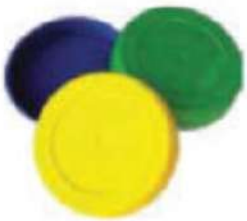

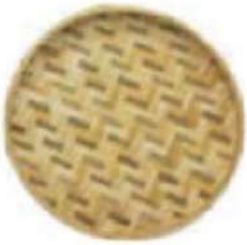

Date _____ Homework ☐ Classwork ☐

Triangles

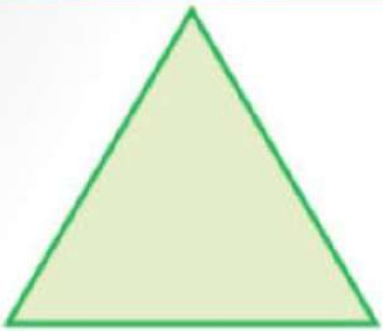

Triangles have three corners.

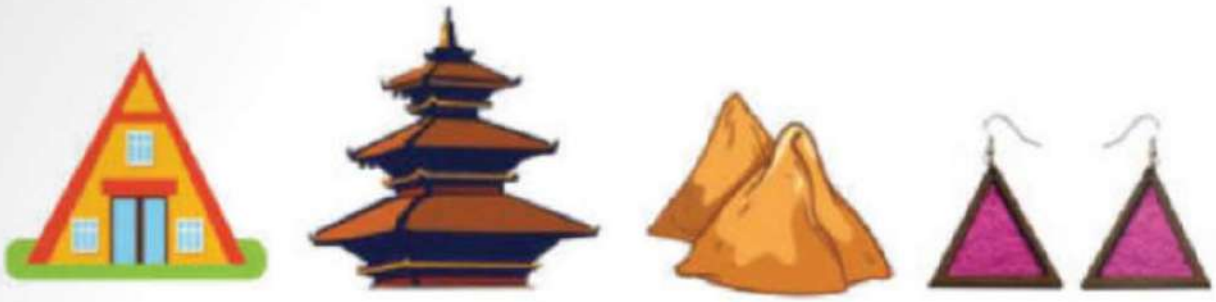

Rectangle

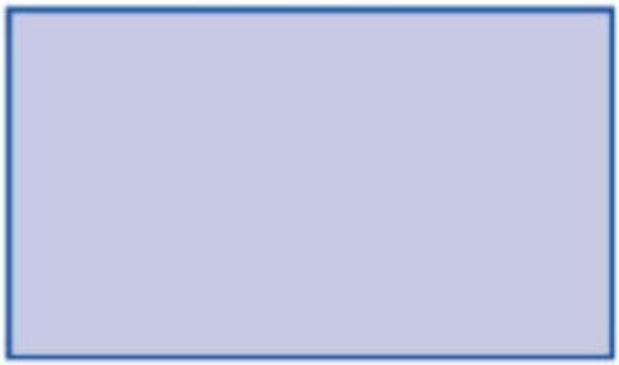

Rectangles have four corners.

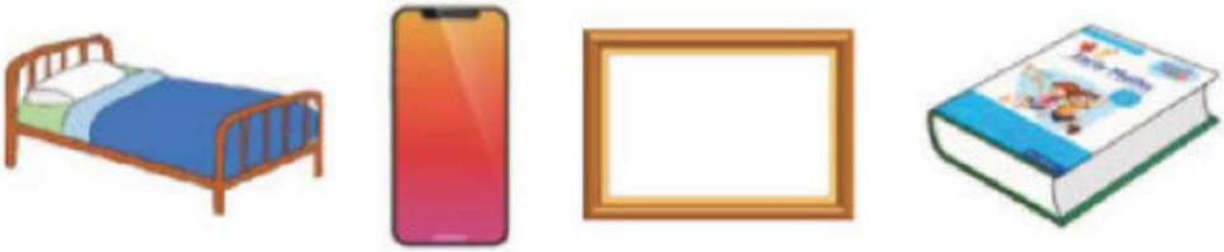

Date _____ Homework ☐ Classwork ☐

علمني بعلمك

Square

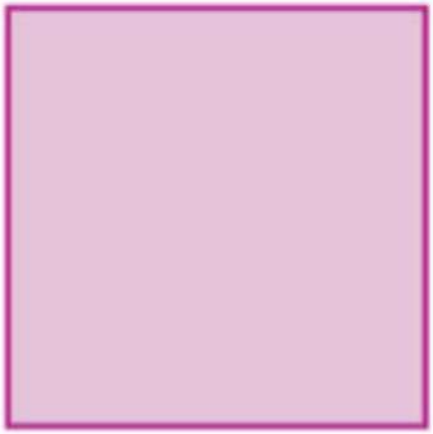

Squares have four equal sides.

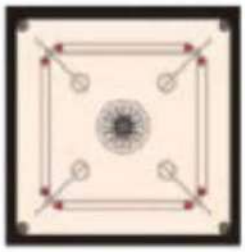
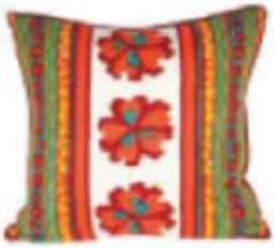
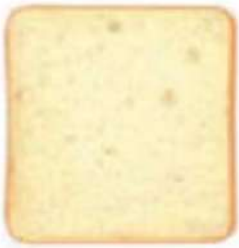
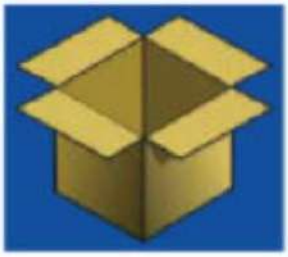

Match the shapes.

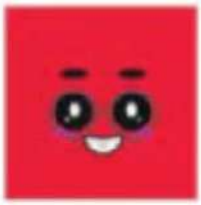

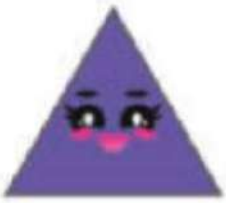

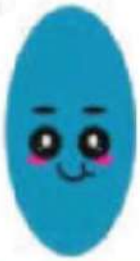

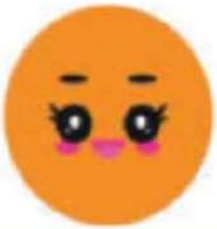

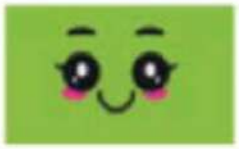

Triangle | Circle | Square | Rectangle | Oval

Date _____ Homework ☐ Classwork ☐

Match the following shapes with related pictures.

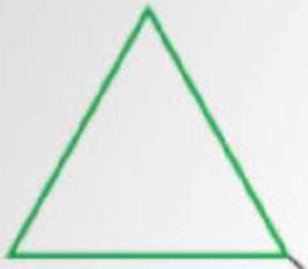

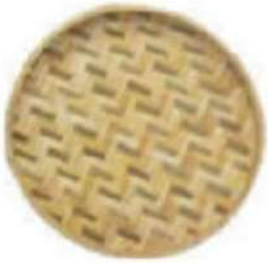

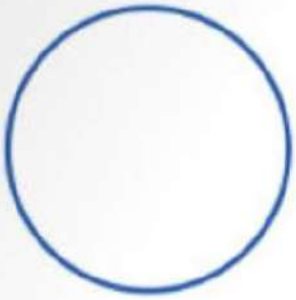

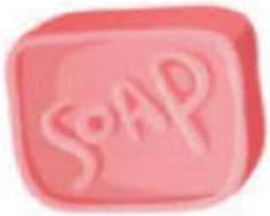

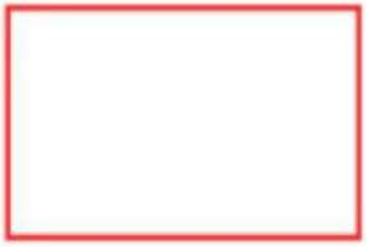

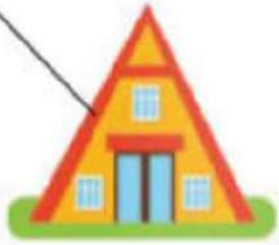

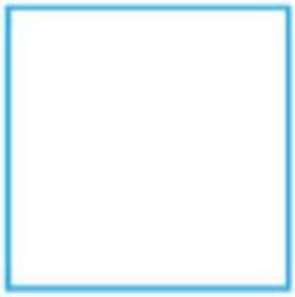

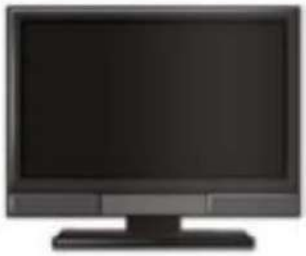

Date		Homework		Classwork	

علّمني بعلمك

Cut the parts given at the right side and paste it to the correct shapes to complete each shape.

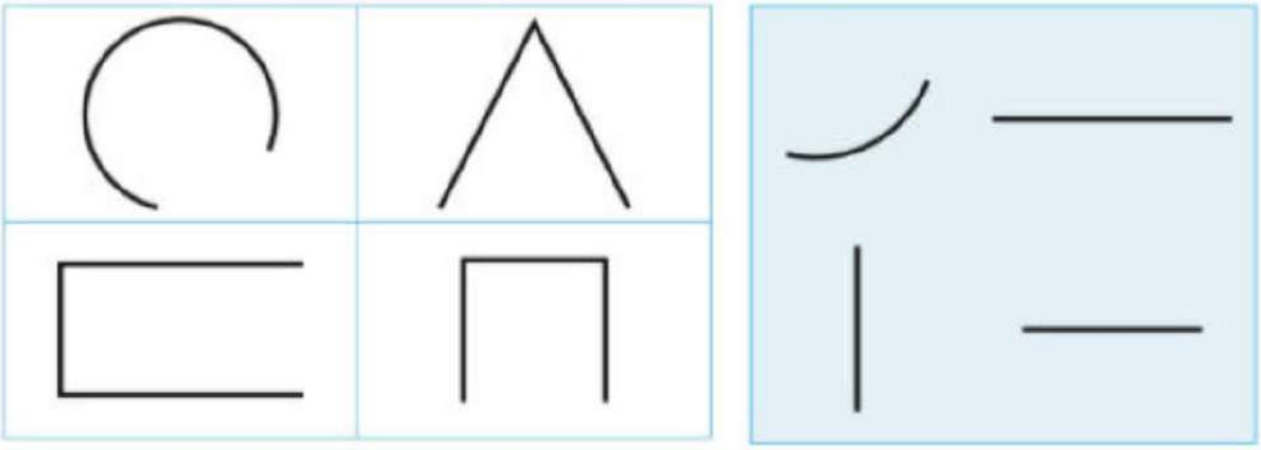

Cut and paste the correct shapes to complete the given shapes.

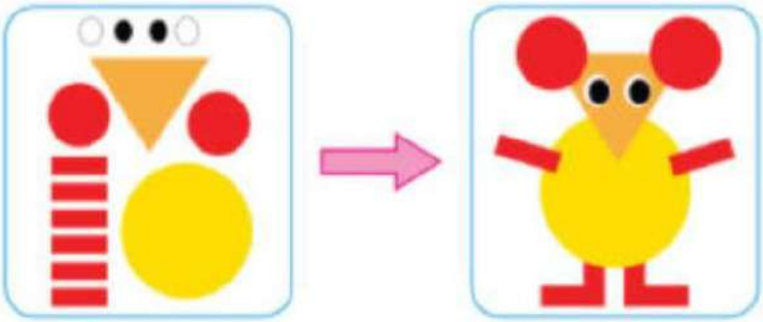

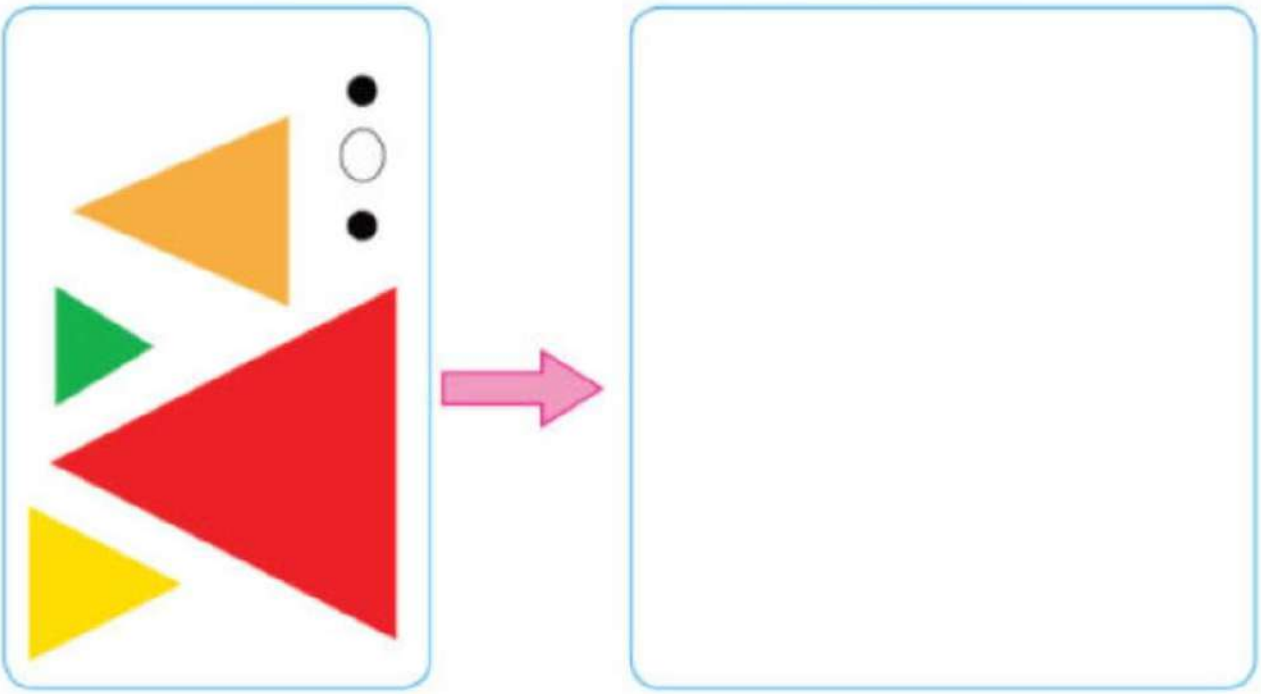

Date Homework Classwork

Write the name of shapes and also write their examples.

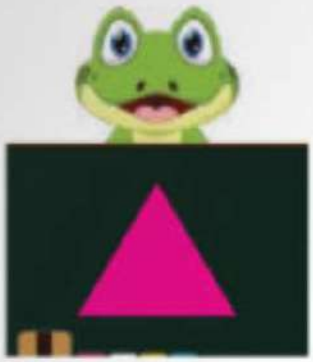

Name : Triangle

Example : Roti

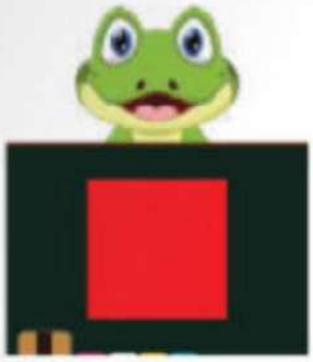

Name :

Example :

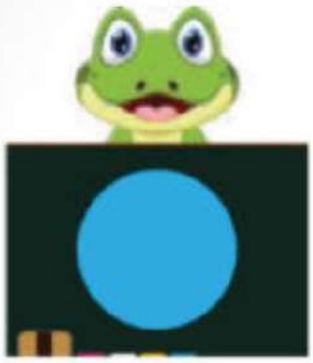

Name :

Example :

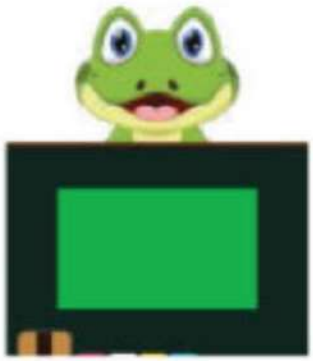

Name :

Example :

Date | Homework | Classwork

علمني بعلمك

Ordinal Numbers

Ordinal octopus.

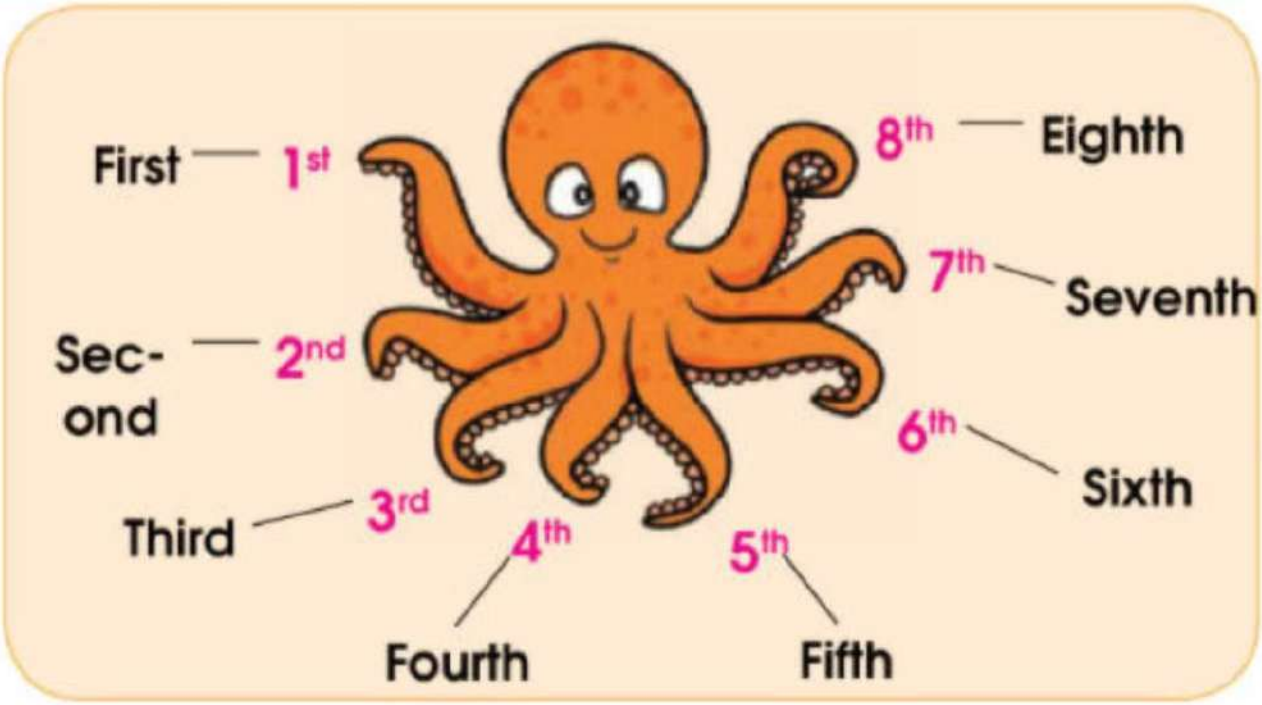

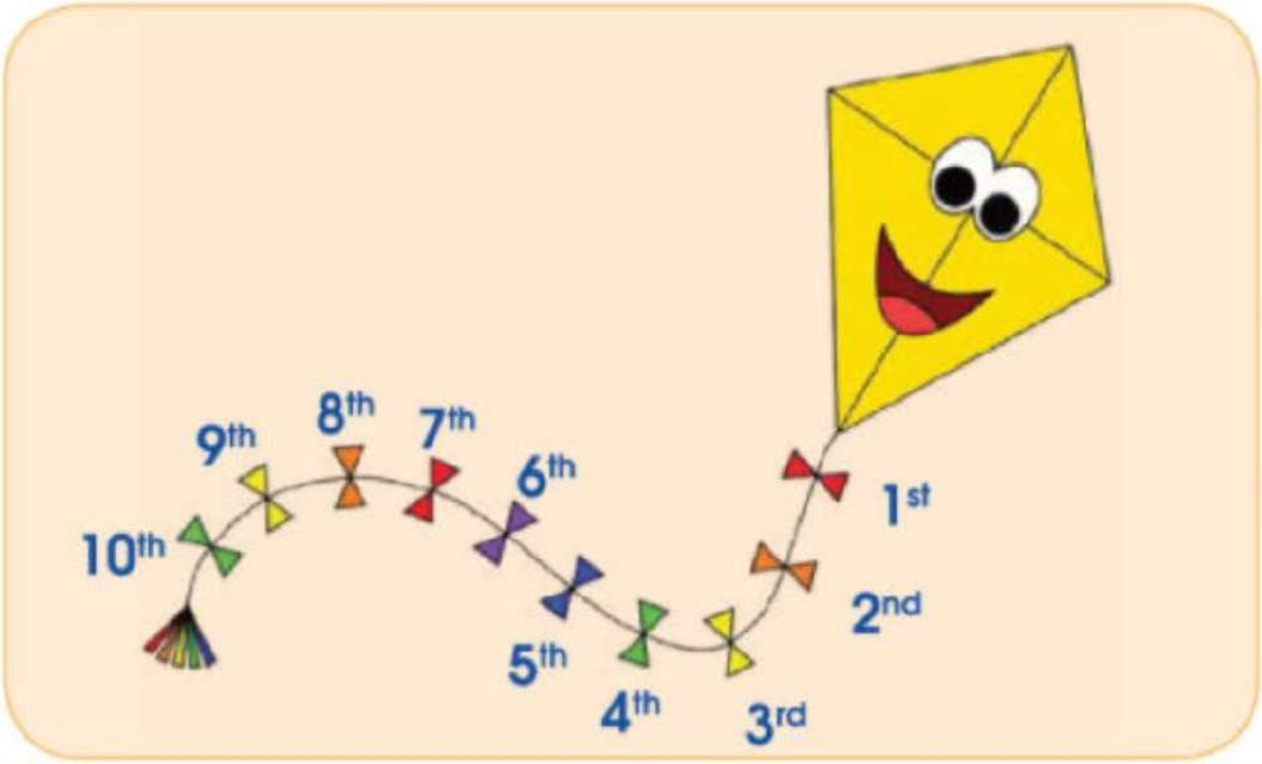

Date		Homework		Classwork	

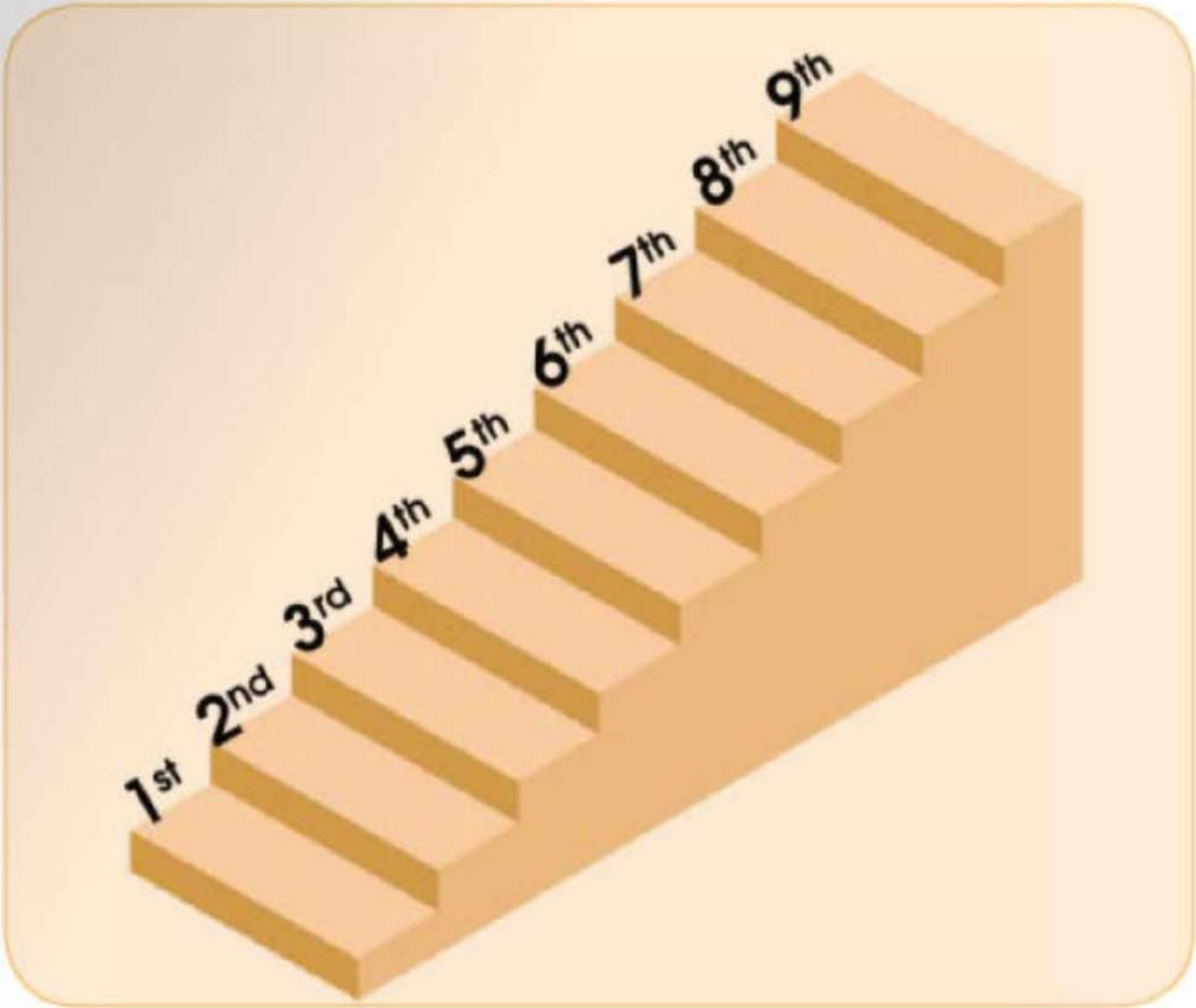

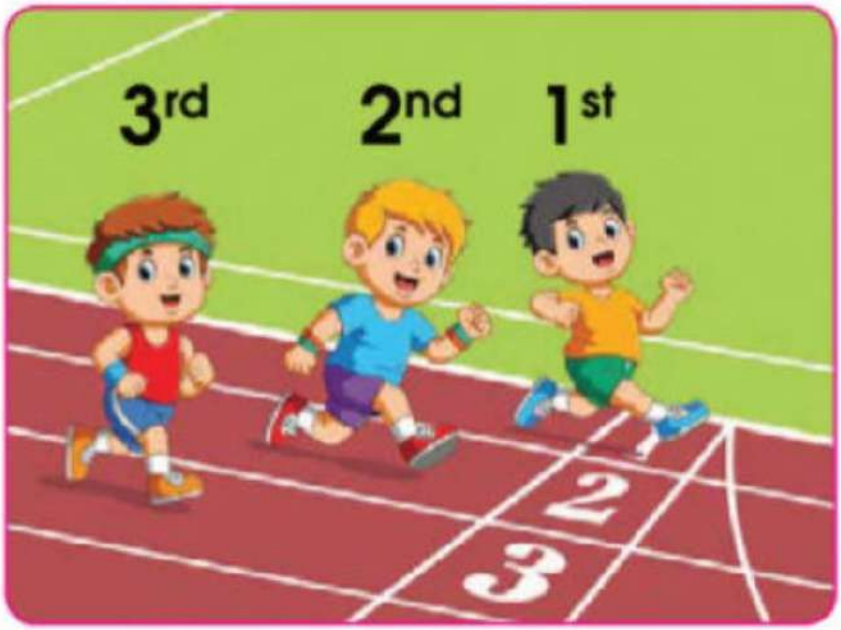

Date | Homework | Classwork

علمني بعلمك

The hungry catterpillar ate more.

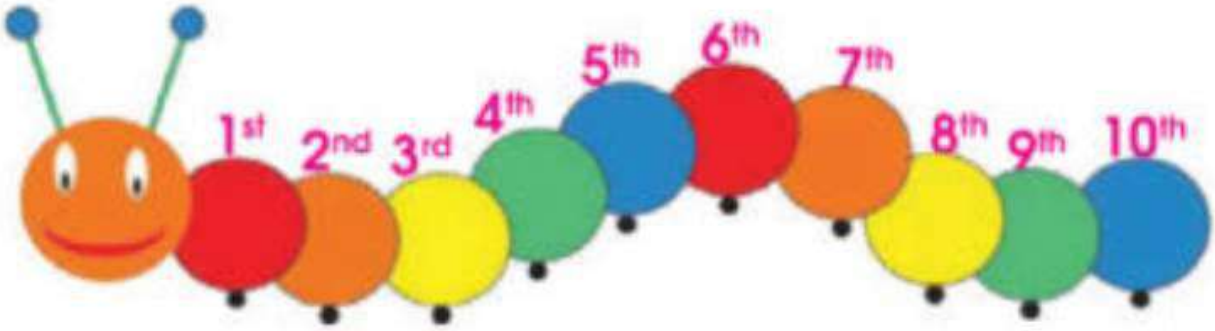

Look at this picture and ask questions.

Colouring zone.

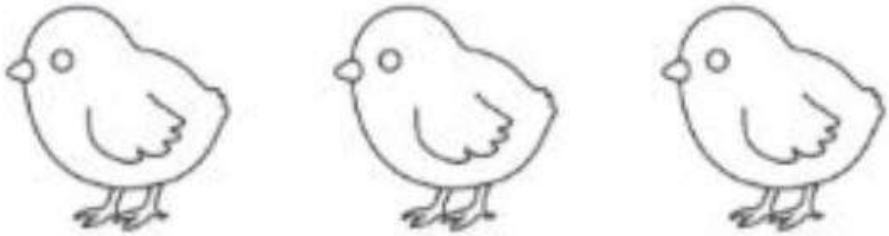

Colour the 1st chick.

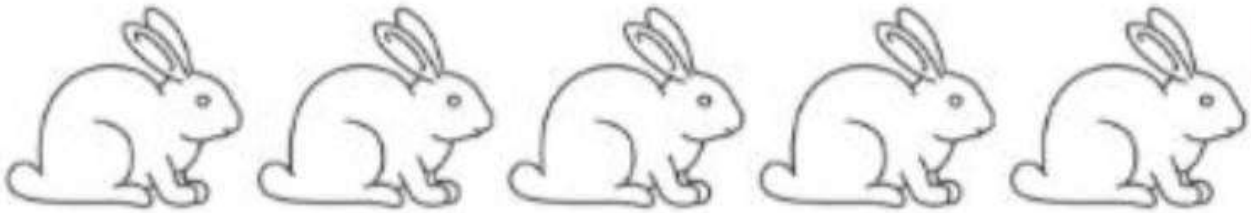

Colour the 2nd rabbit.

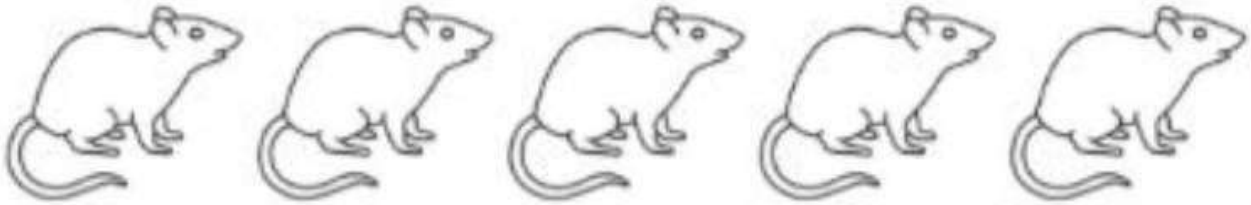

Colour the 4th mouse.

Date _____ Homework ☐ Classwork ☐

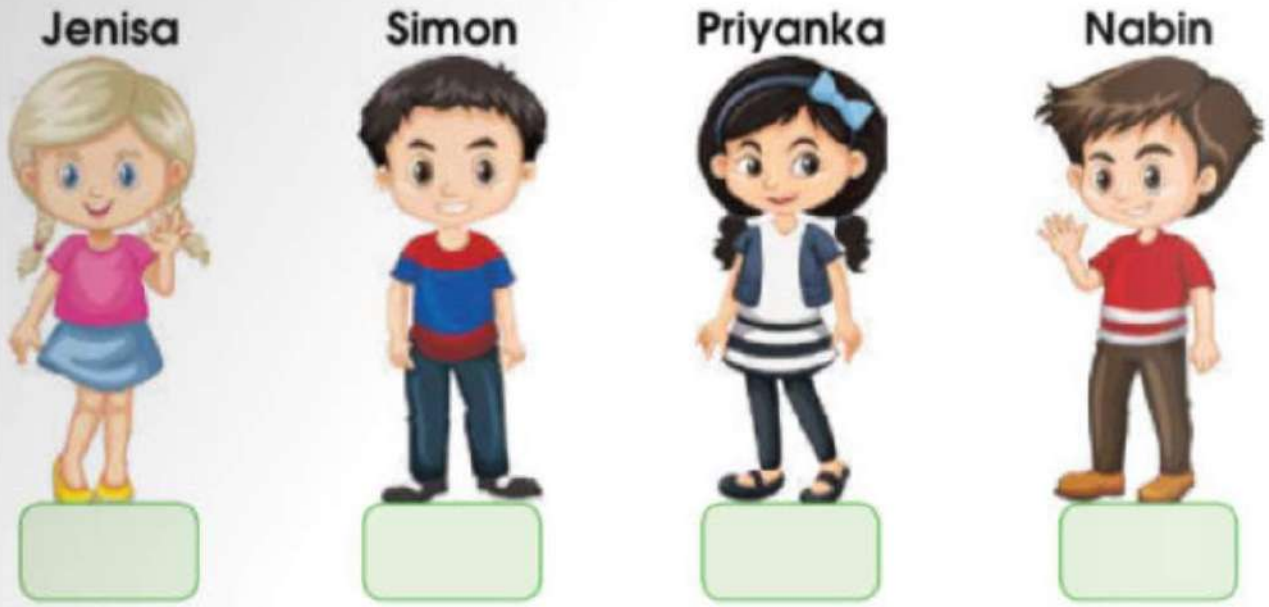

Discuss with children who is the first, second and third?

Cardinal numbers	Ordinal numbers
1	First
2	Second
3	Third
4	Fourth
5	Fifth
6	Sixth
7	Seventh
8	Eighth
9	Ninth
10	Tenth

Date Homework Classwork

علمني بعلمك

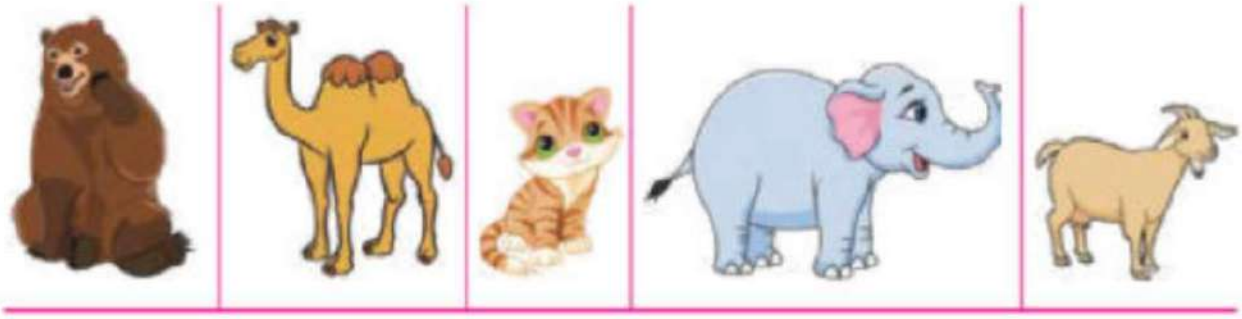

Look at the animals in the row. Write their positions with ordinal number and read the sentences below.

The 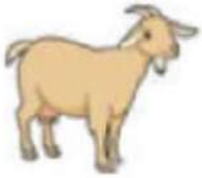 is in the _____ place.

The 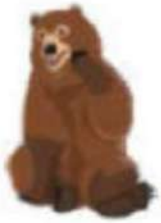 is in the _____ place.

The 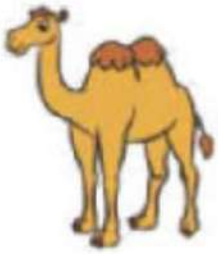 is in the _____ place.

The 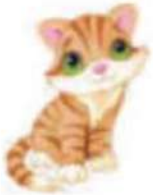 is in the _____ place.

The 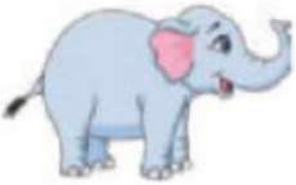 is in the _____ place.

Date _____ Homework ☐ Classwork ☐

Draw a line between the bird's position and ordinal numbers.

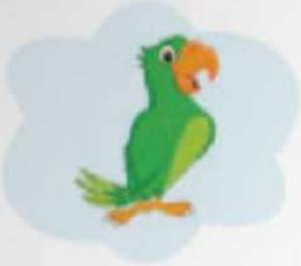

second

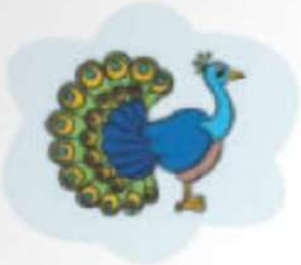

fourth

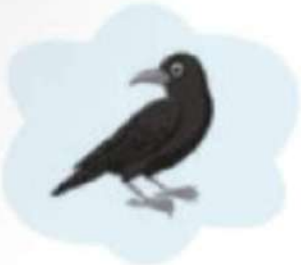

first

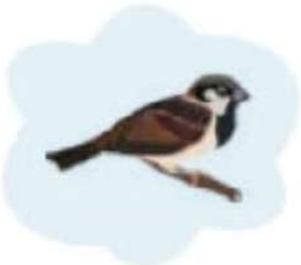

fifth

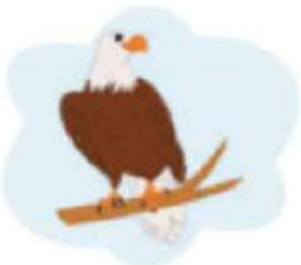

third

Date | Homework | Classwork

علمني بعلمك

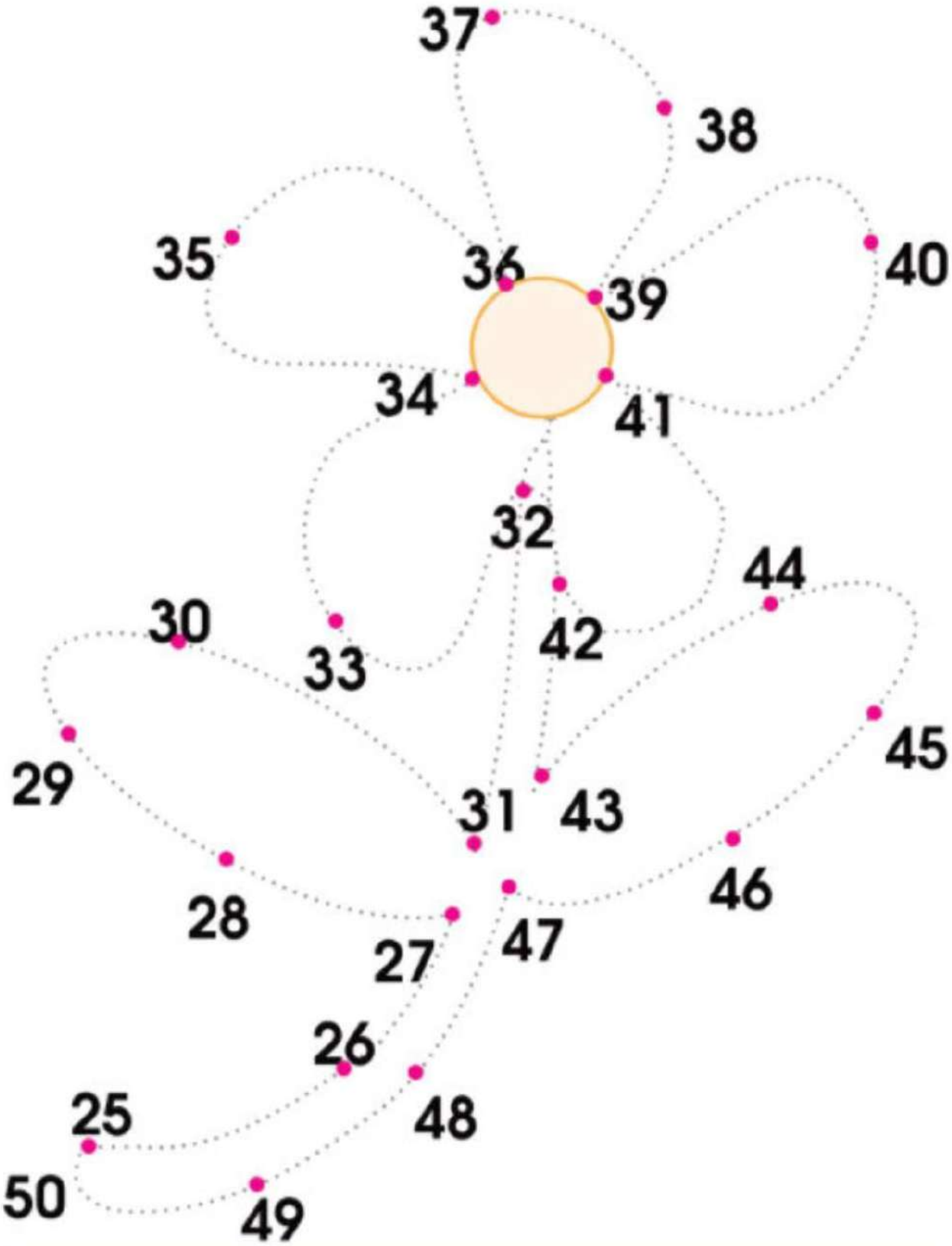

Join the dots and Colour the flower.

Date | Homework | Classwork

Days of the Week

Let's sing a song.

What do I do everyday?

Sunday is the first day of the week.
I play with my ball.

Monday is the second day of the week.
I play with my toy.

Tuesday is the third day of the week.
I play with my kitten.

Wednesday is the fourth day of the week.
I play with my puppy.

Thursday is the fifth day of the week.
I play with my chicken.

Friday is the sixth day of the week.
I play with my friends.

Saturday is the seventh day of the week.
I stay at home and clean all my clothes.

Date | Homework | Classwork

علمني بعلمك

Write the missing letters.

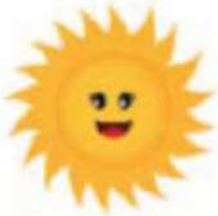

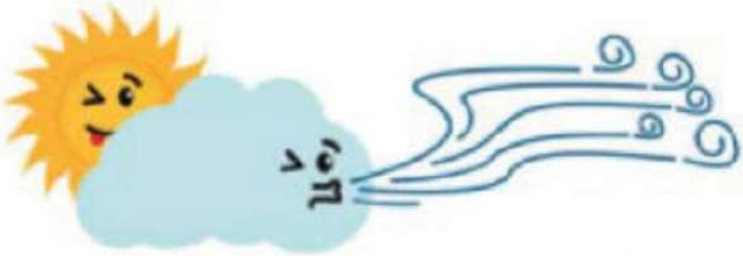

Su_d_y

Mo_d_y

Tue_d_y

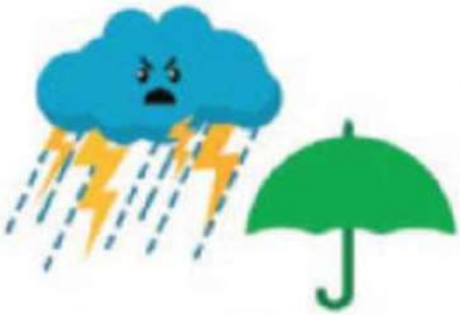

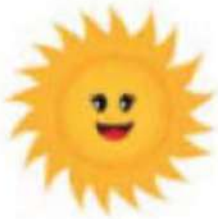

We_ne_d_y

Th_r_d_y

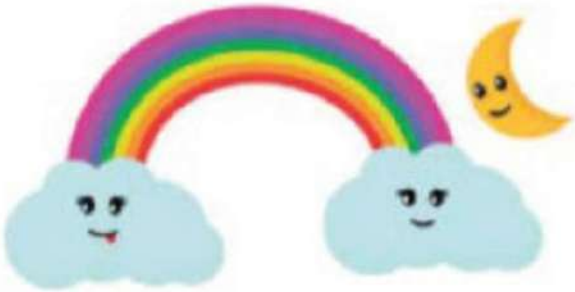

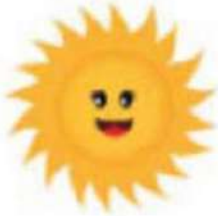

F__d_y

S_tu_d_y

Date		Homework		Classwork	

علّمني بعلمك

Less than

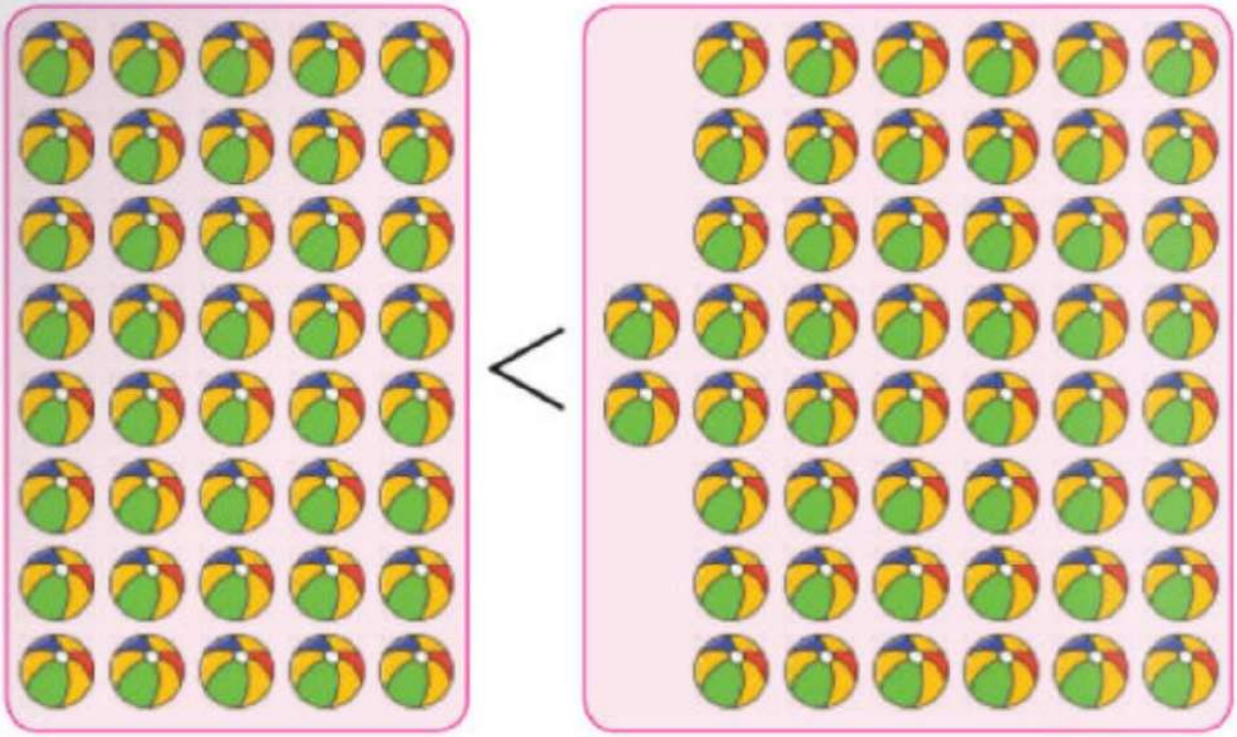

40 is less than 50.

40 < 50

Put the sign less than <.

25	<	35
28		34
50		55

17		24
27		31
77		67

Date _____ Homework ☐ Classwork ☐

علمني بعلمك

Greater than

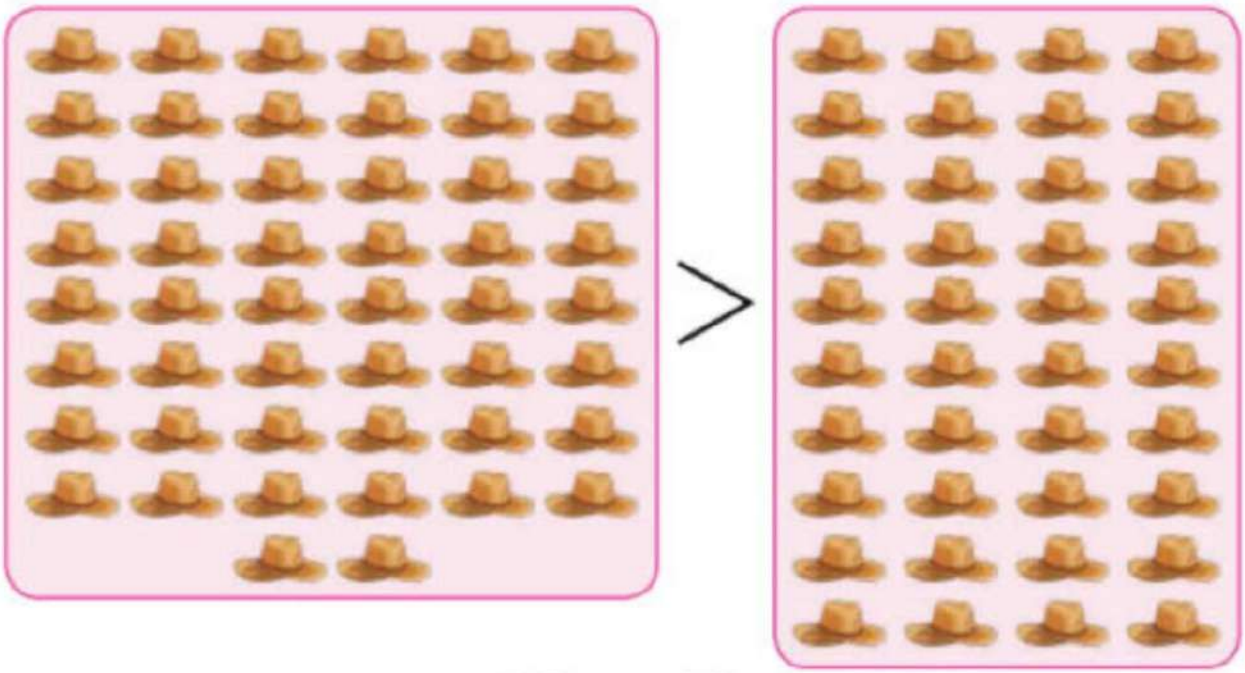

50 is greater than 40.

50 > 40

Put the sign greater than >.

15	>	10
25		23
40		37
40		49

40		35
21		19
50		47
50		40

Date | Homework | Classwork

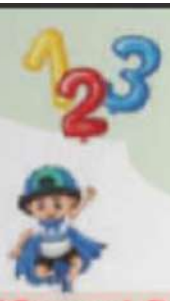

Equals to

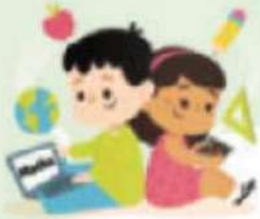

50 and 50 equals.

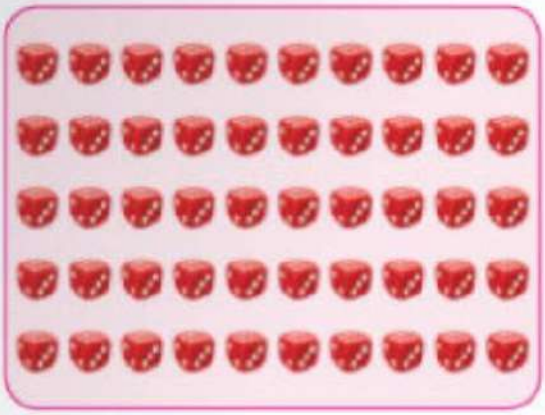

=

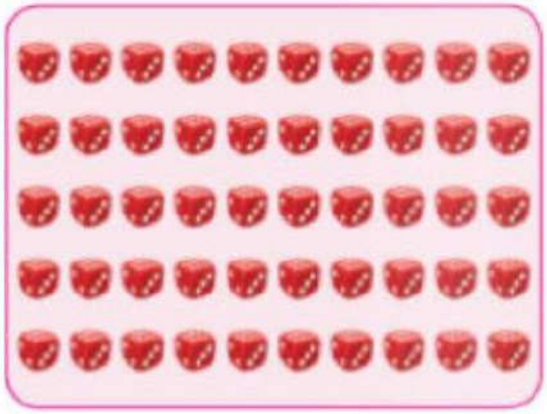

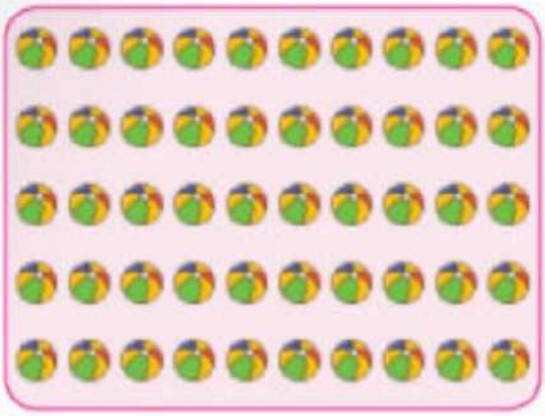

=

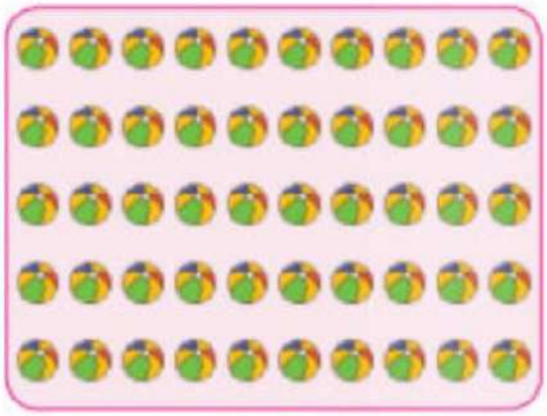

Put the sign equals to =.

10	=	10	20		20
15		15	17		17
11		11	45		45

Date _____ Homework ☐ Classwork ☐

علمني بعلمك

Put the correct sign > < = .

7	◯	1	4	◯	2
4	◯	3	7	◯	7
4	◯	4	18	◯	18
6	◯	1	42	◯	12
24	◯	13	17	◯	77
14	◯	34	8	◯	18
47	◯	11	2	◯	10
44	◯	13	7	◯	27
14	◯	24	18	◯	28

Date _____ Homework ☐ Classwork ☐

علمني بعلمك

Rhymes

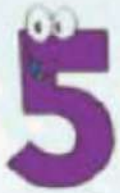

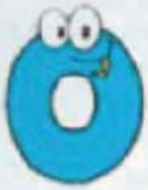

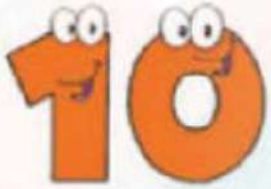

Zero five ten
Zero five ten
Zero five ten
Zero five ten

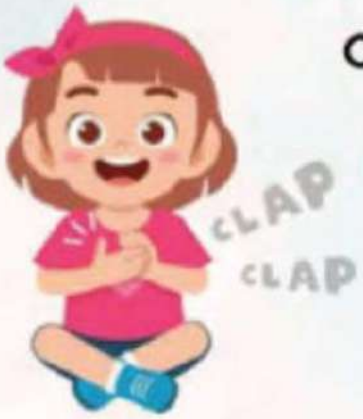

Clap your hands and
Count again.

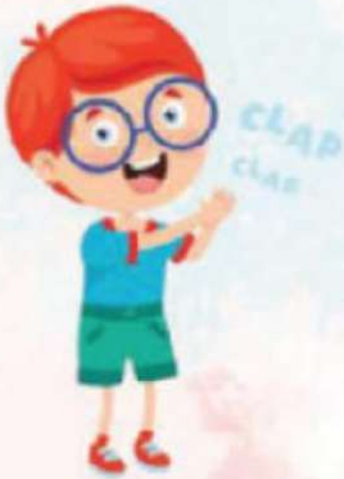

Zero five ten
Zero five ten
Zero five ten
Zero five ten

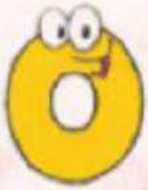

Clap your hands
And count again.

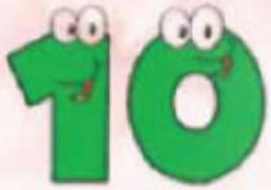

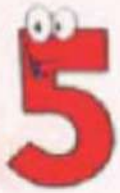

Ascending and Descending order

Let's play a game.

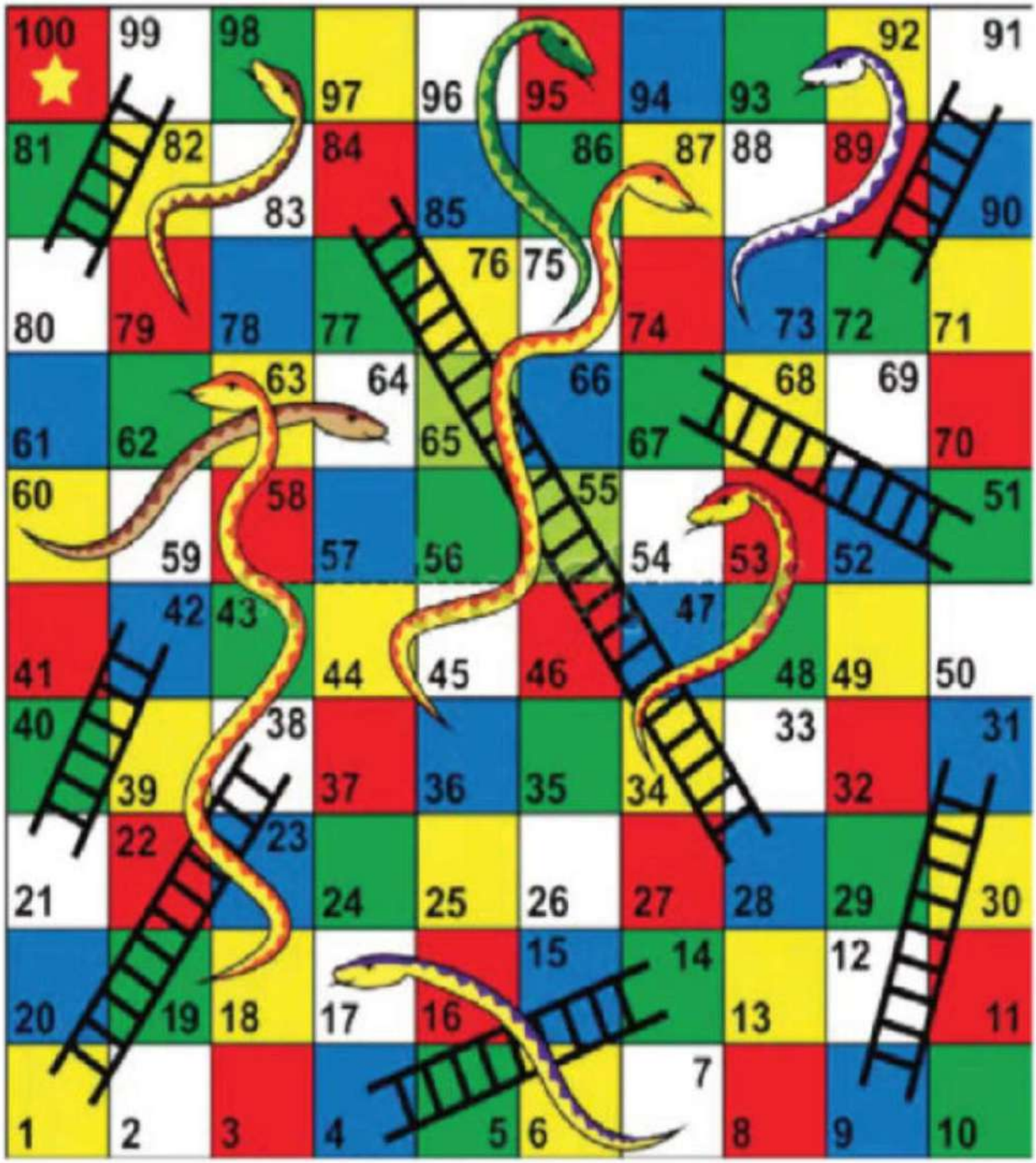

Date _____ Homework ☐ Classwork ☐

Smaller to bigger is called ascending order.

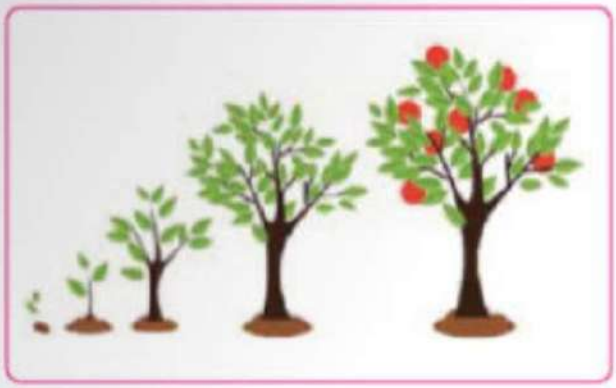

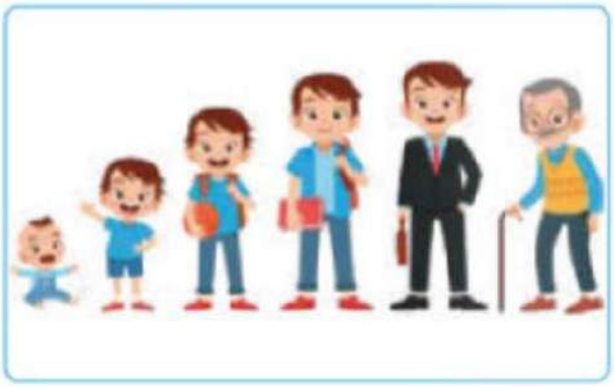

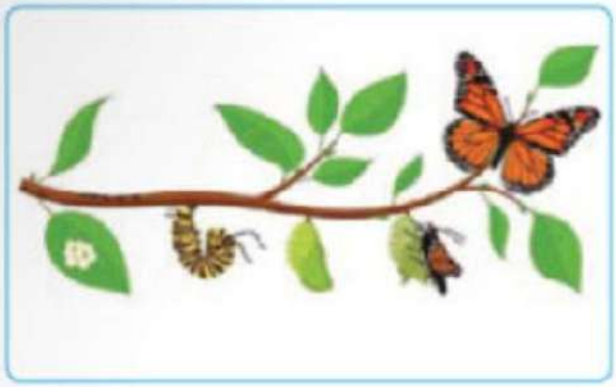

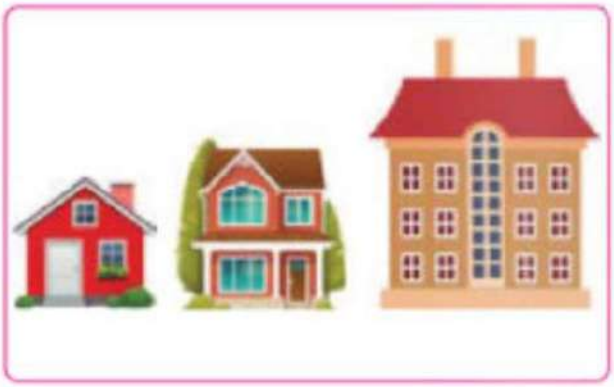

Bigger to smaller is called descending order.

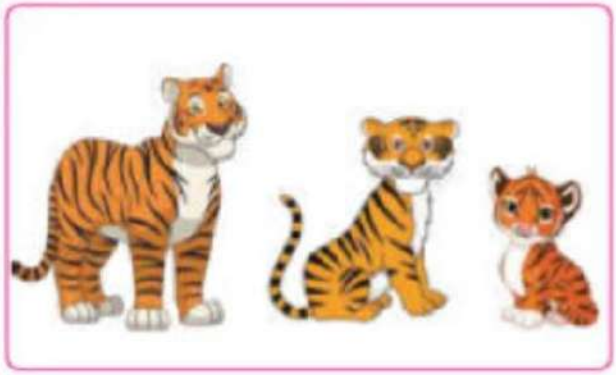

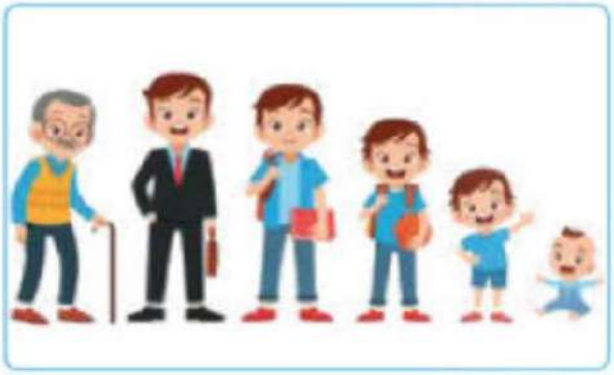

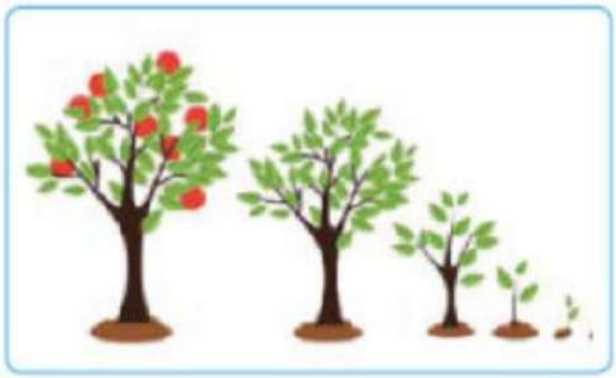

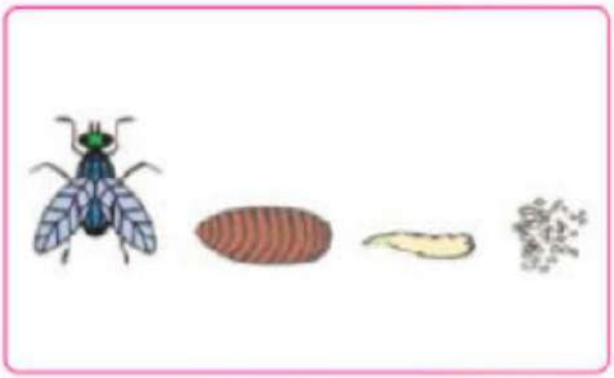

Date		Homework		Classwork	

علمني بعلمك

Let's see and write.

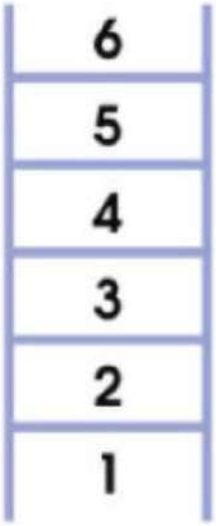

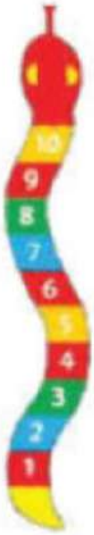

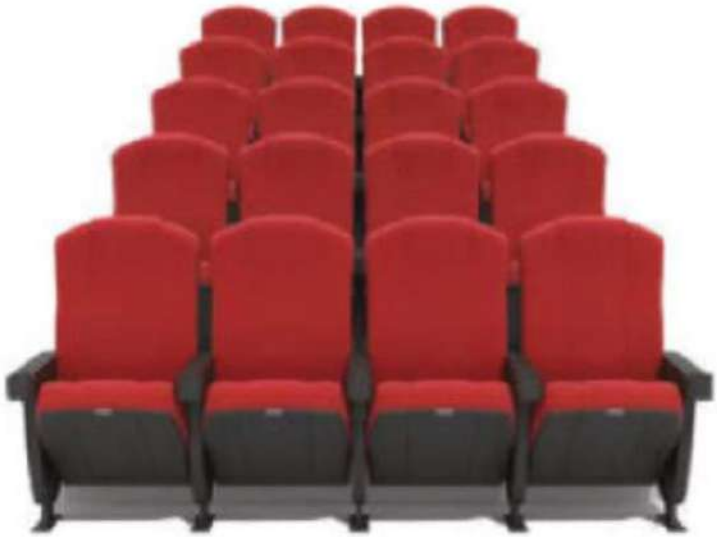

Write the numbers in an ascending order.

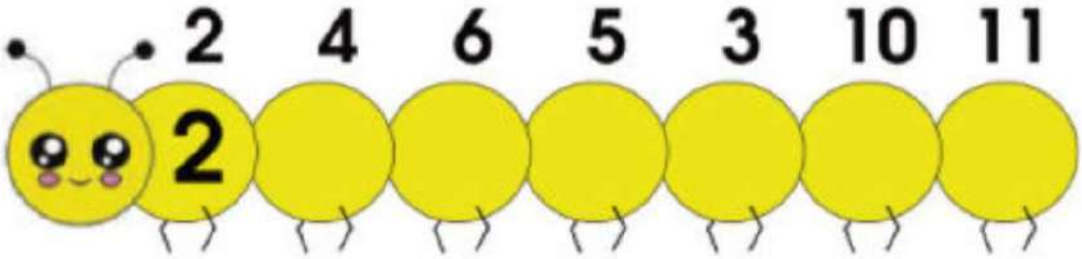

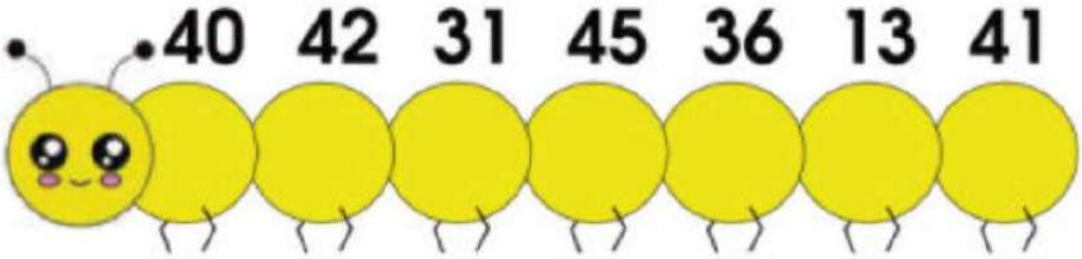

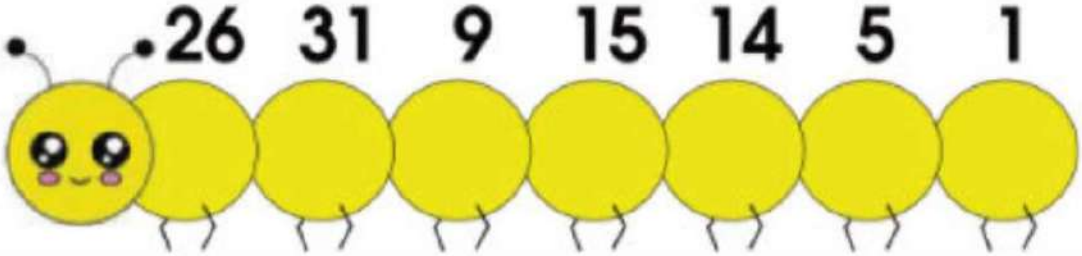

Date | Homework | Classwork

Reverse number

Counting back in ones upto ten.

10	9	8	7	6	5	4	3
9	8	7	6	5	4	3	2
8	7	6	5	4	3	2	1
7	6	5	4	3	2	1	0

Let's see.

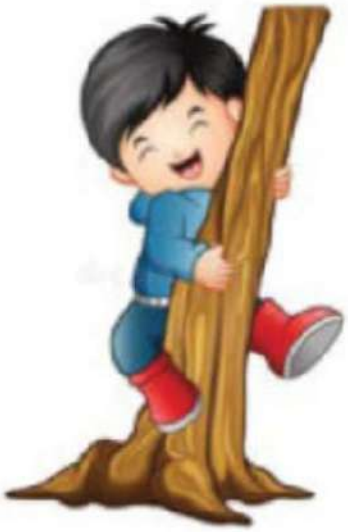

13
12
11
10
9
8
7

6
5
4
3
2
1
0

Date | Homework | Classwork

علمني بعلمك

Write the numbers in a descending order.

8 5 6 4 3 2 1

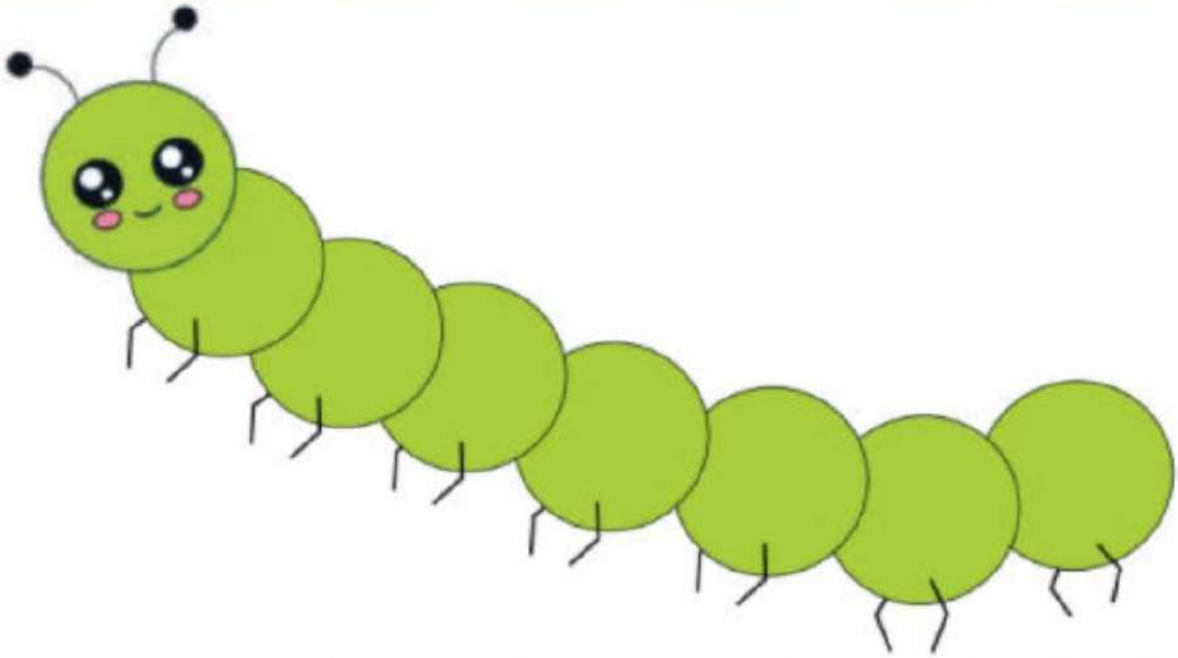

9 7 6 4 10 2 5

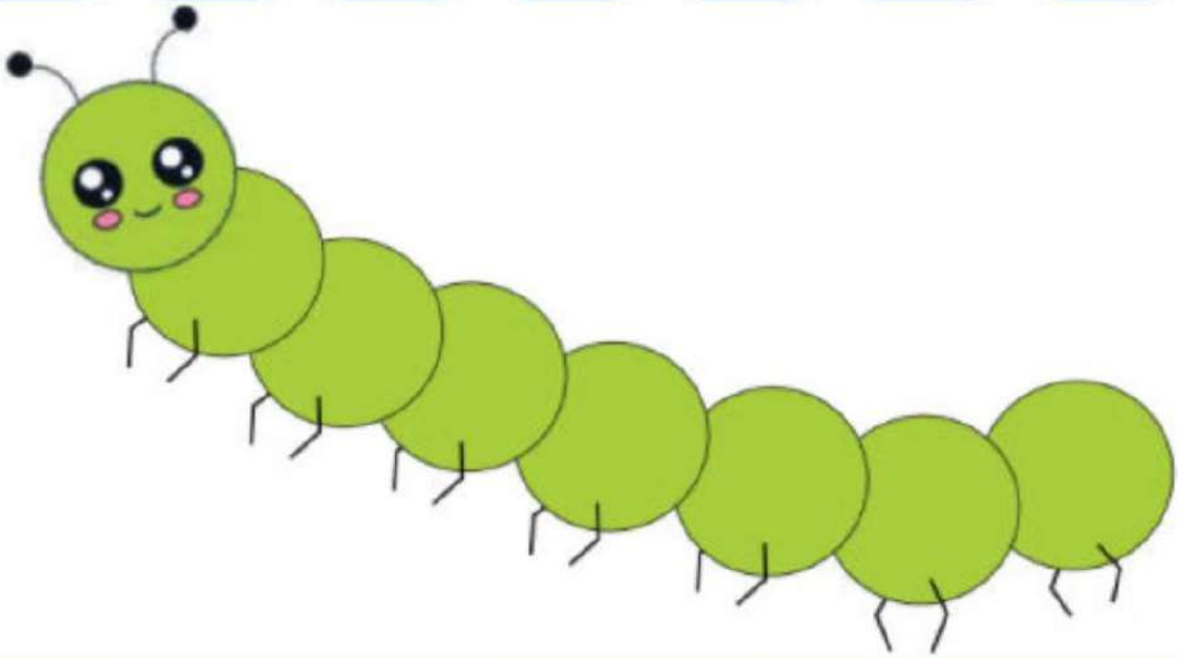

Date Homework Classwork

Funny clown

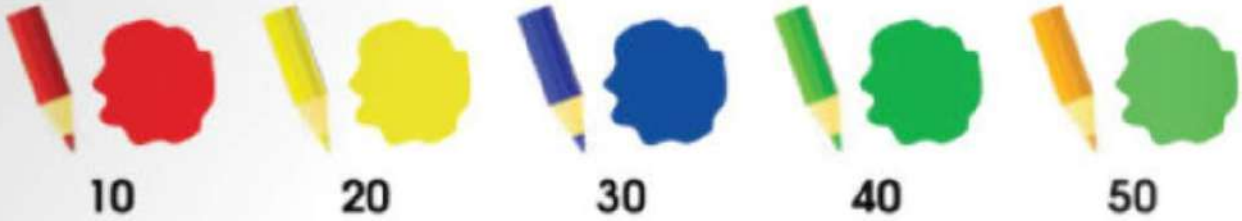

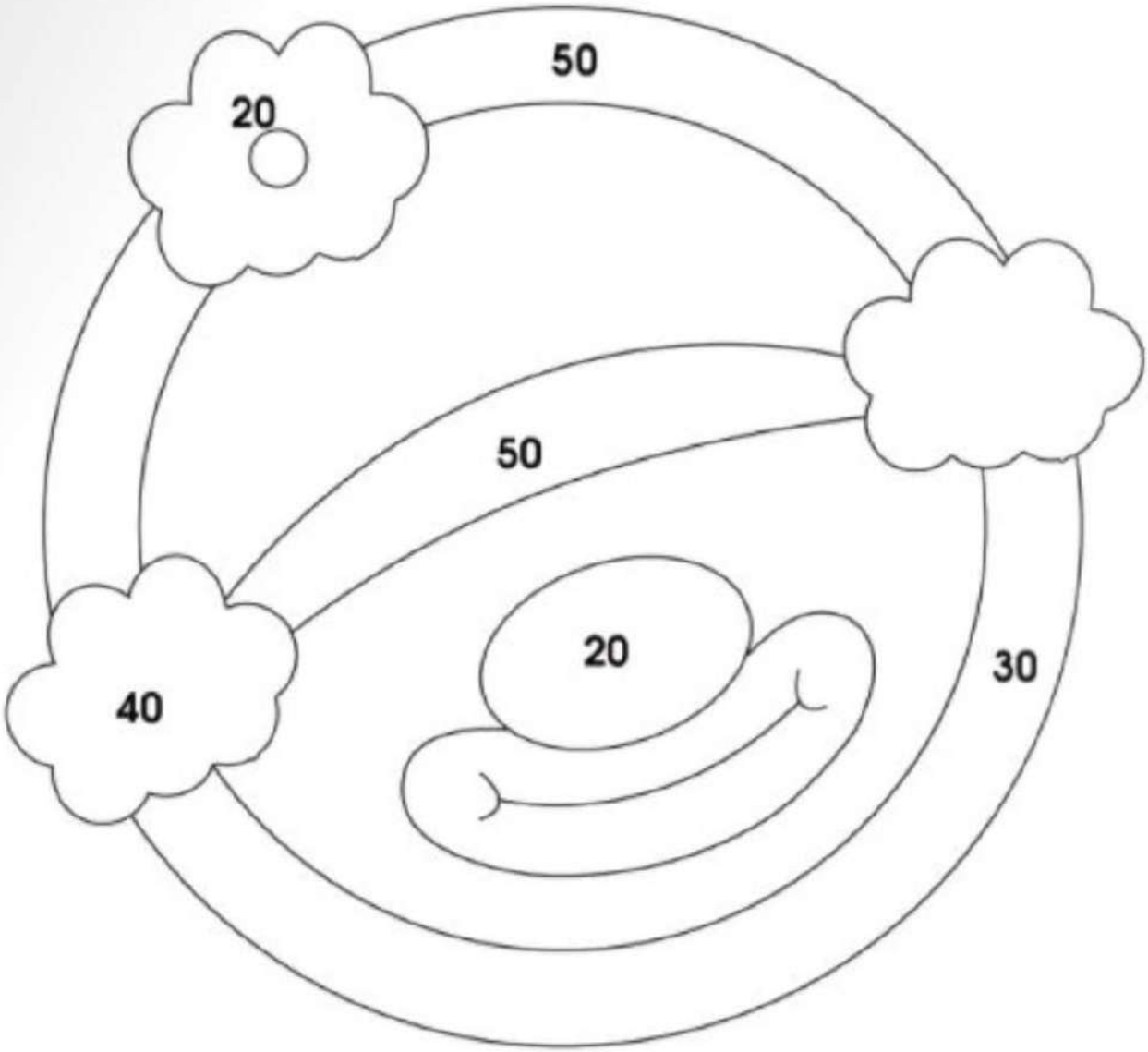

Use the colour code to colour the funny clown.

Date | Homework | Classwork

علمني بعلمك

I can count.

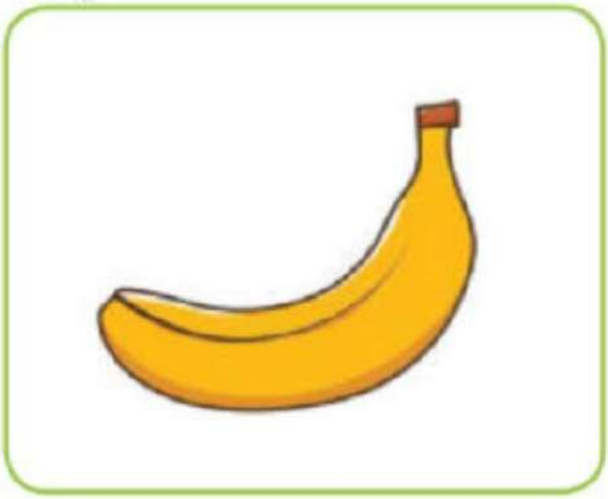

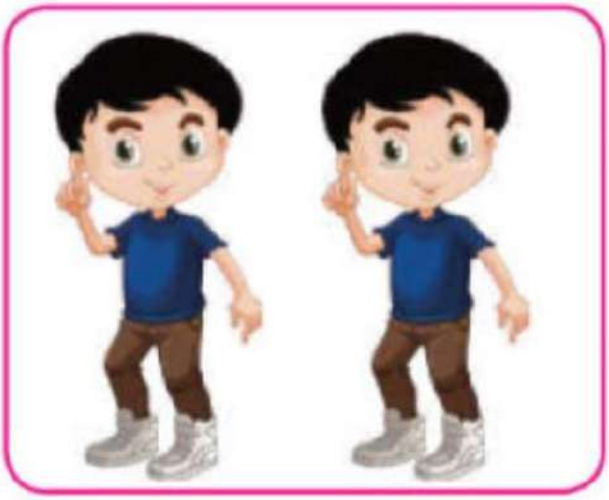

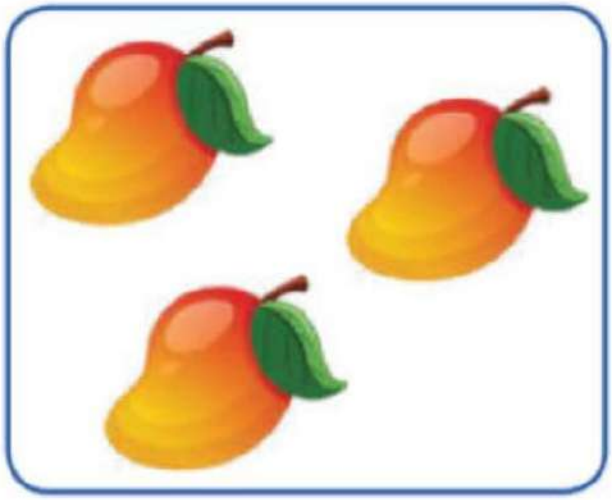

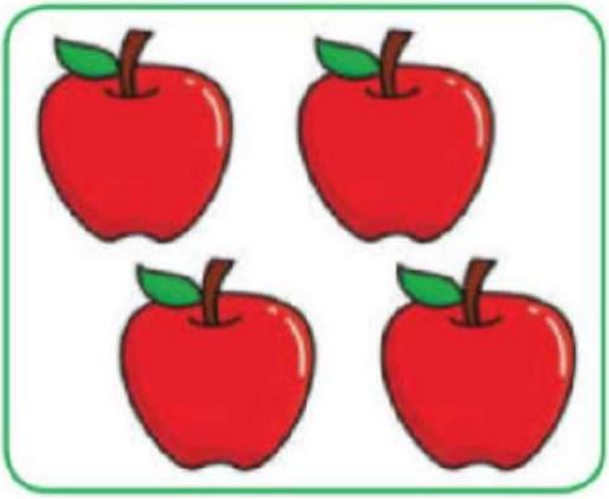

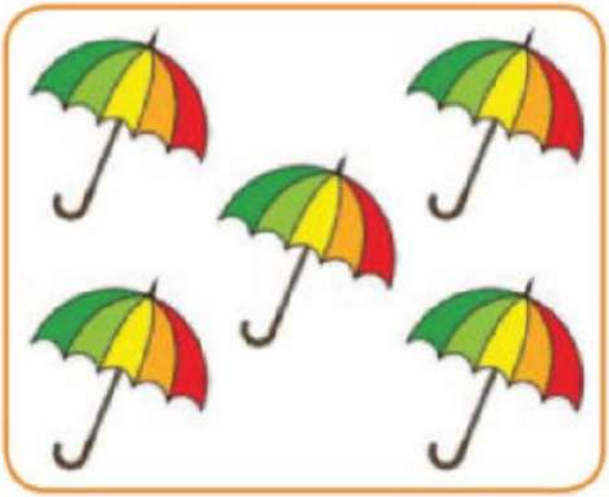

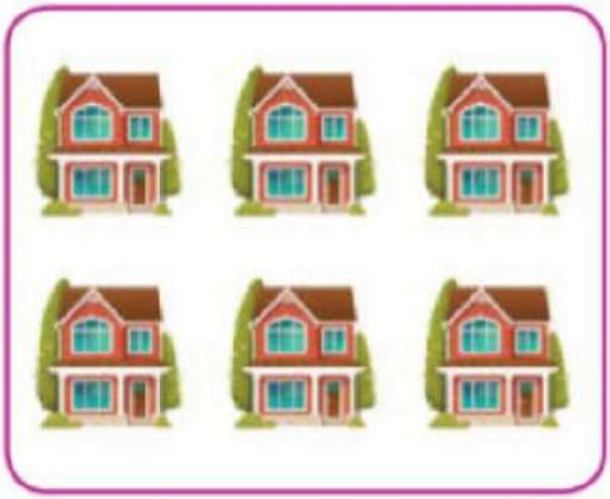

Date _____ Homework ☐ Classwork ☐

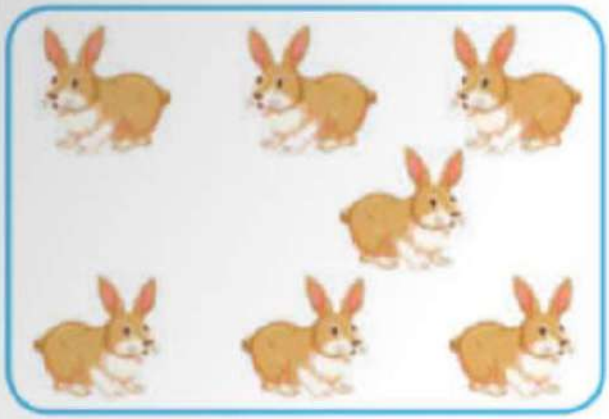

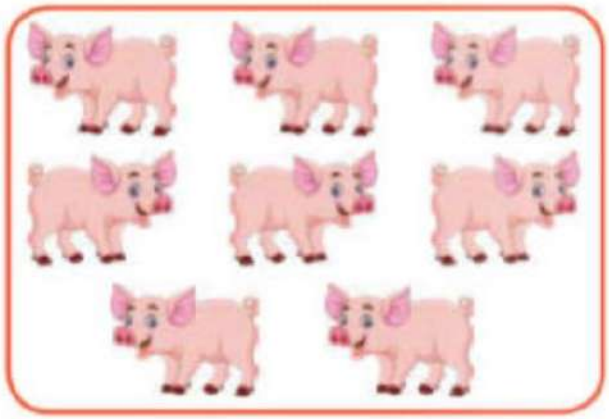

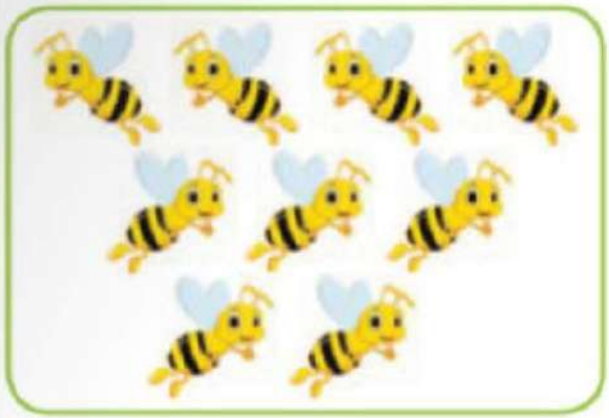

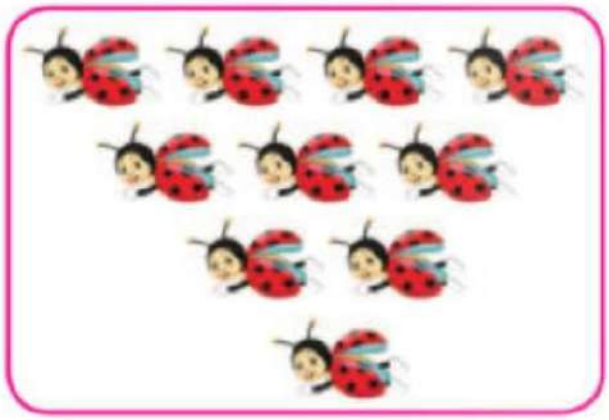

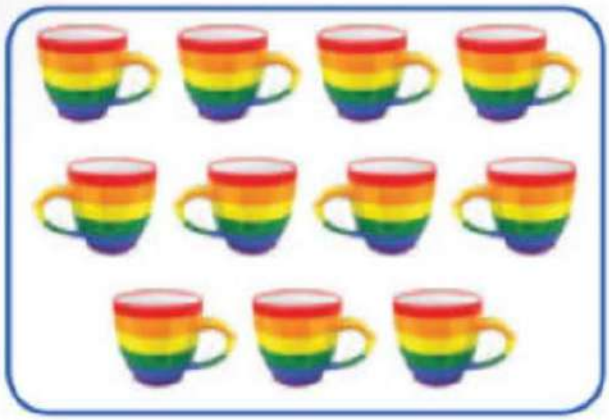

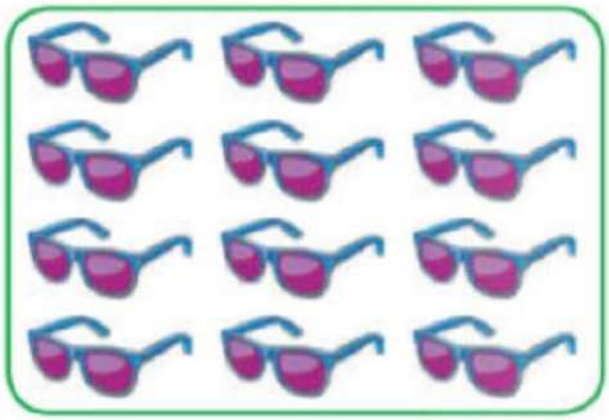

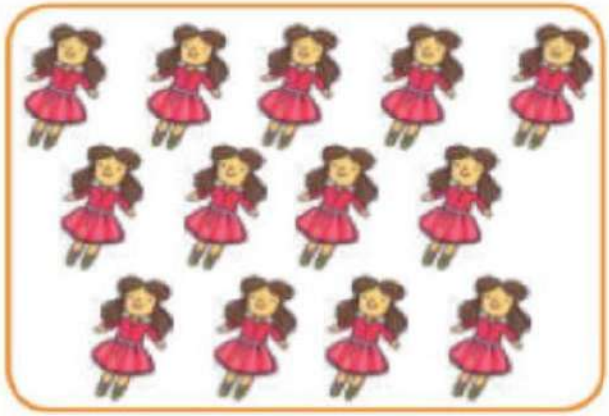

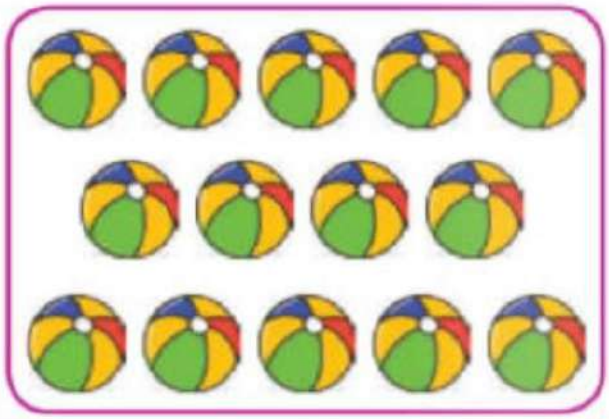

Date | Homework | Classwork

علّمني بعلمك

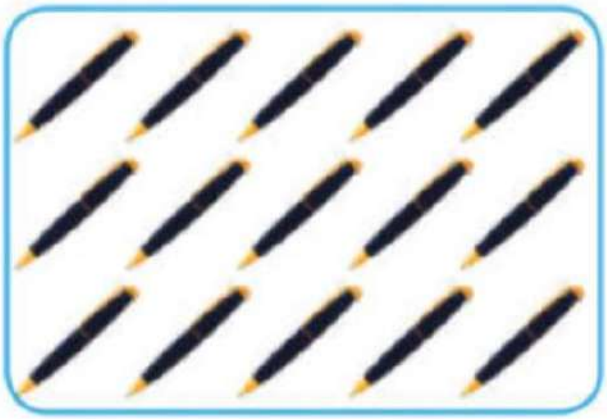

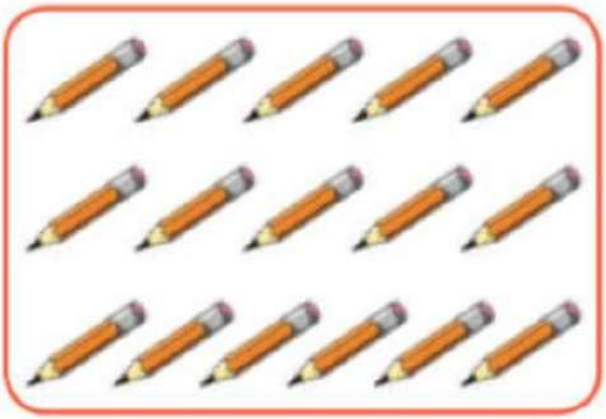

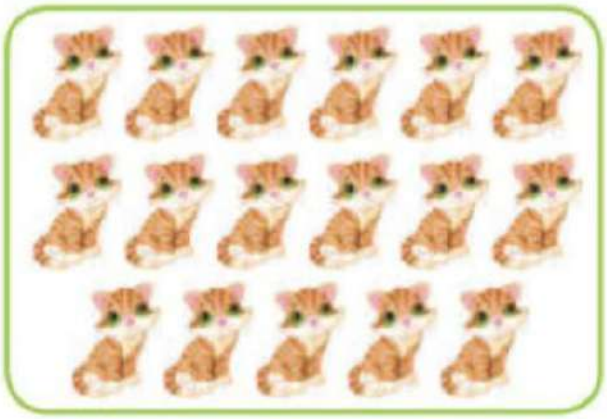

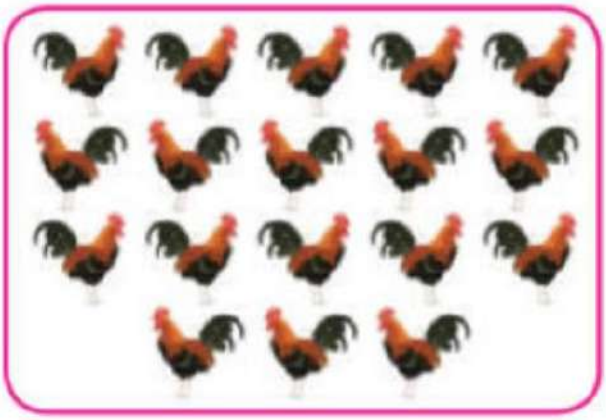

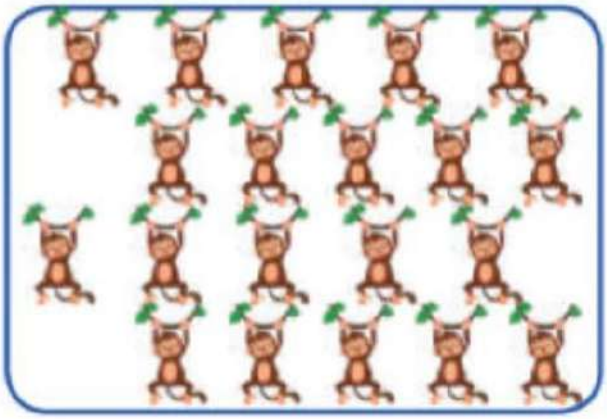

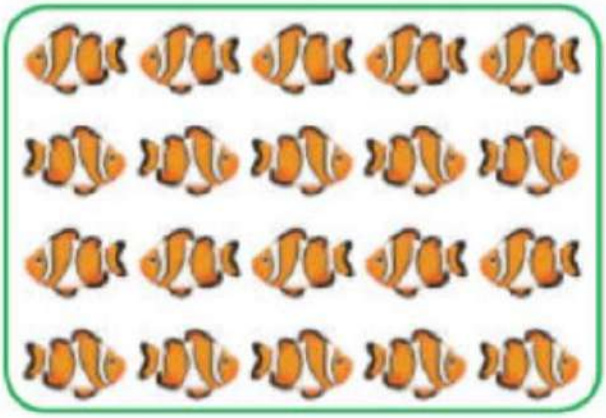

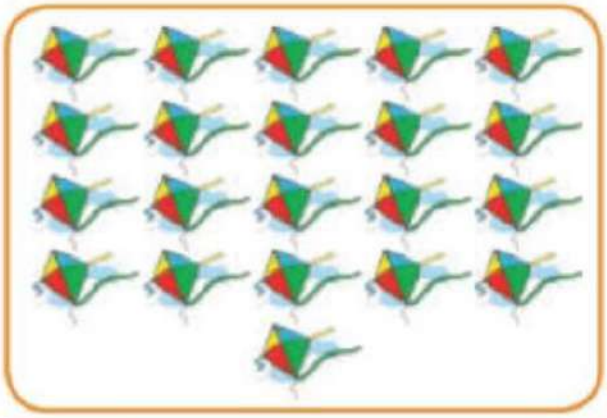

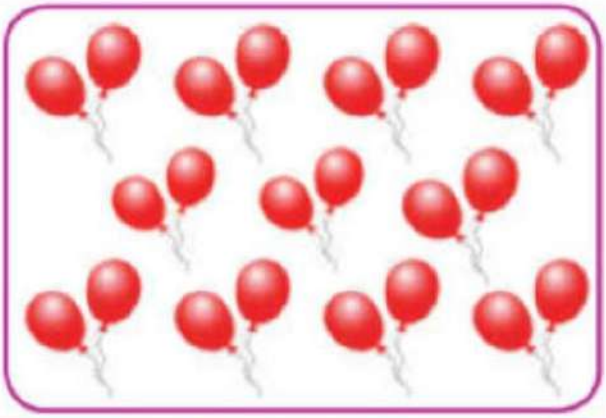

Date | Homework | Classwork

علمني بعلمك

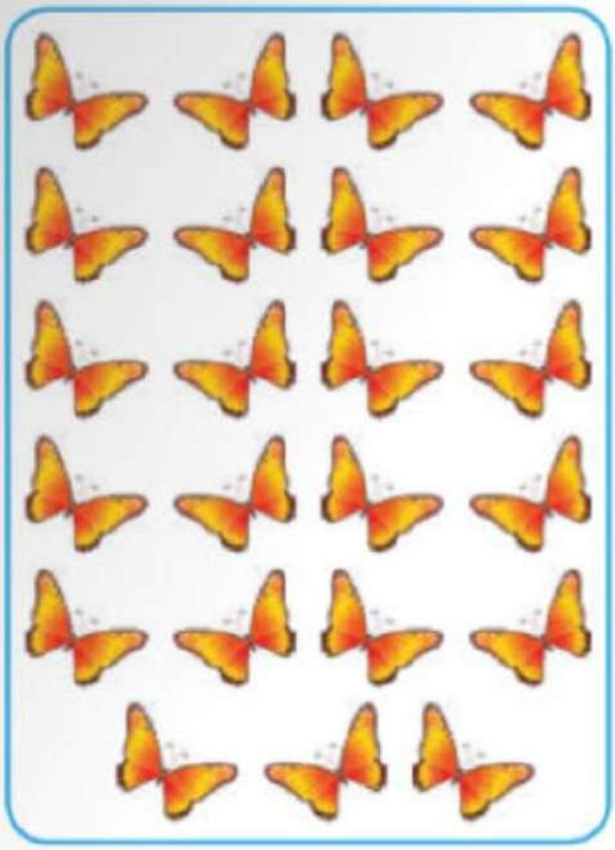

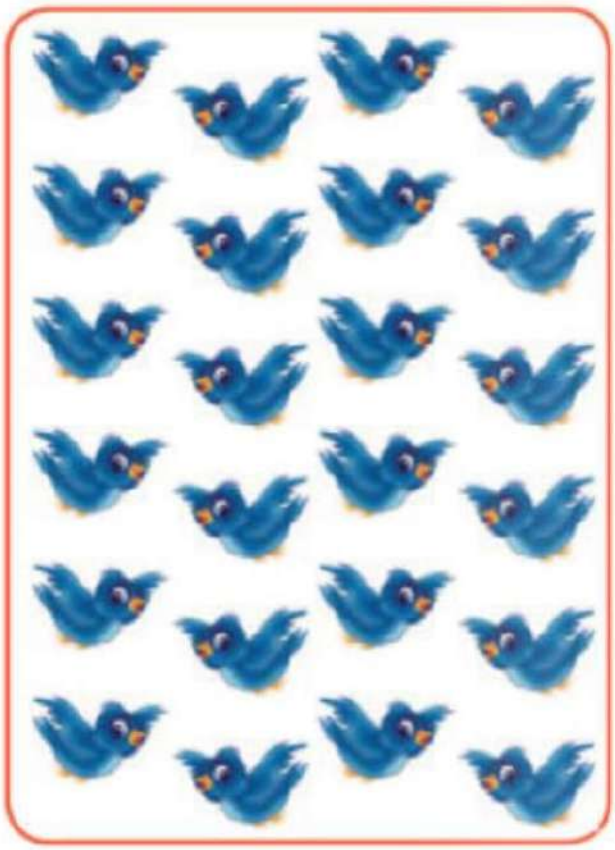

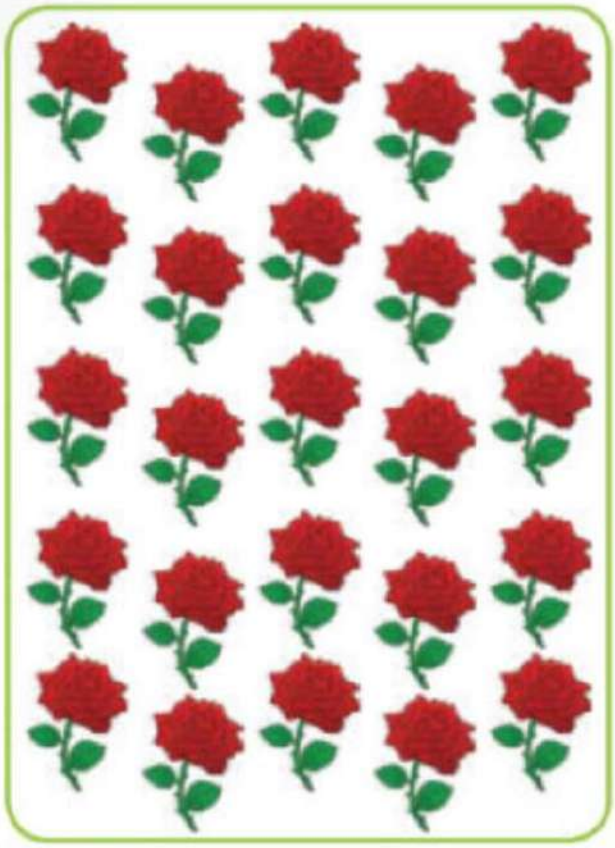

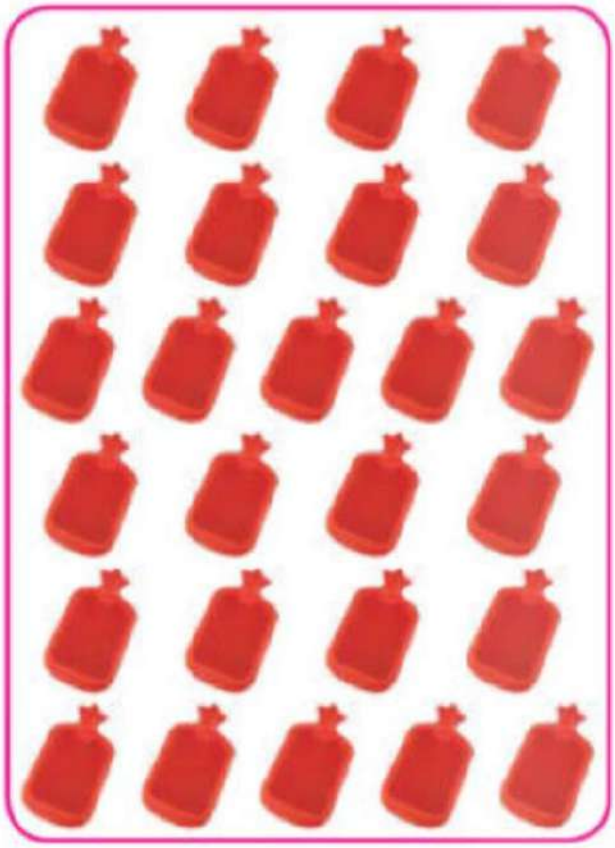

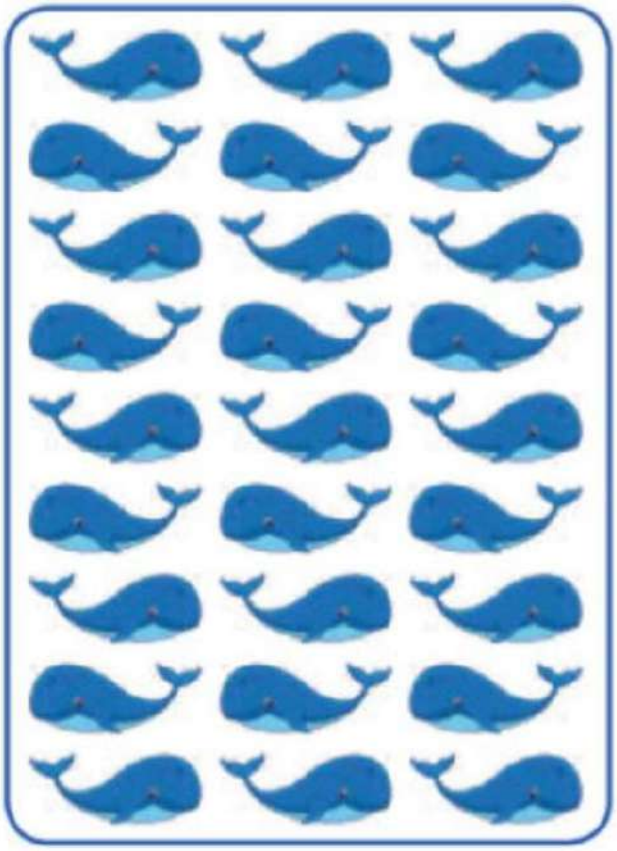

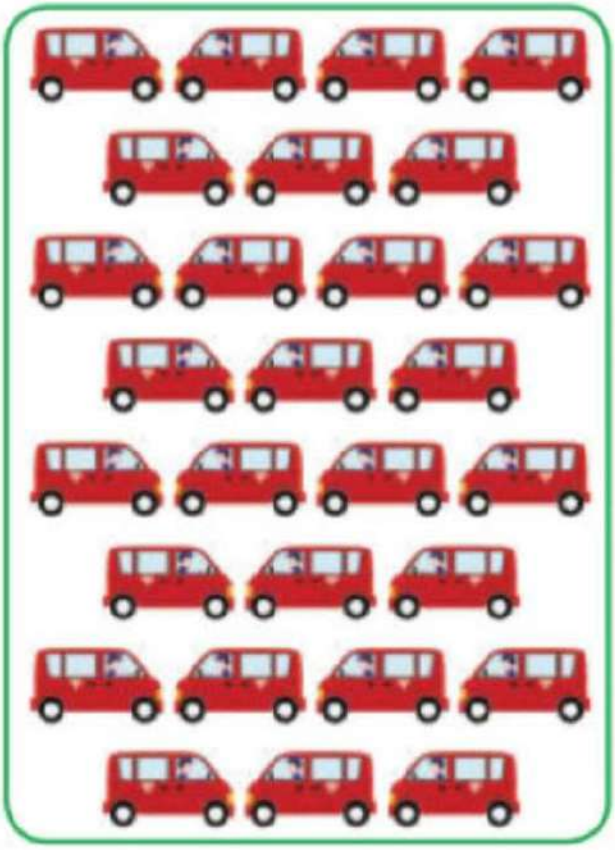

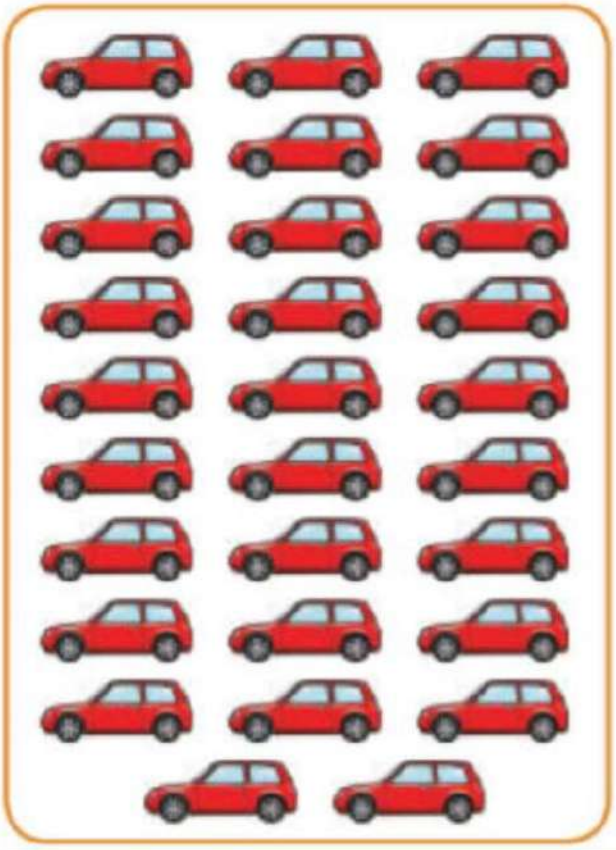

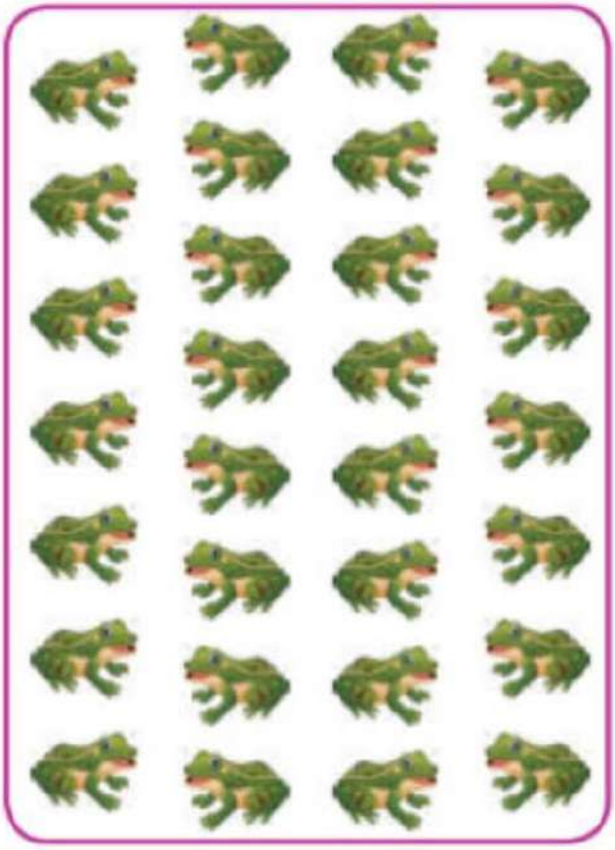

Date | Homework | Classwork

علّمني بعلمك

Date | Homework | Classwork

Number counting

Count and Colour the correct number.

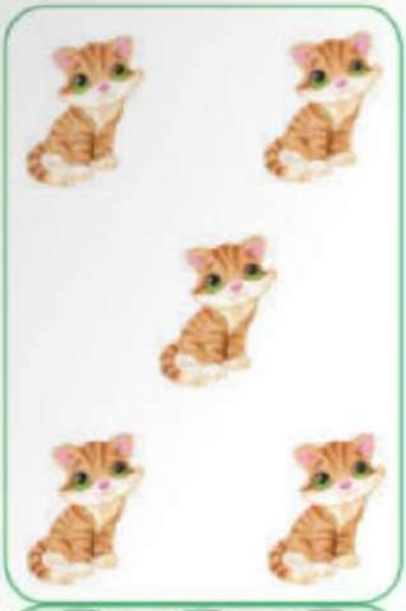

4 5 6

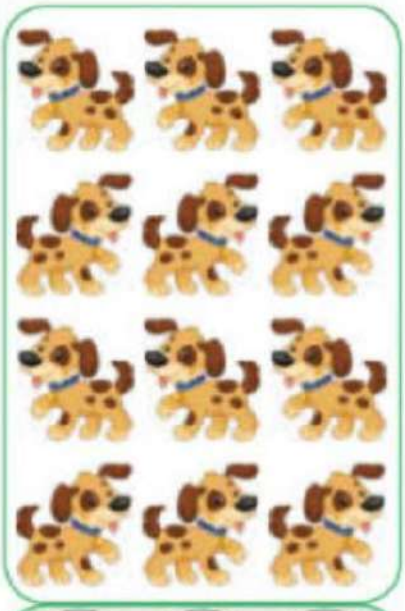

14 16 15

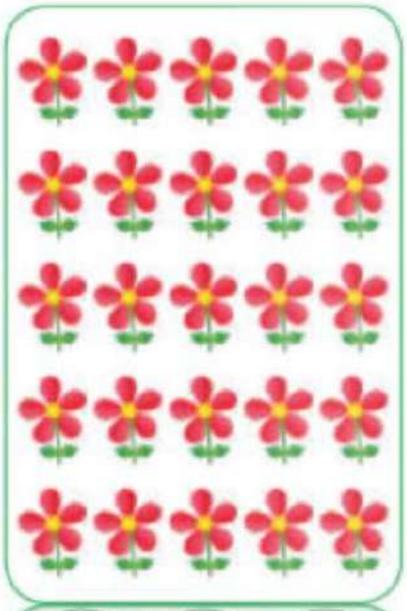

25 35 15

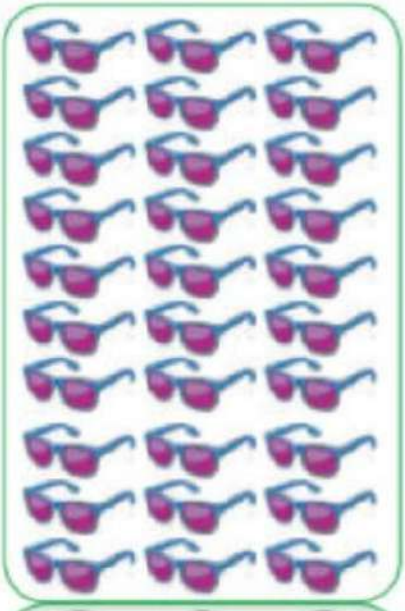

20 30 10

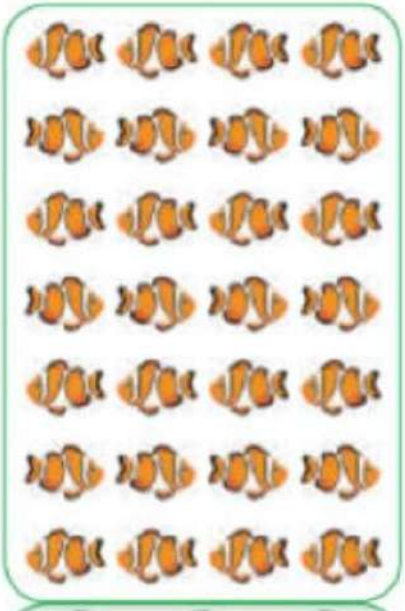

27 18 28

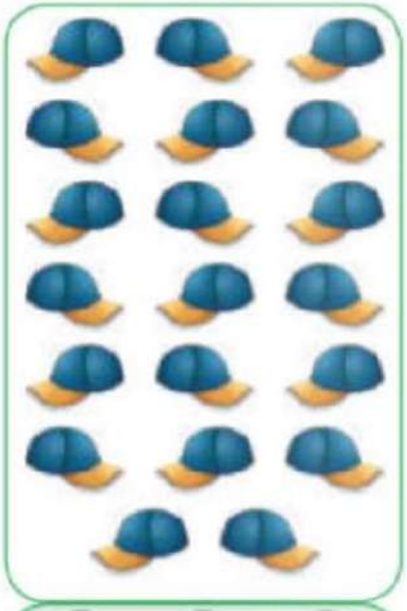

15 19 20

Date Homework Classwork

Count and write. One has been done for you.

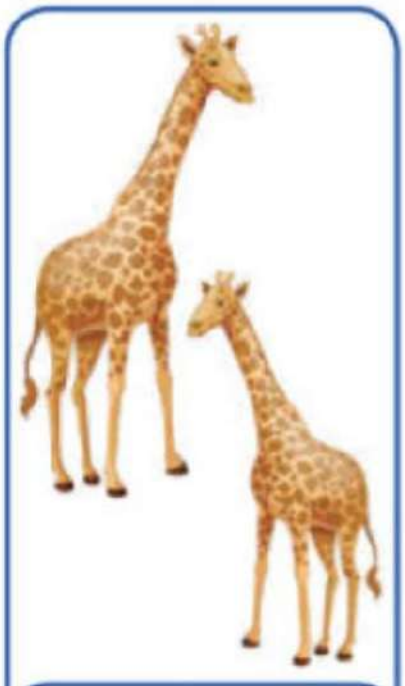

2

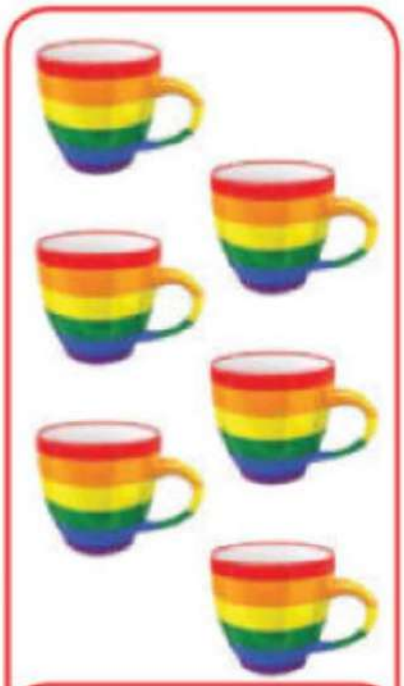

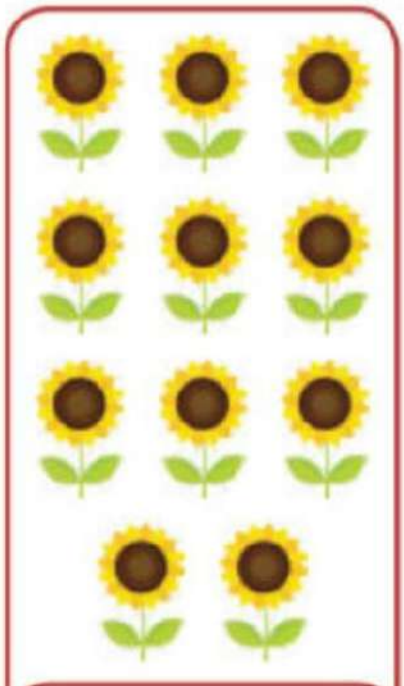

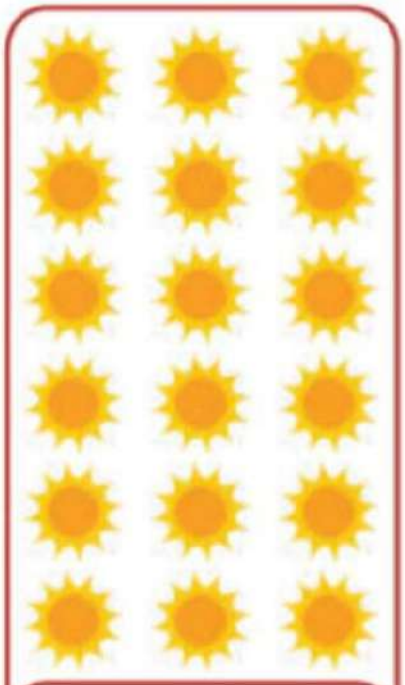

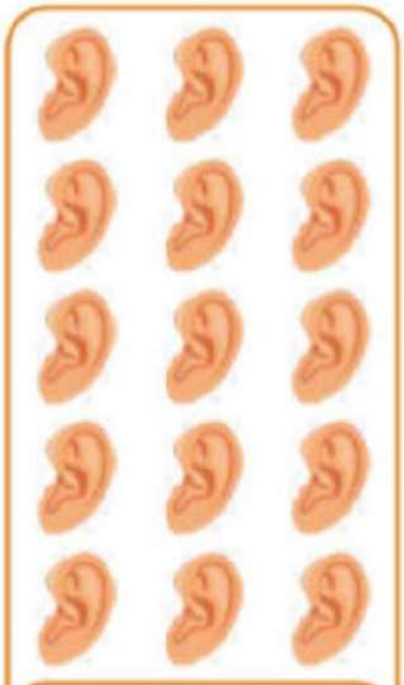

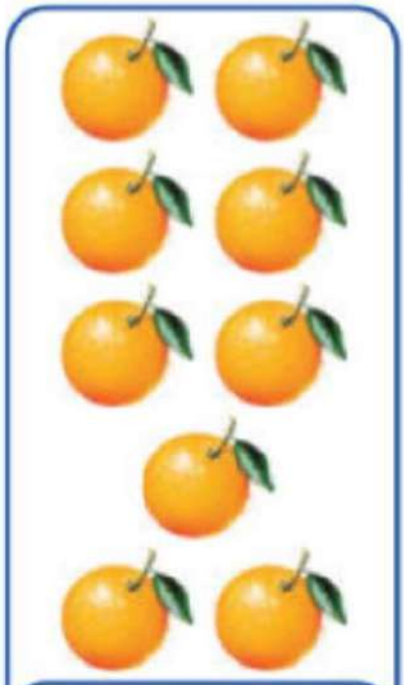

Date | Homework | Classwork

علّمني بعلمك

Count how many shapes are here and write it down.

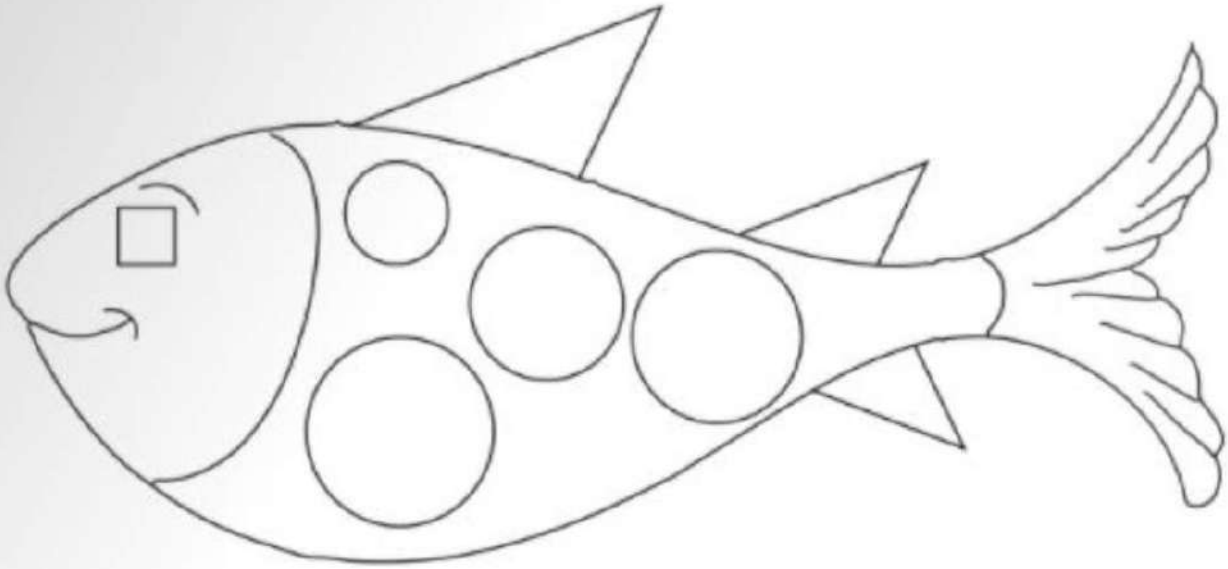

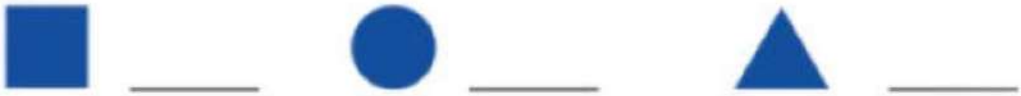

Count by 2's and write the missing numbers inside the circles.

2 8 14

20

30 40

50

Date Homework Classwork

علمني بعلمك

Comparison

Let's see, discuss and say.

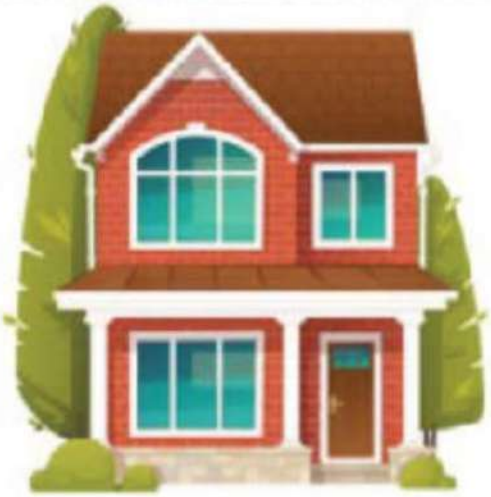

Big

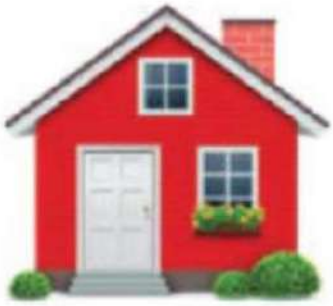

Small

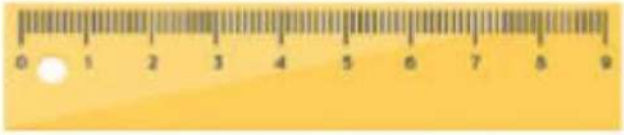

Long

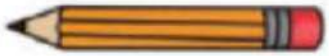

Short

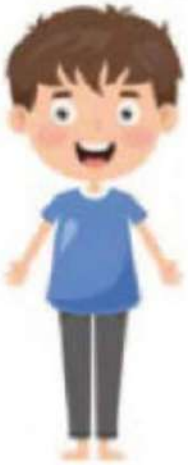

Tall

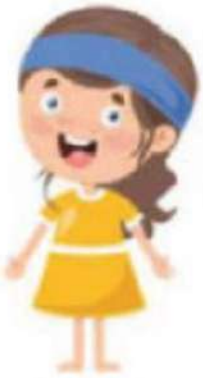

Short

Date | Homework | Classwork

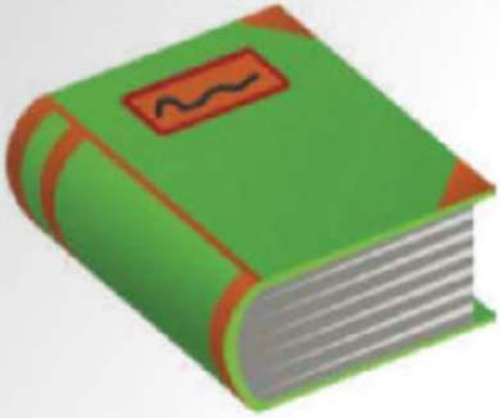

Thick

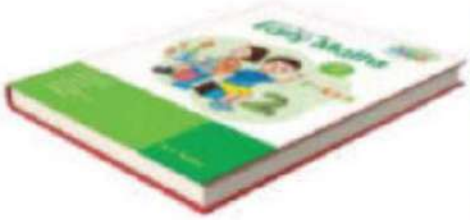

Thin

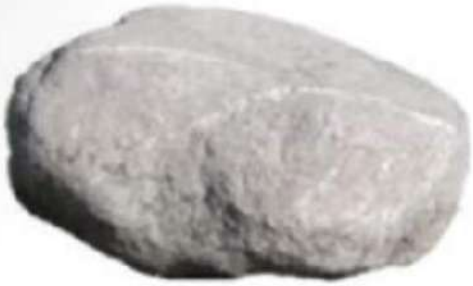

Heavy

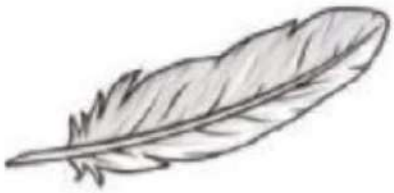

Light

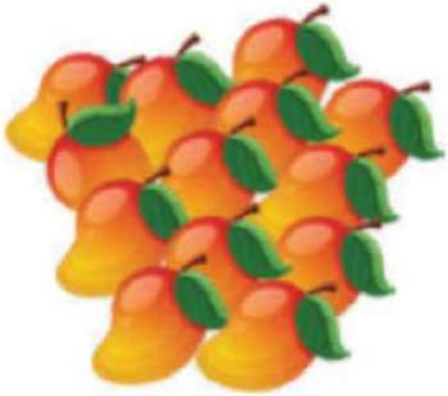

More

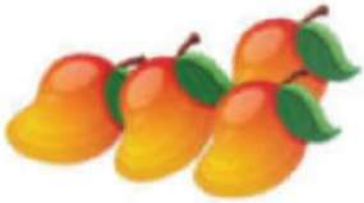

Less

Date		Homework		Classwork	

علّمني بعلمك

Thick and Thin

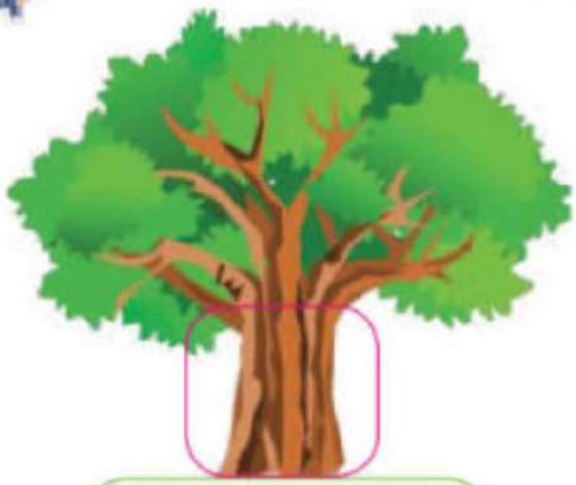

Thick

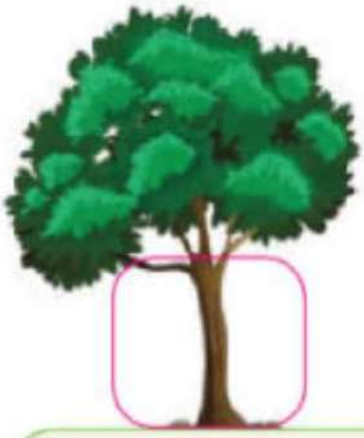

Thin

Decode the pictures and find thicker and thinner.

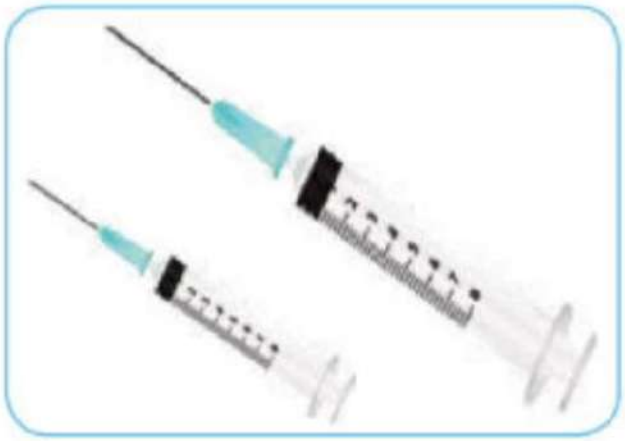

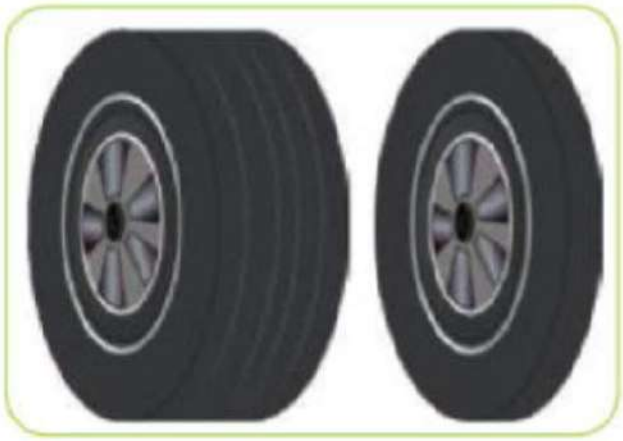

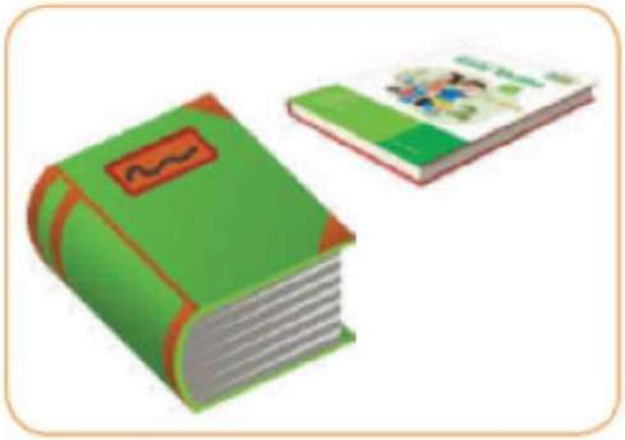

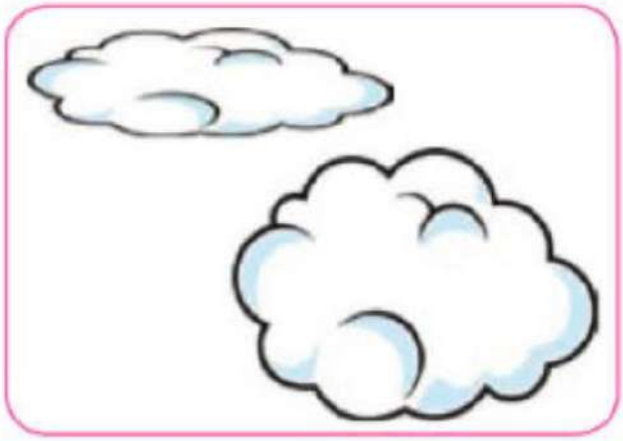

Date		Homework		Classwork	

Colour the thicker one.

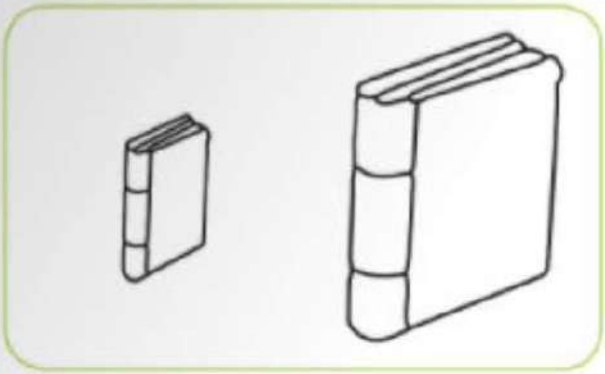

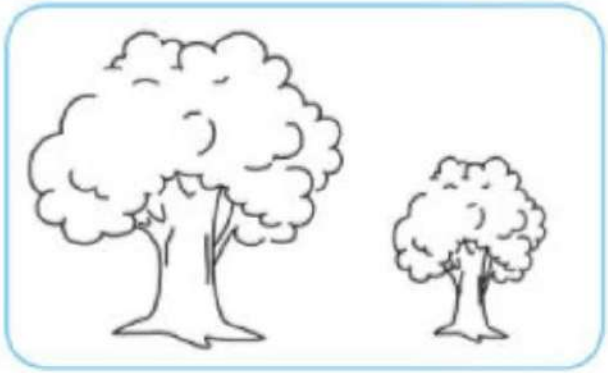

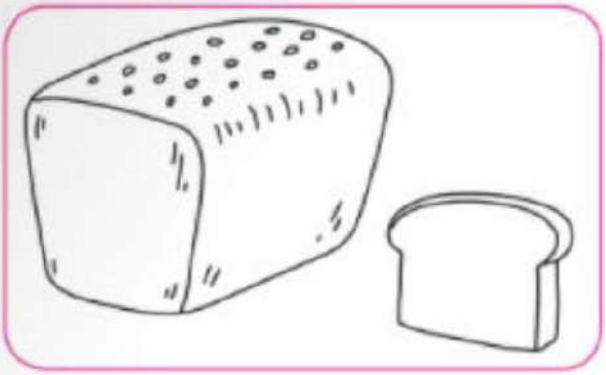

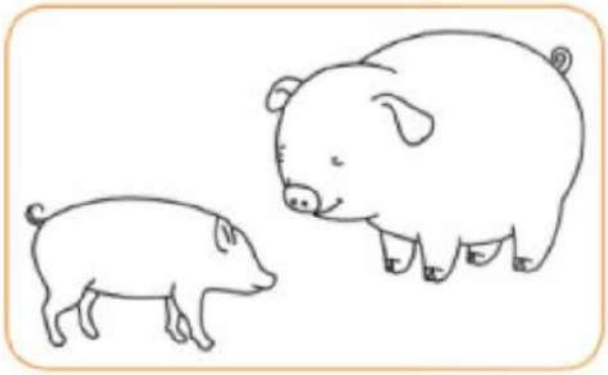

Colour the thinner one.

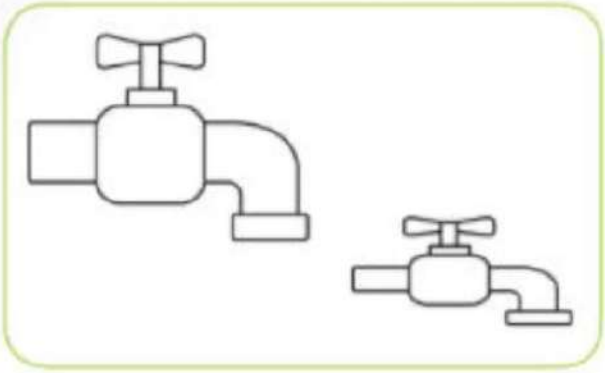

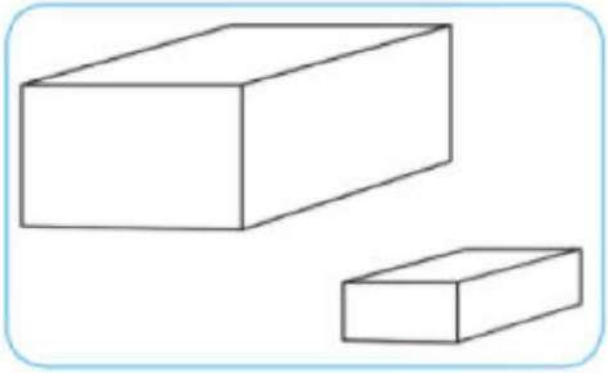

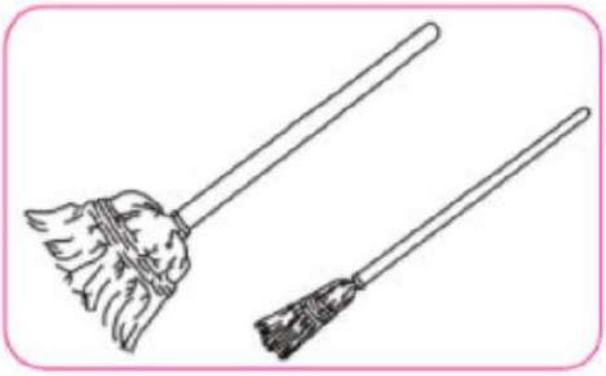

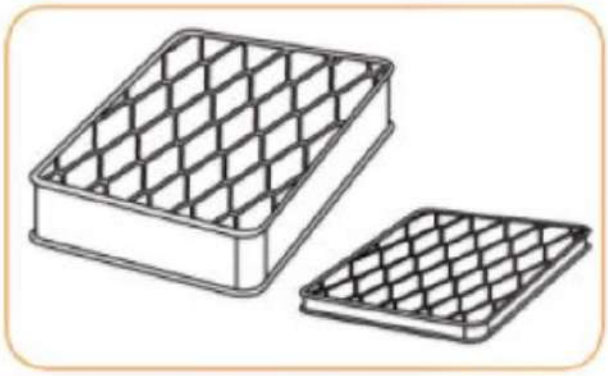

Date Homework Classwork

علمني بعلمك

Heavy and light

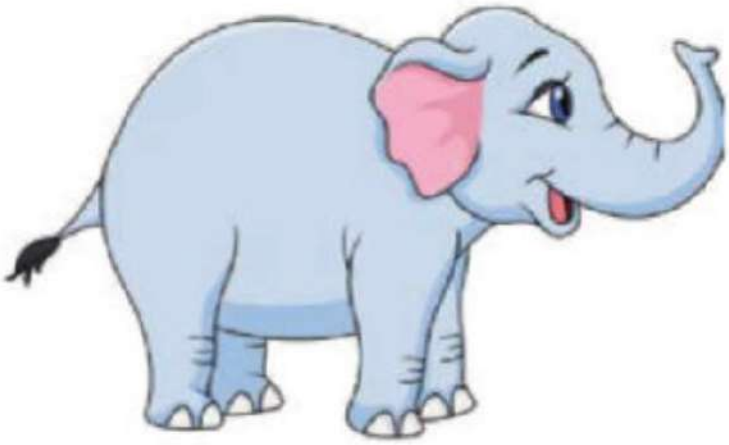

Heavy

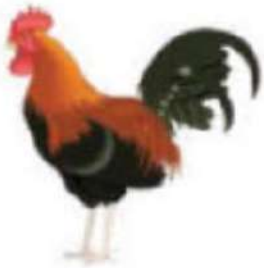

Light

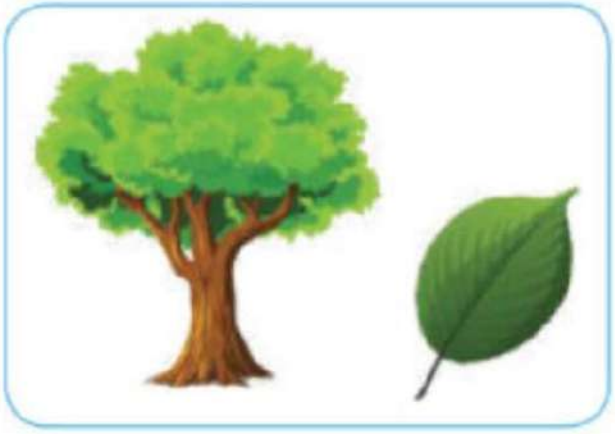

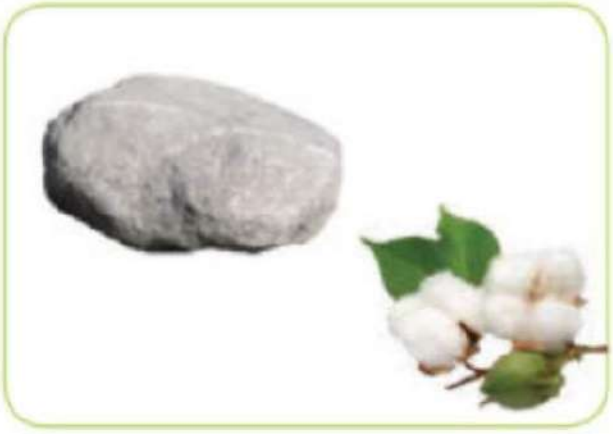

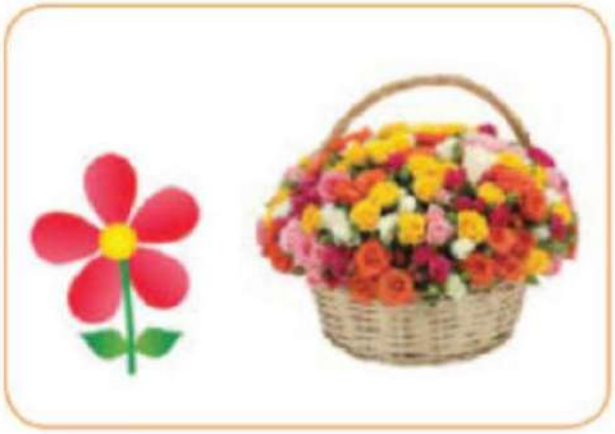

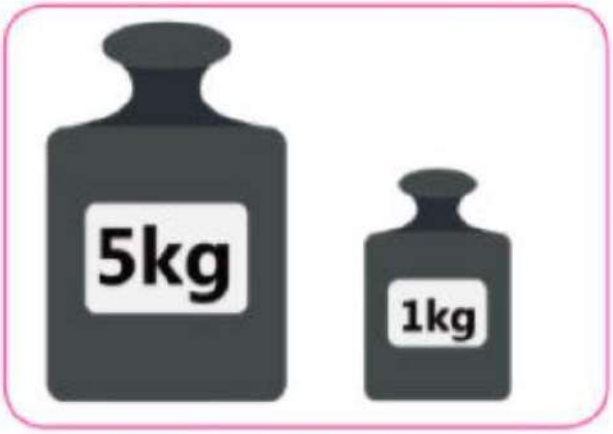

Decode the pictures and find heavy and light.

Date		Homework		Classwork	

علمني بعلمك

Colour the heavier one.

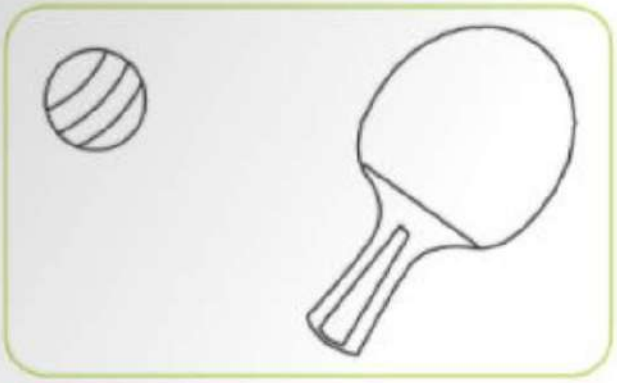

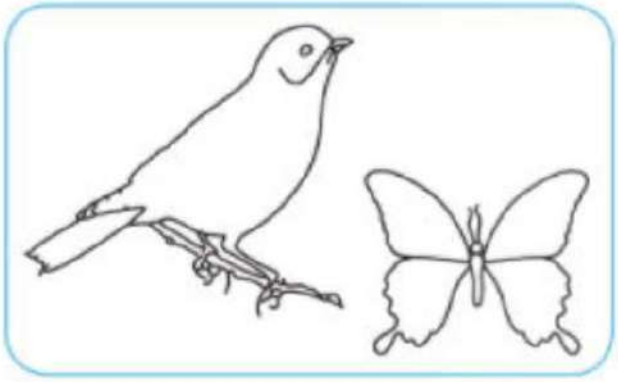

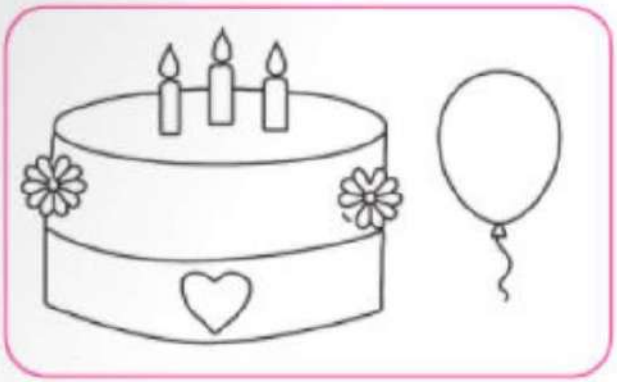

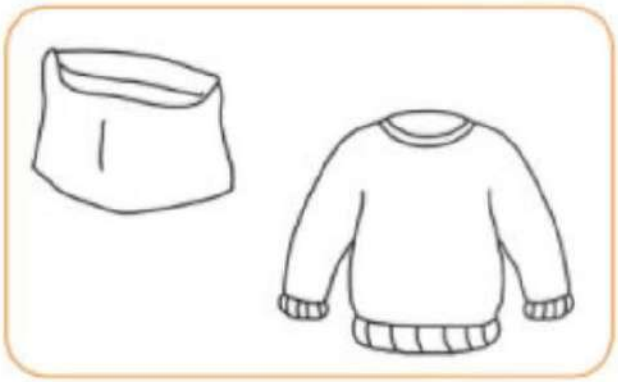

Colour the lighter one.

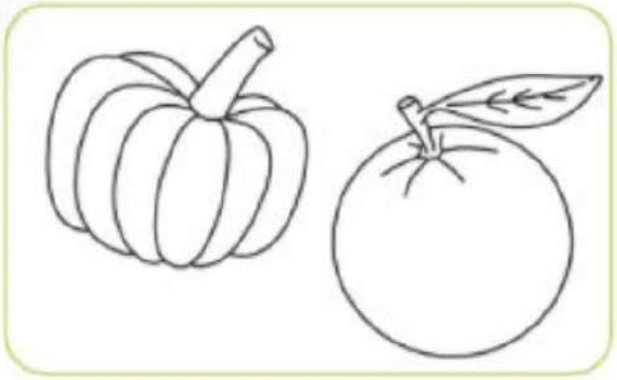

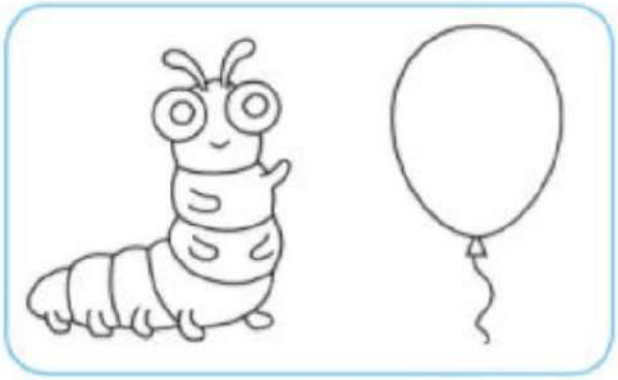

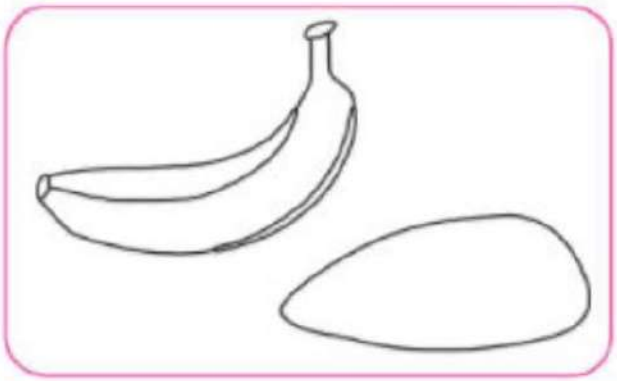

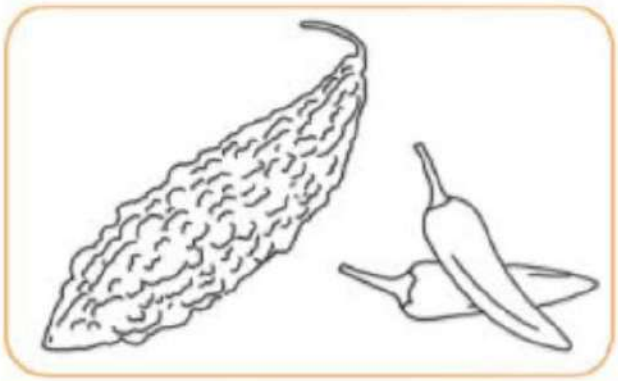

Date _____ Homework ☐ Classwork ☐

علمني بعلمك

Count and say.

31				
32				
33				
34				
35				
36				
37				
38				
39				
40				

Date | Homework | Classwork

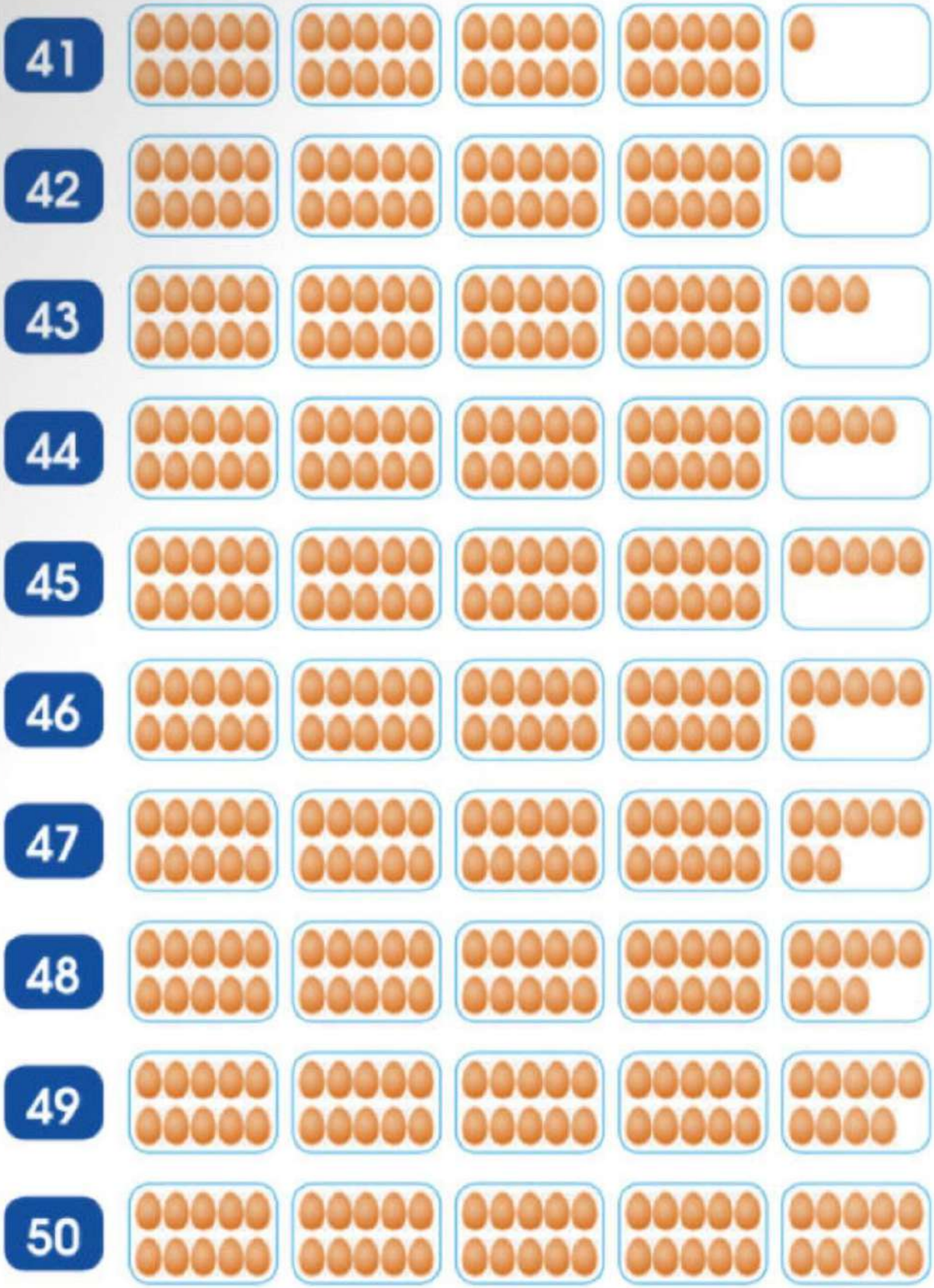

Date Homework Classwork

علمني بعلمك

Long and short

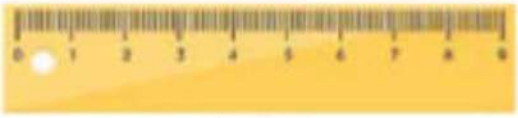

Long

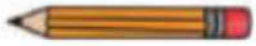

Short

Which is shorter?

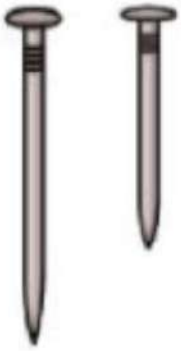

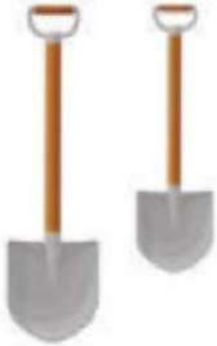

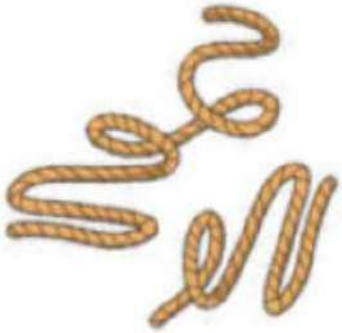

Look at the pictures in each of the four sections and circle the longer one.

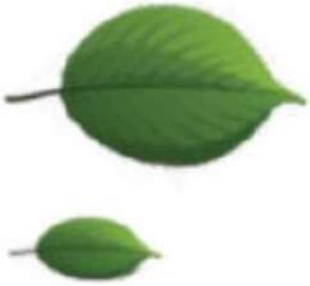

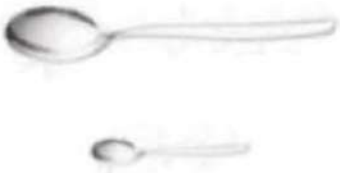

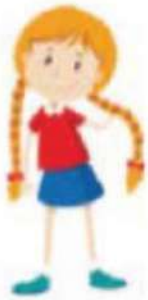

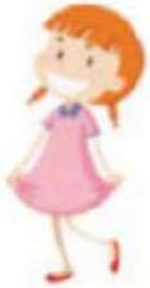

Colour the shorter objects.

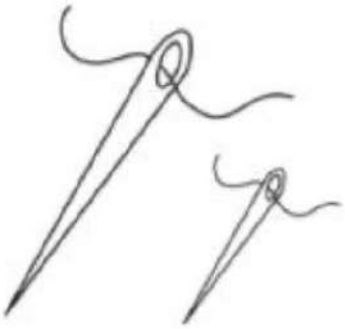

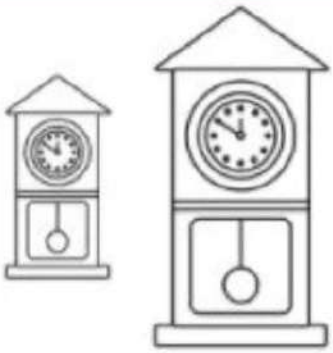

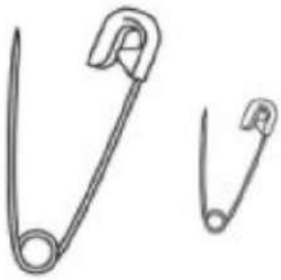

Date		Homework		Classwork	

Small and Tall

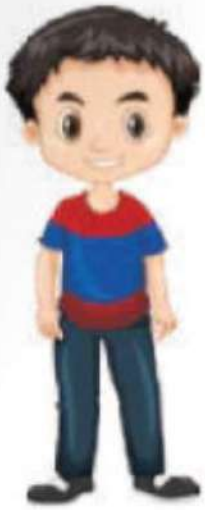

Tall boy

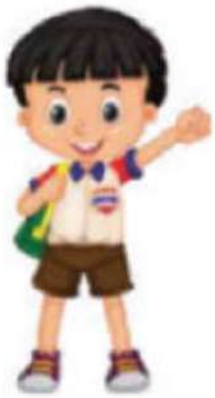

Short boy

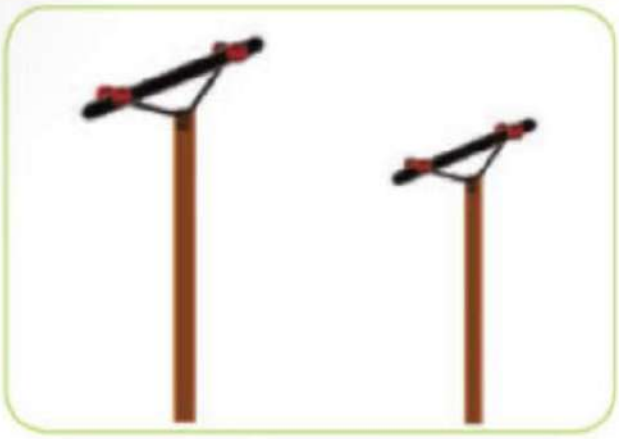

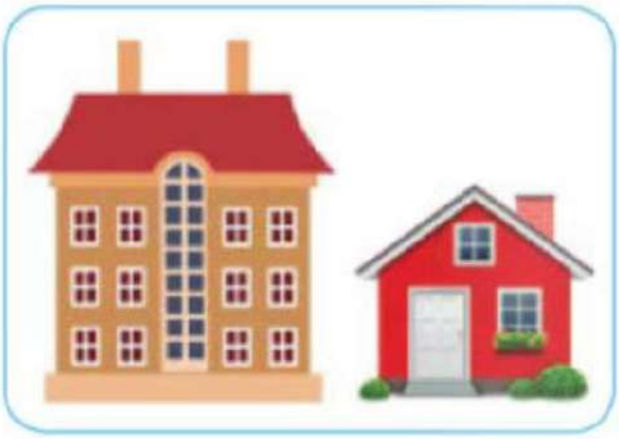

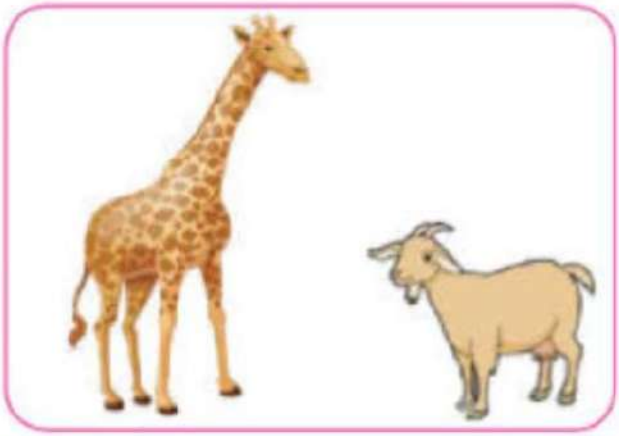

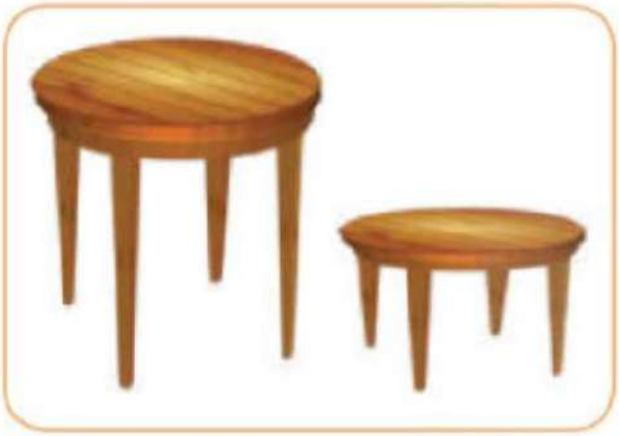

Which is taller and which is smaller?

Date		Homework		Classwork	

علمني بعلمك

Colour the smaller objects.

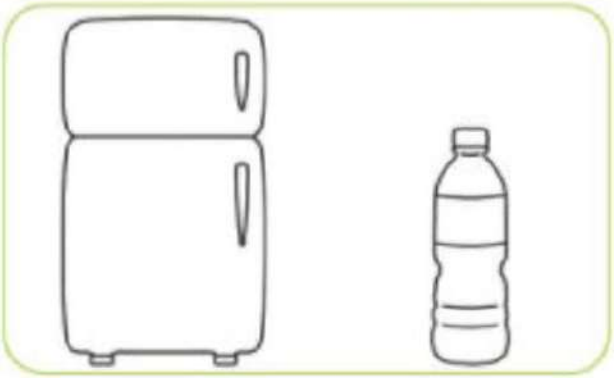

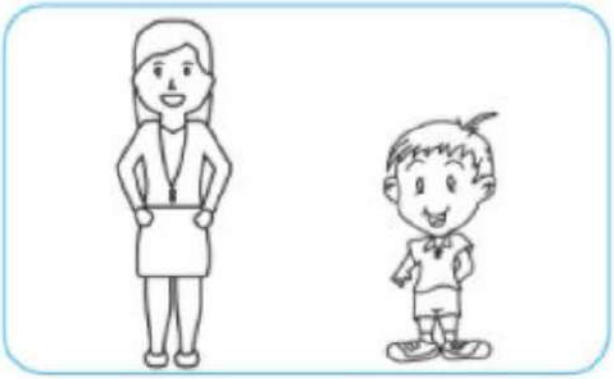

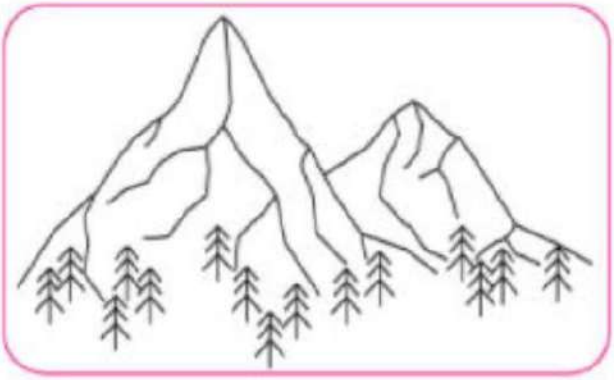

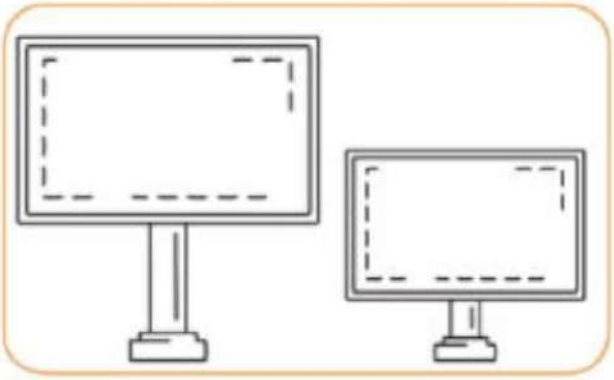

Colour the shorter objects.

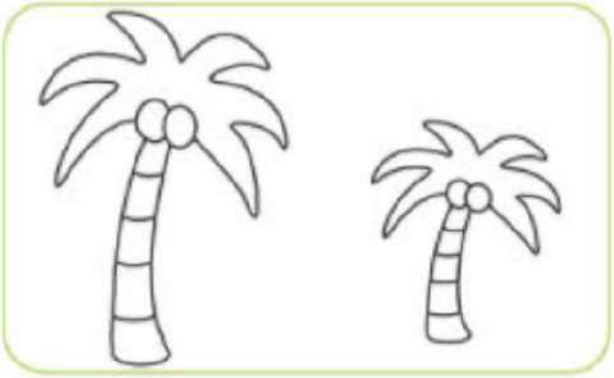

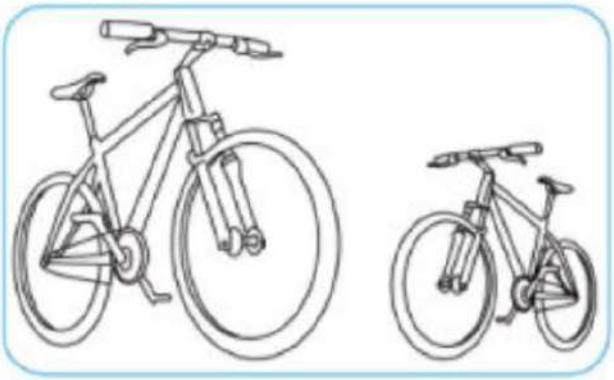

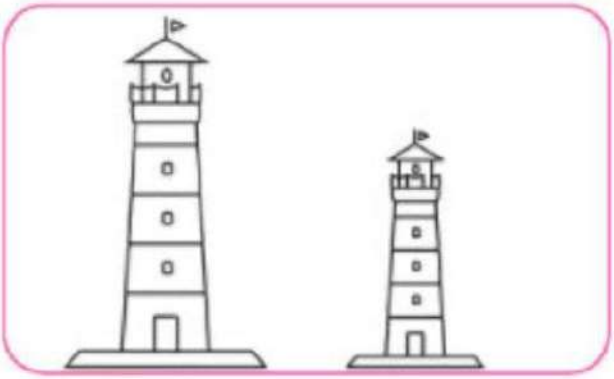

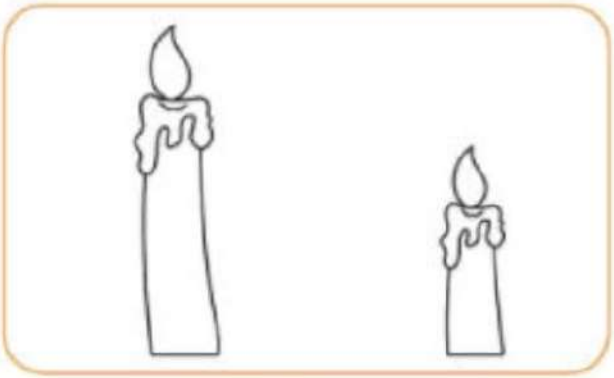

Date Homework Classwork

Ones and Tens

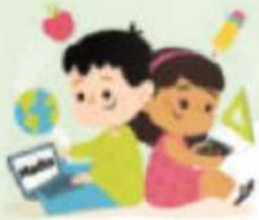

Pick and build. One has been done for you.

5	9
Tens	Ones
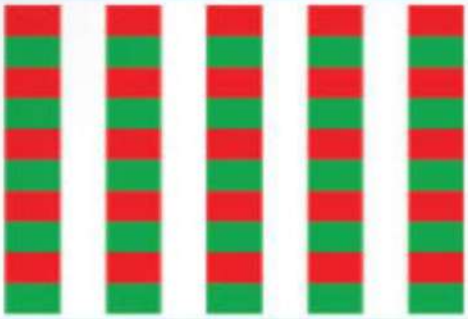	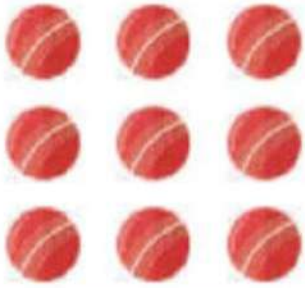

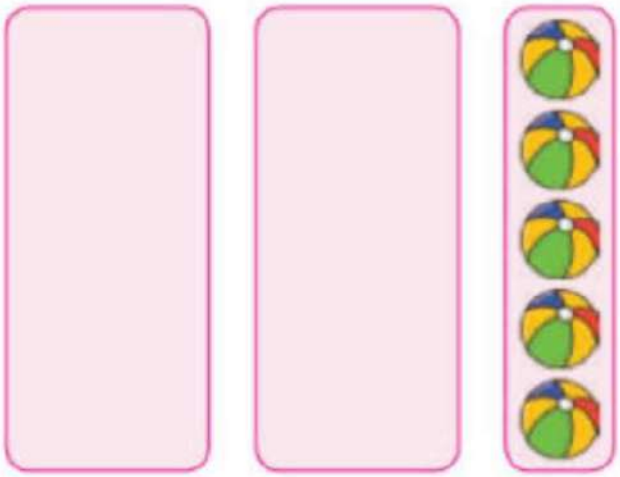

Draw the circle of tens in the box below.

10 10 5

2	5
Tens	Ones

20 + 5 = 25

Date Homework Classwork

علمني بعلمك

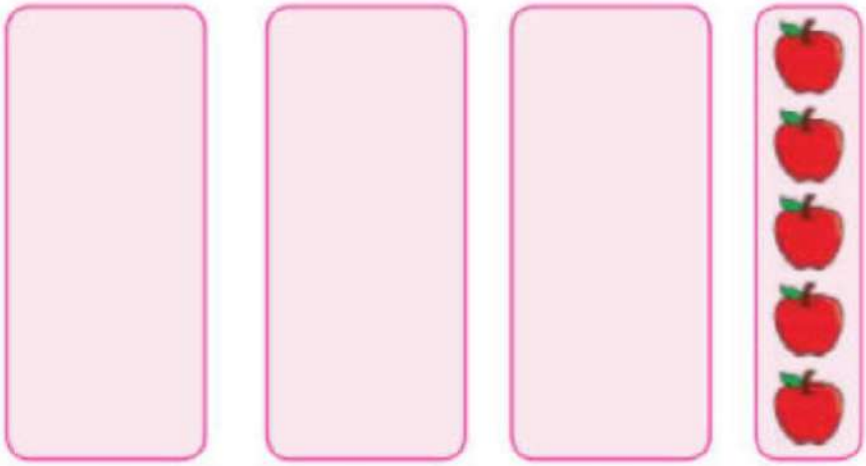

10 10 10 5

3	5
Tens	Ones

30 + 5 = 35

Way to show.

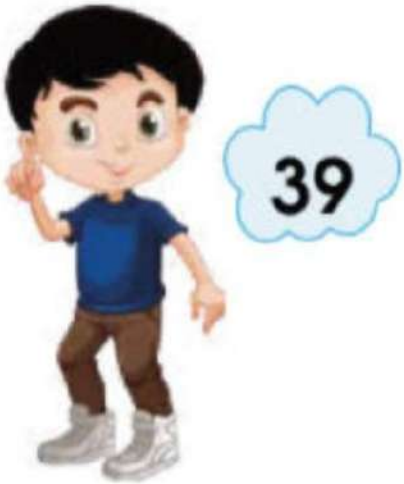

Tens	Ones

30 + 9 = 35

Building numbers.

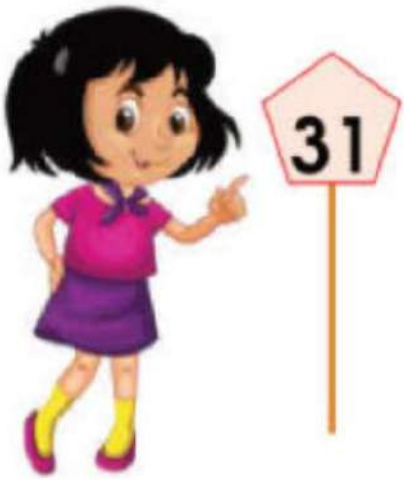

Tens	Ones

30 + 1 = 31

Date Homework Classwork

Way to show.

Tens	Ones
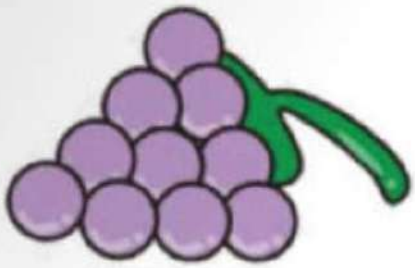	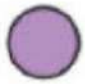

1	1

Tens	Ones
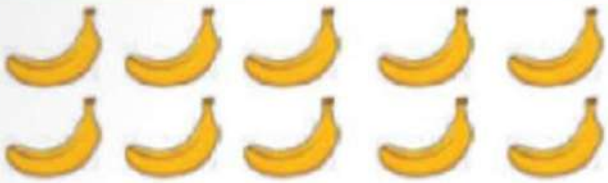	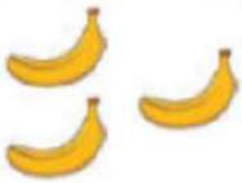

1	3

Tens	Ones
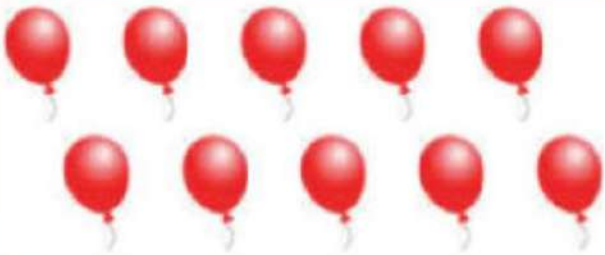	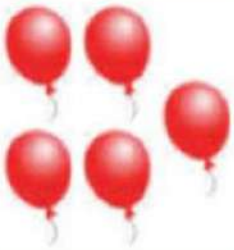

1	5

Tens	Ones
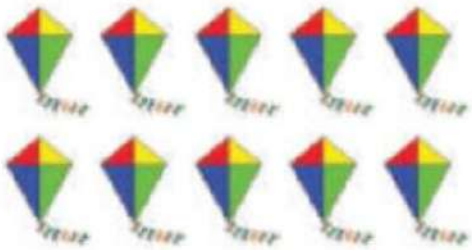	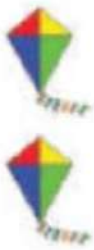

1	2

Date _____ Homework ☐ Classwork ☐

علّمني بعلمك

Fill in the missing numbers.

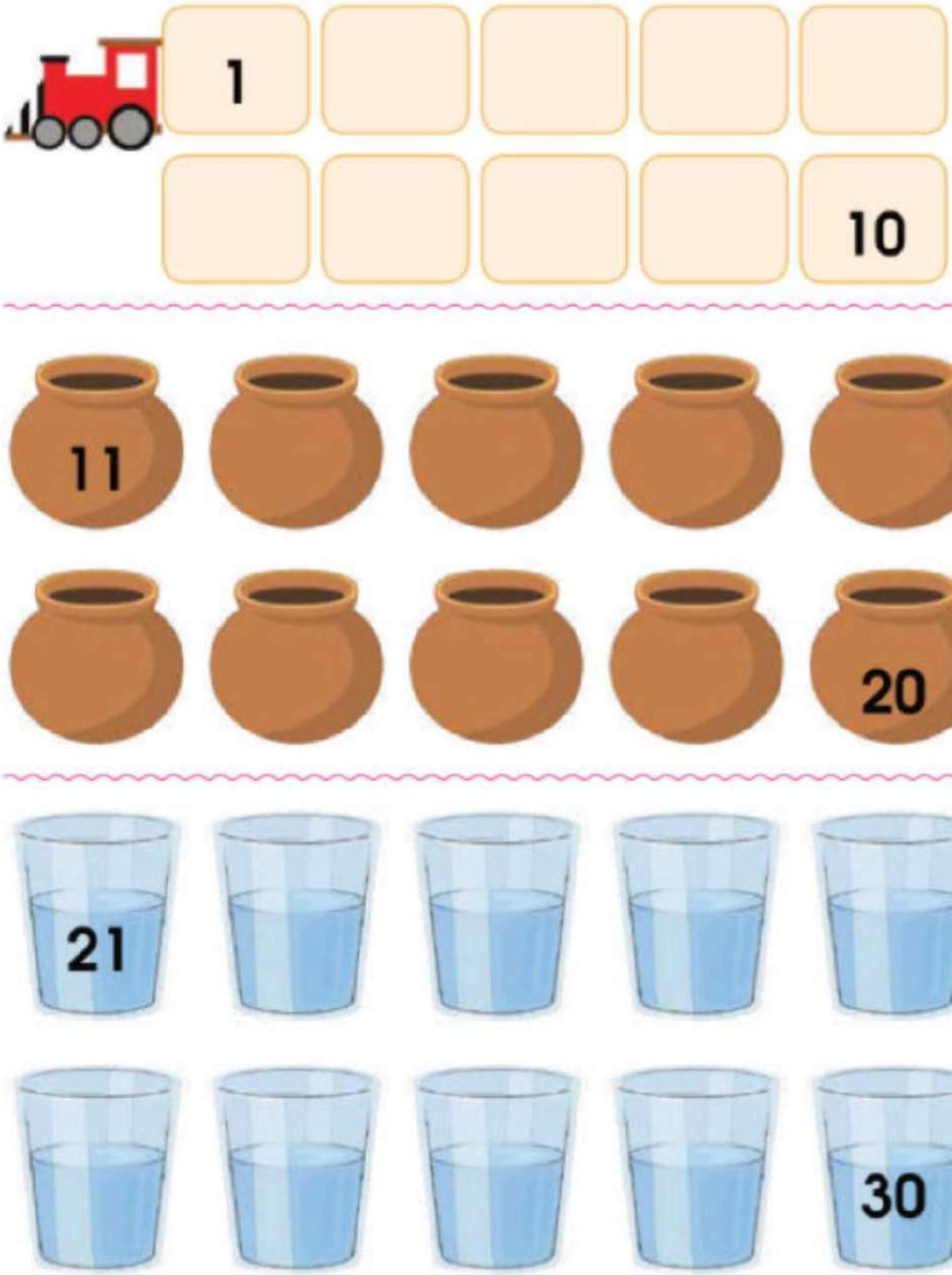

Date | Homework | Classwork

Number name

Let's sing.

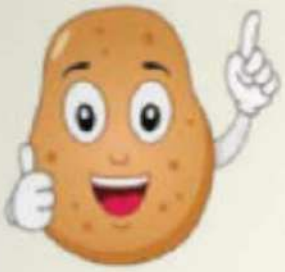

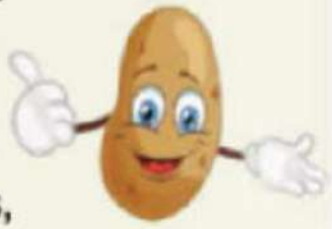

One potato, Two potatoes,
Three potatoes, Four.

Five potatoes, Six potatoes,
Seven potatoes, more.

Count and read the number and its' name.

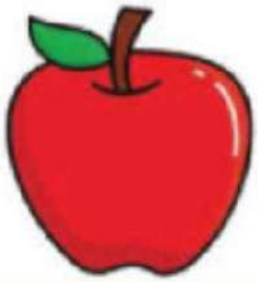

One	1

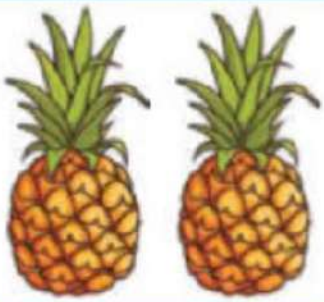

Two	2

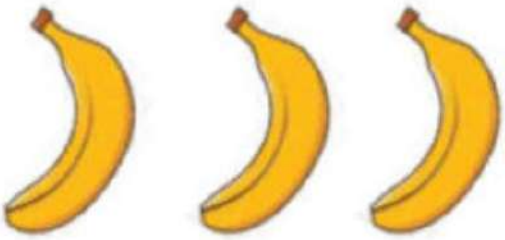

Three	3

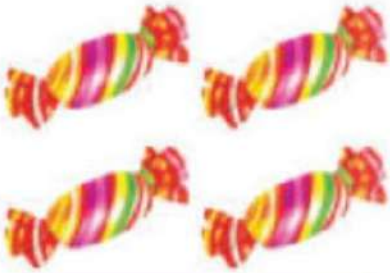

Four	4

Date _____ Homework ☐ Classwork ☐

علمني بعلمك

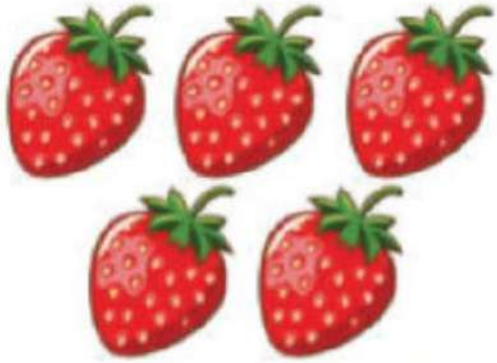

Five	5

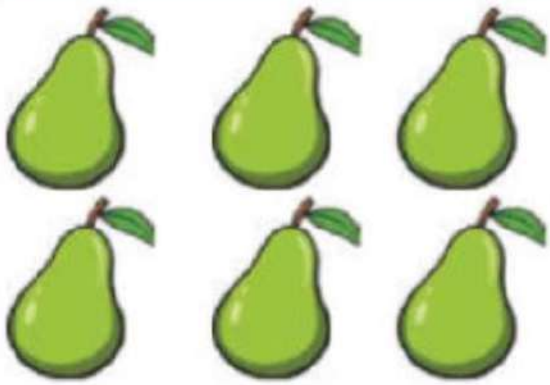

Six	6

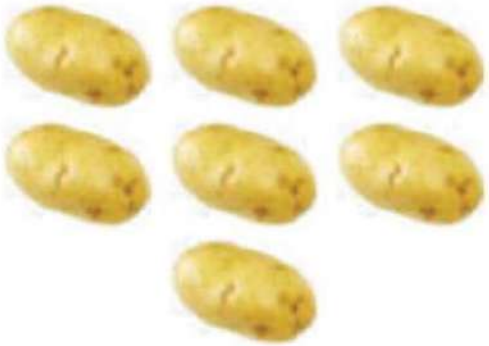

Seven	7

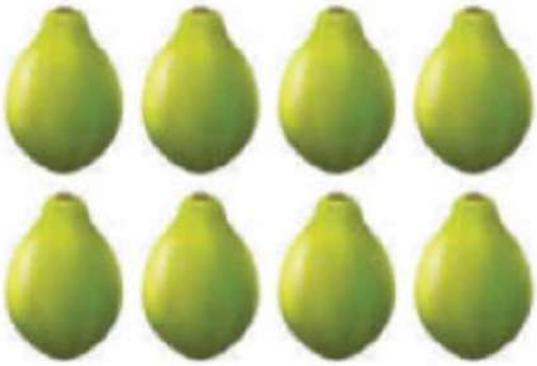

Eight	8

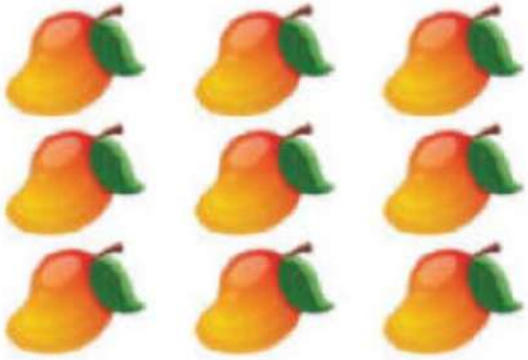

Nine	9

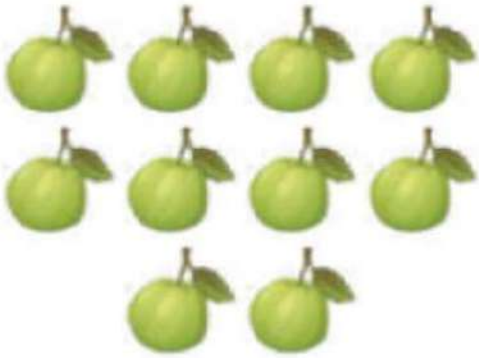

Ten	10

Date _____ Homework ☐ Classwork ☐

I can say my number name.

One Two Three Four

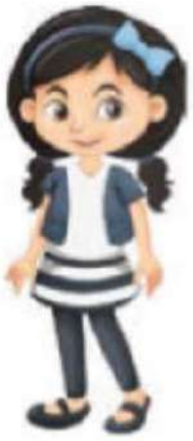

Five Six Seven

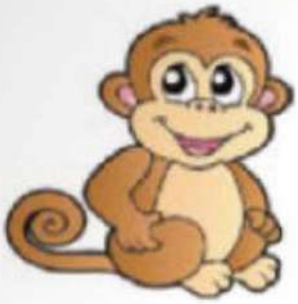

Eight Nine Ten

Match the number name with it's name.

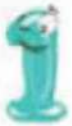 ▷ Three

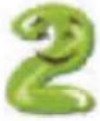 ▷ One

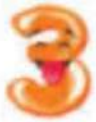 ▷ Two

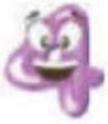 ▷ Five

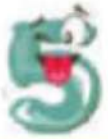 ▷ Four

Date _____ Homework ☐ Classwork ☐

علمني بعلمك

Decode the picture and write.

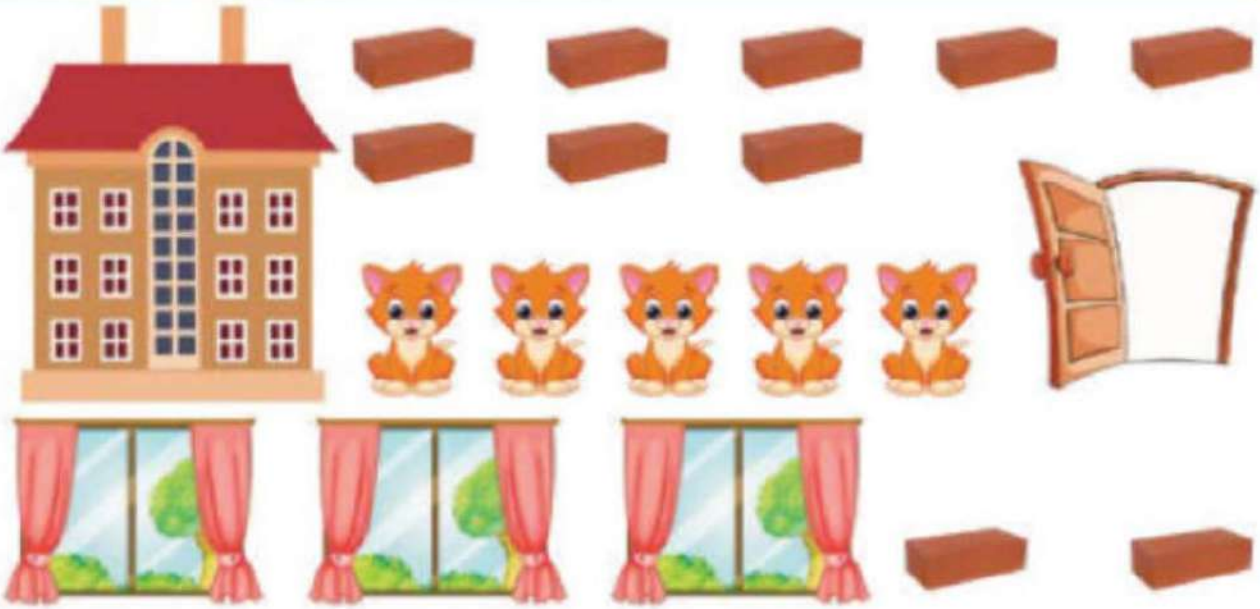

Windows	Three	Bricks	
Doors		Kittens	

Tick (✓) the correct number name.

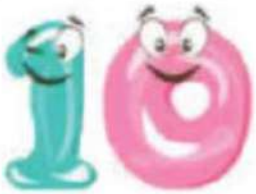

Ten ☐ Three ☐

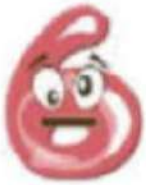

Two ☐ Six ☐

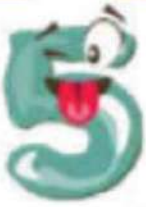

Five ☐ Four ☐

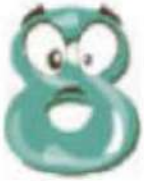

Six ☐ Eight ☐

Date		Homework		Classwork	

Decode the numbers and match with their names.

Eight

Four

Two

One

Five

Ten

Six

Seven

Nine

Three

1 2 8 4 6 9 10 5 3 7

Find the missing letters.

6	S		x		
7	S		e		n
8	E		g	h	
9	N		n		
10	T		n		

Date _____ Homework ☐ Classwork ☐

علّمني بعلمك

More and Less

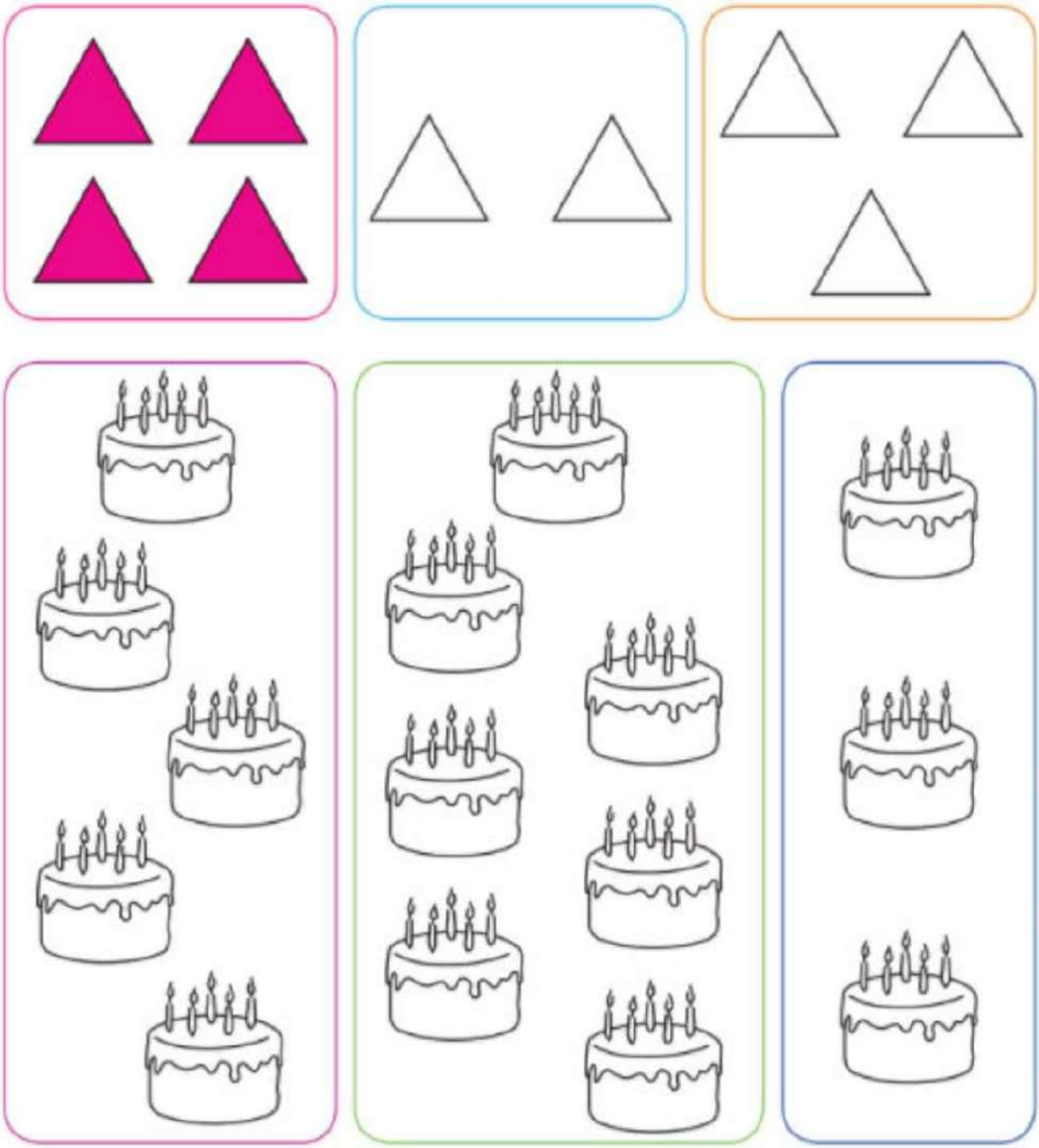

Colour the pictures that have more shapes. One has been done for you.

Date		Homework		Classwork	

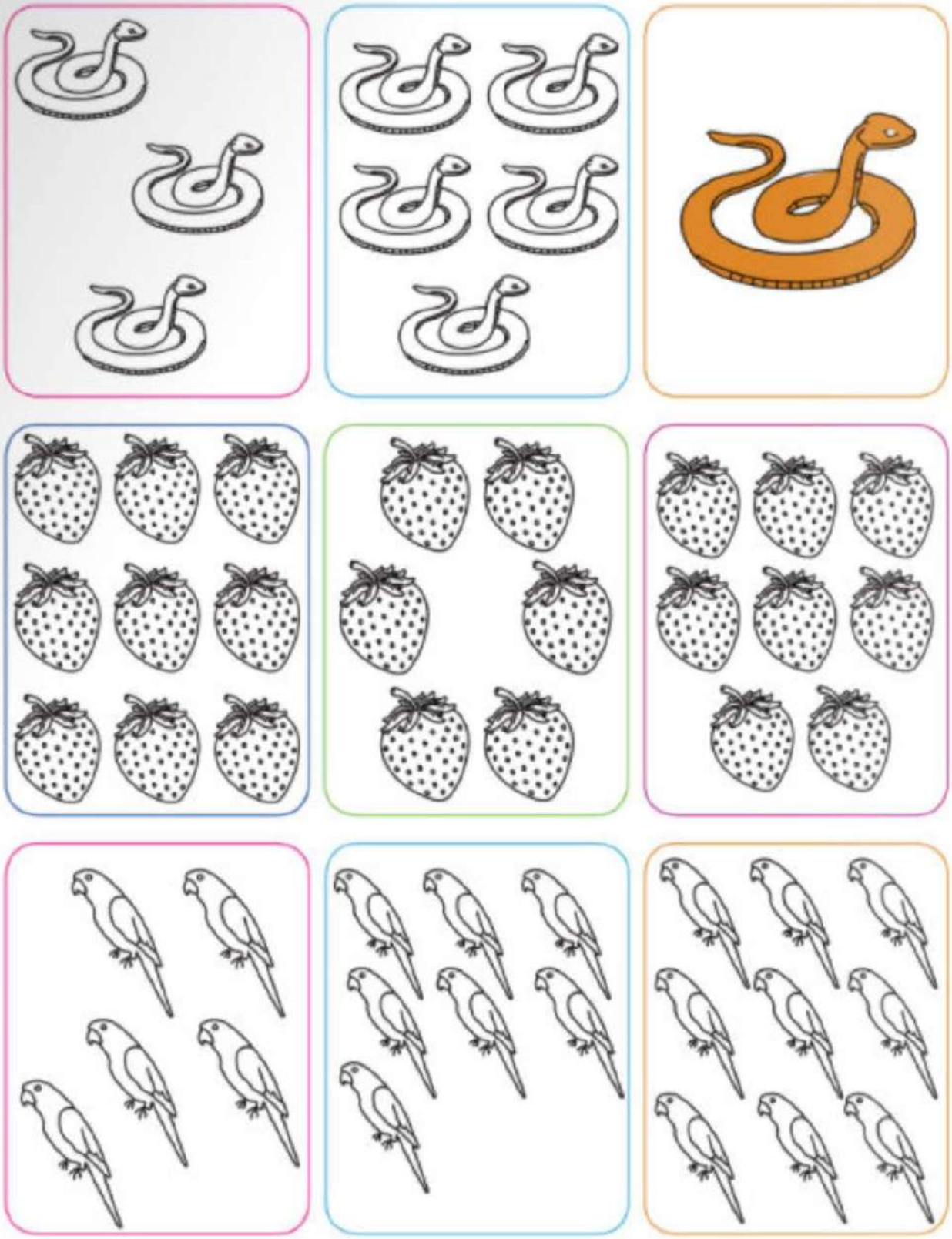

Colour the pictures that has less. One has been done for you.

Date | Homework | Classwork

علمني بعلمك

Big and small

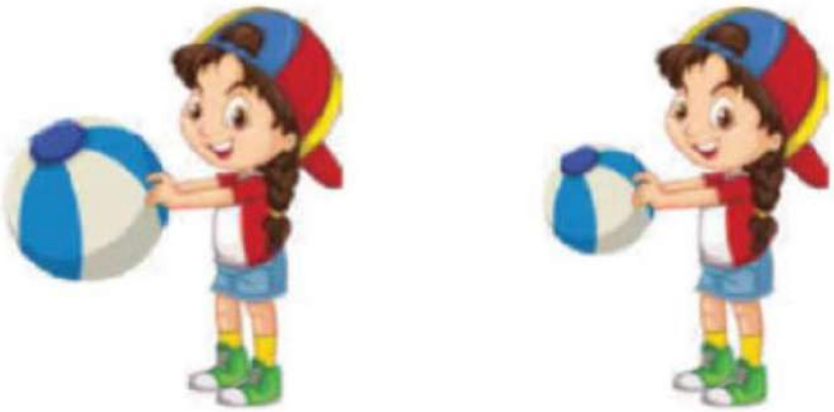

Which is smaller.

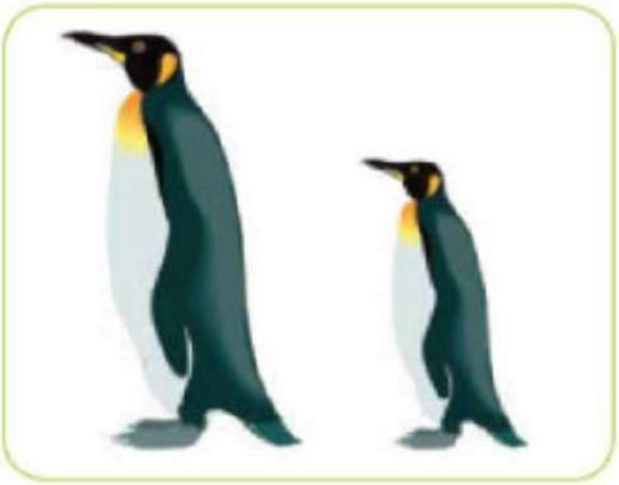

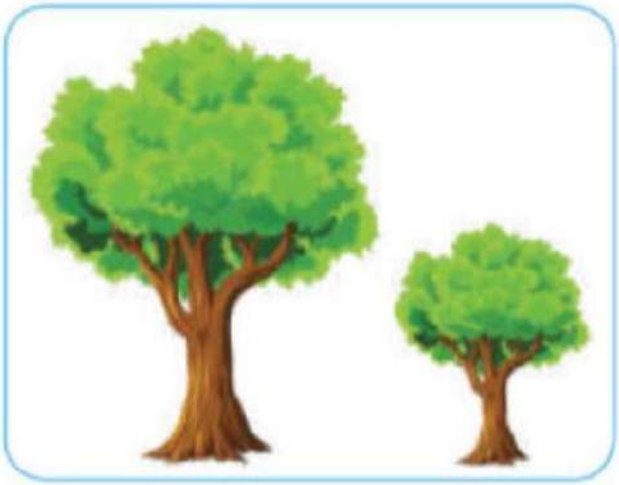

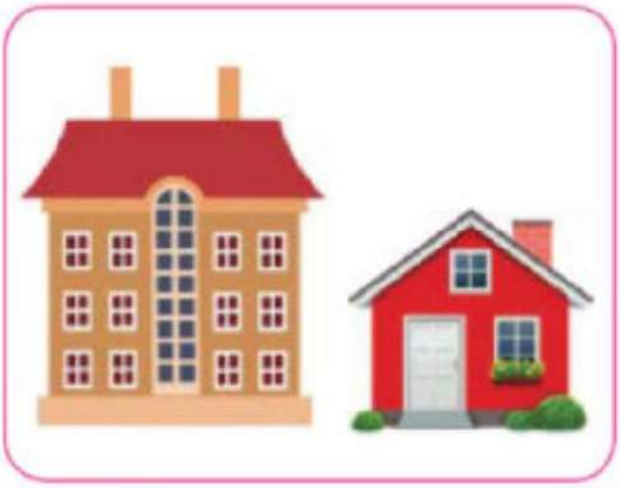

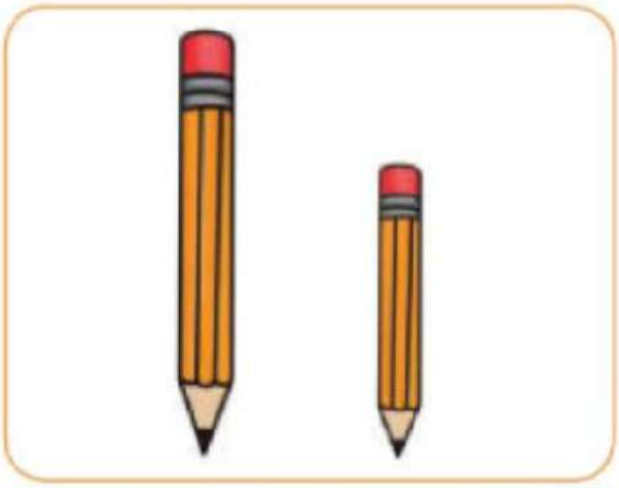

Date		Homework		Classwork	

Look at the pictures in each of the four sections and Colour the bigger one.

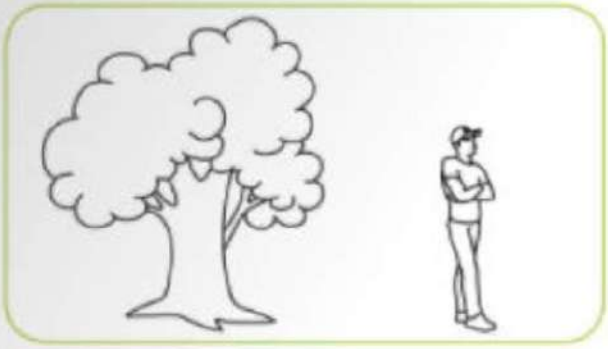

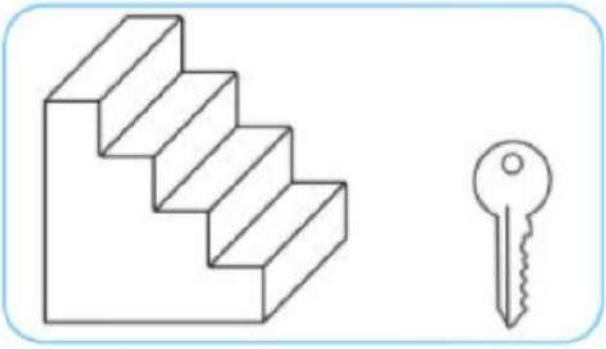

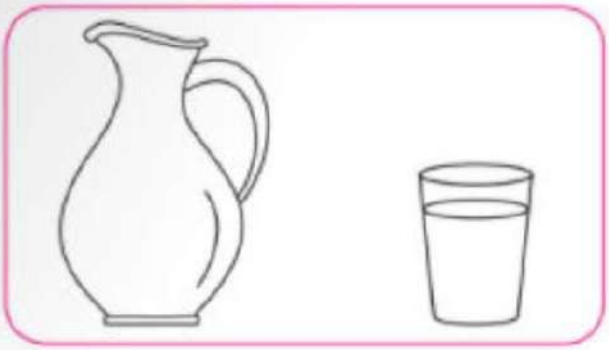

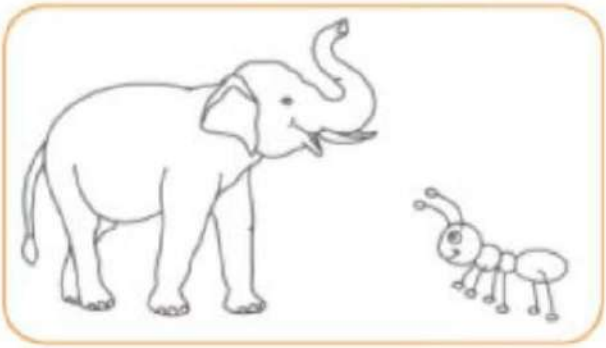

Colour the one that is smaller in each set.

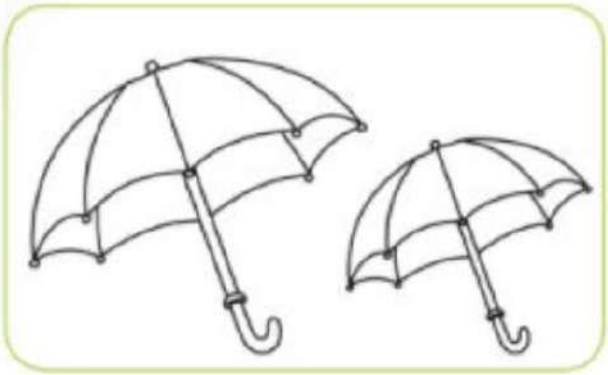

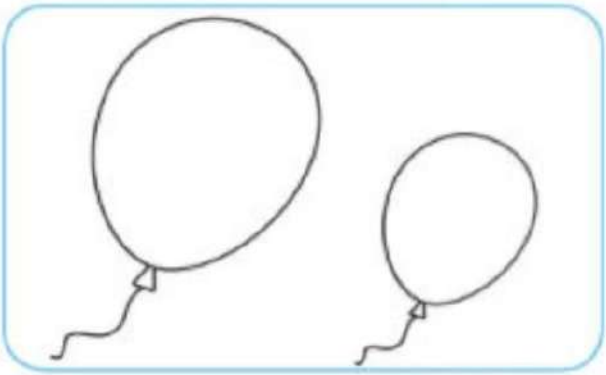

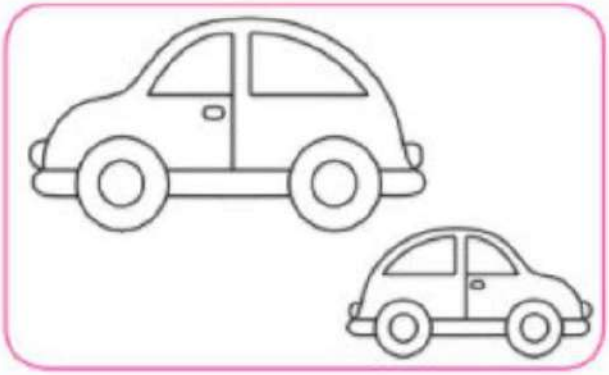

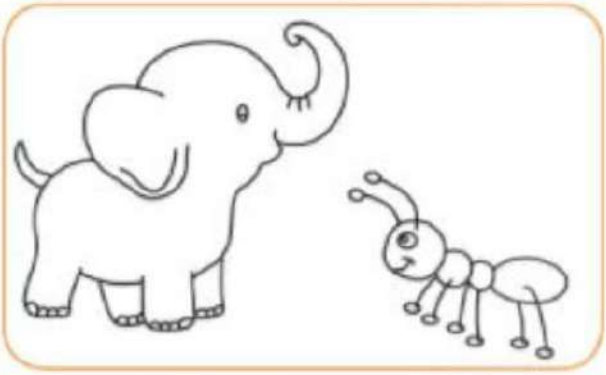

Date | Homework | Classwork

علّمني بعلمك

Write the missing numbers.

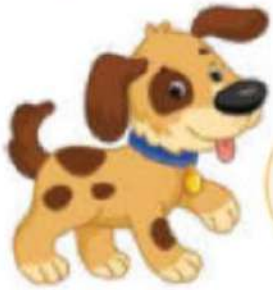

21 24

28

31

35

39

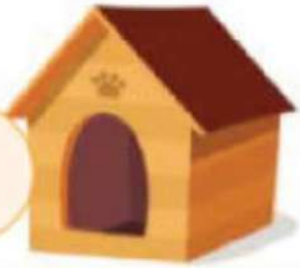

Date Homework Classwork

Patterns

Cross out (×) the picture that is different from the rest.

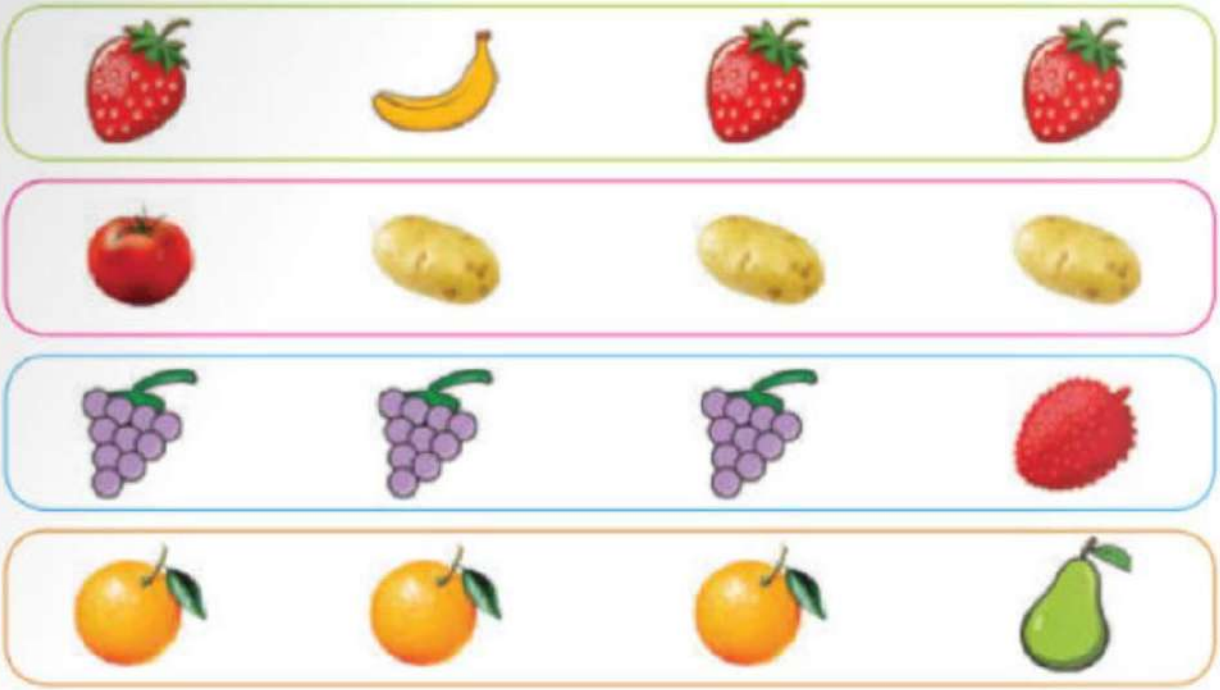

What shape comes next?

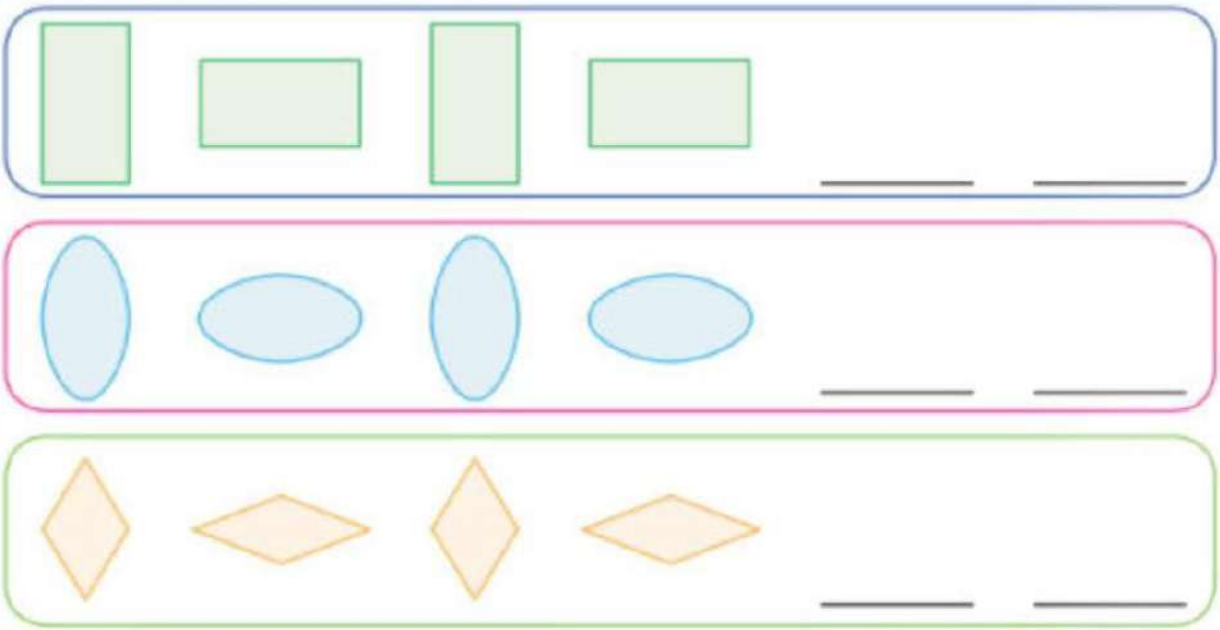

Date _____ Homework ☐ Classwork ☐

علمني بعلمك

What number comes next?

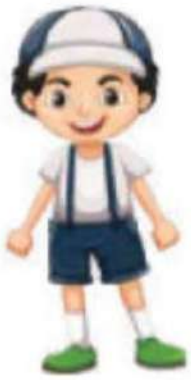

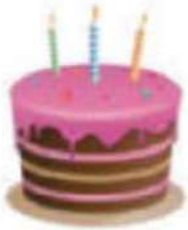

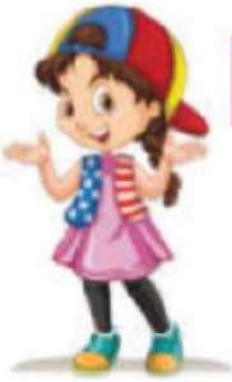

1		3					
			5		7		

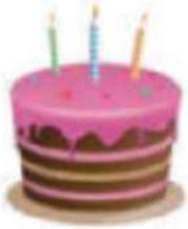

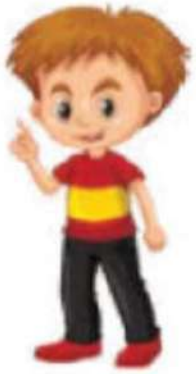

2		4					
			6		8		

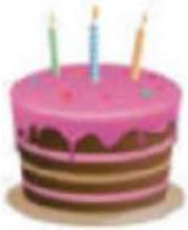

5				15			
							20
		10					

Date | Homework | Classwork

Number line

Counting on number lines.

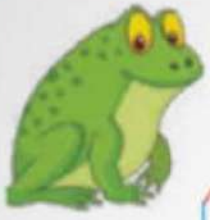

My number line 0—10

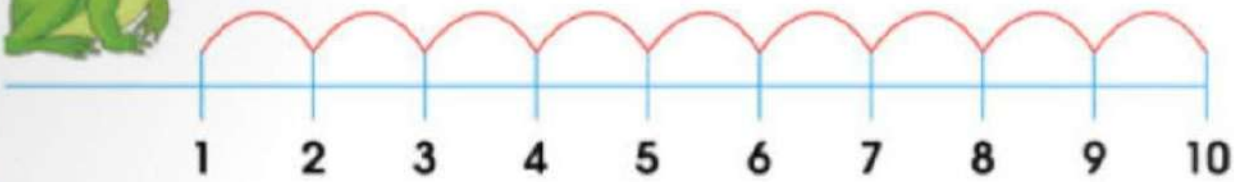

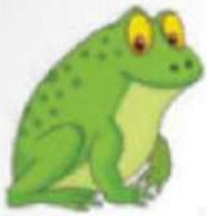

My number line 11—20

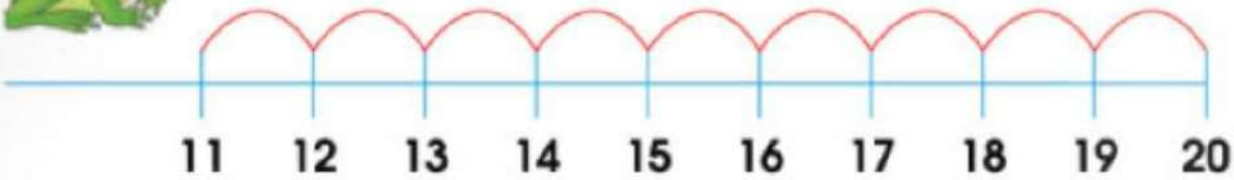

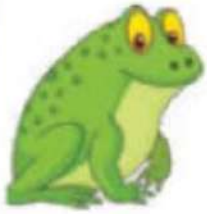

My number line 21—30

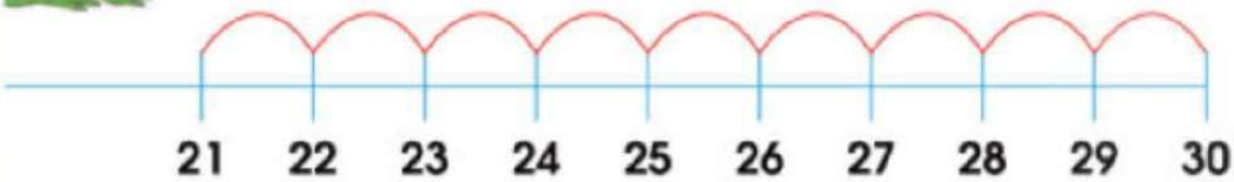

I can write my missing number.

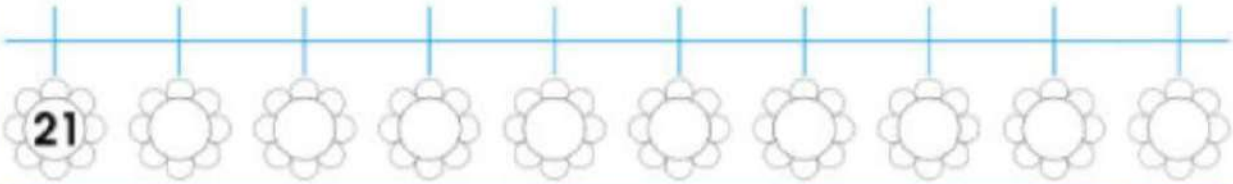

Date _____ Homework ☐ Classwork ☐

علمني بعلمك

Matching with the correct number. One has been done for you

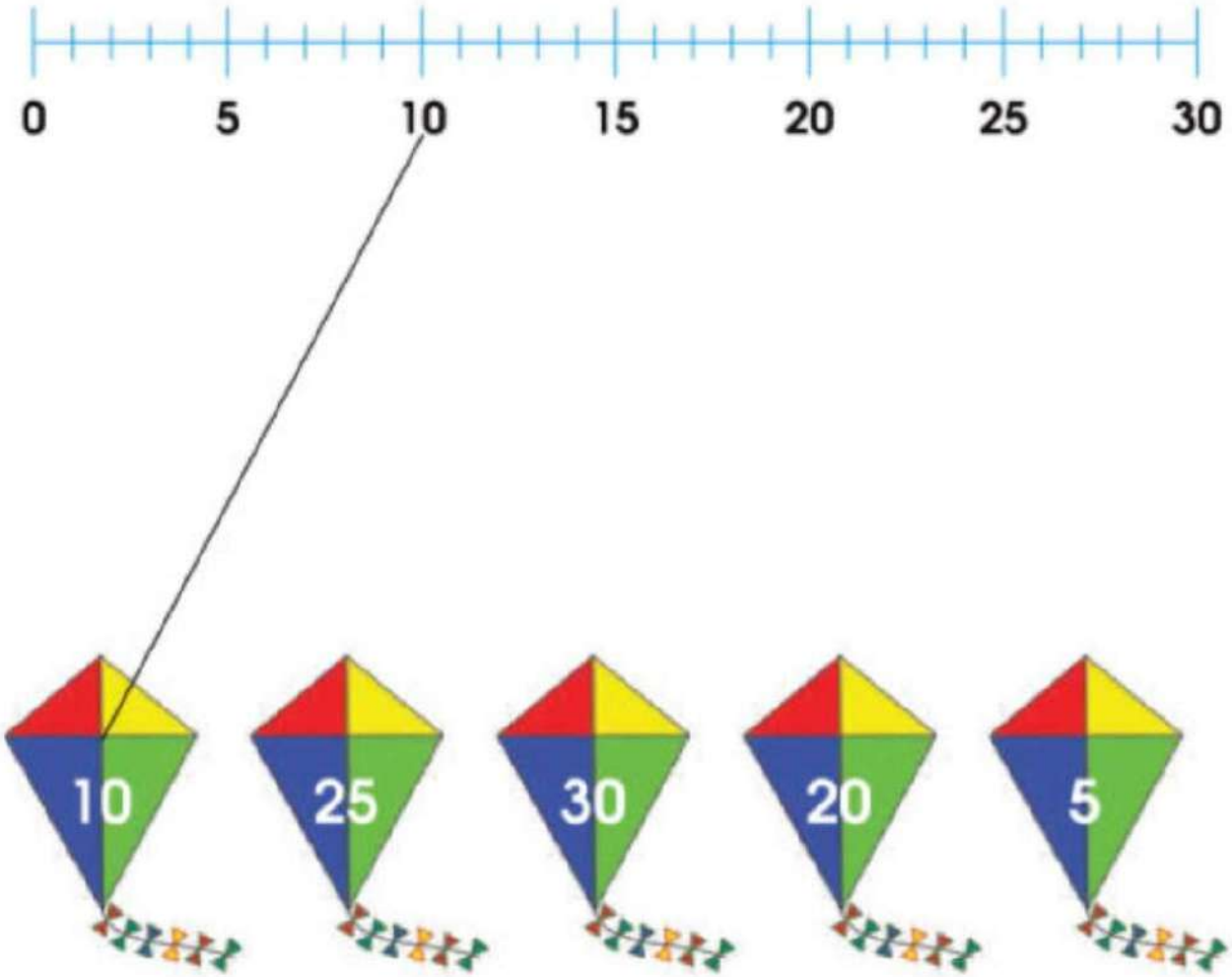

Fill the missing apple number on the line.

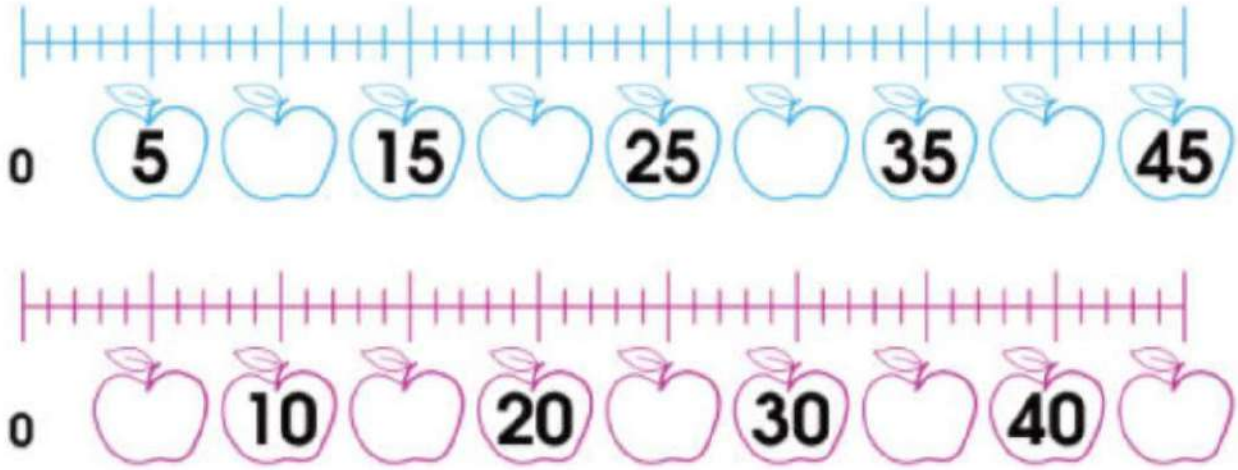

Date | Homework | Classwork

Right and Left

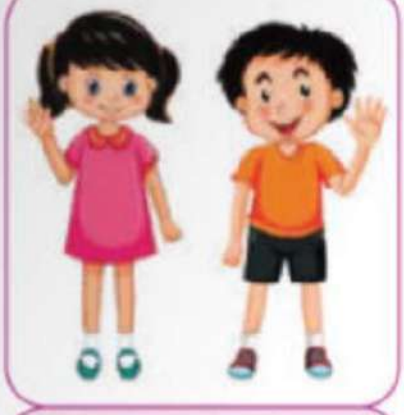

I have right and left hands.

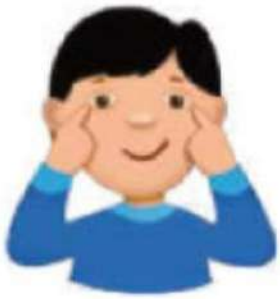

I have right and left eyes.

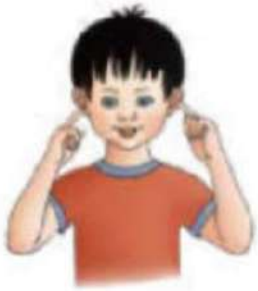

I have right and left ears.

Observe the position of each picture and write L for left and R for right. One has been done for you.

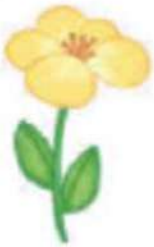

L

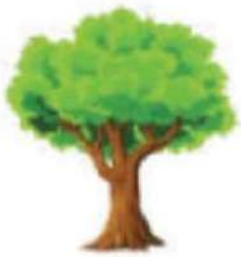

R

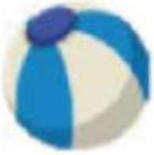

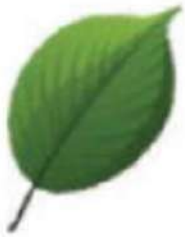

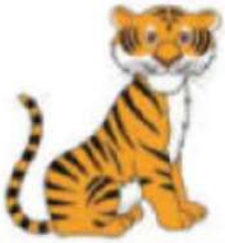

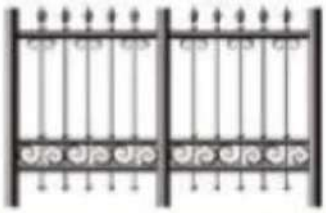

Date Homework Classwork

علمني بعلمك

Observe the position of each picture and circle the Right one.

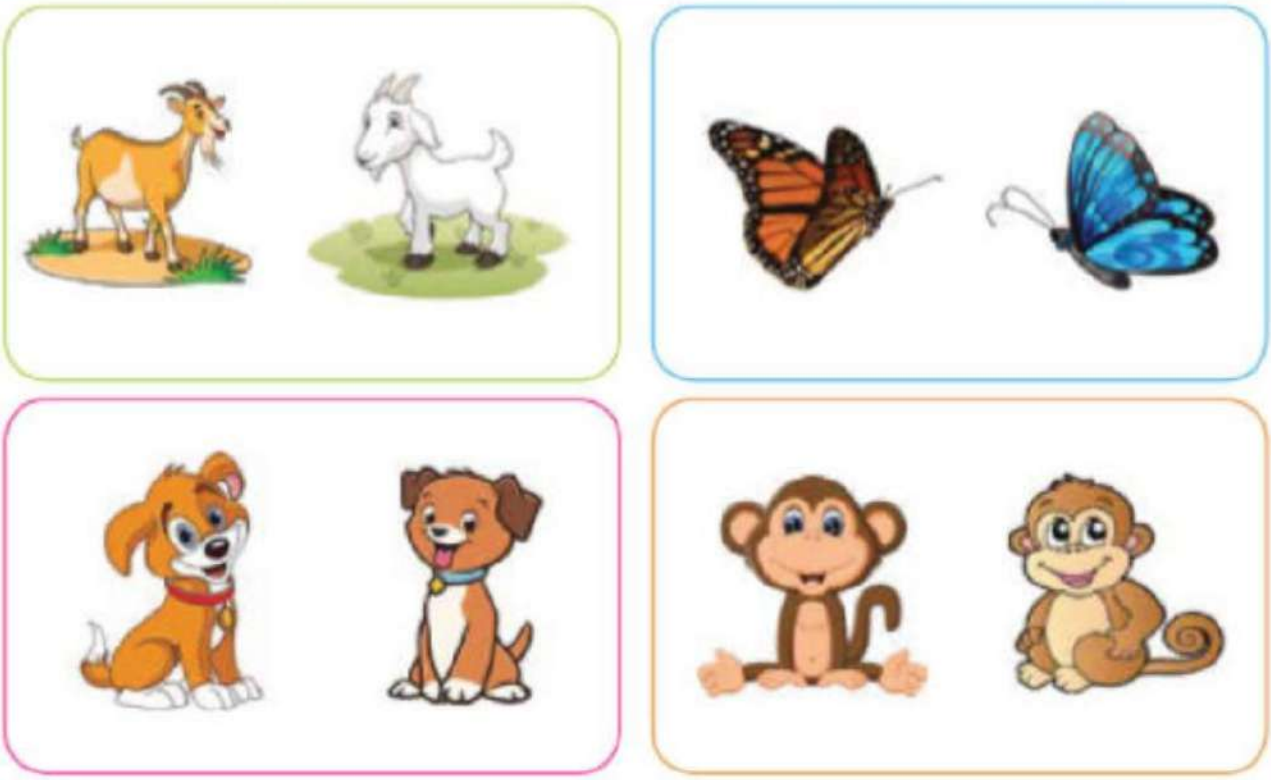

Observe the position of each picture and circle the Left one.

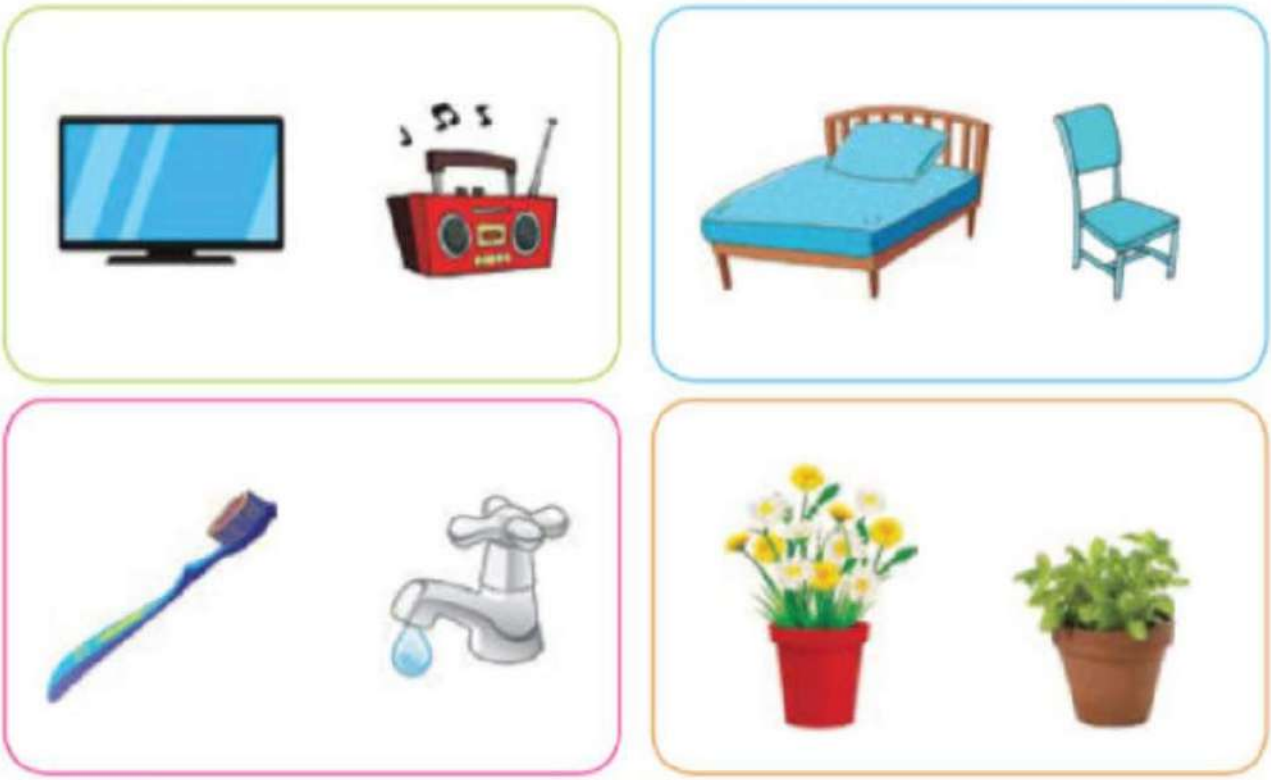

Date		Homework		Classwork	

Inside and Outside

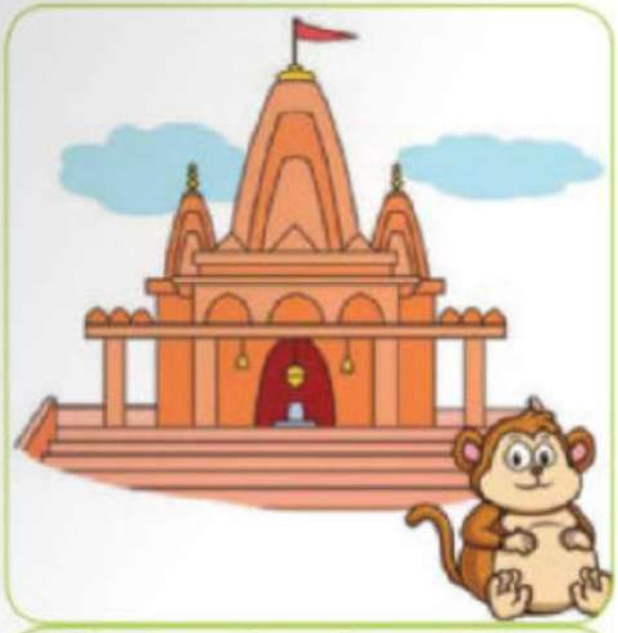

The monkey is **outside** the Temple.

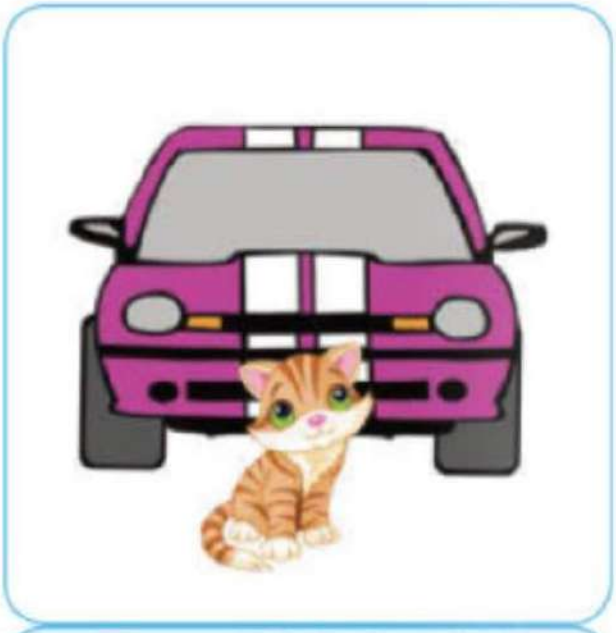

The cat is **in front of** the car.

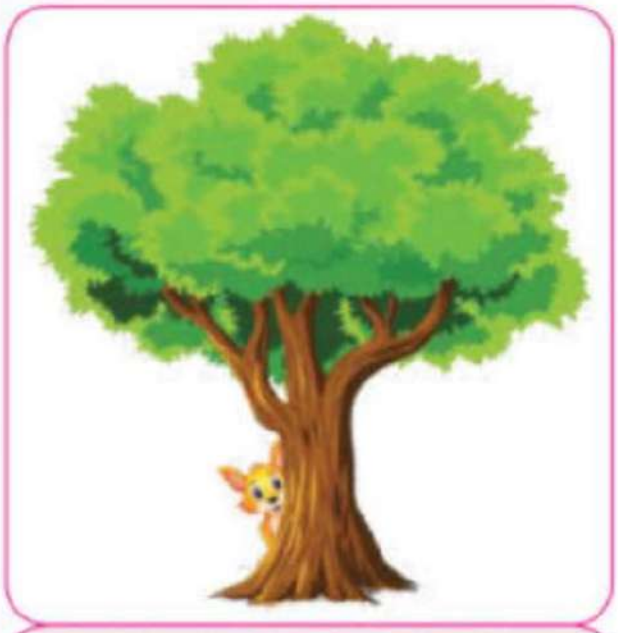

The jackal is **behind** the tree.

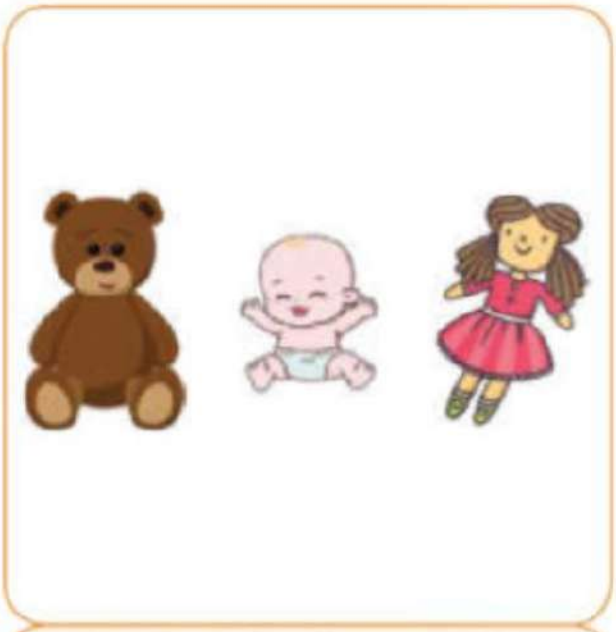

Baby is **between** the dolls.

Date _____ Homework ☐ Classwork ☐

علمني بعلمك

Before and After

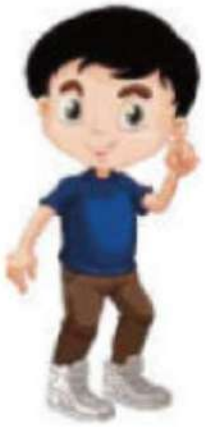

10 ← 11

Number 10 is **before** 11.

35 → 36

Number 36 is **after** 35.

Find the before number. One has been done for you.

9 ←	10	☐ ←	15	☐ ←	25
☐ ←	35	☐ ←	41	☐ ←	50

Find the after number. One has been done for you.

17 →	18	21 →	☐	45 →	☐
48 →	☐	39 →	☐	17 →	☐

Date ☐ Homework ☐ Classwork ☐

علمني بعلمك

Tick (✓) the picture that is in between.

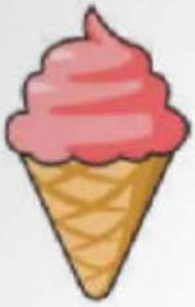

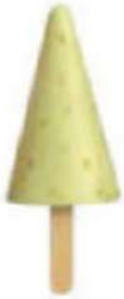

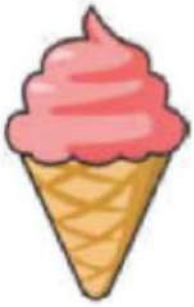

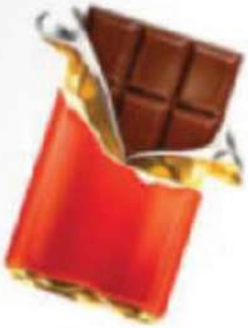

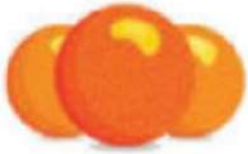

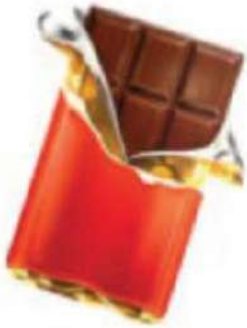

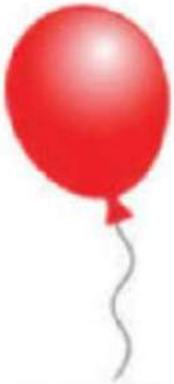

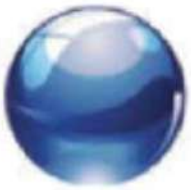

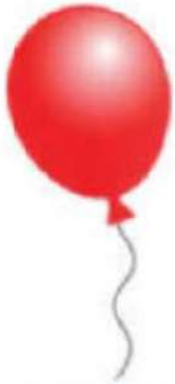

Date _____ Homework ☐ Classwork ☐

علّمني بعلمك

I can say. Which one has more.

Weight

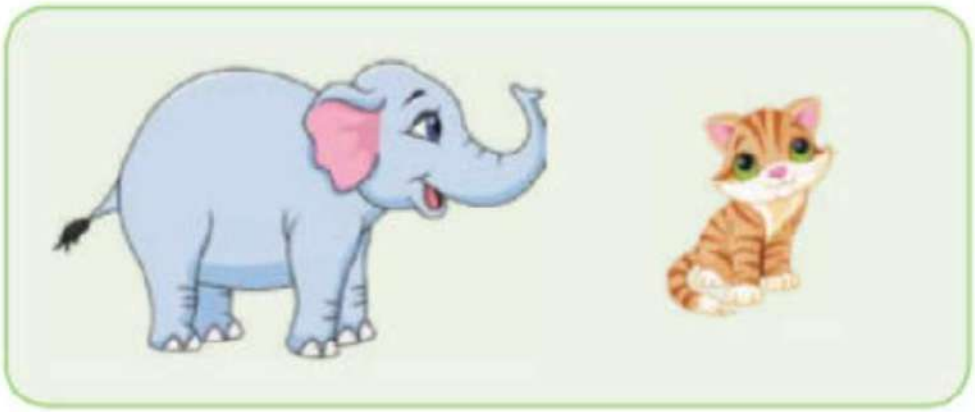

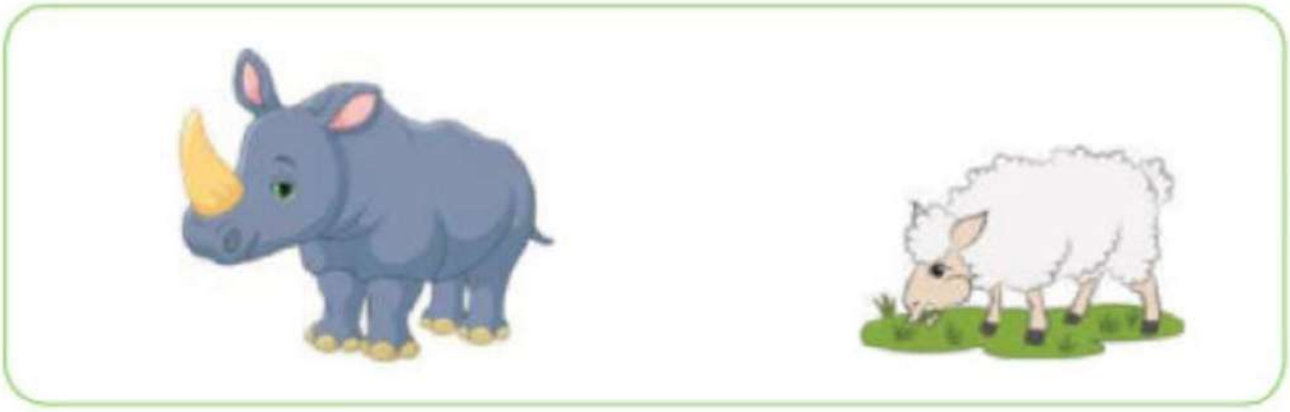

Length

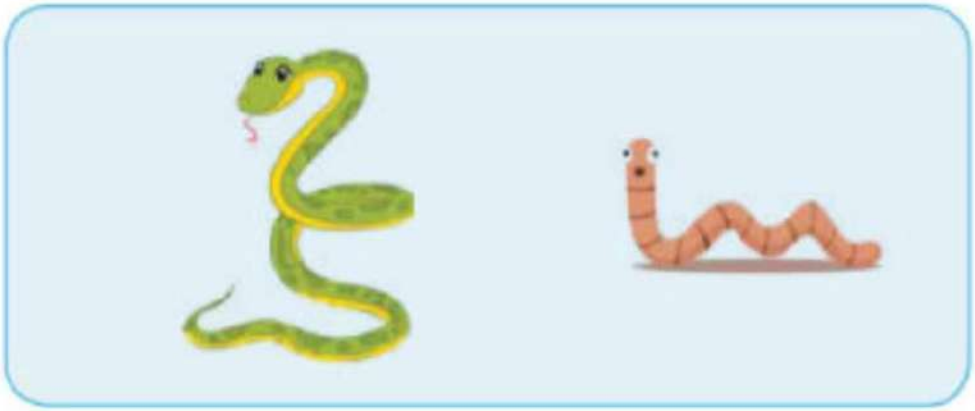

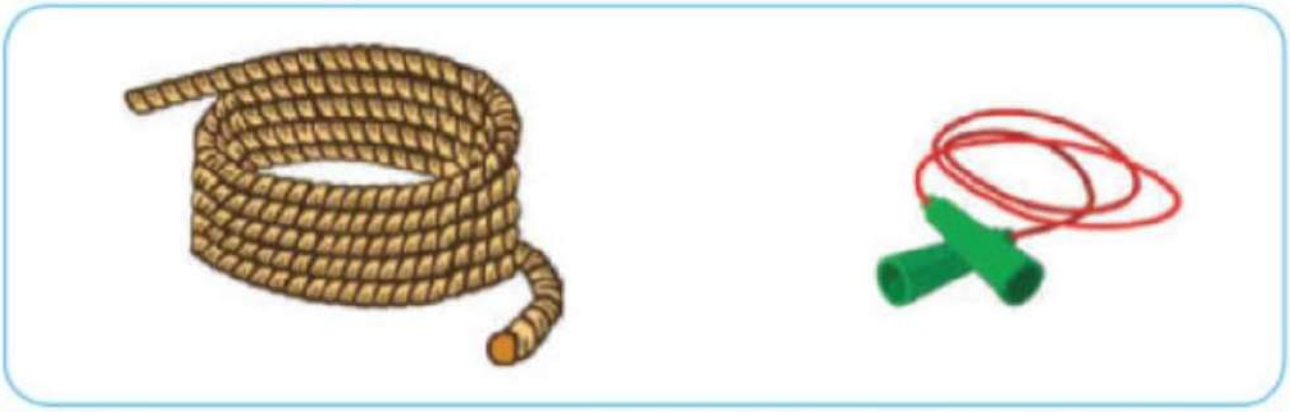

Date		Homework		Classwork	

علّمني بعلمك

Height

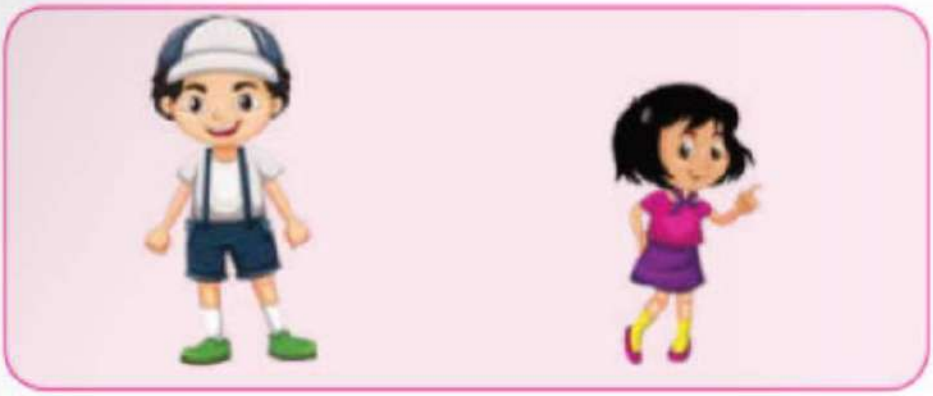

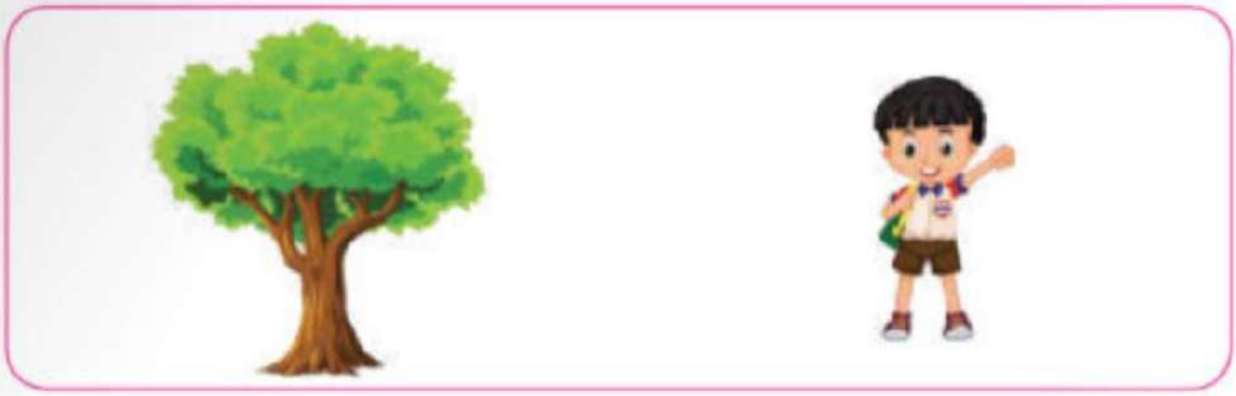

Capacity

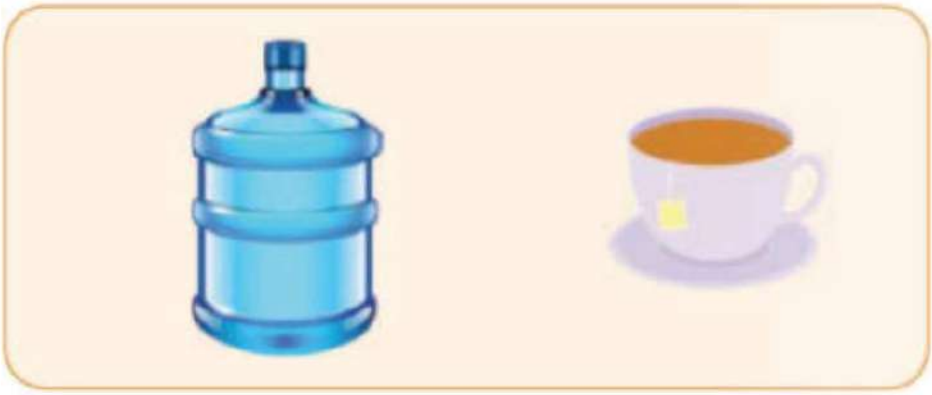

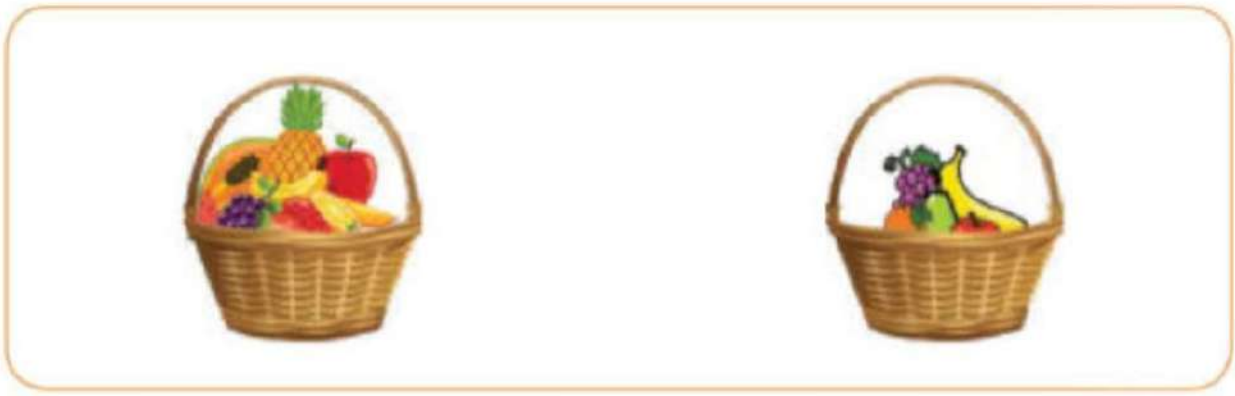

Date | Homework | Classwork

علمني بعلمك

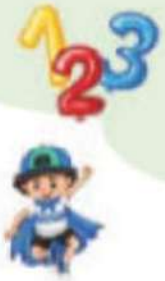

Greater than and Less than

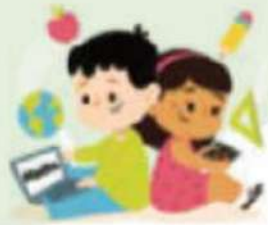

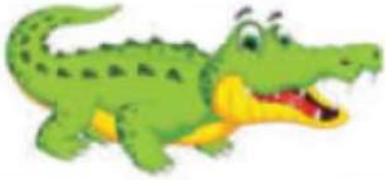

4	>	2	2	>	1
5	>	3	3	>	2
2	<	4	1	<	2
3	<	5	2	<	3

Greater than

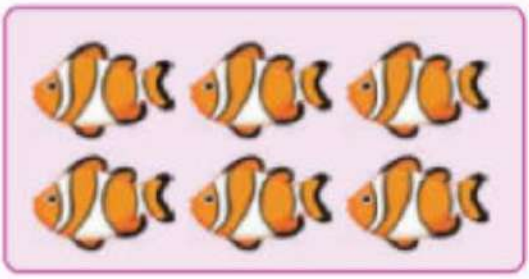

>

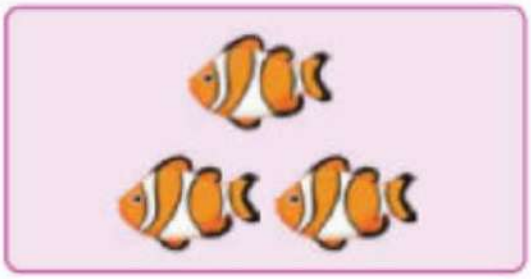

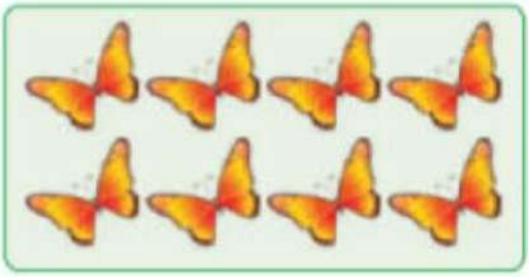

>

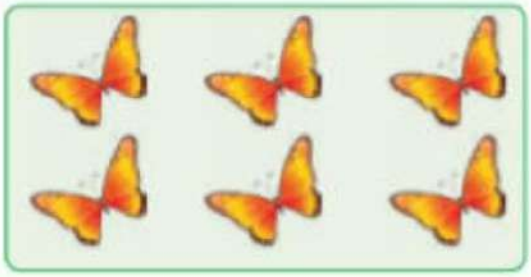

Date | Homework | Classwork

Less than

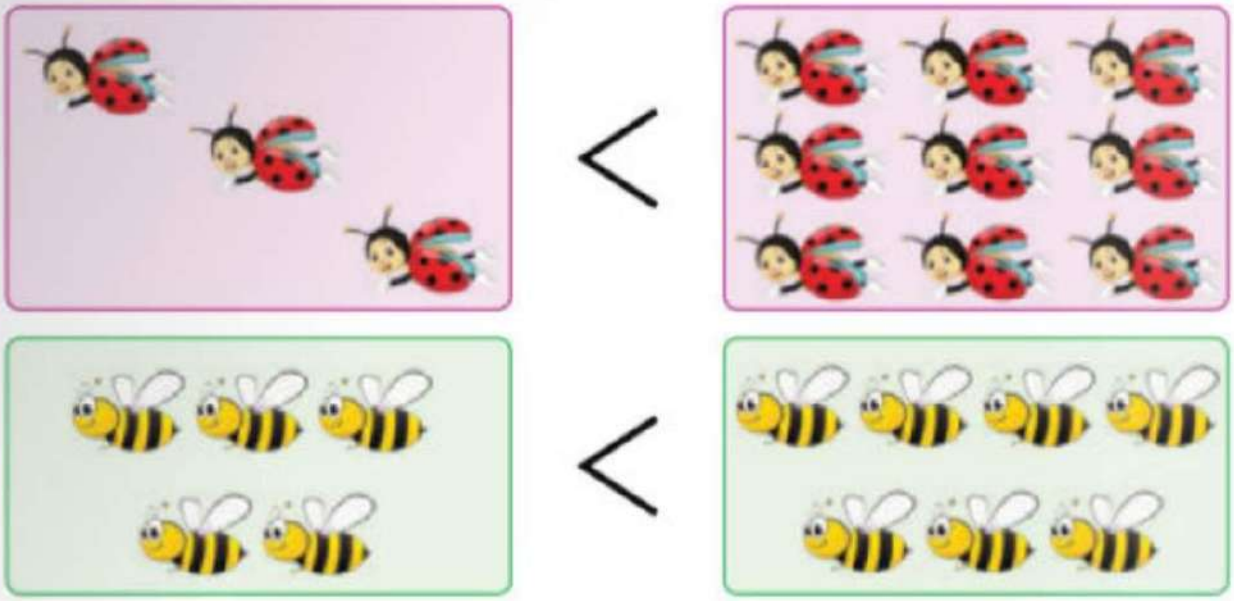

Equals to

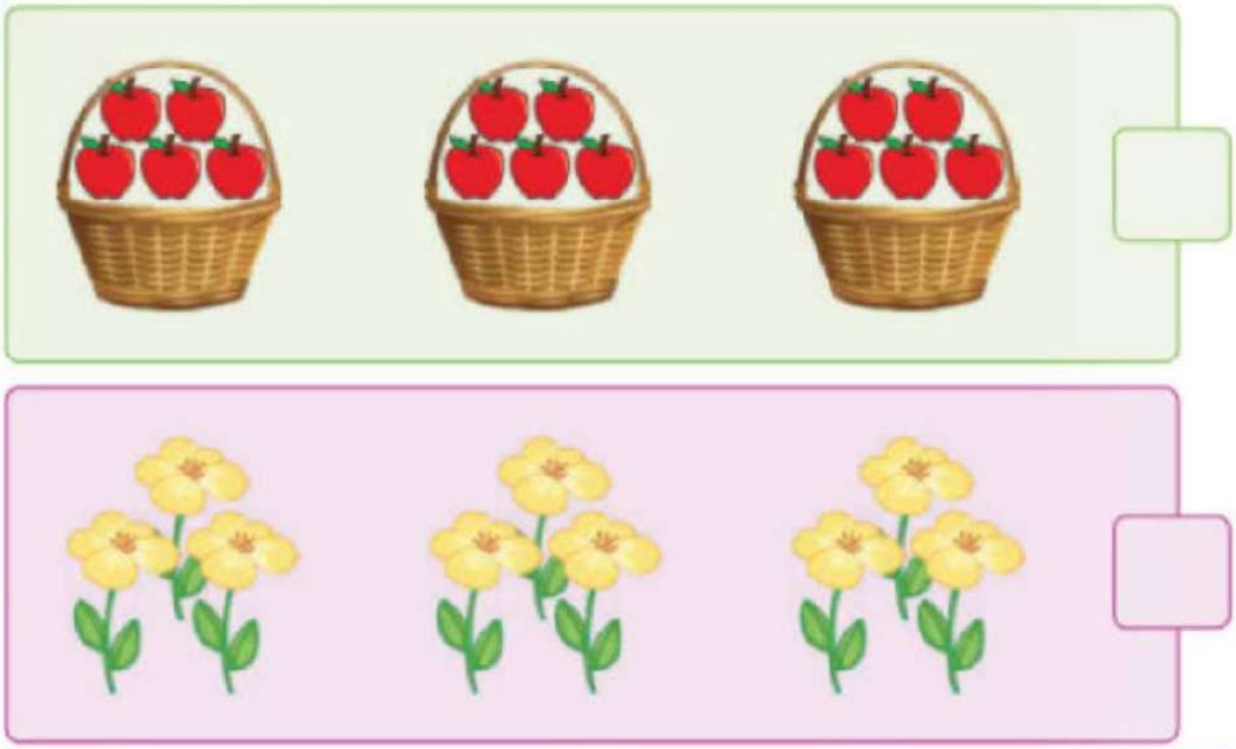

Tick (✓) equal picture.

Date		Homework		Classwork	

علّمني بعلمك

12	=	12	9	=	9
5	=	5	4	=	4
10	=	10	1	=	1

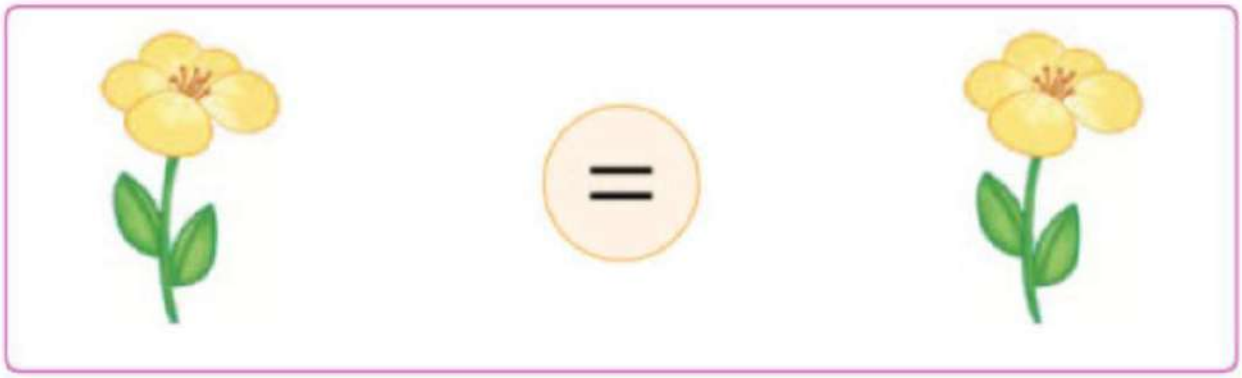

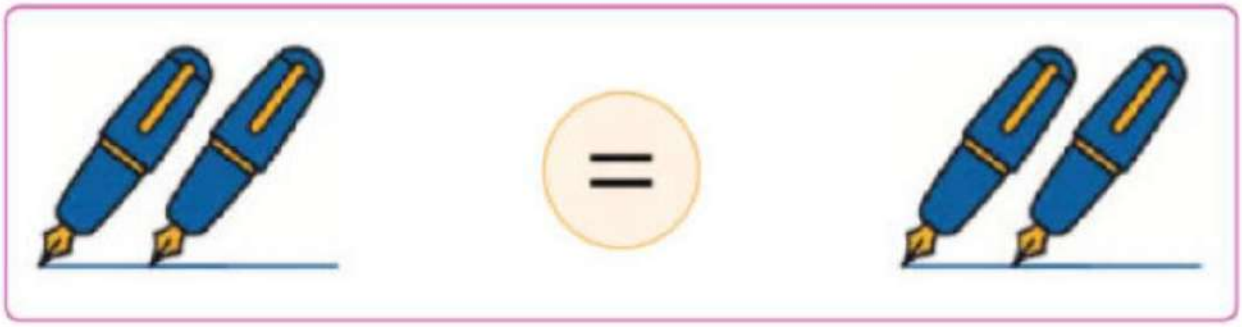

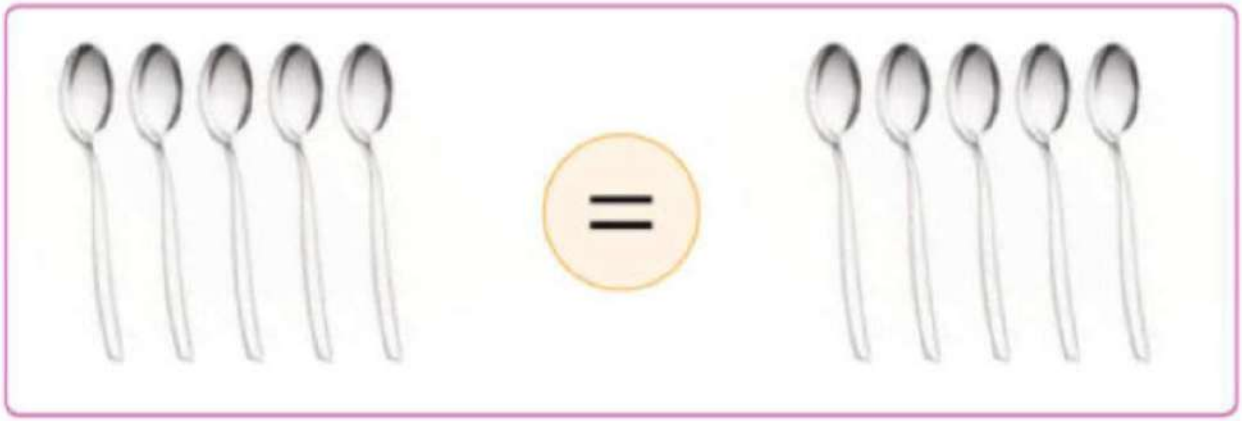

Date Homework Classwork

Put sign < > =

5		3	9		9
6		1	15		16
20		40	45		41

Patterns

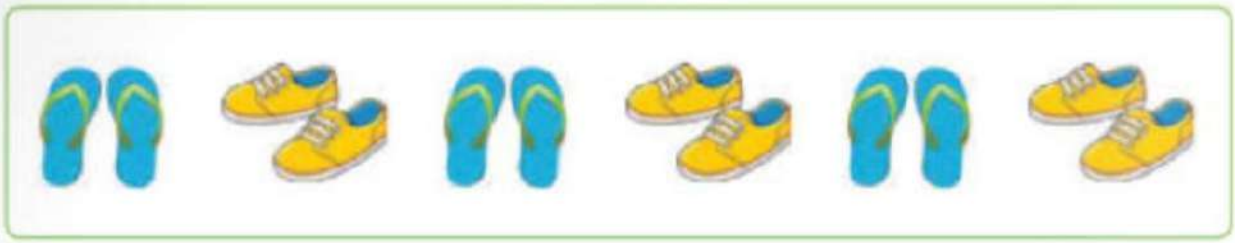

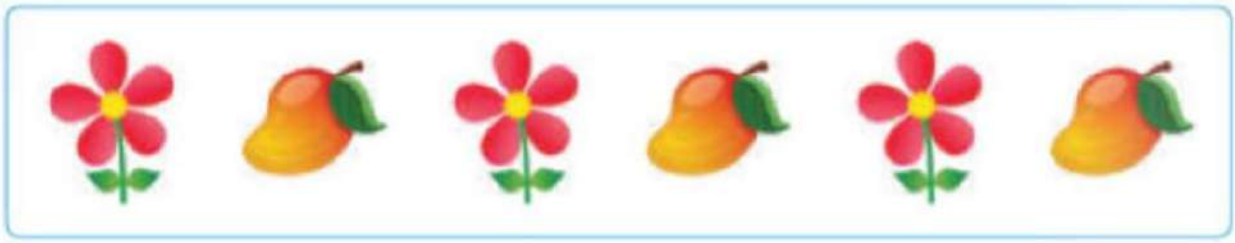

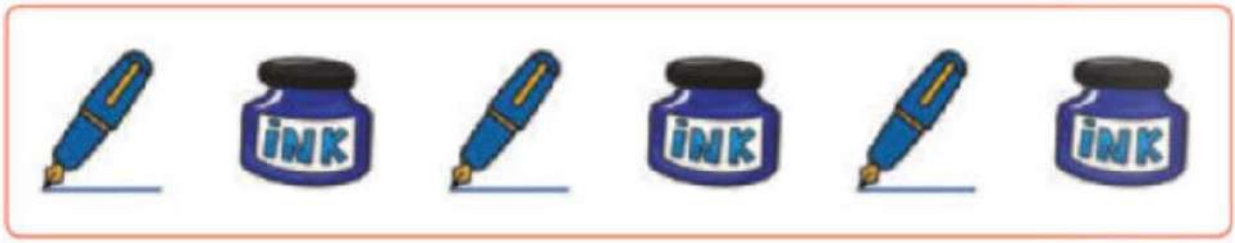

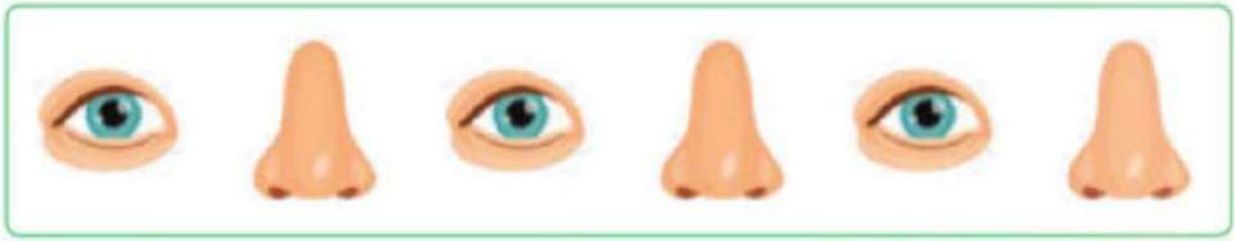

Date Homework Classwork

علمني بعلمك

Continue the pattern by drawing the correct picture.

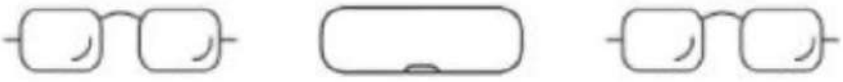

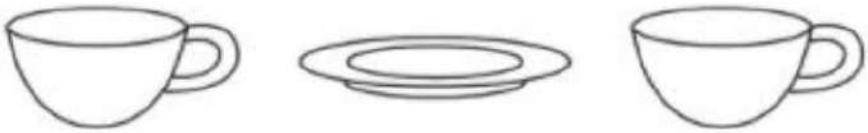

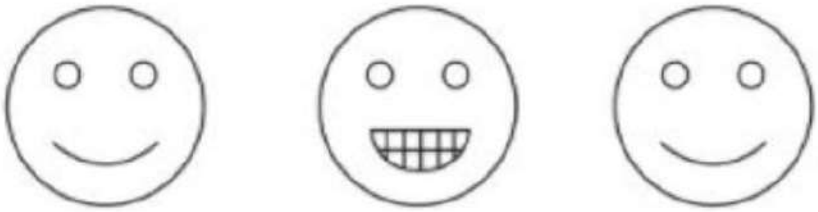

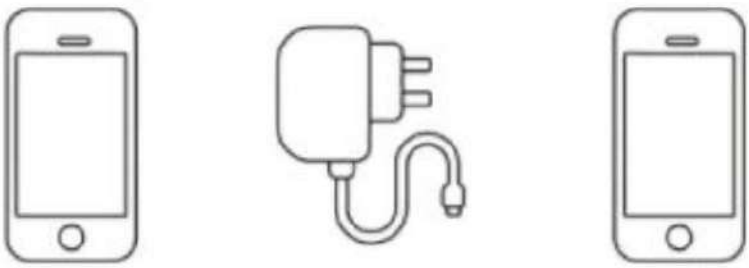

Date Homework Classwork

علمني بعلمك

Complete the number pattern.

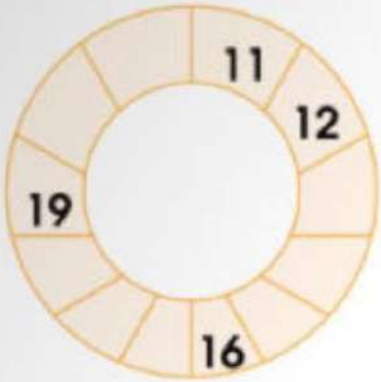

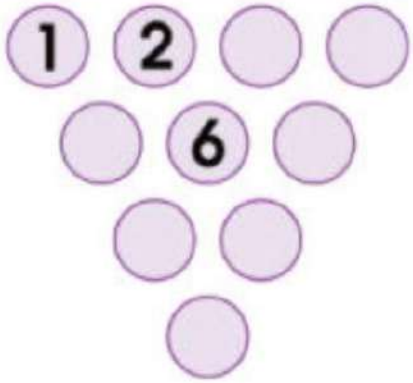

How many hens are there ?

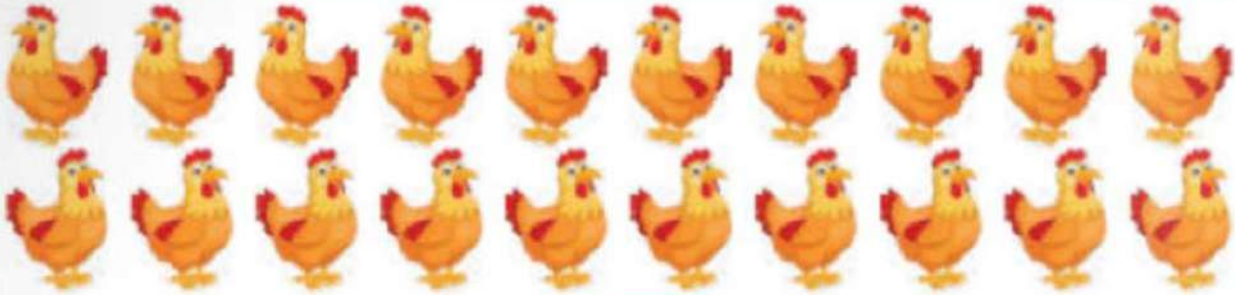

There are ☐ hens.

This chicken has lost his fat mother. Can you draw a fat father for him ?

Date ☐ Homework ☐ Classwork ☐

علمني بعلمك

Fill in the missing numbers.

9 ☐ 11	27 28 ☐
☐ 18 11	8 ☐ 10

Before	Between	After
☐ 6	15 ☐ 17	27 ☐
☐ 9	19 ☐ 21	36 ☐
☐ 10	23 ☐ 25	45 ☐
☐ 18	35 ☐ 37	19 ☐
☐ 17	45 ☐ 47	11 ☐

Date ☐ Homework ☐ Classwork ☐

Write the missing numbers that come in between.

9		11

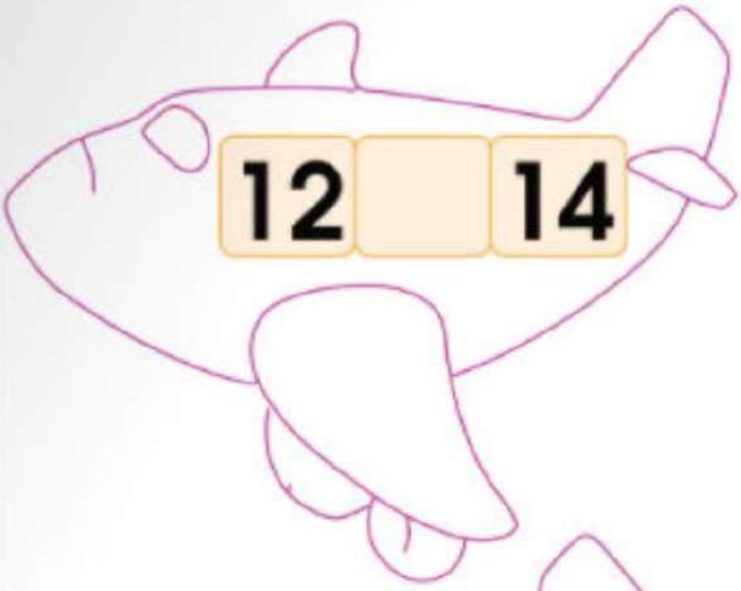

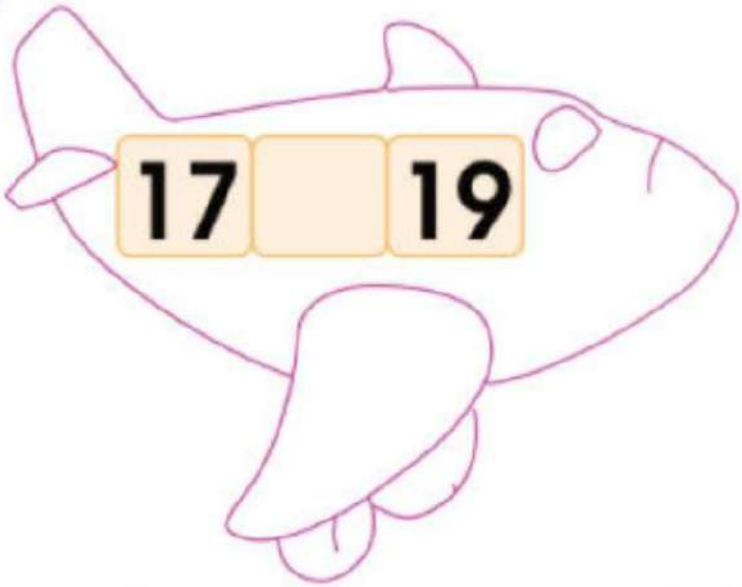

19		21

42		44

42		44

Date _____ Homework ☐ Classwork ☐

علمني بعلمك

Telling Time

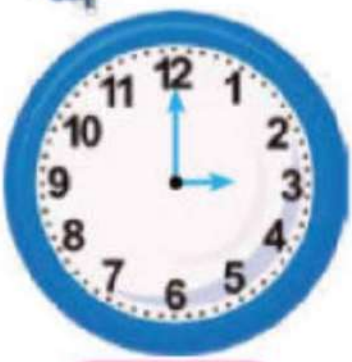

03 :00

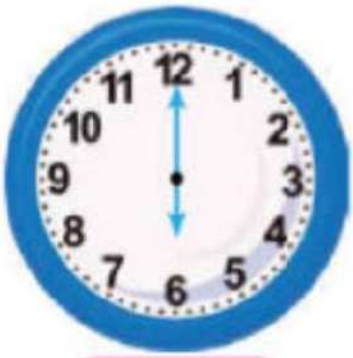

06 :00

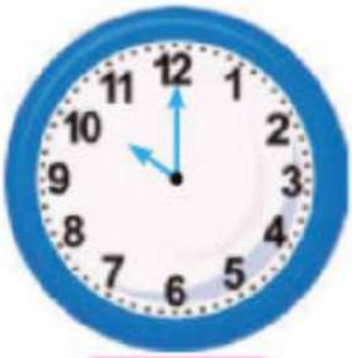

10 :00

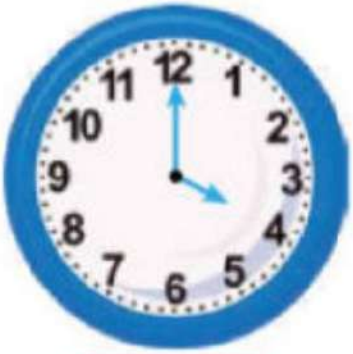

04 :00

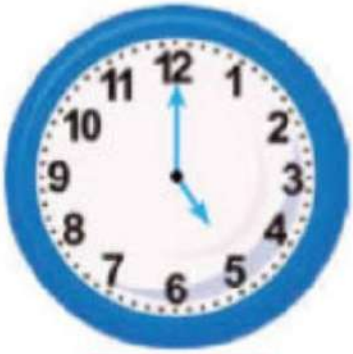

05 :00

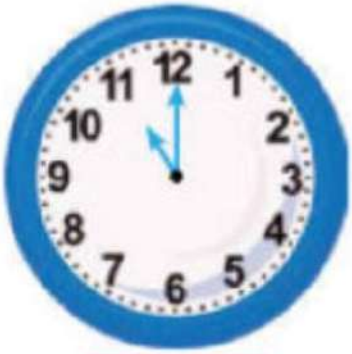

11 :00

Look at the clocks and write the time.

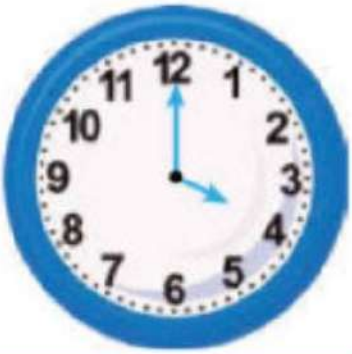

:00

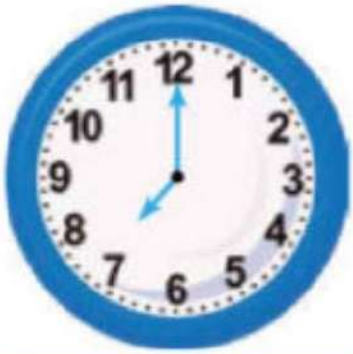

:00

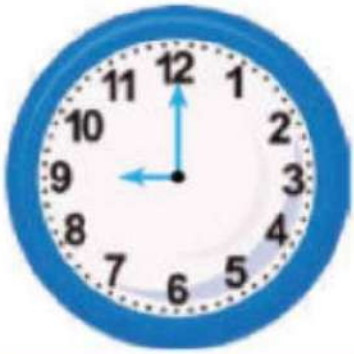

:00

Date | Homework | Classwork

Say and write the reverse numbers. One has been done for you.

10	20	30	40	50
9	19	29	39	49
8				
7				
6				
5				
4				
3				
2				
1				

Date Homework Classwork

Match the same flower.

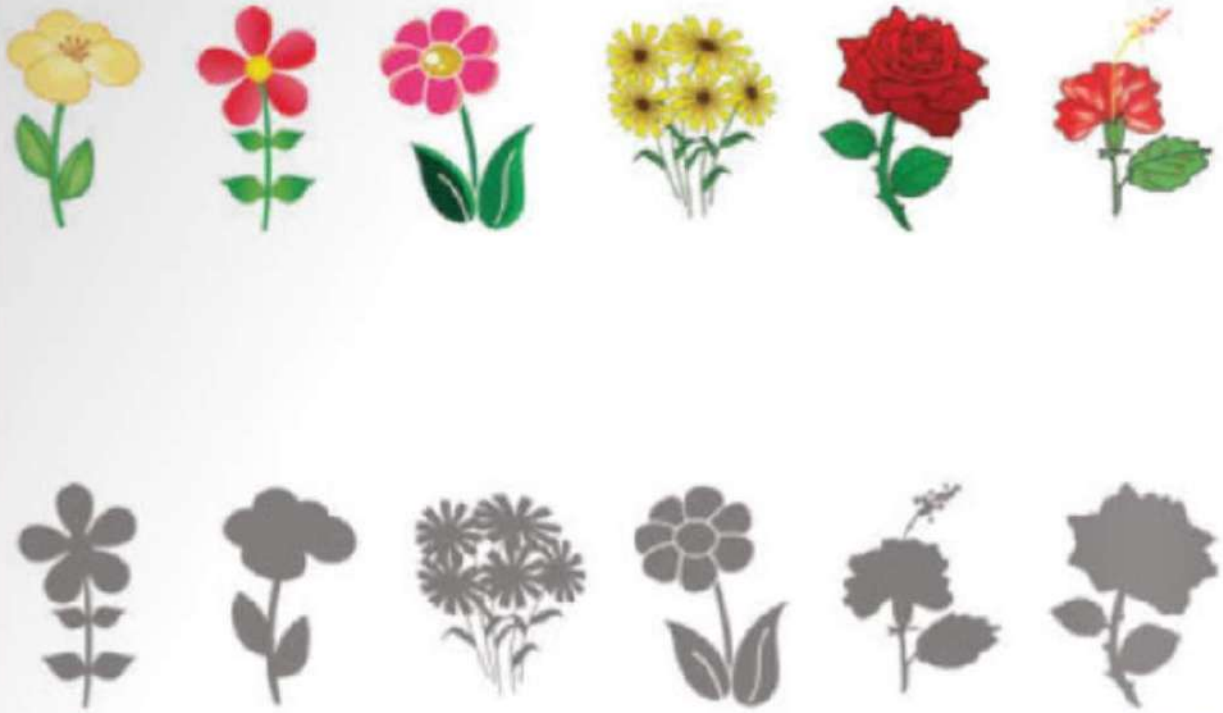

Your reading level ?

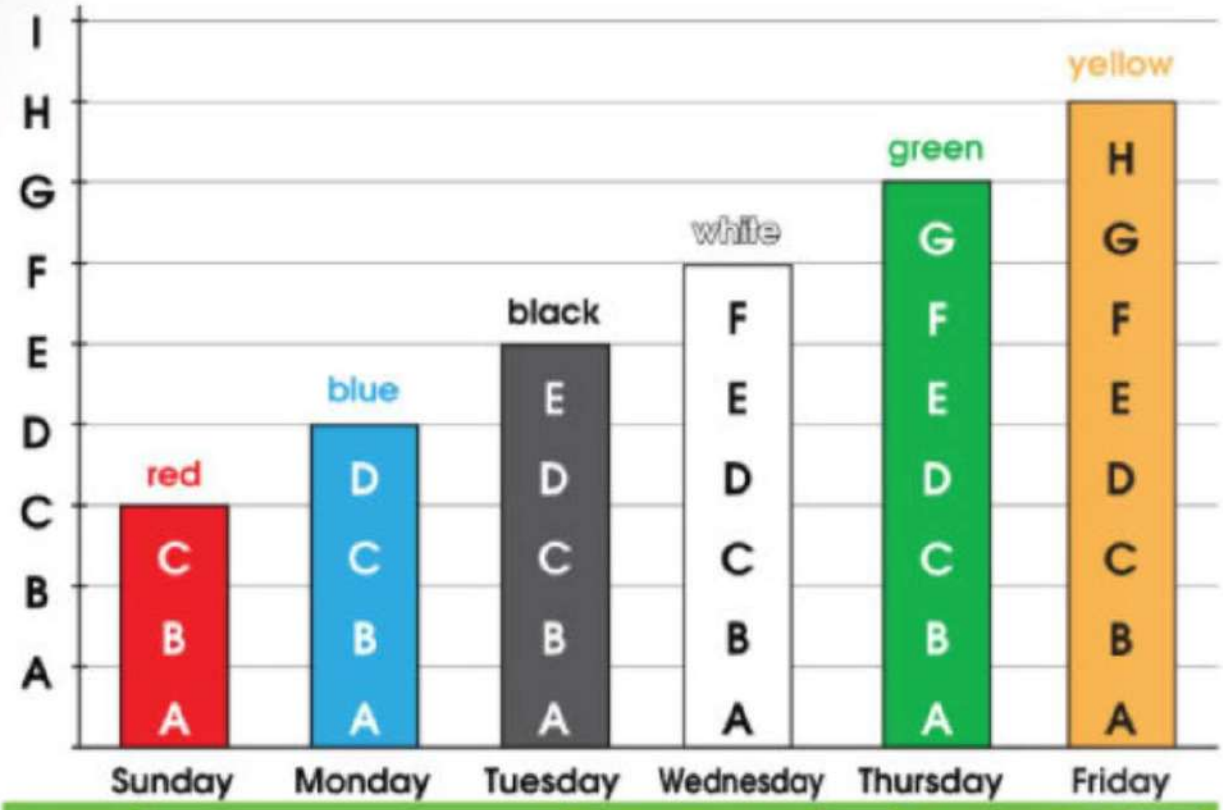

Date Homework Classwork

علمني بعلمك

Colour graph.

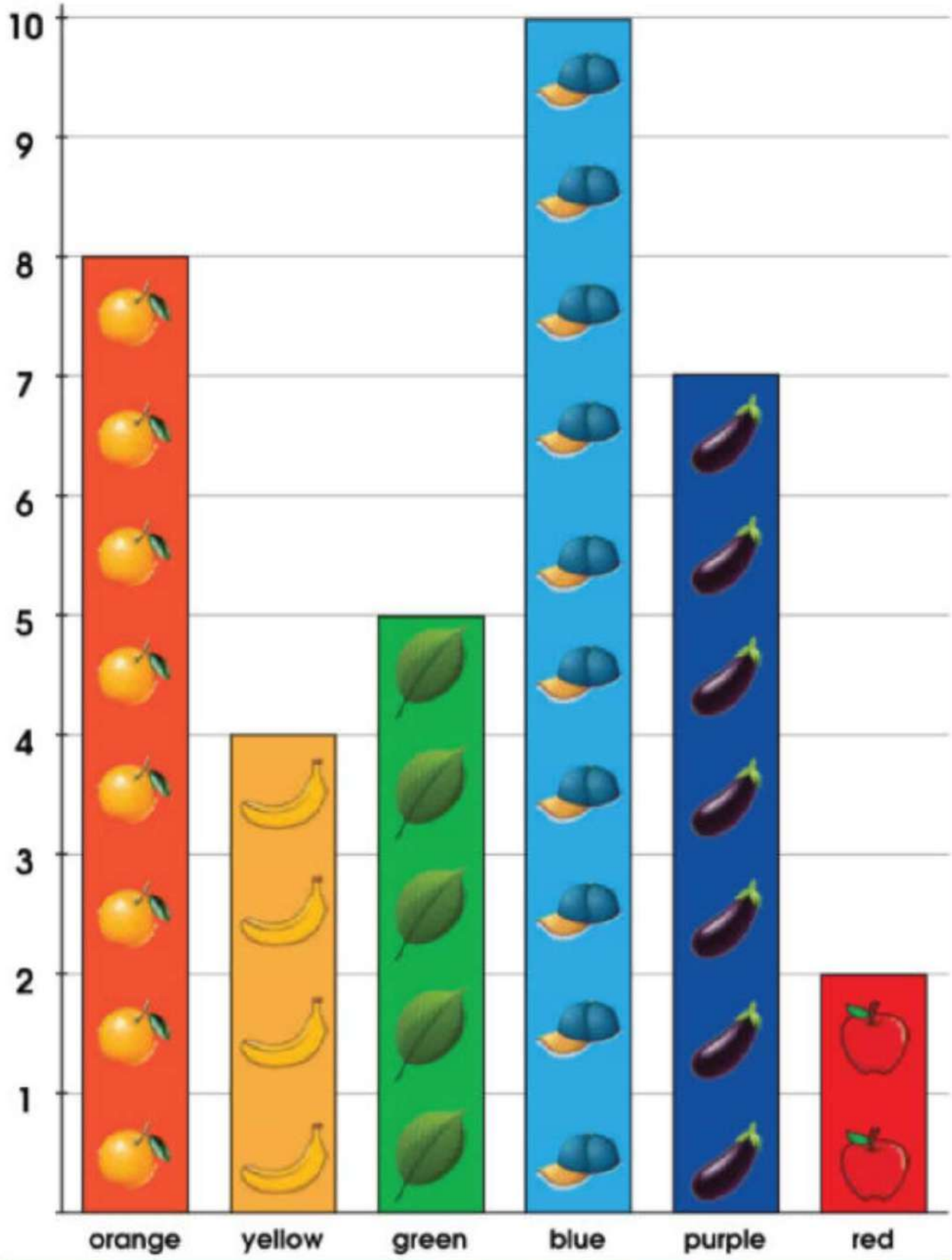

Date | Homework | Classwork

Winter graph.

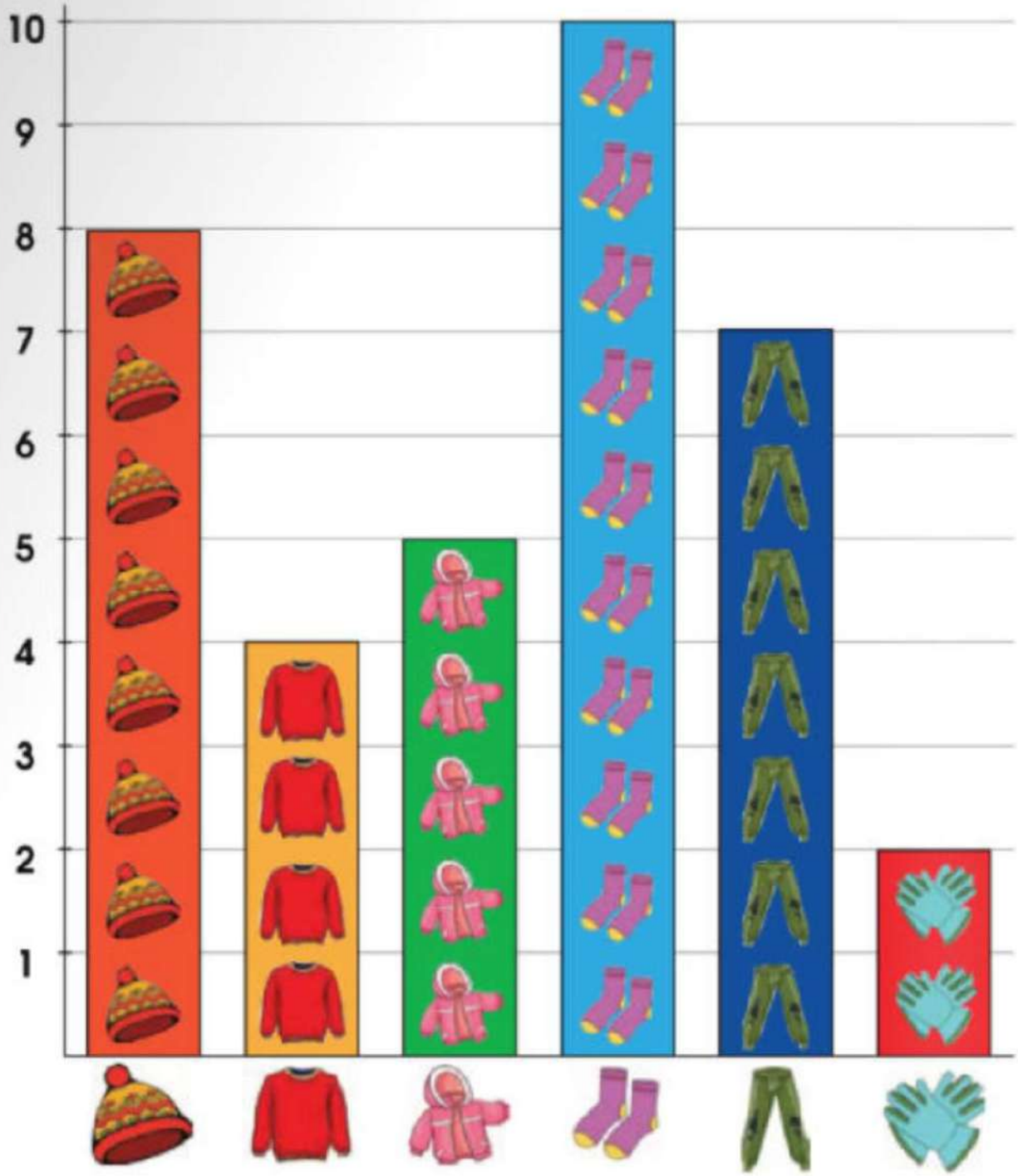

Which clothes do you use most of the time?

Which clothes you do not use most of the time?

Do you have same number of clothes during winter?

Date		Homework		Classwork	

علمني بعلمك

Count and write.

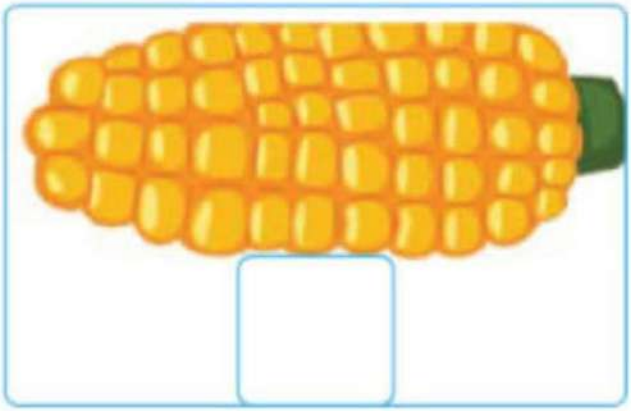

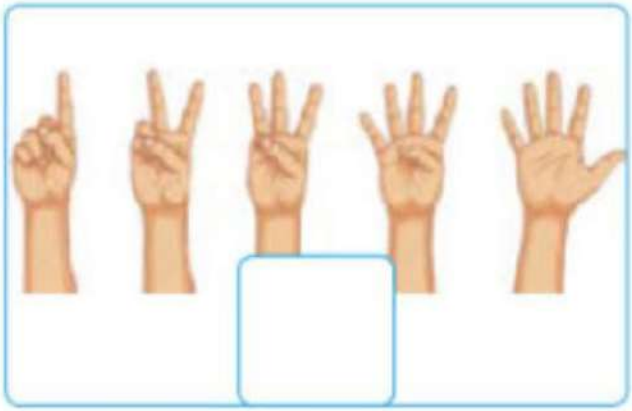

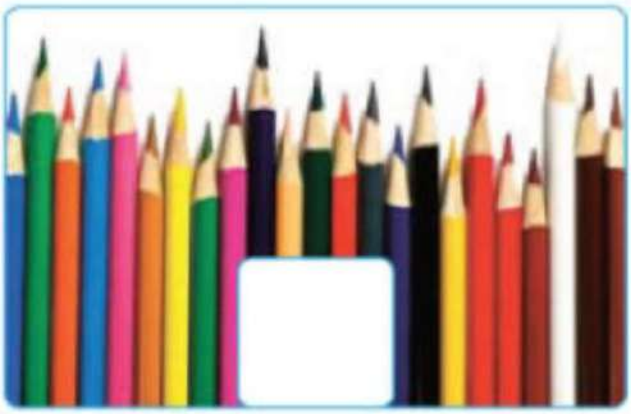

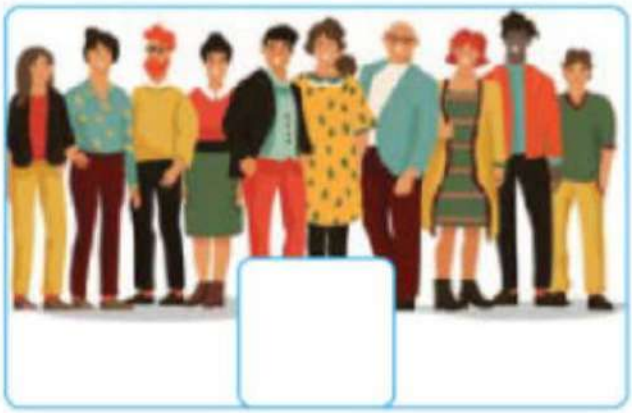

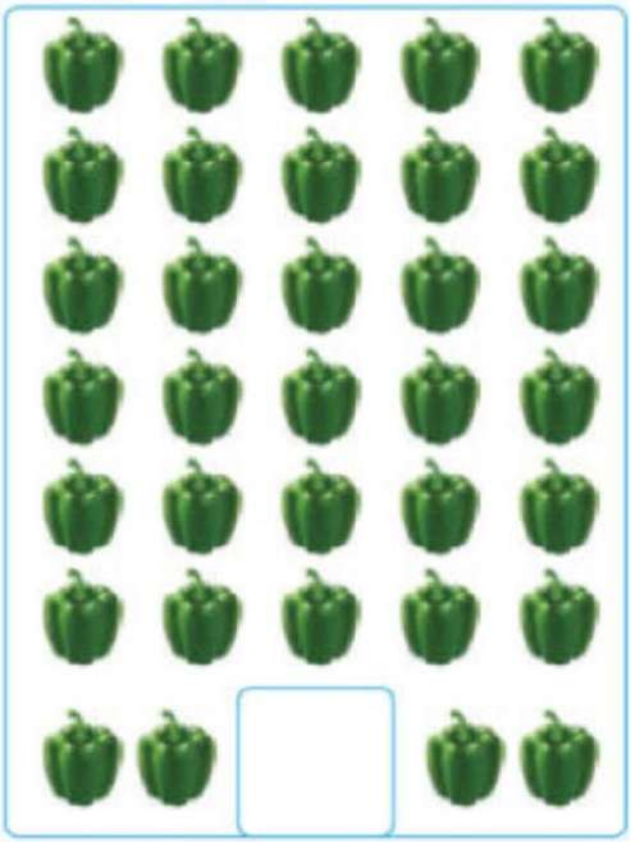

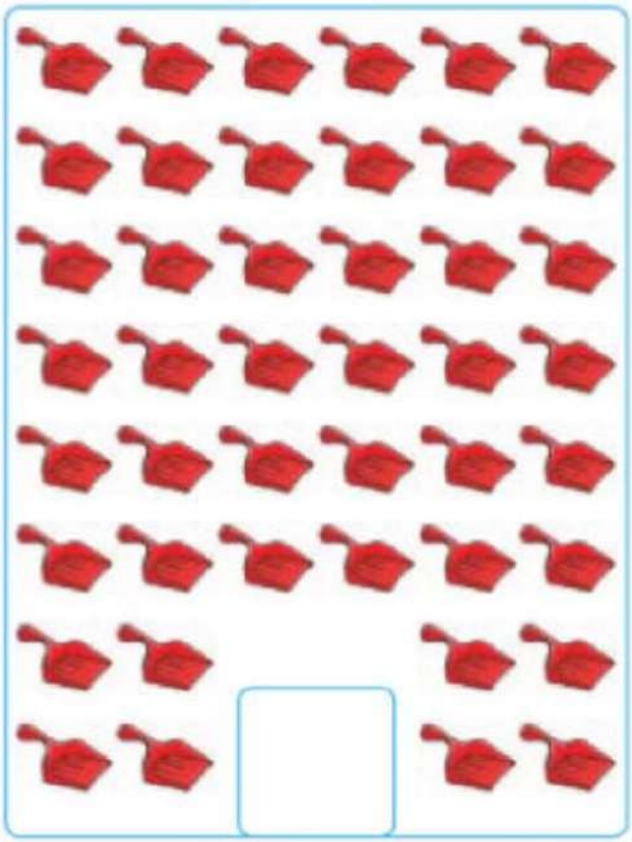

Date | Homework | Classwork

Addition

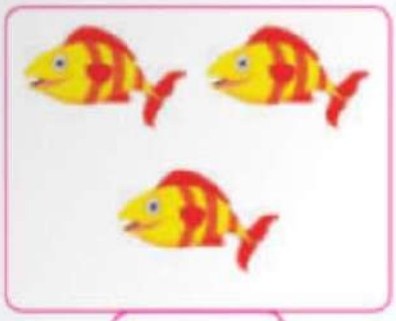

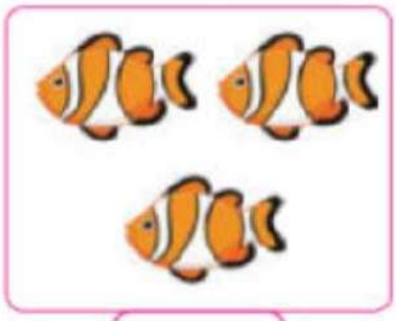

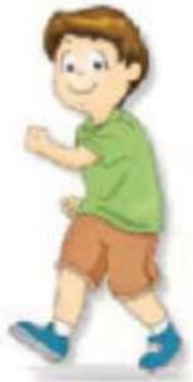

Shohan saw 3 fishes in the morning and 3 more in the afternoon. How many fishes did he see in all?

3

3

3 + 3 = 6

6 fishes

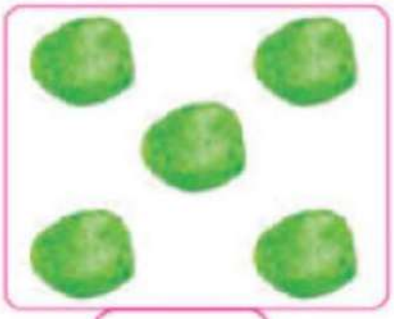

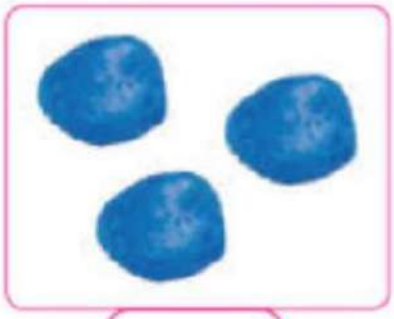

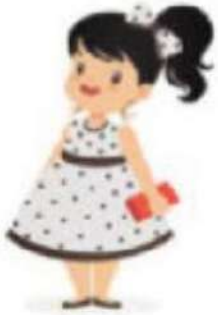

Suhana found 5 stones in the ground then she found 3 more. How many stones did she find in all?

5

3

5 + 3 = 8

8 stones

Date Homework Classwork

علمني بعلمك

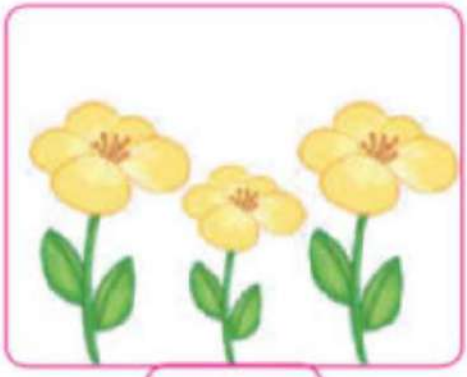

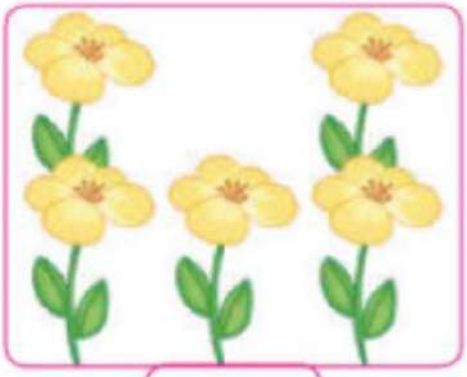

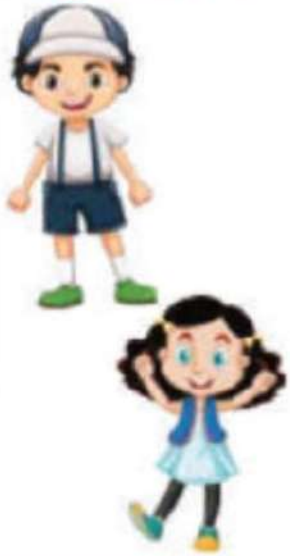

Megha picked up 3 flowers. Mohamad picked up 5. How many did they pick up all together?

3

5

3 + 5 = 8

8 flowers

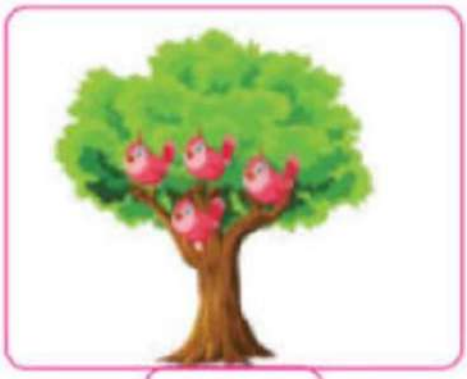

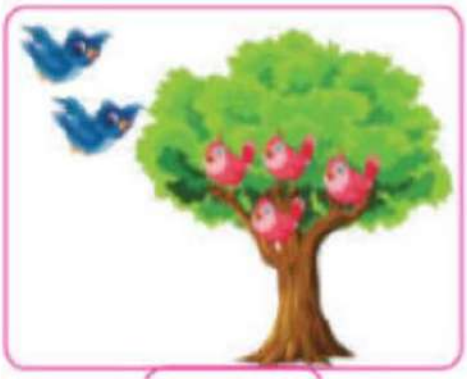

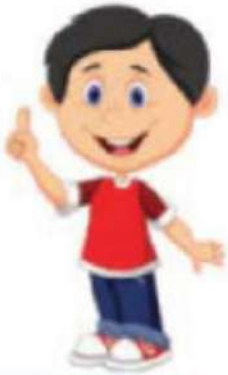

There are 4 birds sitting on a tree. 2 more birds join them. How many birds are there now?

4

2

4 + 2 = 6

6 birds

Date Homework Classwork

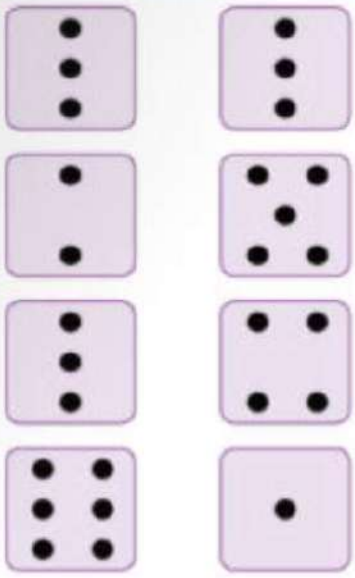

Count the dots and work out the problems. Then write the correct answer.

3 + 3 = 6

2 + 5 = ☐

3 + 4 = ☐

6 + 1 = ☐

Work out the problems and then match them with the correct answer.

2 + 1 =	7
4 + 3 =	6
1 + 5 =	3
7 + 3 =	10
5 + 2 =	7
2 + 6 =	8

Date ☐ Homework ☐ Classwork ☐

علمني بعلمك

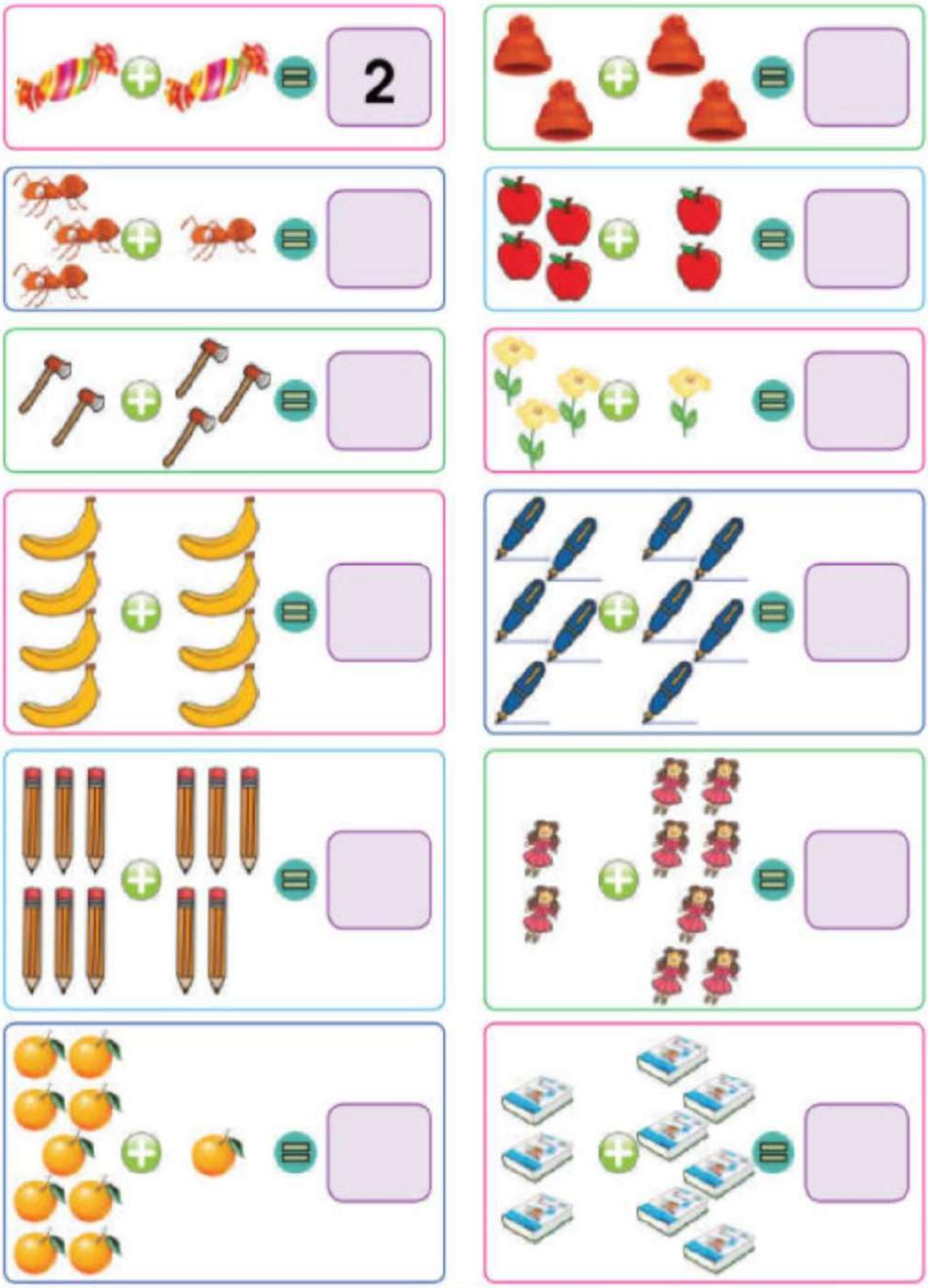

Date Homework Classwork

4 + 2 =	1 + 1 =
2 + 5 =	2 + 3 =
6 + 3 =	2 + 4 =
5 + 5 =	3 + 3 =
3 + 3 =	3 + 4 =
7 + 3 =	7 + 1 =
2 + 8 =	8 + 2 =
4 + 4 =	5 + 2 =

Date Homework Classwork

علمني بعلمك

Subtraction

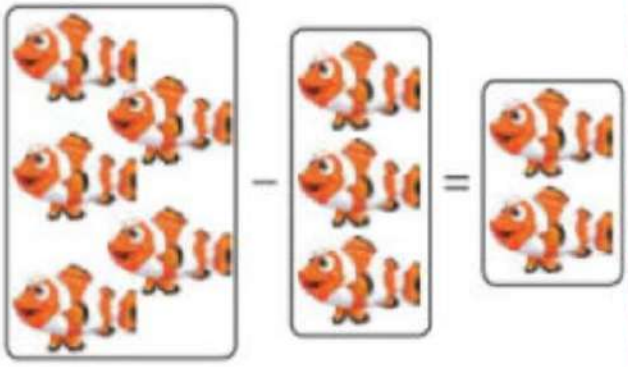

I have 5 fishes.
Hungry monster ate 3 fishes.
Now I have only 2 fishes.

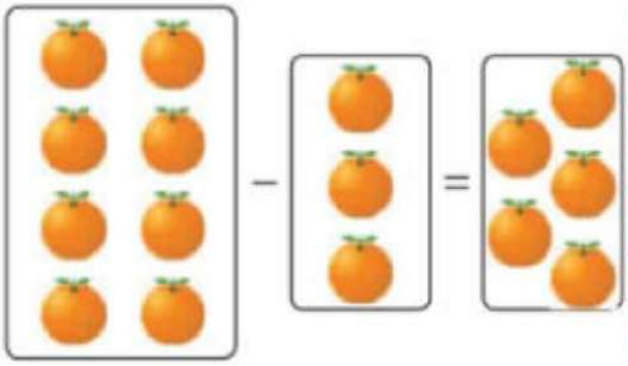

I have 8 oranges.
Hungry monster ate 3 oranges.
Now I have only 5.

I have 10 erasers.
Hungry monster ate them all.
Now I have 0.

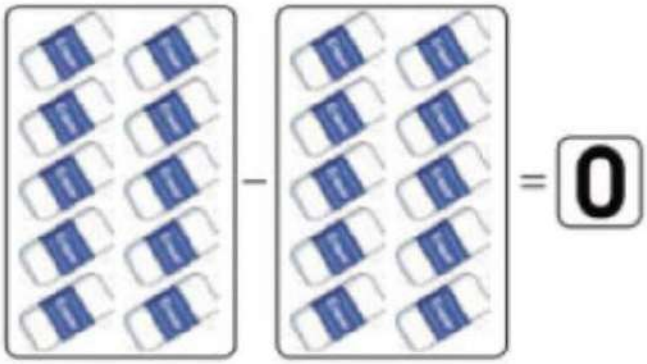

Date | Homework | Classwork

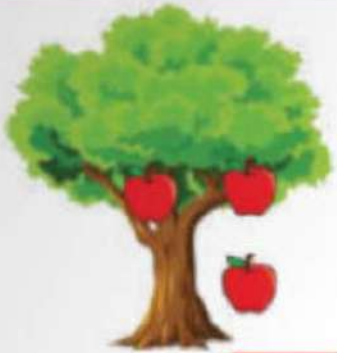

3 – 1 = 2

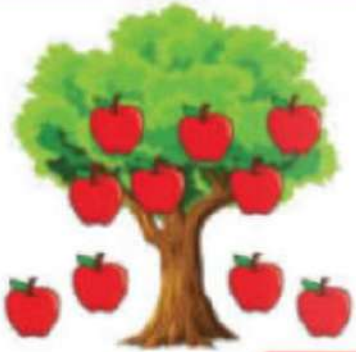

10 – 4 =

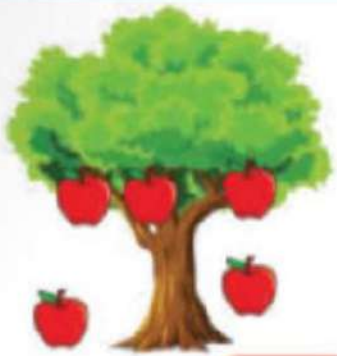

5 – 2 =

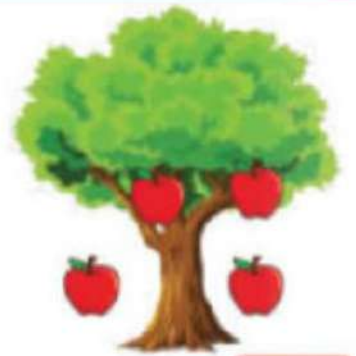

4 – 2 =

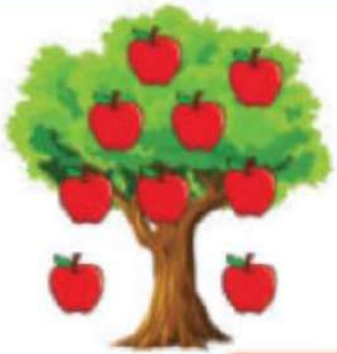

9 – 2 =

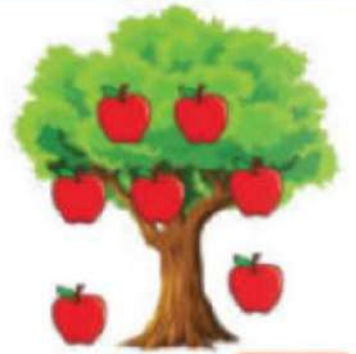

7 – 2 =

Date Homework Classwork

علمني بعلمك

My mother had 10 bangles. 2 got broken. How many are left?

10 − 2 = ☐

I have 7 ice-creams. I gave 2 ice-creams to my friend. How many are left?

7 − 2 = ☐

Can you make 2, 3, 5 and 6 by subtracting two numbers? One has been down for you.

3 − 1 = 2

☐ − ☐ = 3

☐ − ☐ = 5

☐ − ☐ = 6

Date ☐ Homework ☐ Classwork ☐

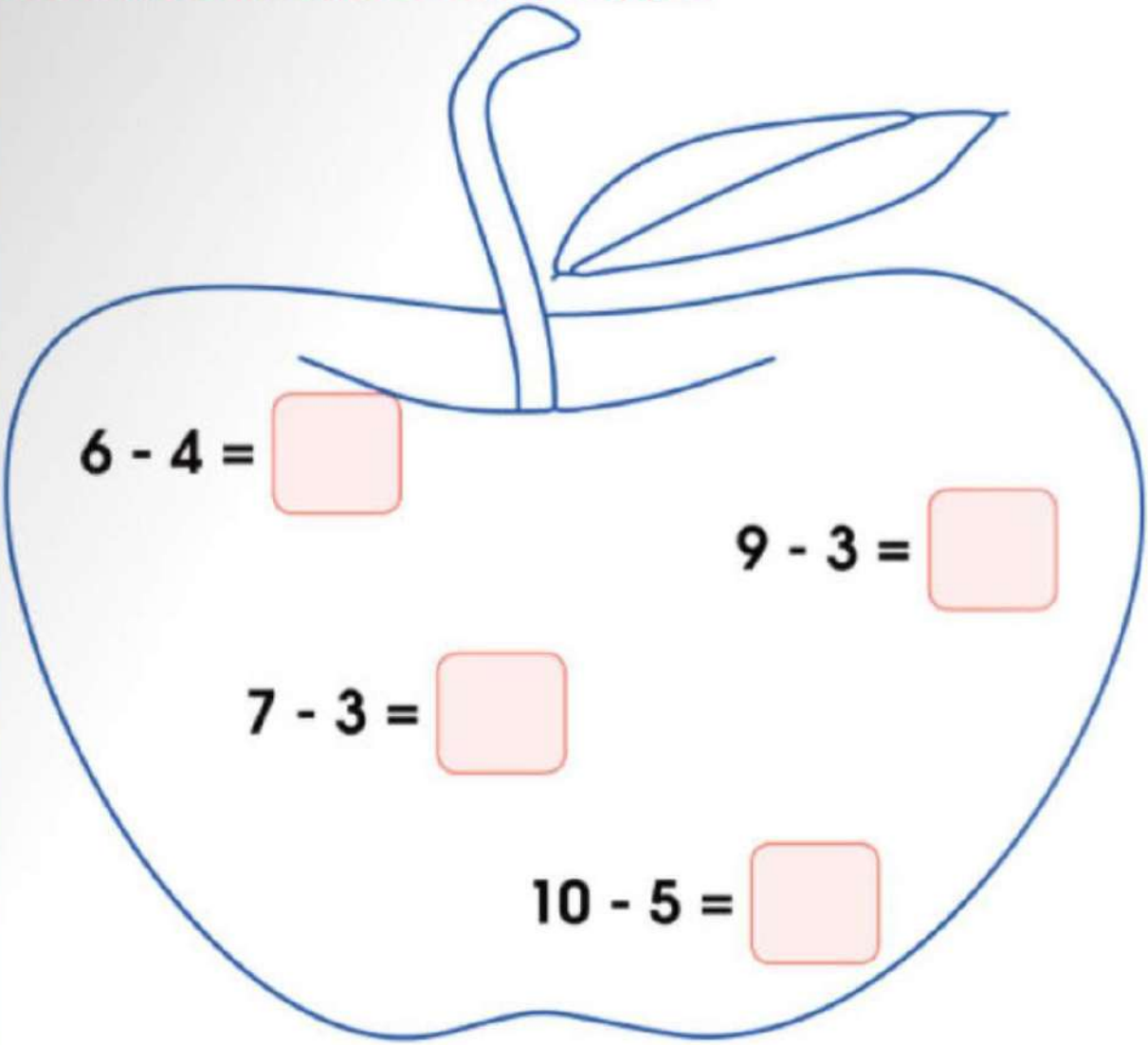

Solve the sum and colour the apple.

Tick (✓) the correct mushroom.

9 - 6 = ?

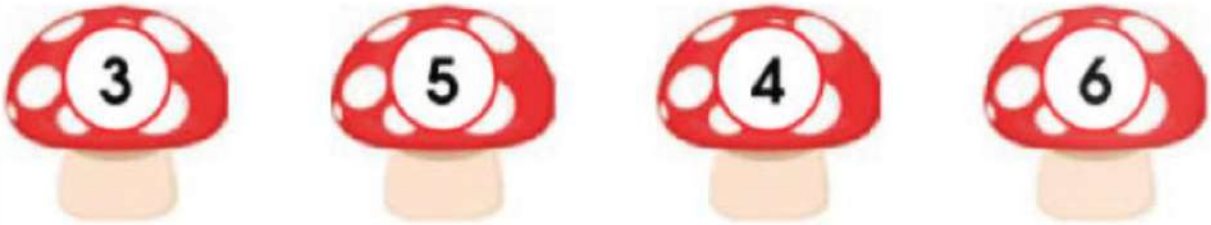

Date Homework Classwork

علمني بعلمك

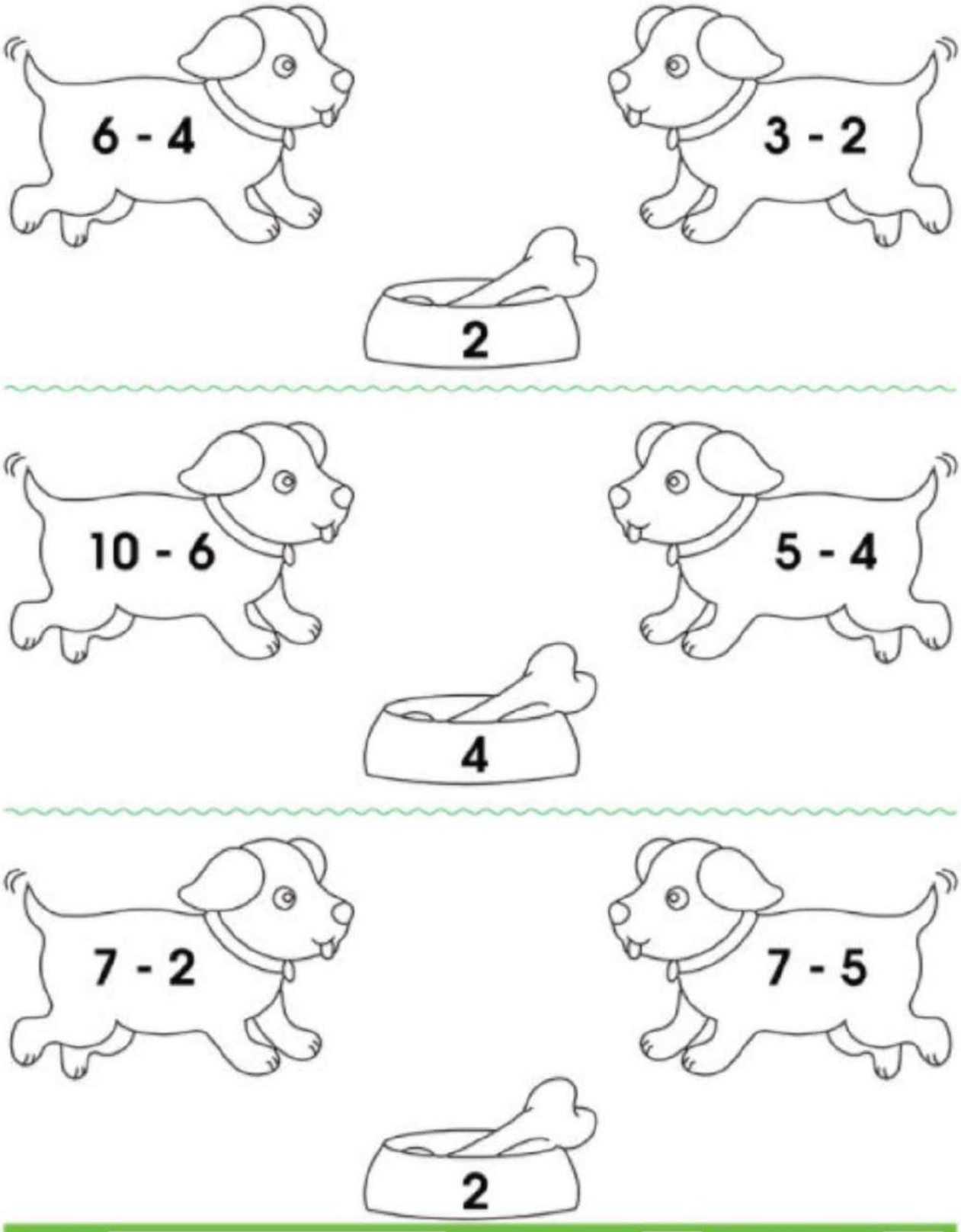

Colour the dogs with the correct calculation that matches with the dishes.

Date | Homework | Classwork

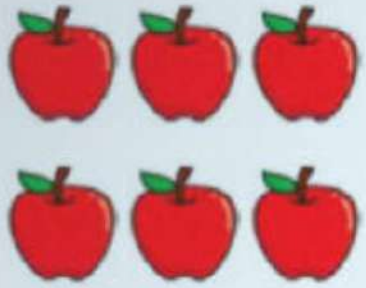

Write the correct answer in the box.

6 - 2 =

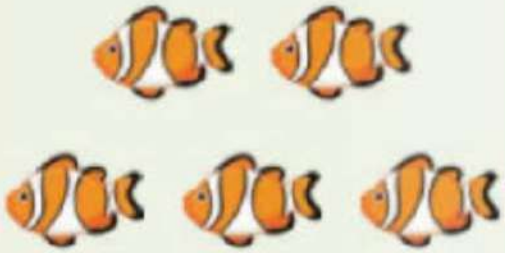

5 - 4 =

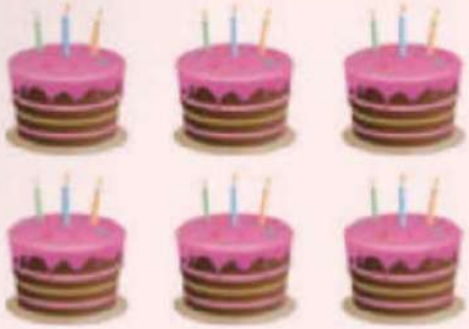

6 - 2 =

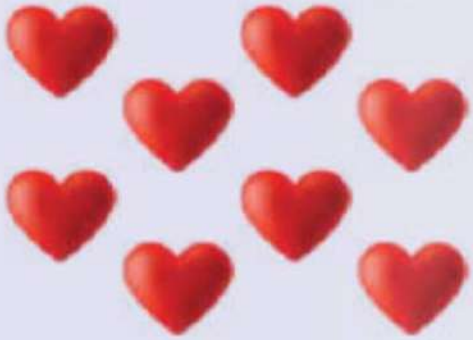

6 - 2 =

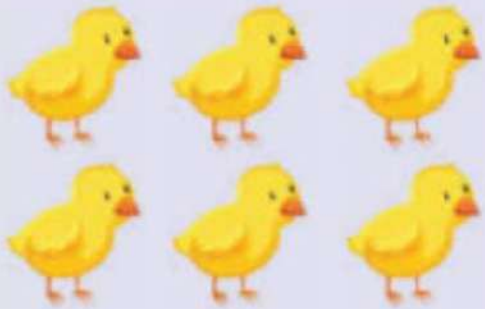

6 - 2 =

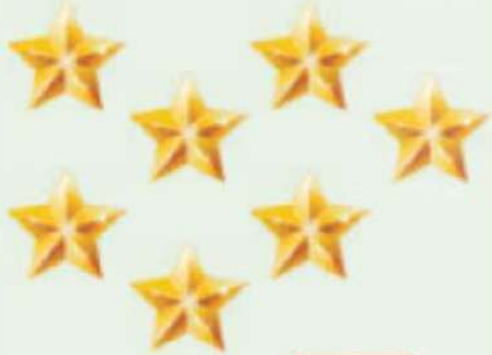

6 - 2 =

Date Homework Classwork

علمني بعلمك

Draw a line in between any 2 number that makes 5.

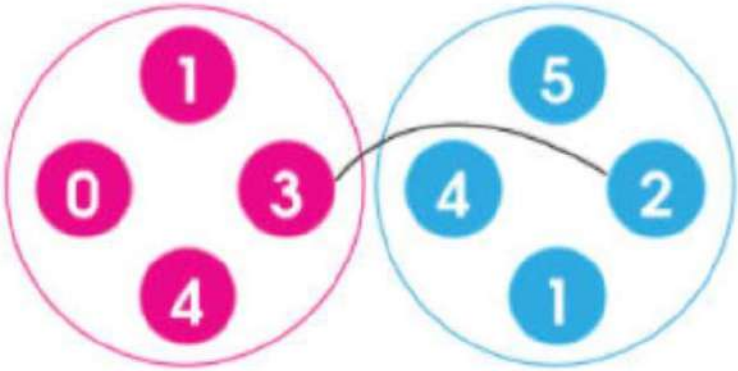

Example : 3 + 2 = 5

Complete by filling in the missing numbers.

6 + ☐ = 10

10 – 5 = ☐

10 – 5 = ☐

6 + ☐ = 10

Solve the sums.

1 2 3 4 5 6 7 8 9 10

6 + ☐ = 10

8 + ☐ = 10

7 + ☐ = 10

5 + ☐ = 10

Date		Homework		Classwork	

Categories

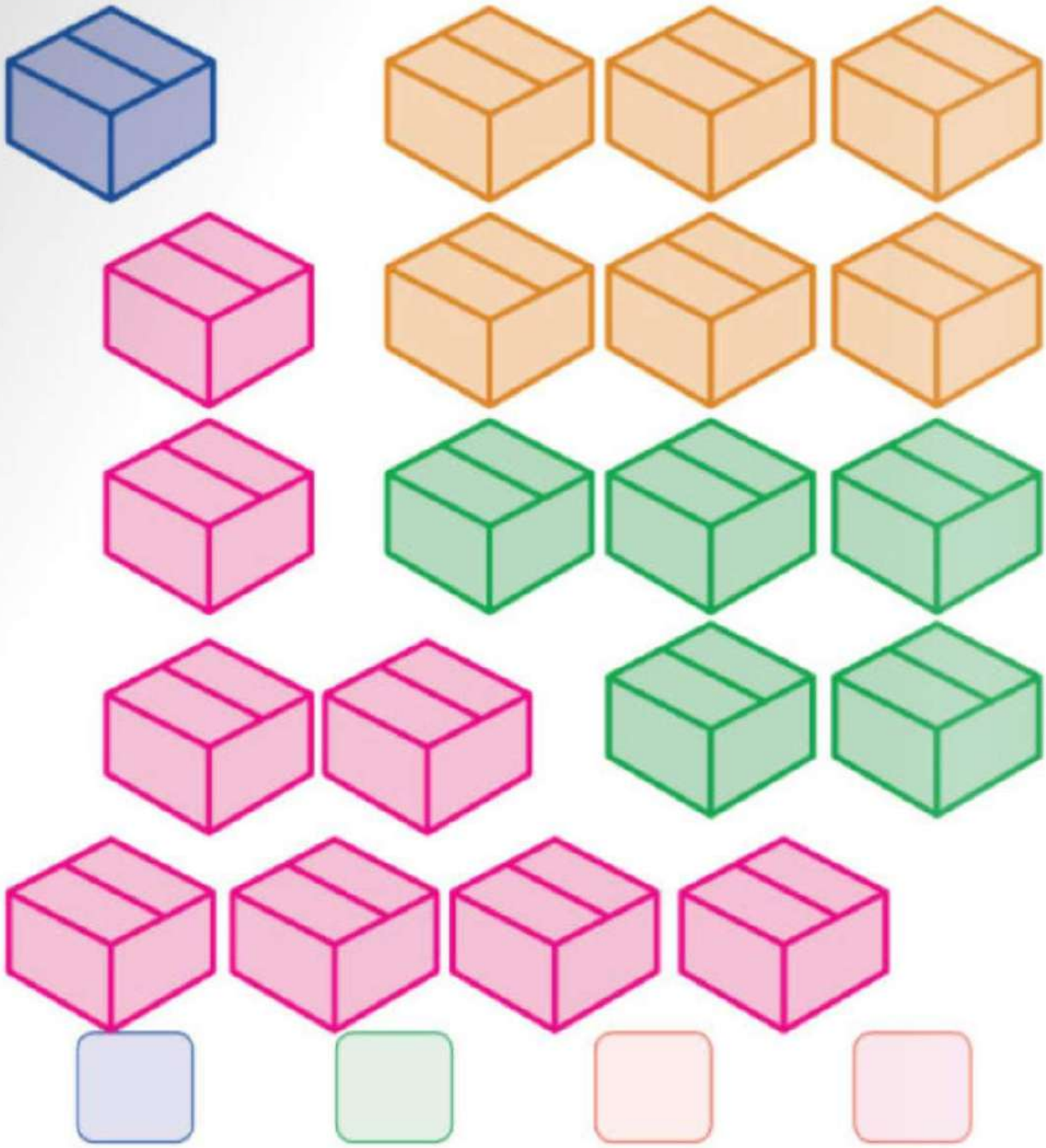

Look and discuss.

blue box green box yellow box pink box

Date Homework Classwork

علمني بعلمك

Number Chart

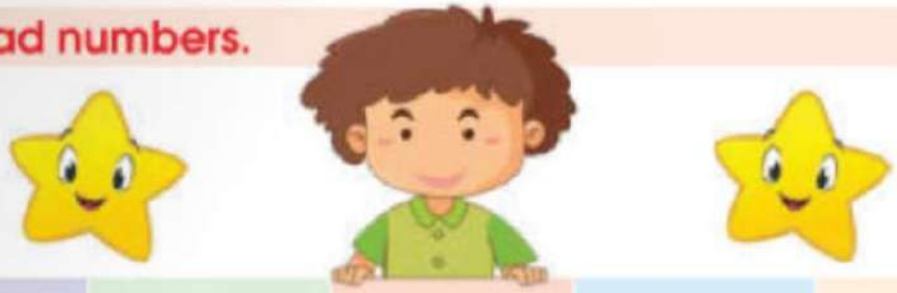

Let's read numbers.

1	2	3	4	5
6	7	8	9	10
11	12	13	14	15
16	17	18	19	20
21	22	23	24	25
26	27	28	29	30
31	32	33	34	35
36	37	38	39	40
41	42	43	44	45
46	47	48	49	50

Date _____ Homework ☐ Classwork ☐

علمني بعلمك

Colour by numbers.

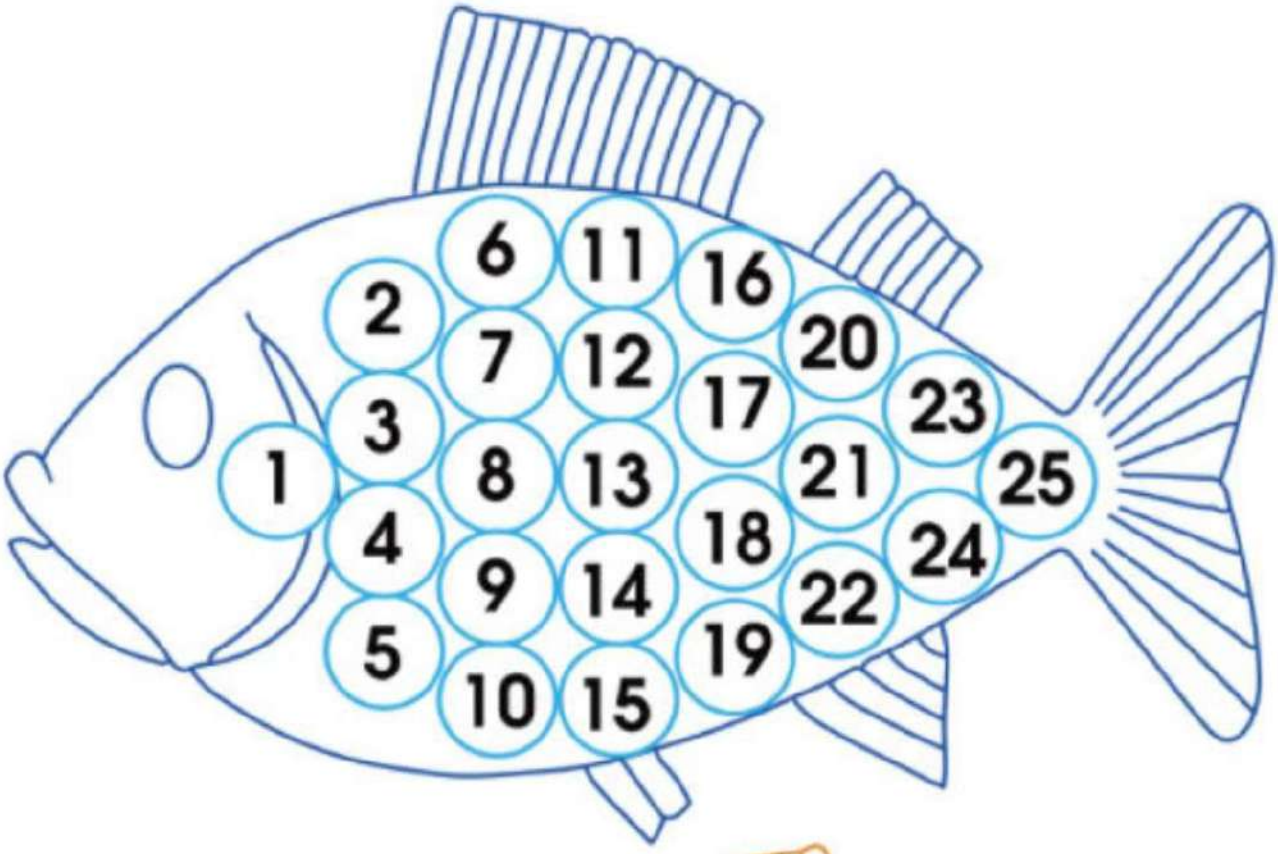

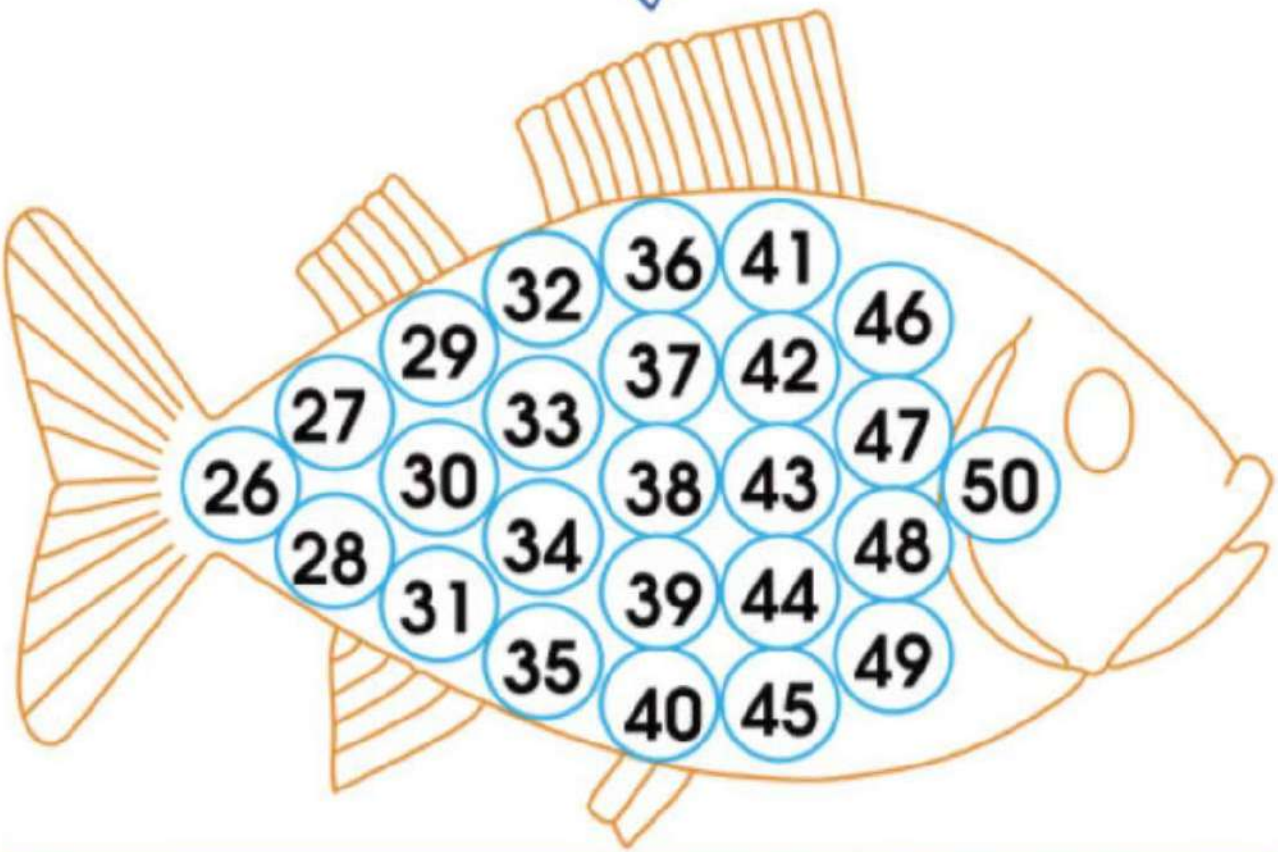

Date | Homework | Classwork

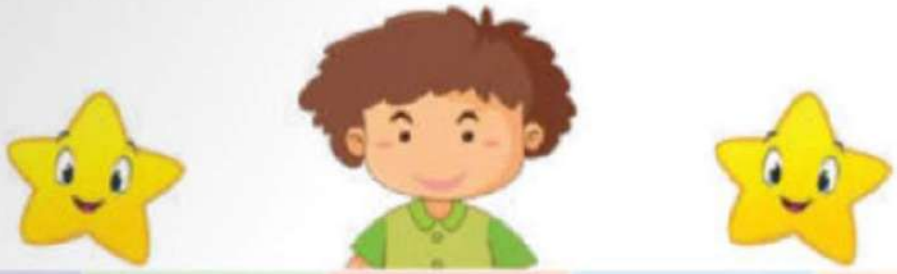

51	52	53	54	55
56	57	58	59	60
61	62	63	64	65
66	67	68	69	70
71	72	73	74	75
76	77	78	79	80
81	82	83	84	85
86	87	88	89	90
91	92	93	94	95
96	97	98	99	100

Date Homework Classwork

علّمني بعلمك

Reverse counting

1	2	3	4	5	6	7	8	9	10

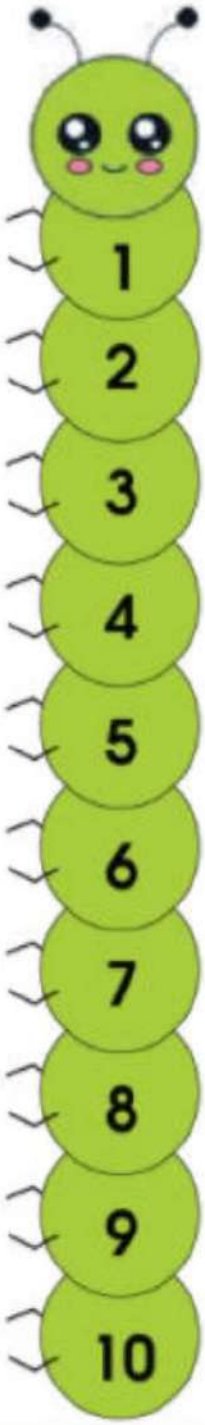

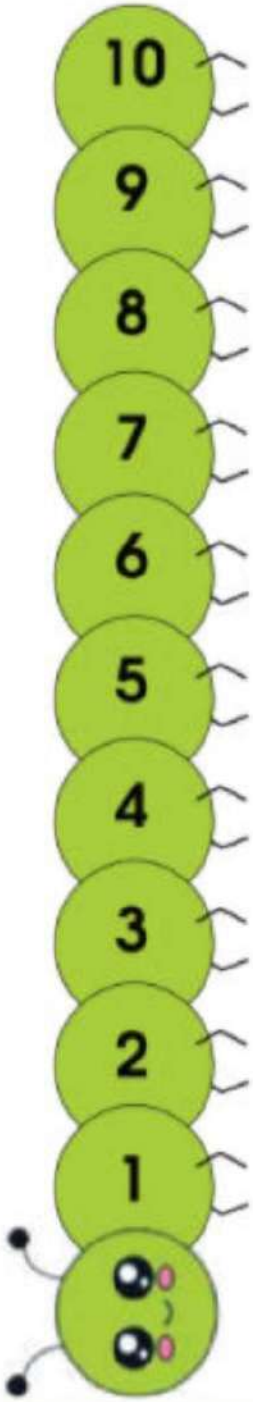

Date		Homework		Classwork	

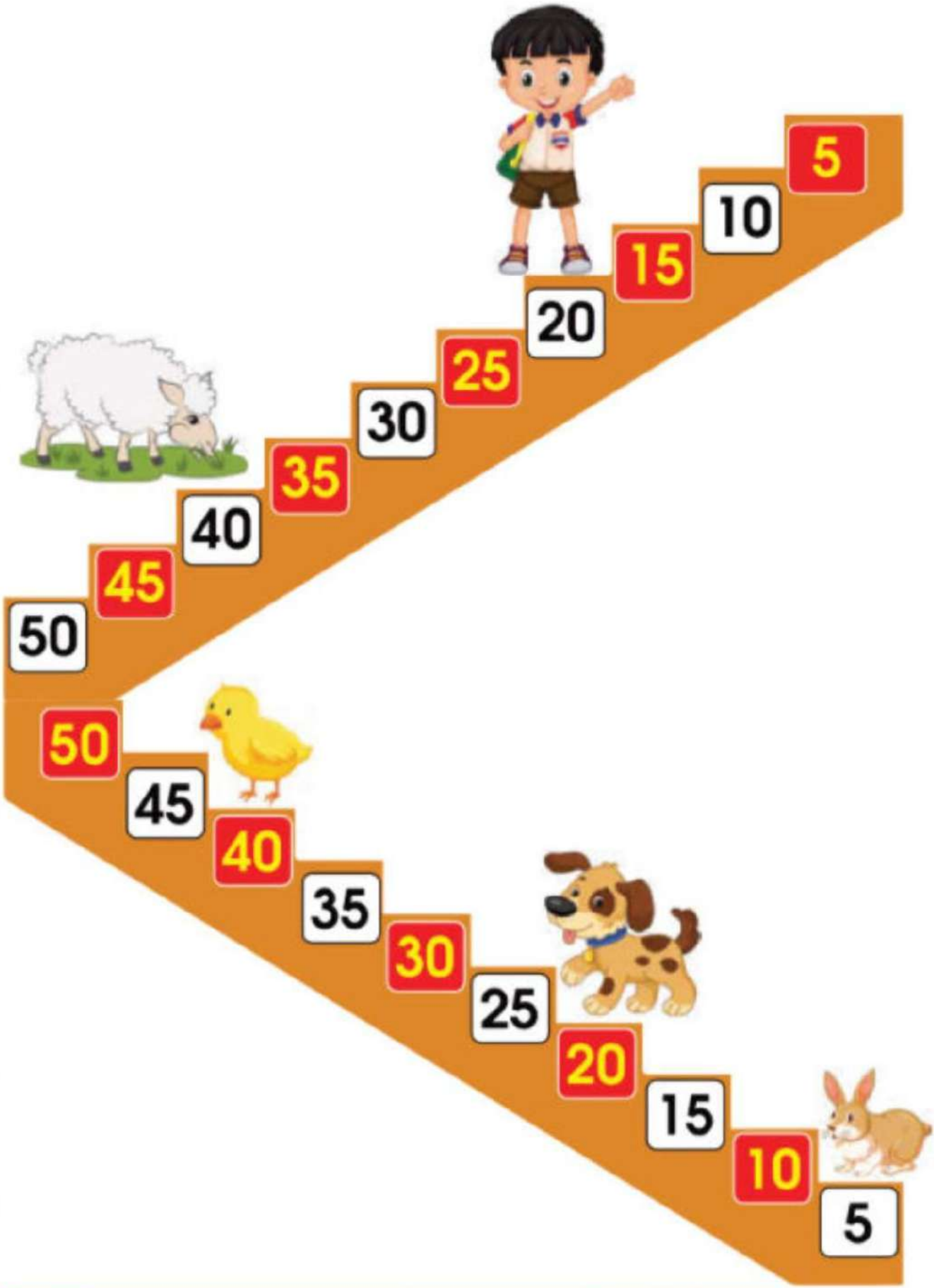

Date Homework Classwork

علمني بعلمك

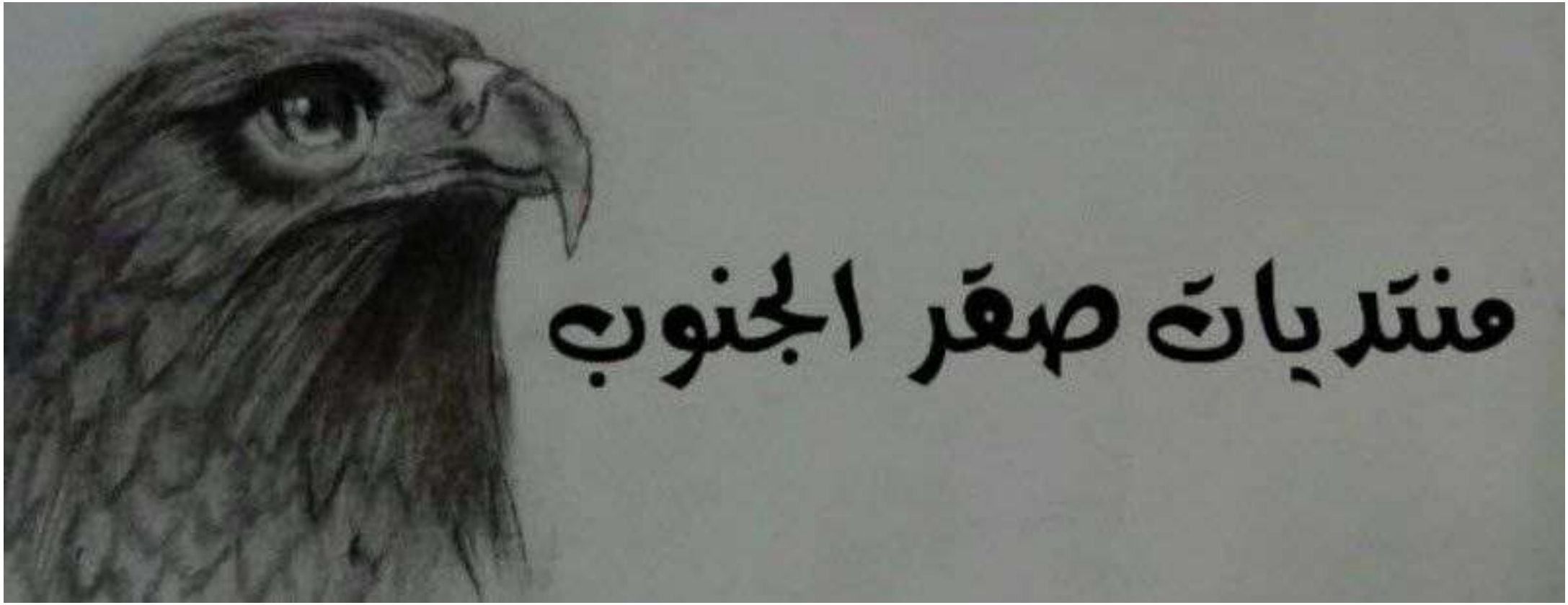
منتديات صقر الجنوب